Review Test
Driver Education

1.

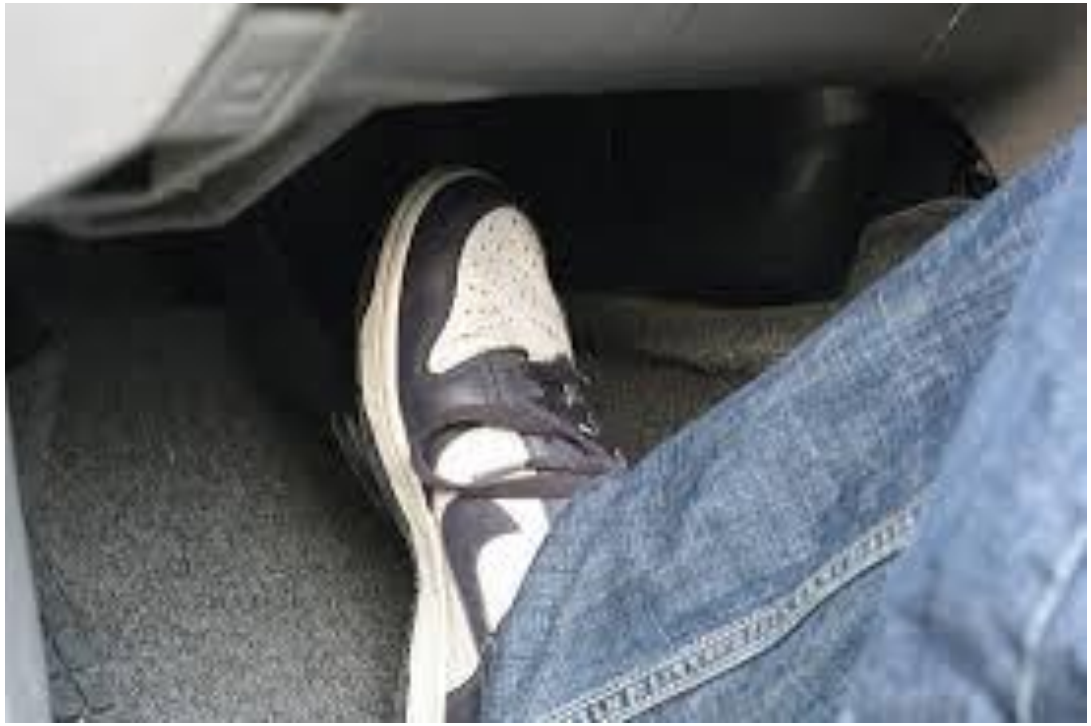

When is pumping your brakes the correct procedure?

A) When making an emergency quick stop with anti - lock brakes.

B) When making an emergency quick stop with standard brakes.

C) When your brakes fail and you are attempting to build up brake pressure.

D) When stopping on ice.

- **C.) When your brakes fail and you are attempting to build up brake pressure.**

2. What kind of insurance is require on all motor vehicles in Minnesota?

A.) No - Fault

B.) Comprehensive

C.) Liability

D.) Collision

E.) A & C

- E.) A & C
- No – Fault
- Liability

3.

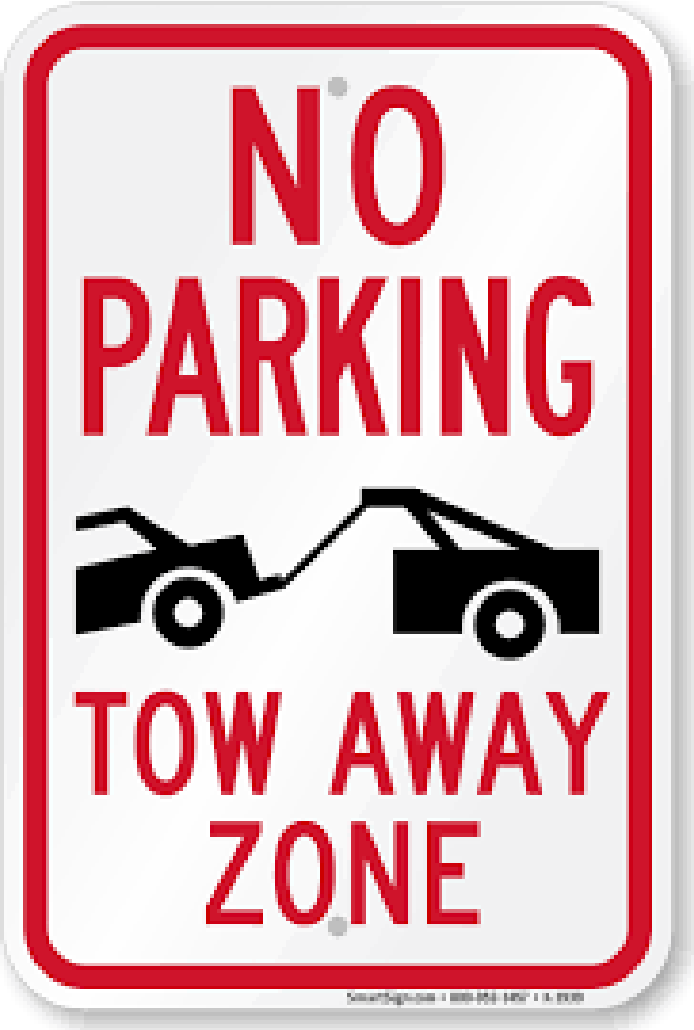

It is permissible to park in a no parking zone if:

A.) you stay in your car.

B.) if you leave your car running.

C.) after 6 o-clock p.m.

D.) You may not park in a no park zone.

D.) You may not park in a no park zone.

4.

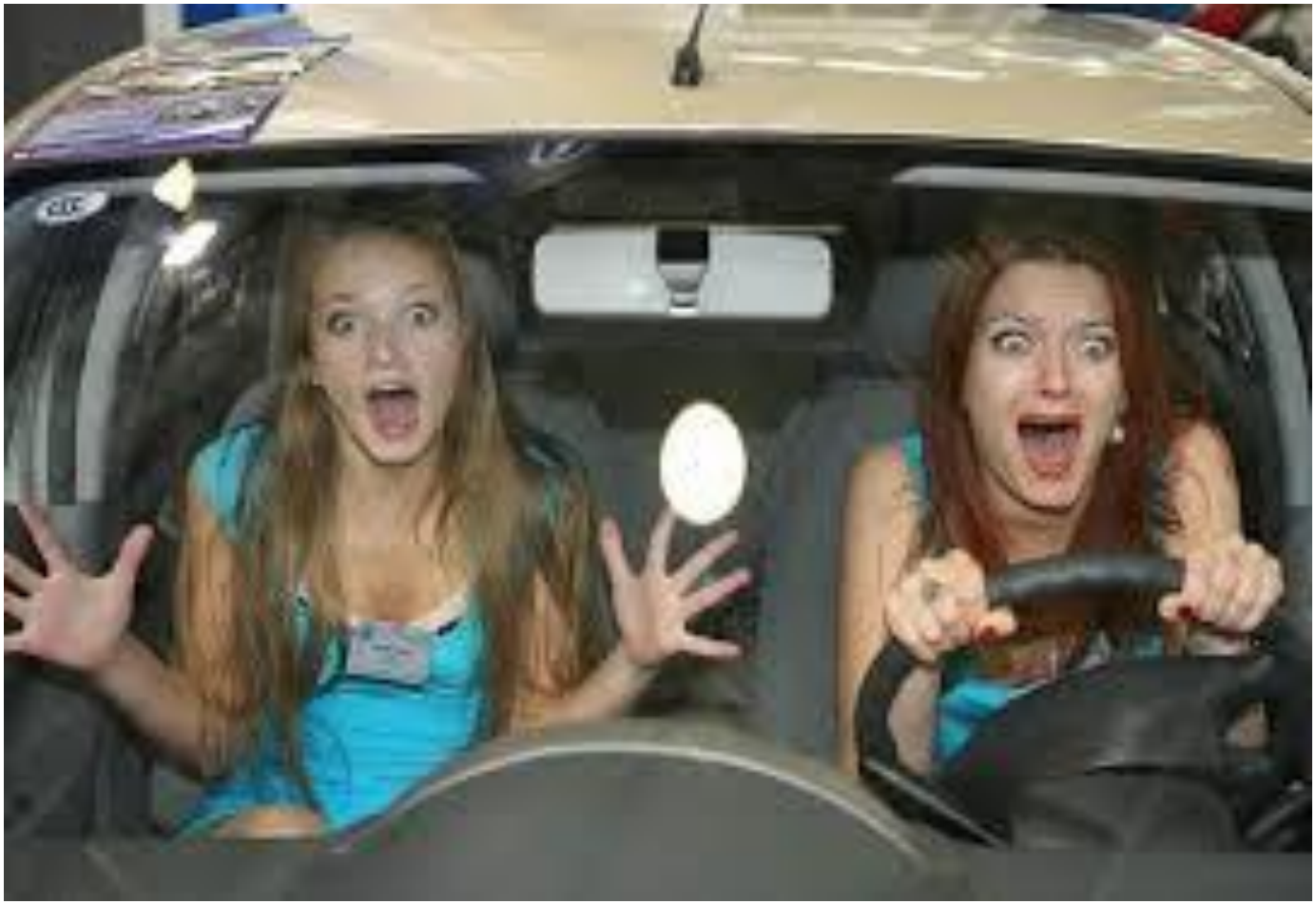

You are driving on a two - lane highway when the right front tire blows out. You should:

A) signal pump brakes and steer right

B) signal pump brakes and steer left

C) grip steering wheel firmly and steer straight ahead while slowing down without using the brakes.

D) grip steering wheel firmly, pump brakes and steer to the right

- **C.) Grip steering wheel firmly and steer straight ahead while slowing down without using the brakes.**

5.

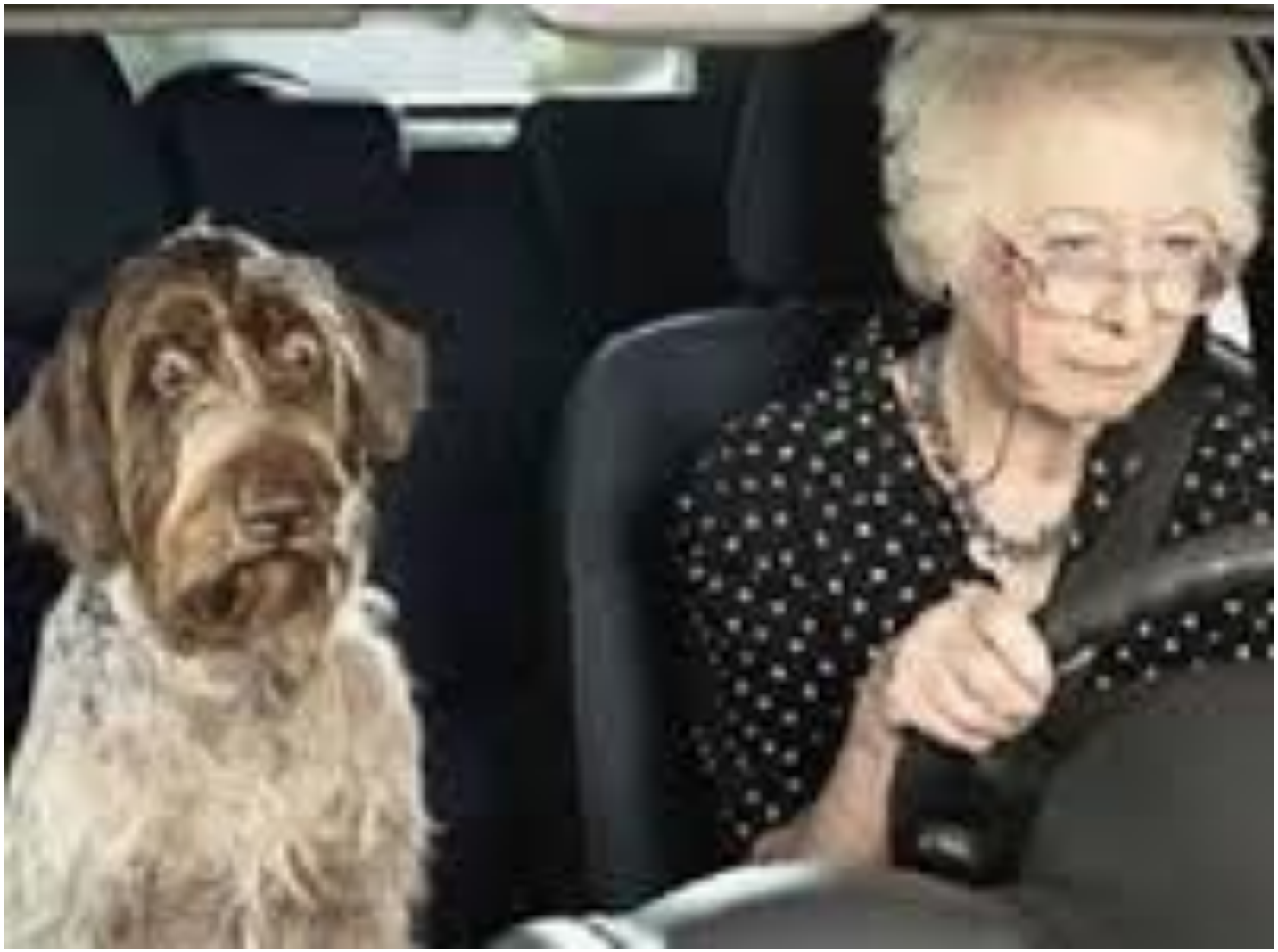

The safest speed to travel on a smooth, dry highway is:

A) About 10 mph slower than the speed of traffic.

B) The posted speed regardless of the traffic flow.

C) About the same speed as other traffic, but never over the posted maximum speed limit.

D) Slightly faster than the surrounding traffic.

- **C.) About the same speed as other traffic, but never over the posted maximum speed limit.**

6.

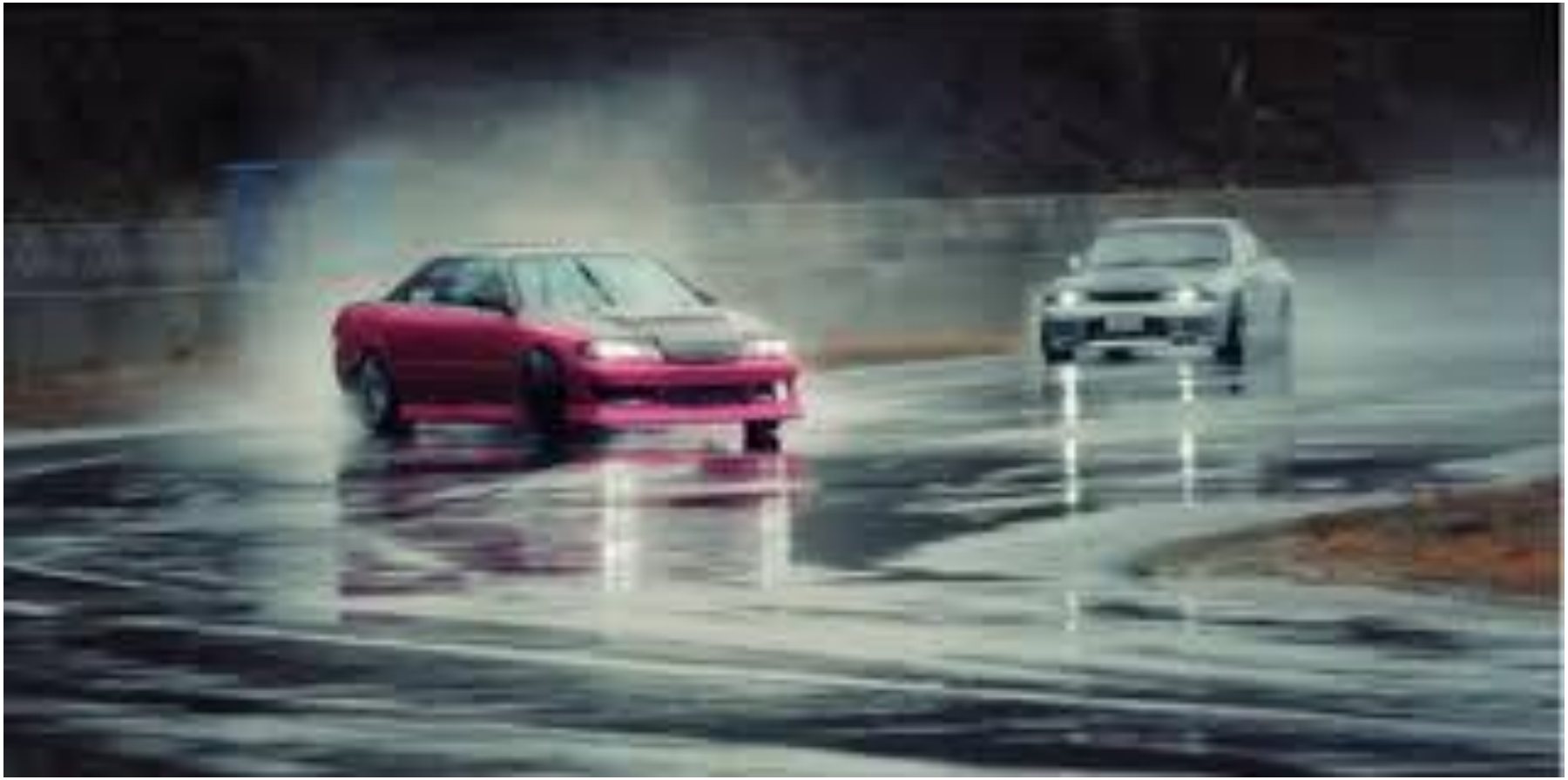

The only way to prevent hydroplaning is:

A) **Drive at a moderate speed, with good tires**

B) **Pump the brakes to slow down.**

C) **Increase speed slightly to test for traction.**

D) **Steer toward the shoulder for better traction.**

- **A.) Drive at a moderate speed with good tires**

7.

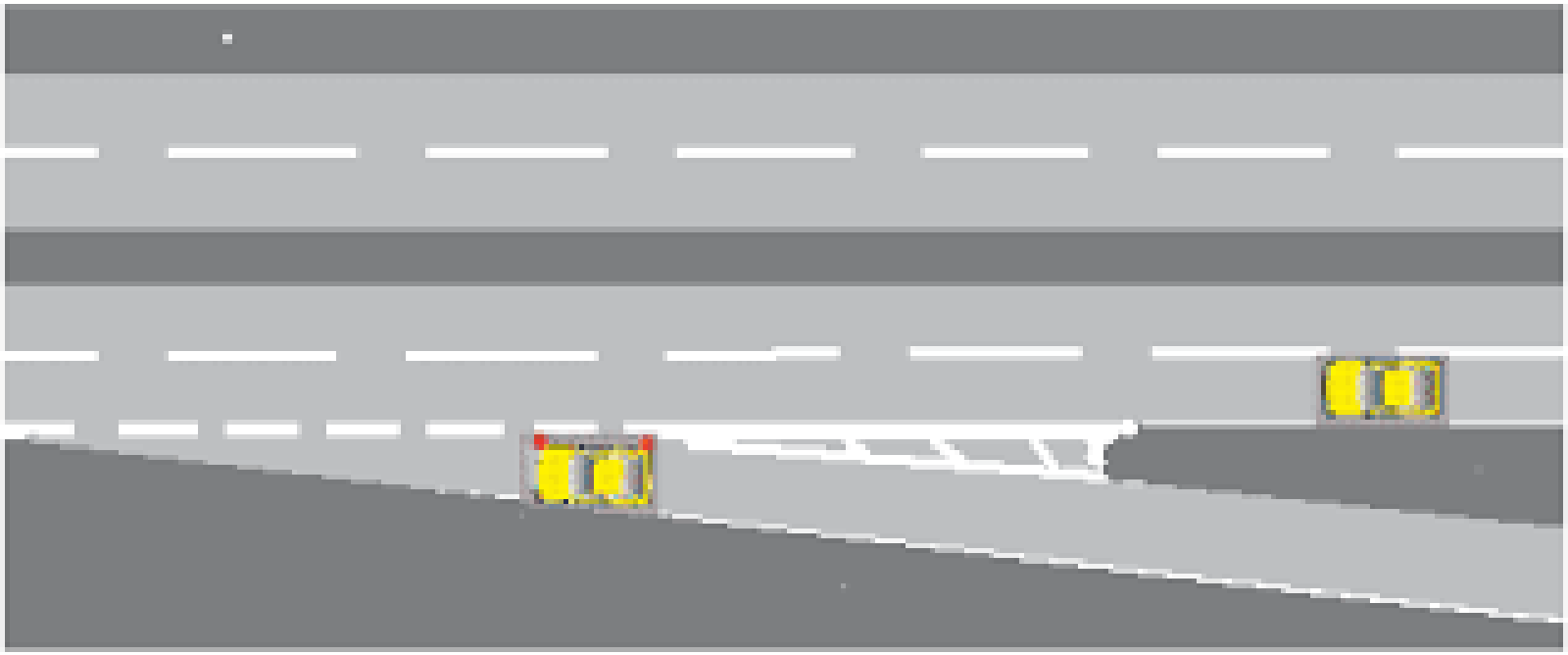

The deceleration lanes on freeways allow drivers to:

A) reduce speed before entering the off - ramp.

B) make last minute decisions about exiting.

C) pass slow - moving vehicles when the freeway is congested.

D) have a safe place to pull over and stop for an emergencies.

- A.) reduce speed before entering the off - ramp

8. A driver has the most control over the space margin to the:

A) rear.

B) right side.

C) front

D) left side.

- C.) front

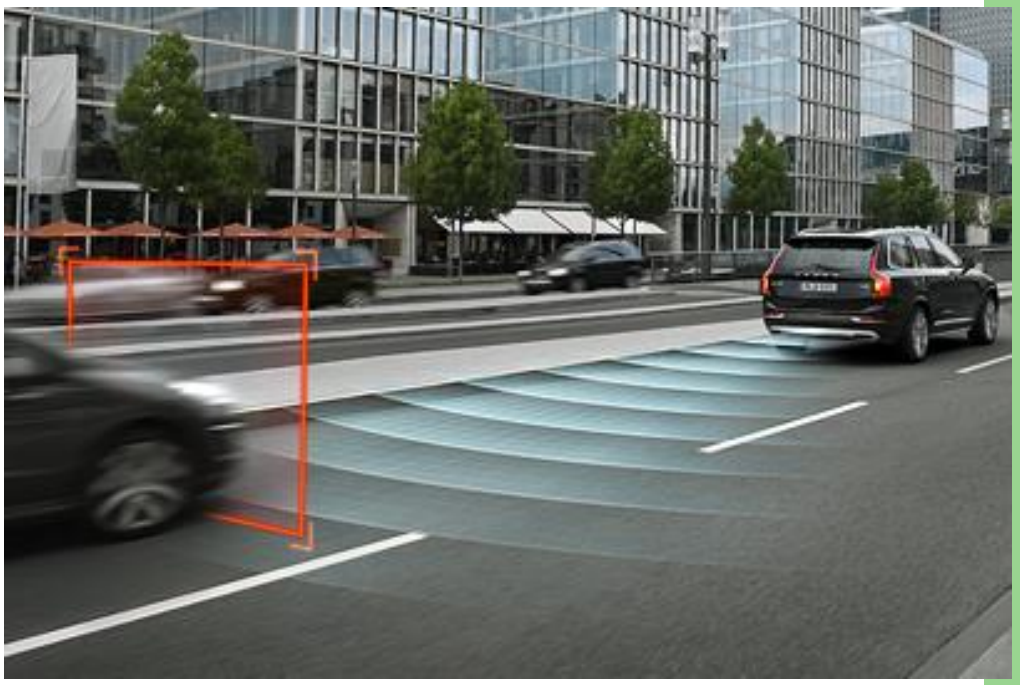

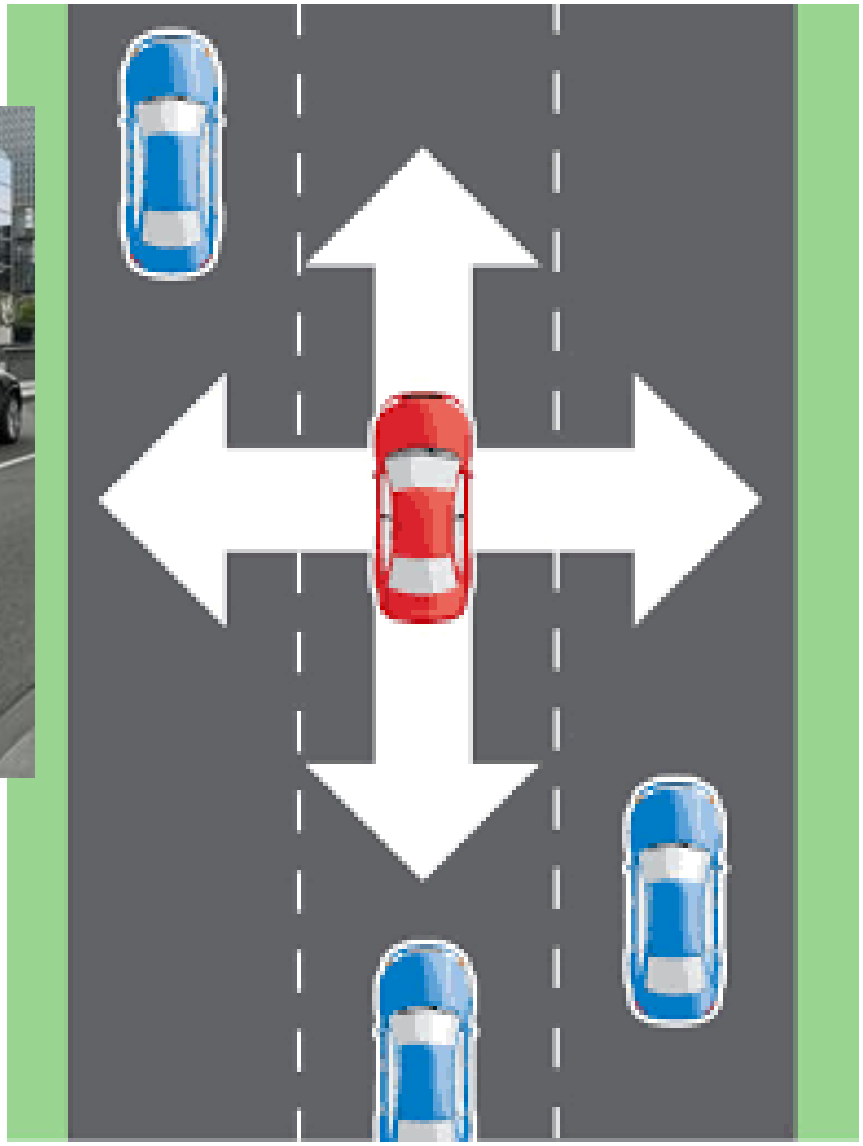

9. Dirty headlights can reduce light out put by as much as:

A) 50 %

B) 75%

C) 80%

D) 90%

- **B(75%**

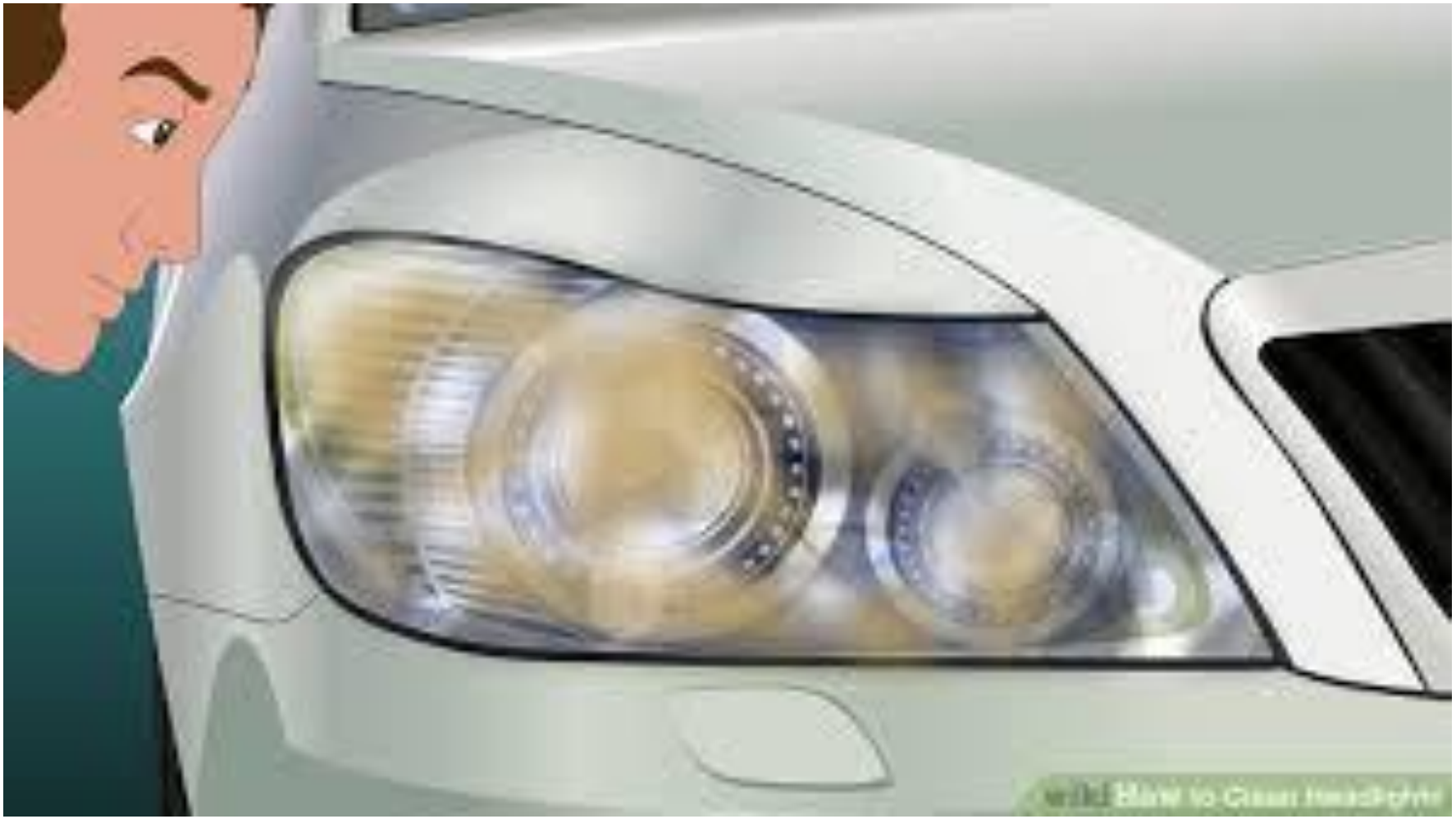

10. If you fail to stop for a school bus with its stop arm out and red lights flashing the penalty could be:

A) Cancellation,

B) Suspension,

C) Revocation,

D) Disqualification.

- **B) Suspension,**

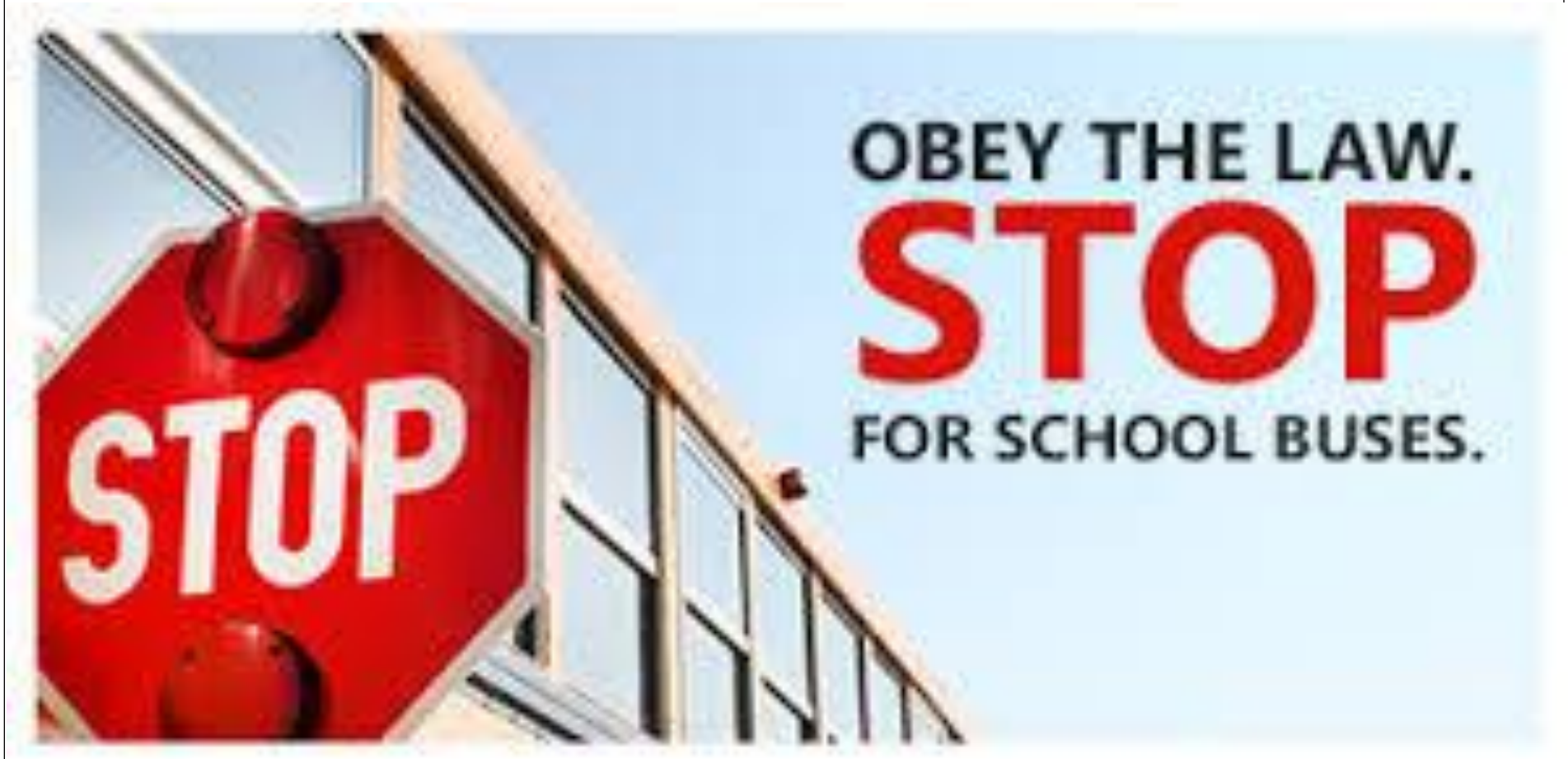

11. Signal at least_____ before you turn in a urban area

A) 150 feet

B) 50 feet

C) 1 block

D) 100 feet

- **D) 100 feet, before an in-town turn.**

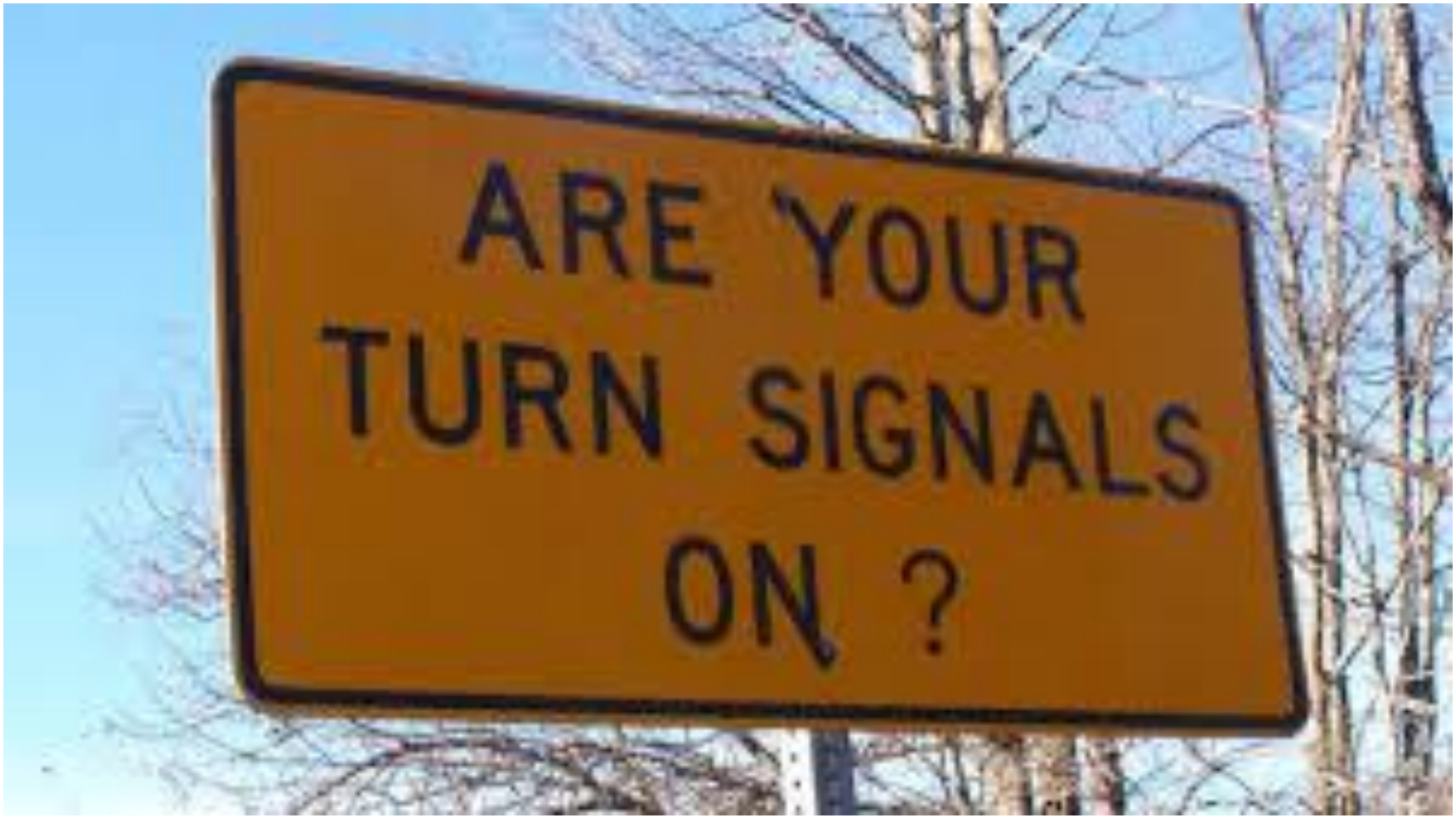

12. Which is the best safety precaution for a motorist to follow when driving at night?

A) You should be able to stop within the distance that your headlights illuminate the road.

B) Use the center line as a guide and keep your vehicle as close to it as possible,

C) Keep bright lights on at all times.

D) Due to fewer cars on the highway, it is a better time to drive.

- A) You should be able to stop within the distance that your headlights illuminate the road.

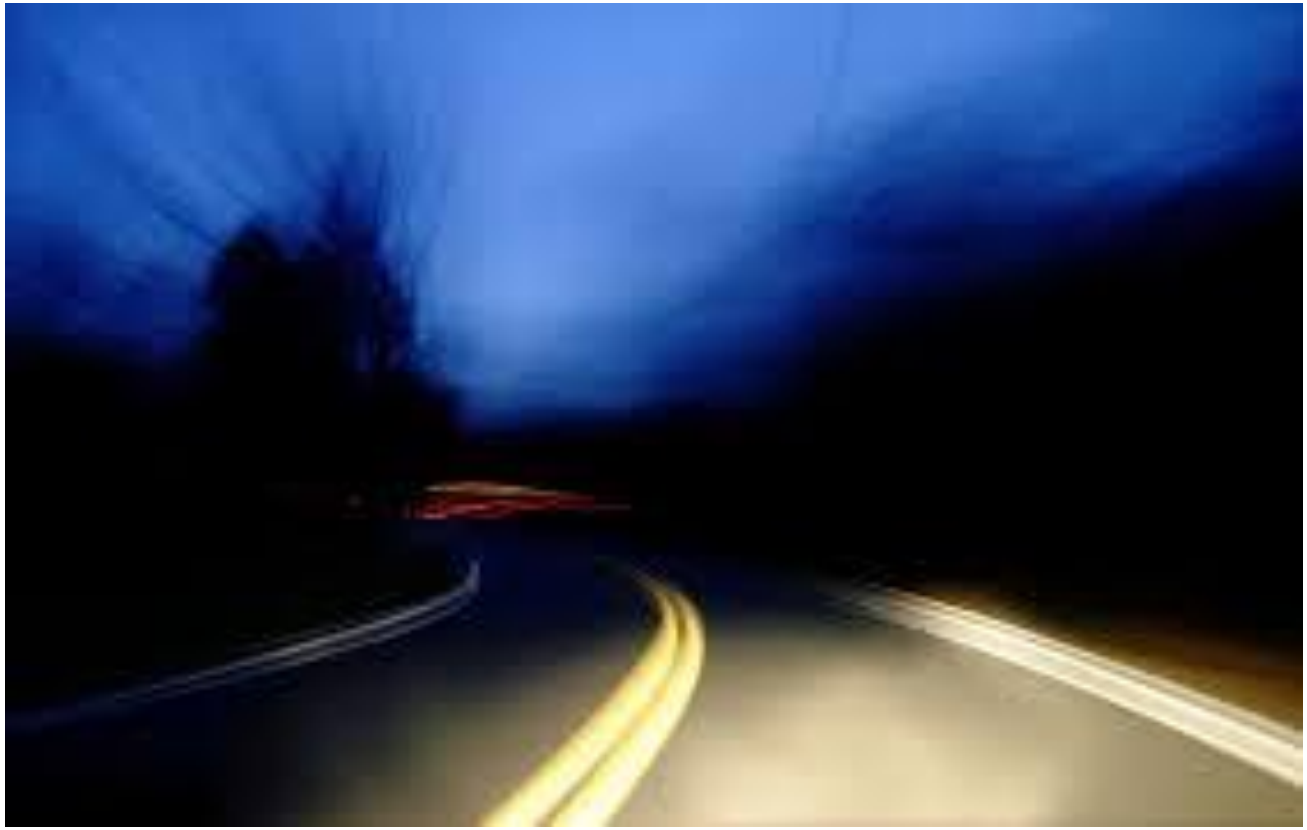

13. You have taken any part of the driver's license examination for someone or had someone take the exam for you. Your license will be:

A) canceled

B) revoked

C) suspended

D) disqualified

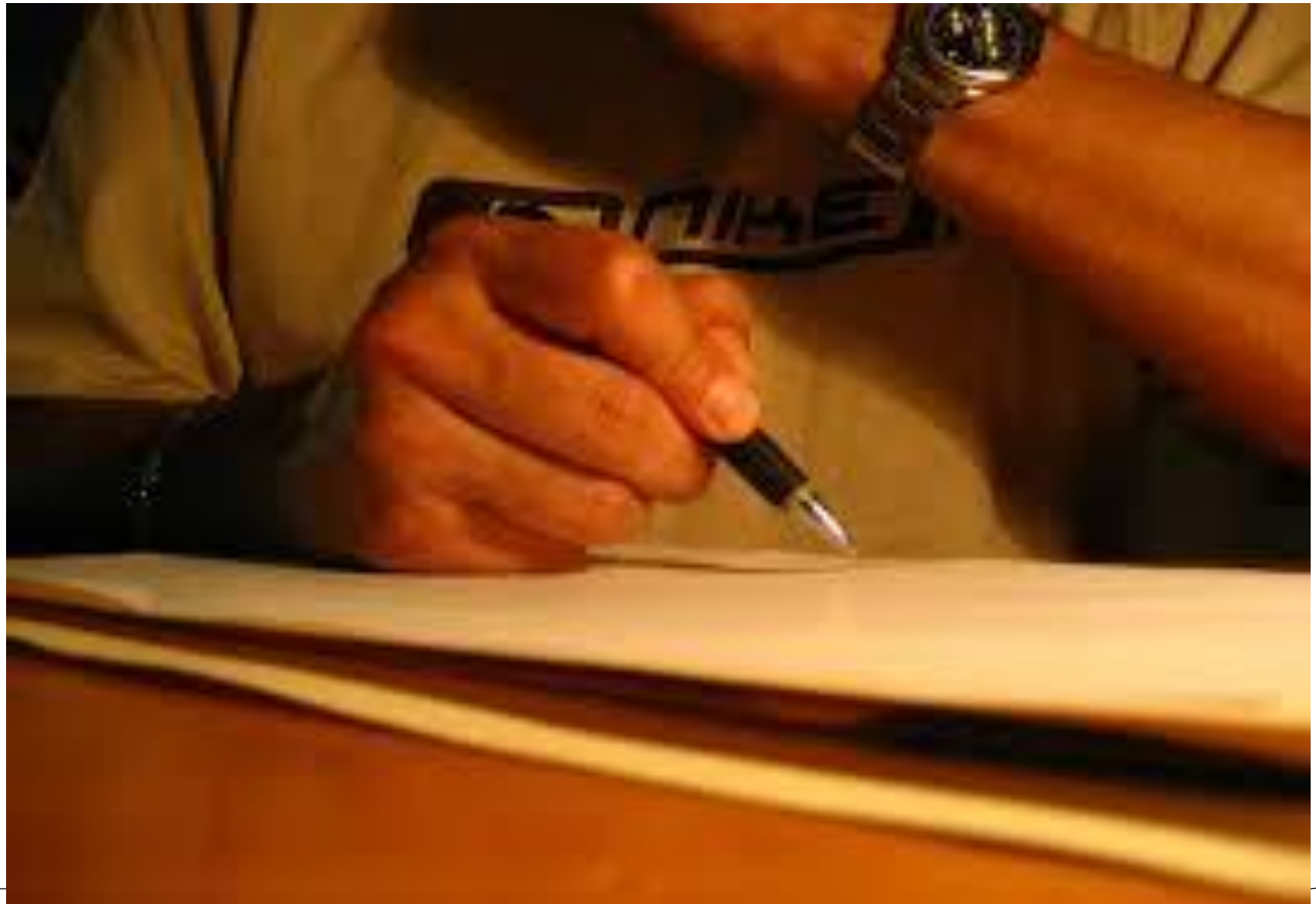

- C) suspended

14. Despite the fact that traffic volume is light during the hours of darkness, approximately_____ of the fatal motor vehicle accidents occur during this time.

A) one-fourth,
B) one-half,
C) 40%,
D) 70%

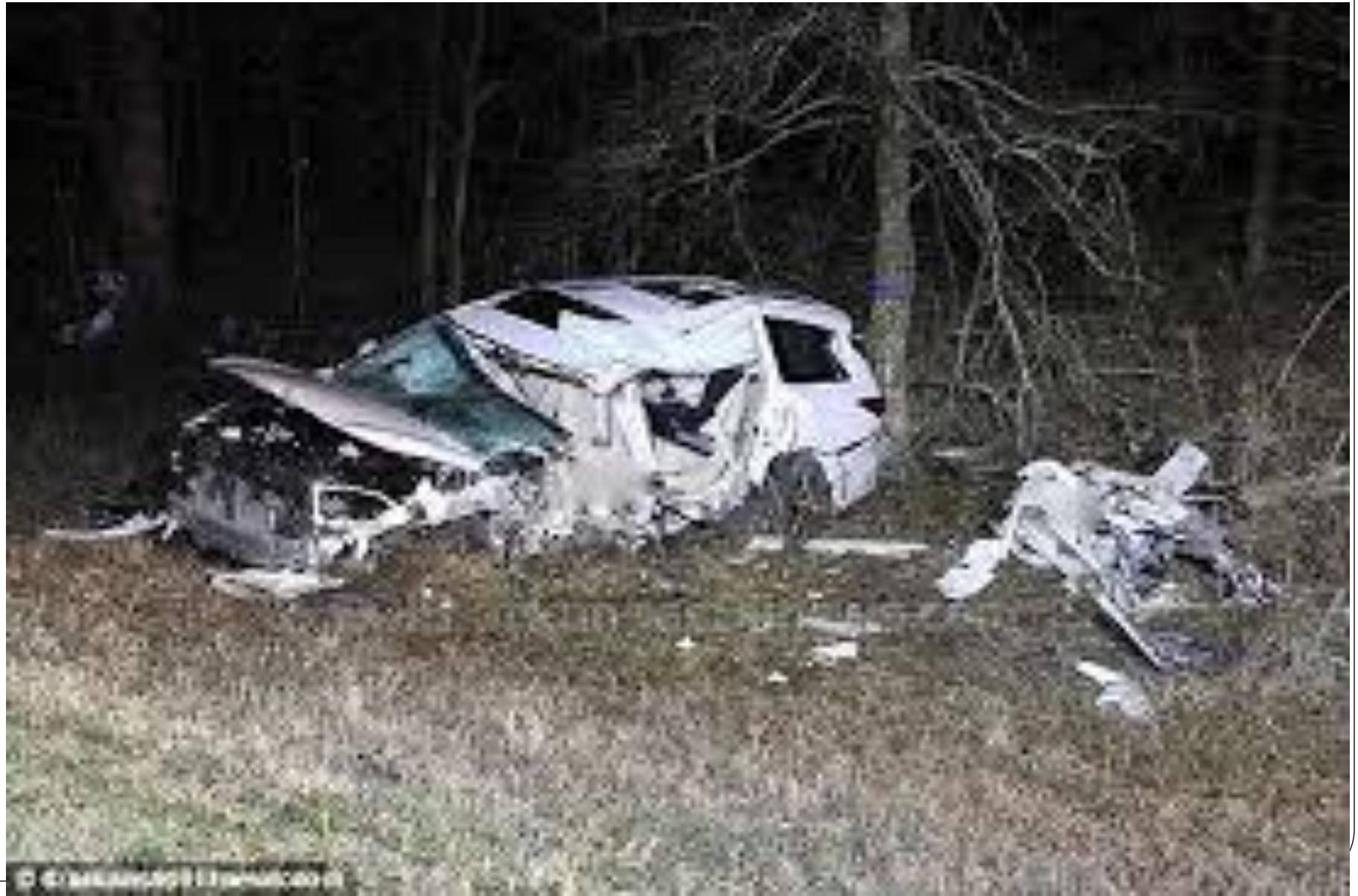

- **B) one-half,**

15. The reinstatement fee for a DUI is:

A) $30.00

B) $290.00

C) $395.00

D) $680.00.

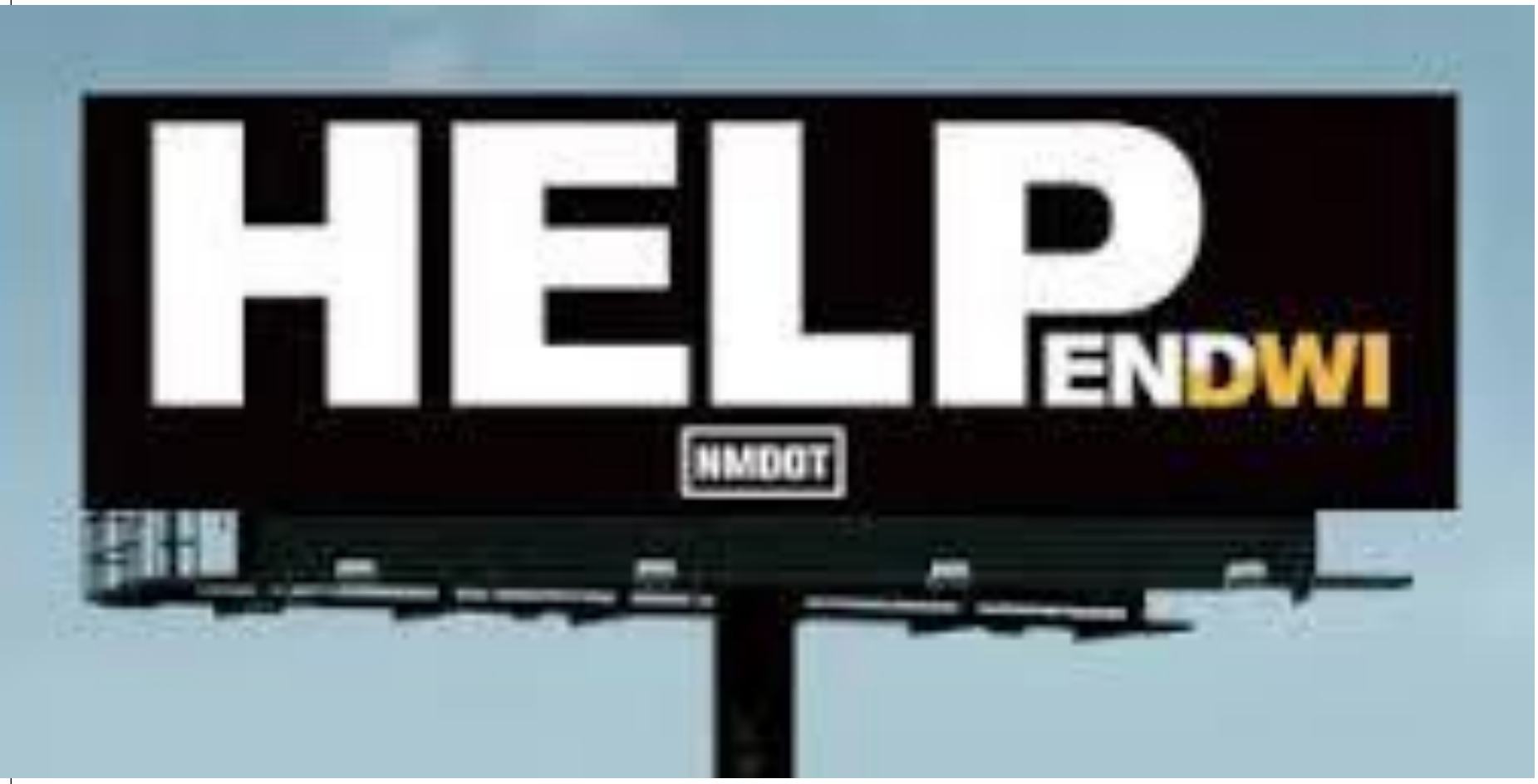

- C) $680.00

16. In hydroplaning,

A) tires travel on a level plain,

B) friction increases,

C) friction is reduced about 10%,

D) the tire rides on top of a film of water.

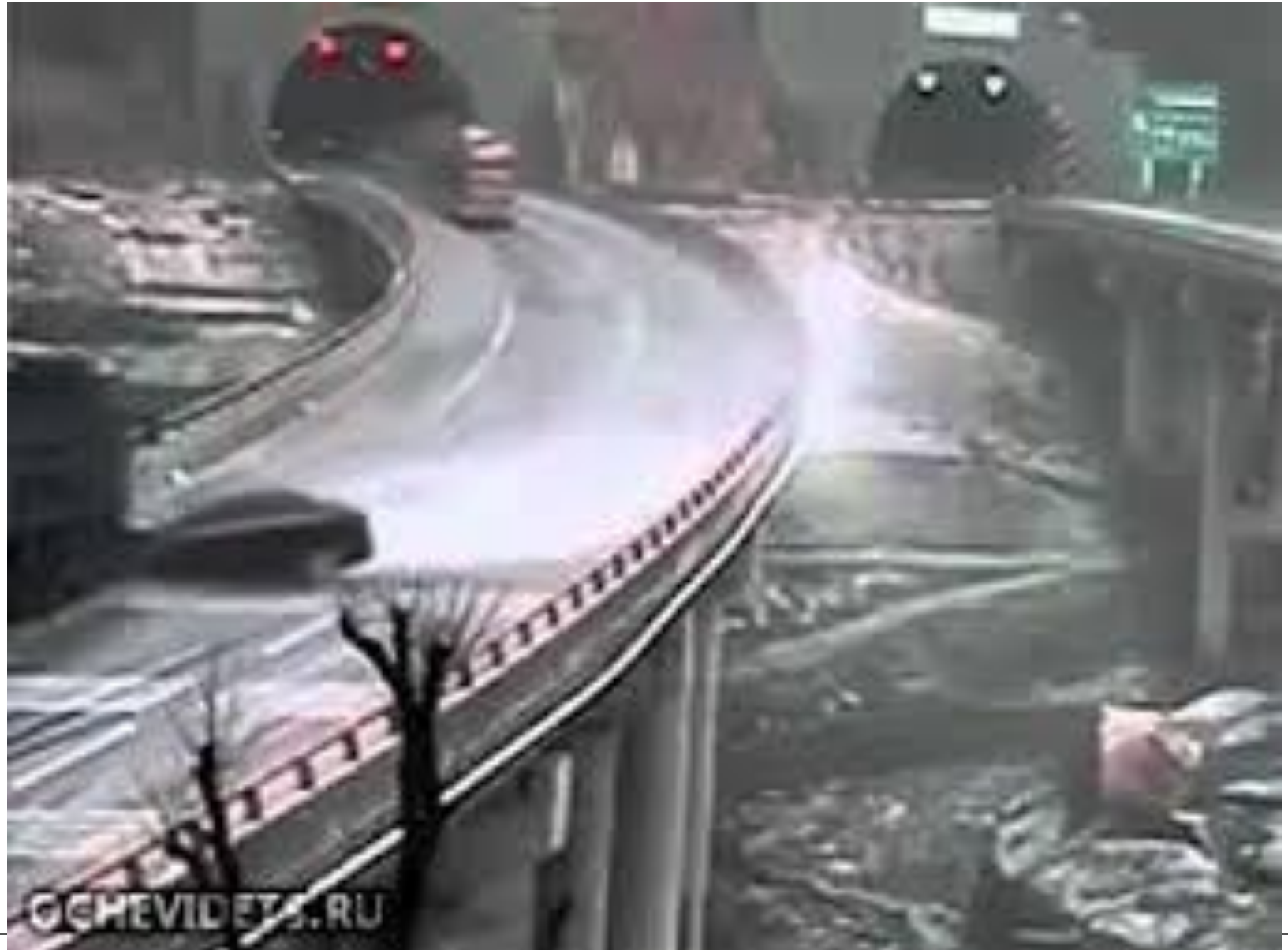

- D) the tire rides on top of a film of water

17. Which of the following have no stops or cross traffic?

A) Gravel Roads

B) Highways

C) Freeways

D) County Roads

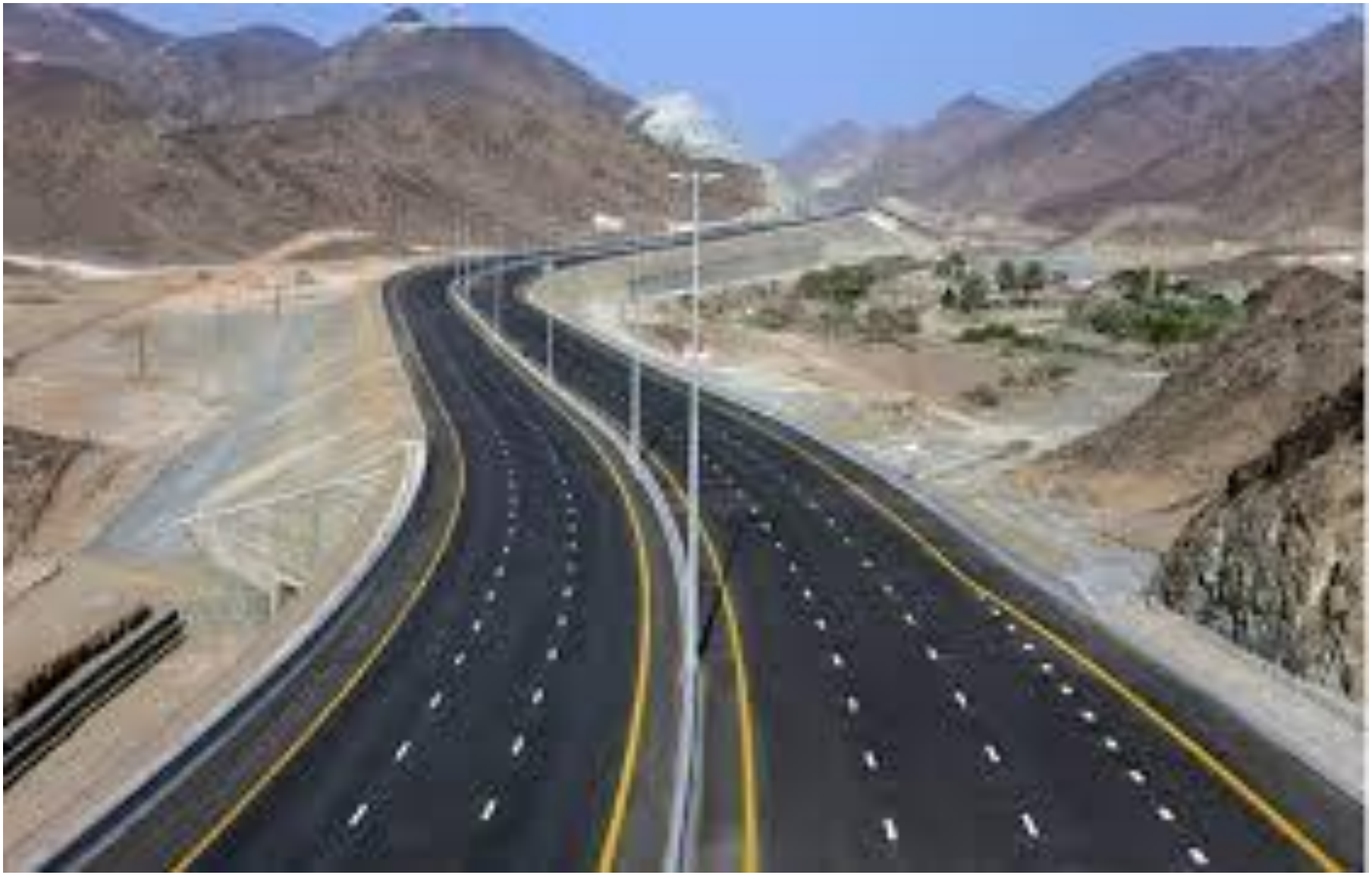

- **C) Freeways**

18. In heavy rain, standard cars may begin to hydroplane at speeds of _____ mph.

A) 25

B) 35

C) 45

D) 55

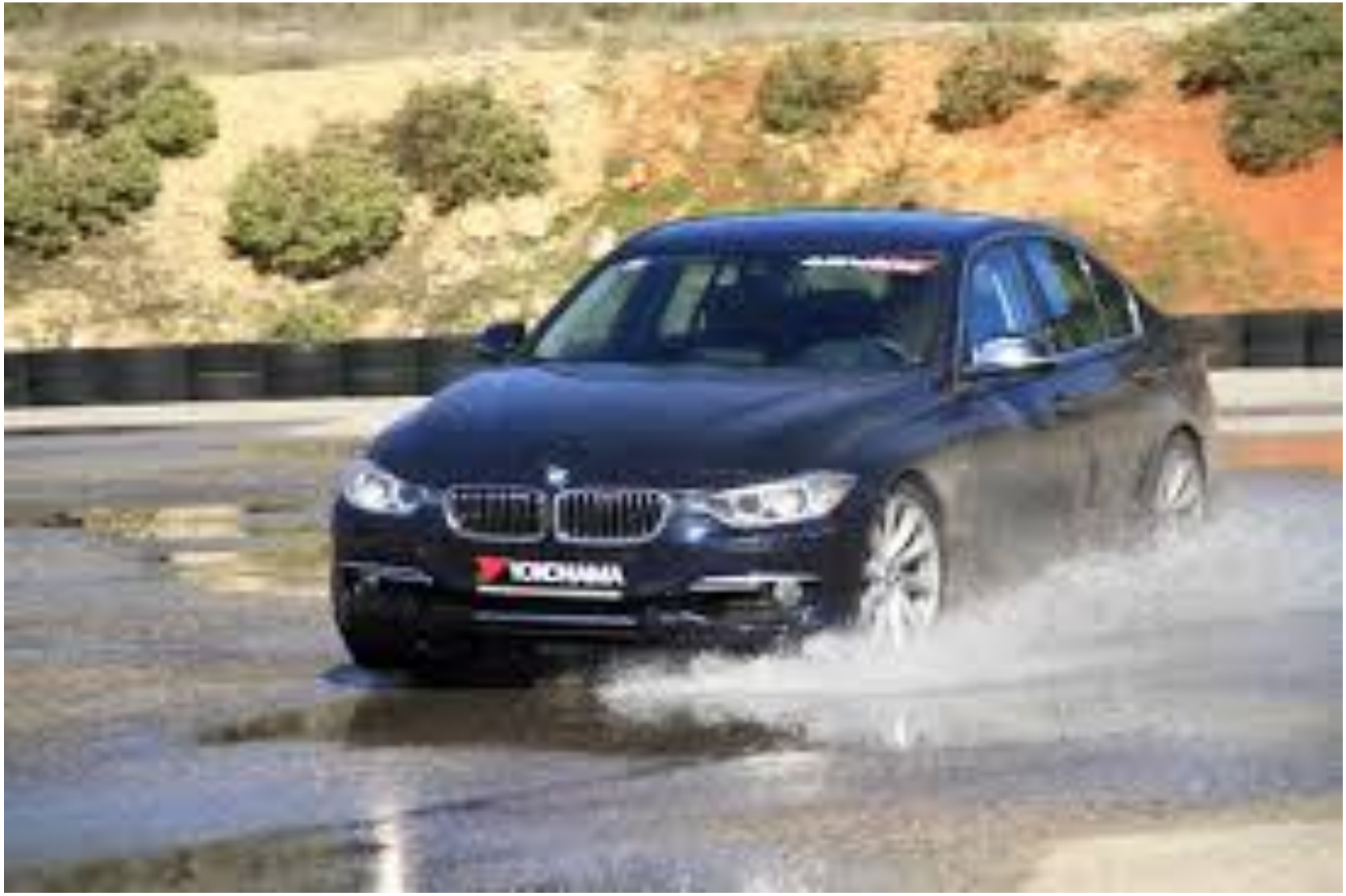

- B) 35 mph

19. The color red is usually used in:

A) warning signs,

B) guide signs,

C) information signs,

D) regulatory signs.

- **D) regulatory signs.**

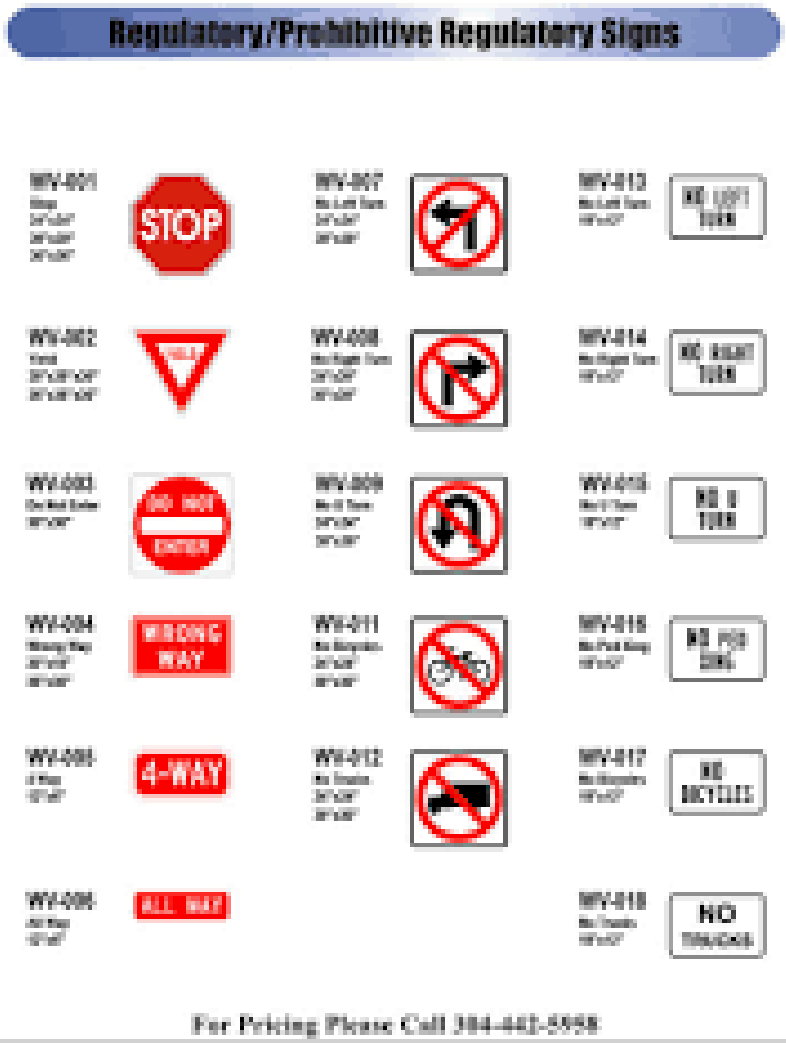

20. A freeway driver, seeing a vehicle in the acceleration lane, should :

A) make a complimentary lane change into the left lane if possible,

B) ignore the vehicle,

C) speed up,

D) slow down.

- **A) make a complimentary lane change into the left lane if possible,**

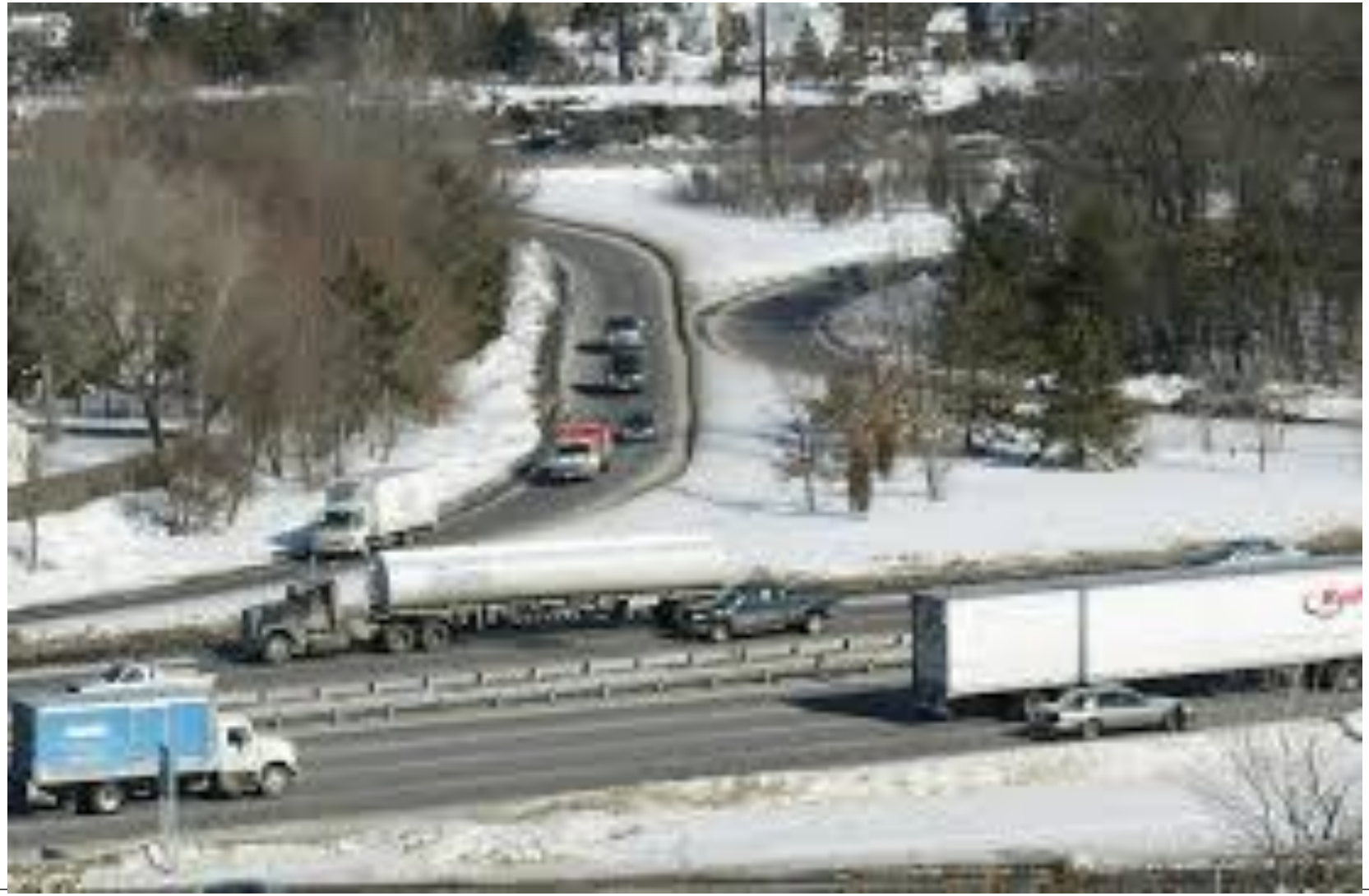

21. The acceleration lane is designed to:

A) take care of heavy traffic at interchanges,

B) provide extra space for passing,

C) permit entering traffic to reach freeway speed,

D) see how fast you can accelerate.

- C) permit entering traffic to reach freeway speed,

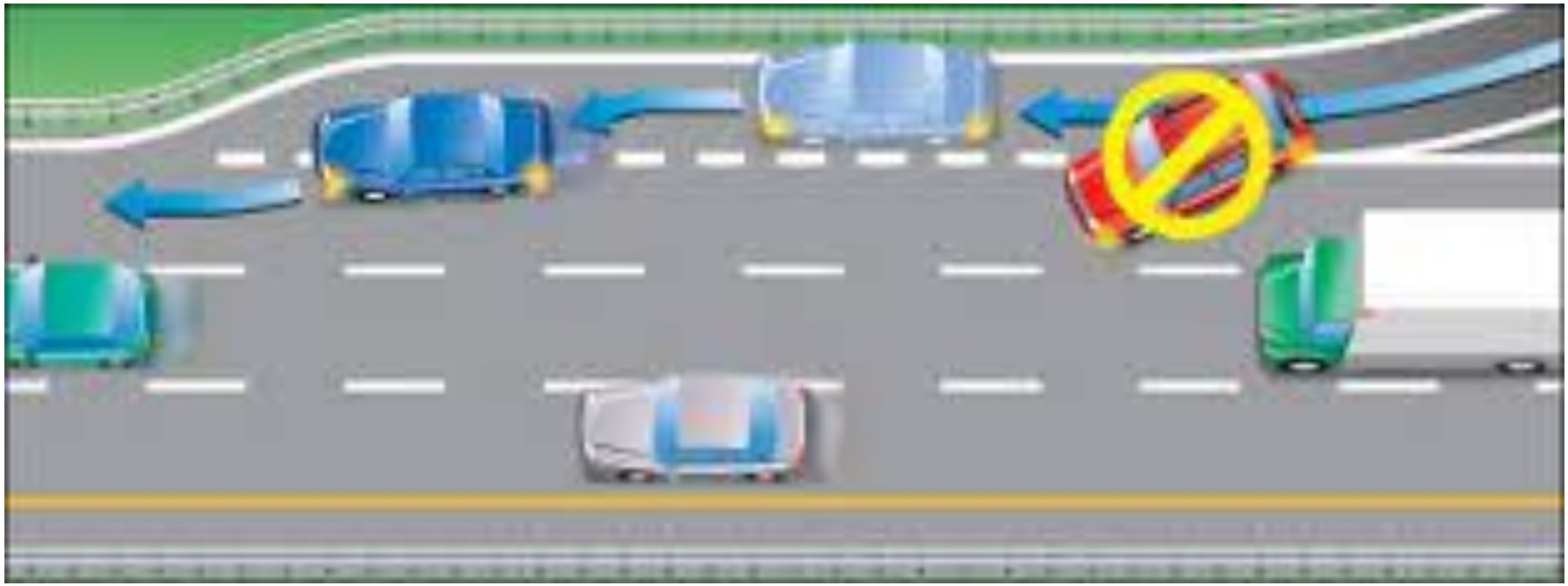

22. When changing lanes, which procedure is correct?

A) Check traffic carefully, using the inside rear view mirror.

B) Signal, check your mirror, look over your shoulder to the blind spot, and go when it is safe.

C) Give the proper signal and change lanes as quickly as possible.

D) Pull to the right until traffic is clear.

- **B) Signal, check your mirror, look over your shoulder to the blind spot, and go when it is safe.**

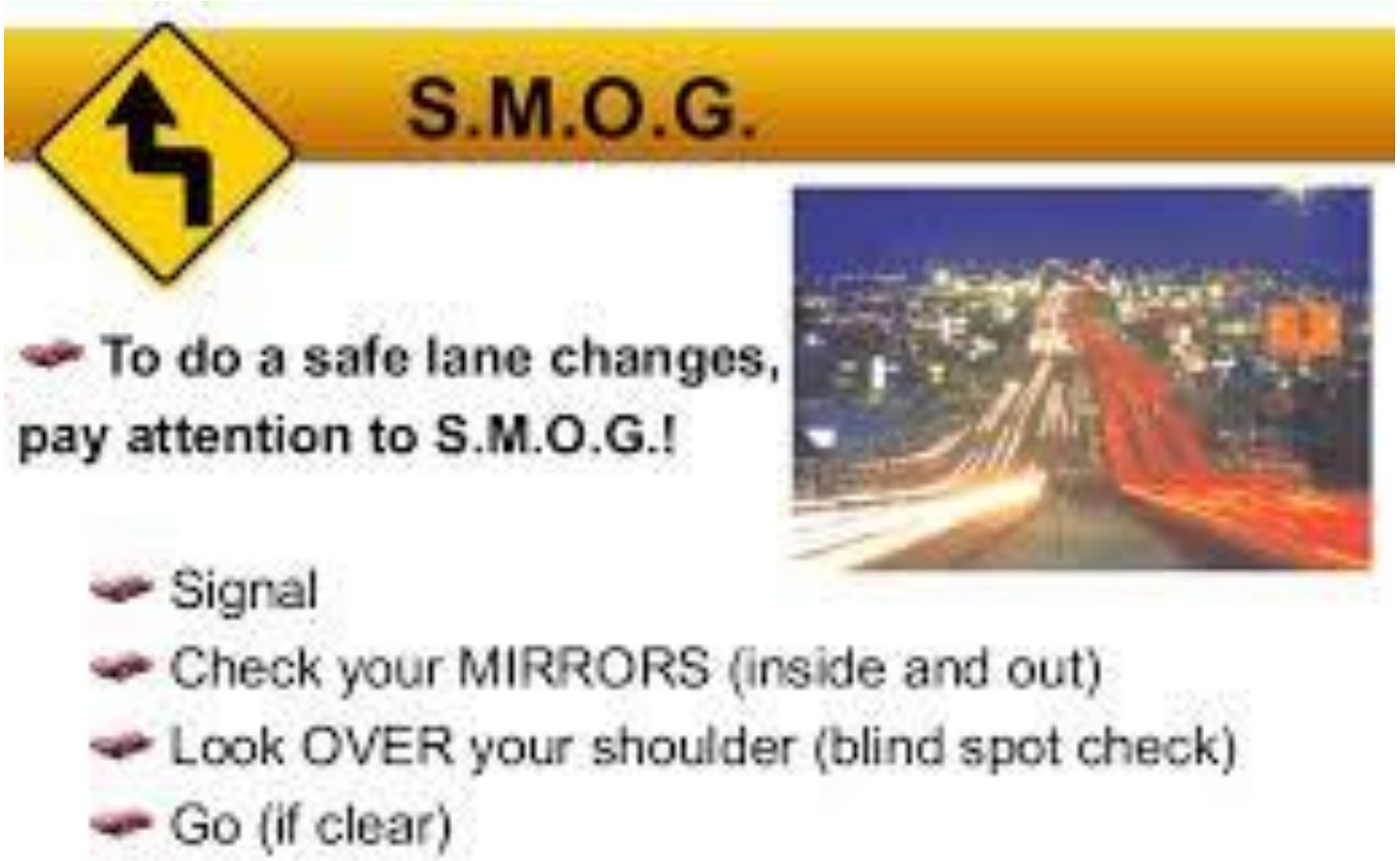

23. Minnesota's basic speed law, limits speed to:

A) the maximum speed allowed by law,

B) the road, weather, and traffic condition,

C) the posted speed limit,

D) 55 mph in the day and night.

- **B) the road, weather, and traffic condition,**

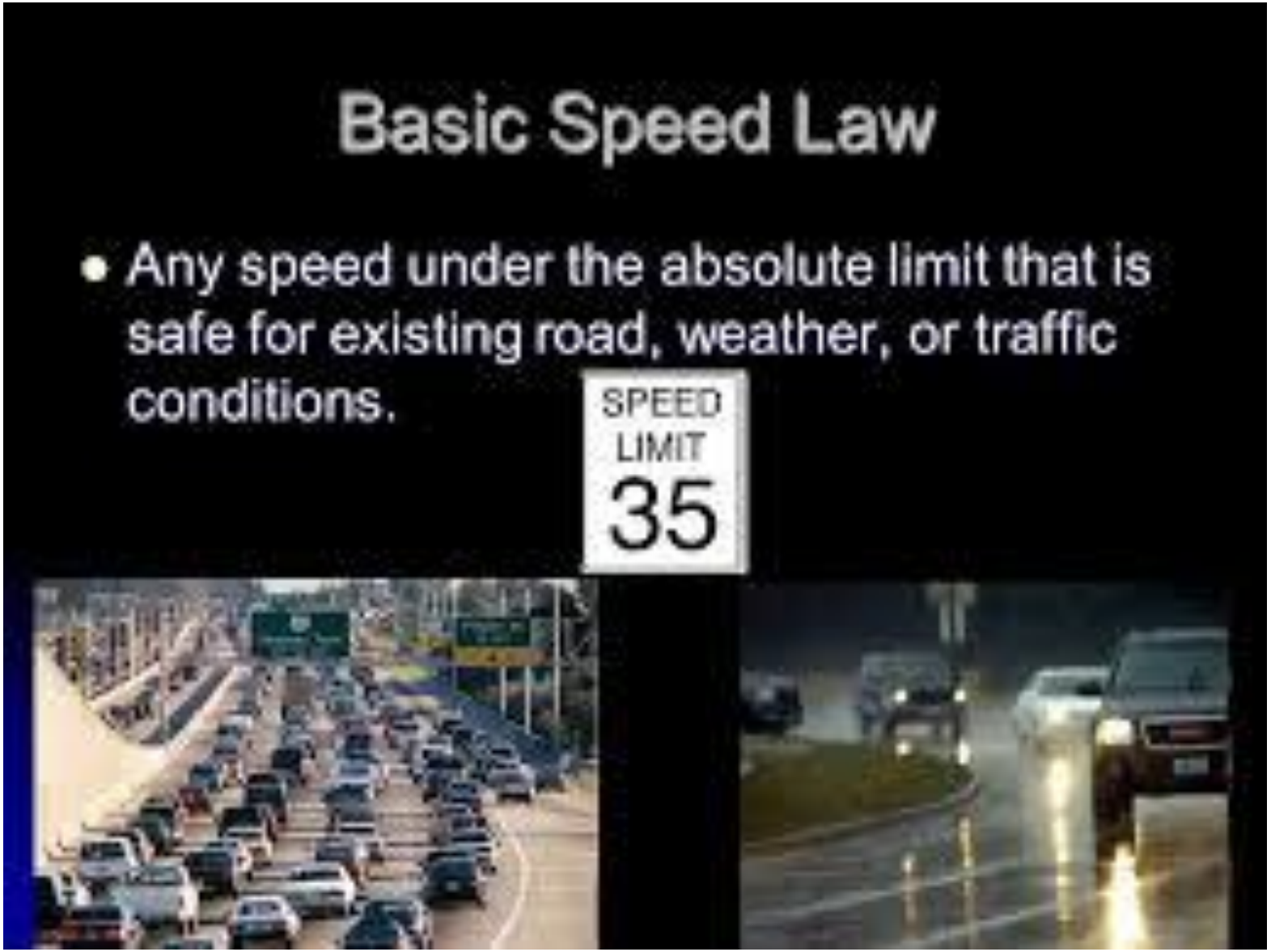

24. If you are passing on a two lane highway with traffic moving toward you on the same roadway, you must return to the right side of the roadway before coming within:

A) 50 feet of an oncoming vehicle,

B) 500 feet of an oncoming vehicle,

C) 300 feet of an oncoming vehicle,

D) 100 feet of an oncoming vehicle.

- D) 100 feet of an oncoming vehicle.

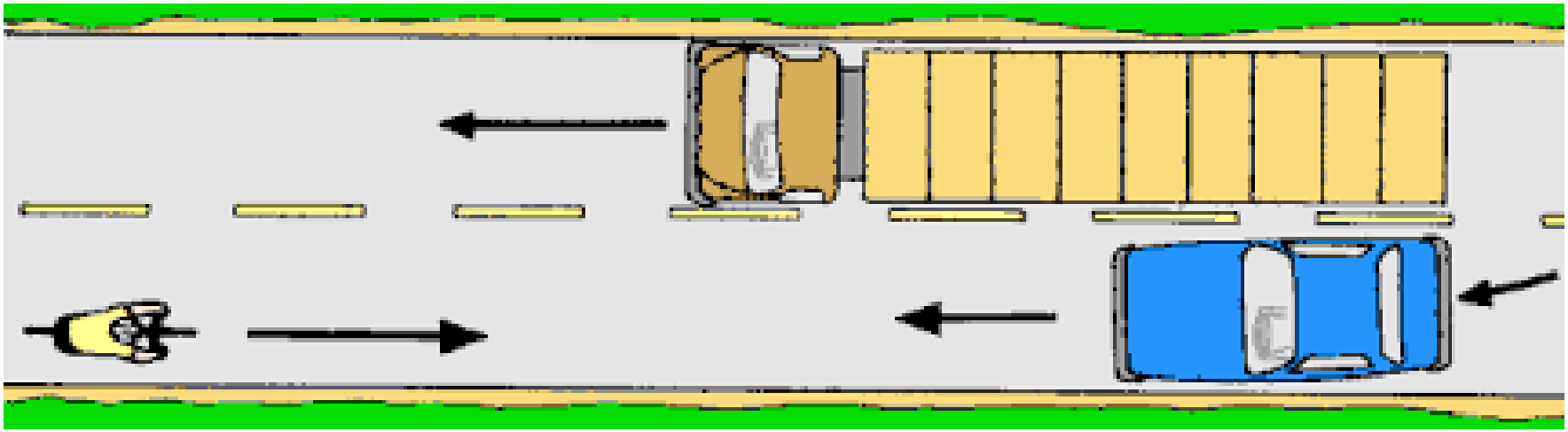

25.

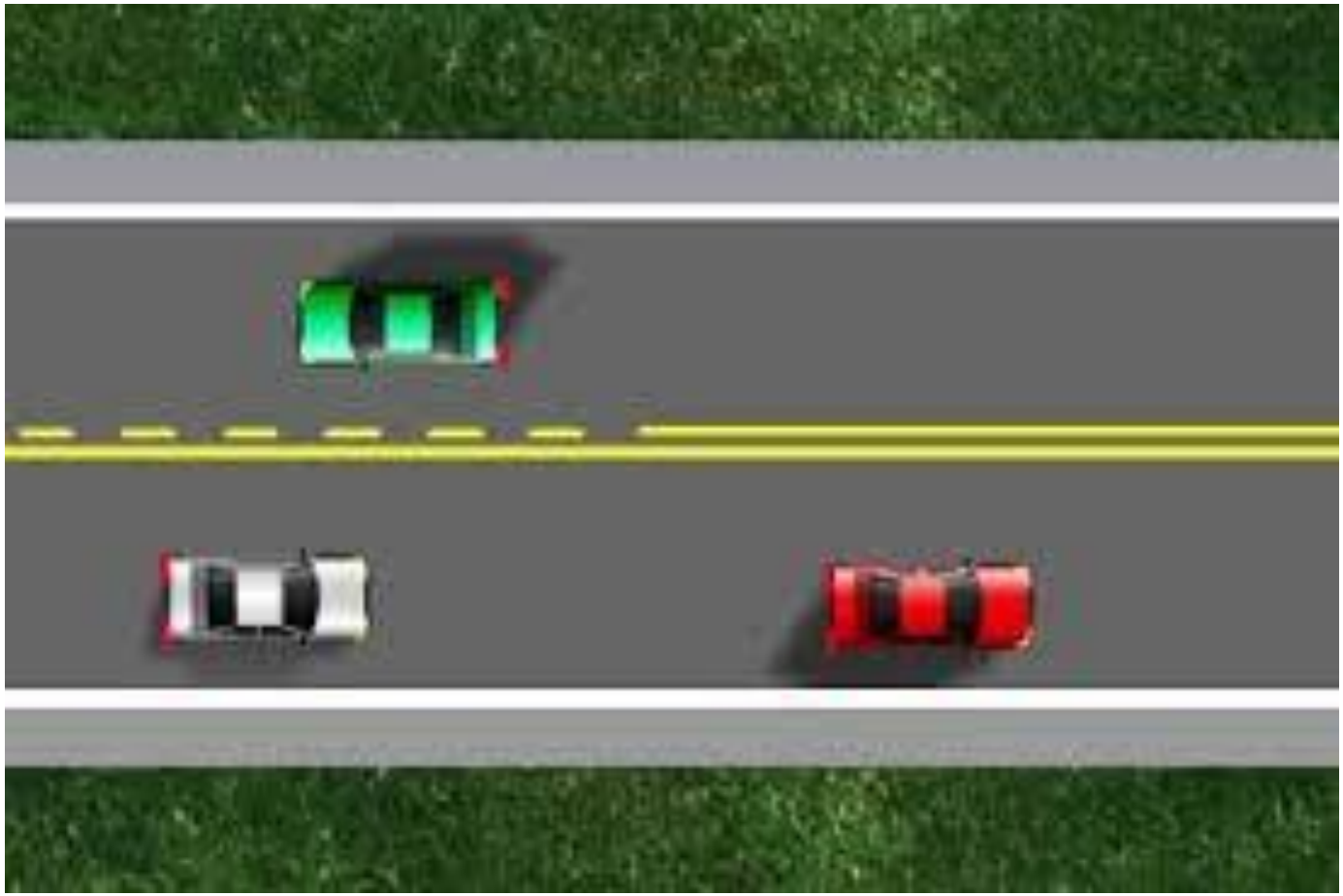

The solid yellow line on your side of the center line means:

A) you are near an intersection,

B) you may pass on the right,

C) You are on a road with two way traffic

D) you must not cross over the yellow line to pass.

E) C&D

You are on a road with two way traffic

you must not cross over the yellow line to pass.

E) C&D.

26.

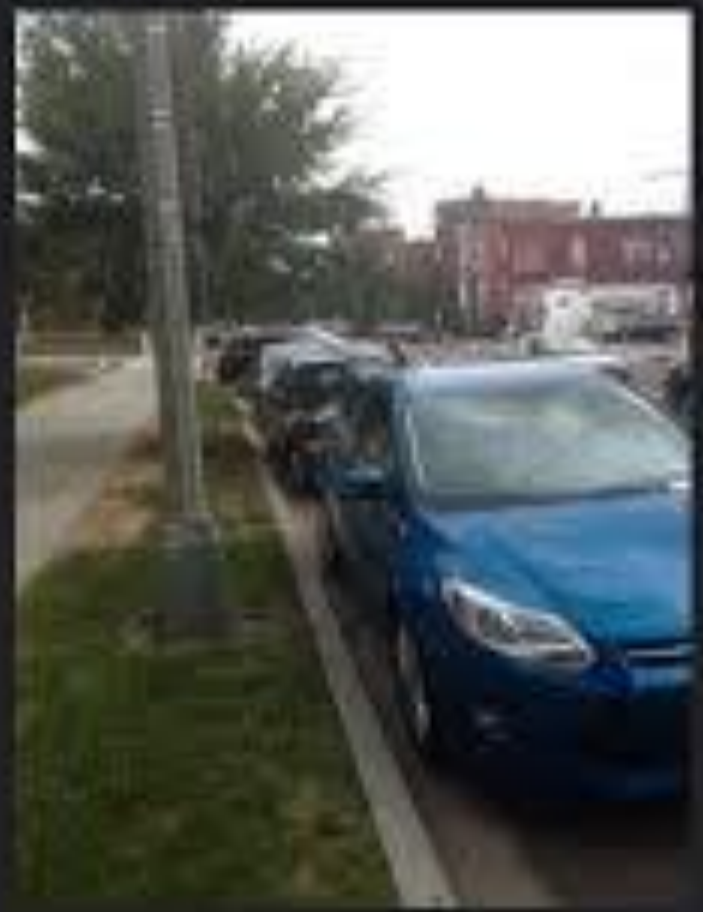

When properly parked parallel to a curb, the wheels on the curb side must be with in _____ inches of the curb.

A) 12

B) 15

C) 16

D) 20

- A) 12

27.

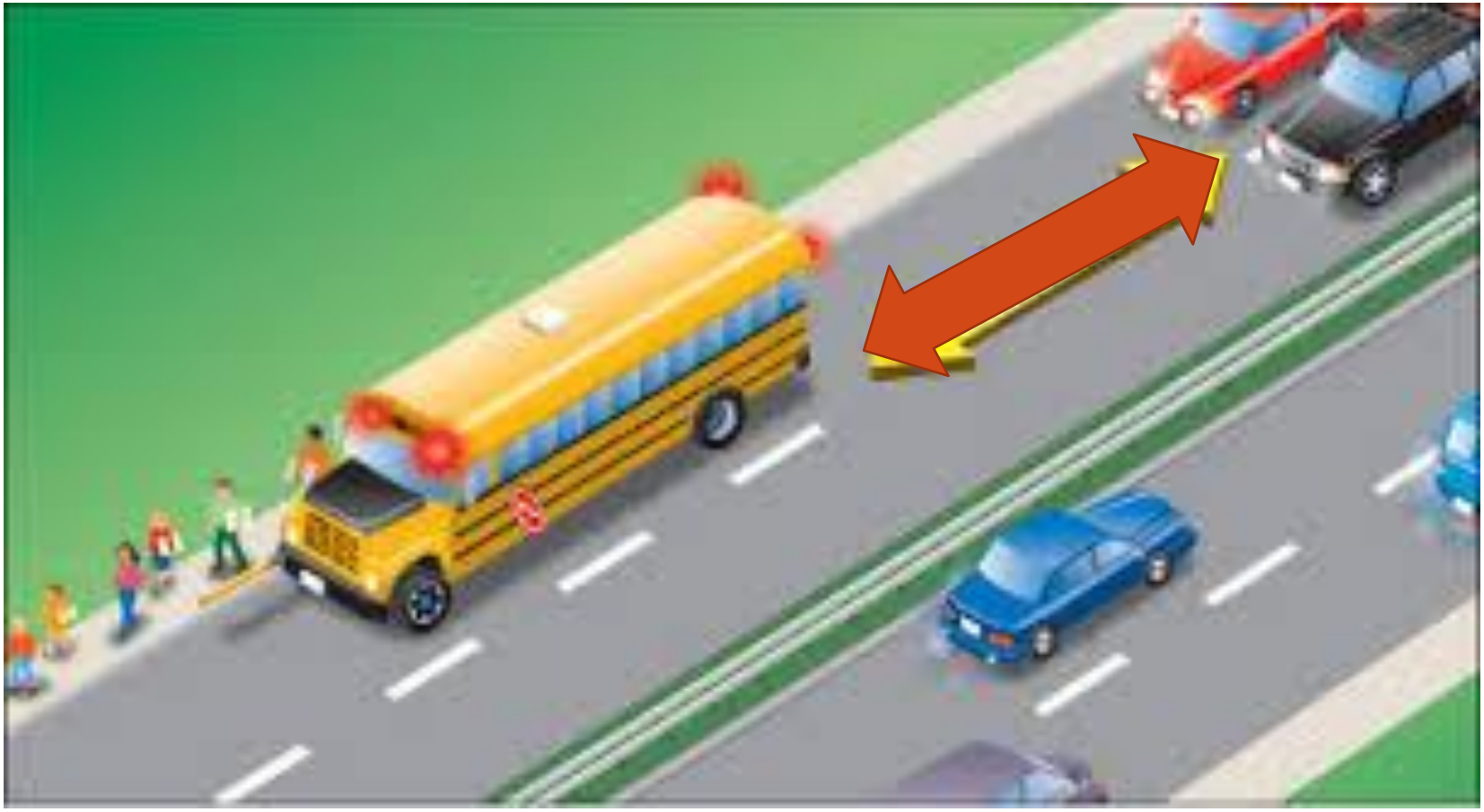

How far back should you stop from a bus that has its stop arm out and red lights flashing and is stopped to pick up school children?

- **A) 20 feet,**
- **B) 30 feet,**
- **C) 50 feet,**
- **D) 60 feet.**

- **A) 20 feet,**

28.

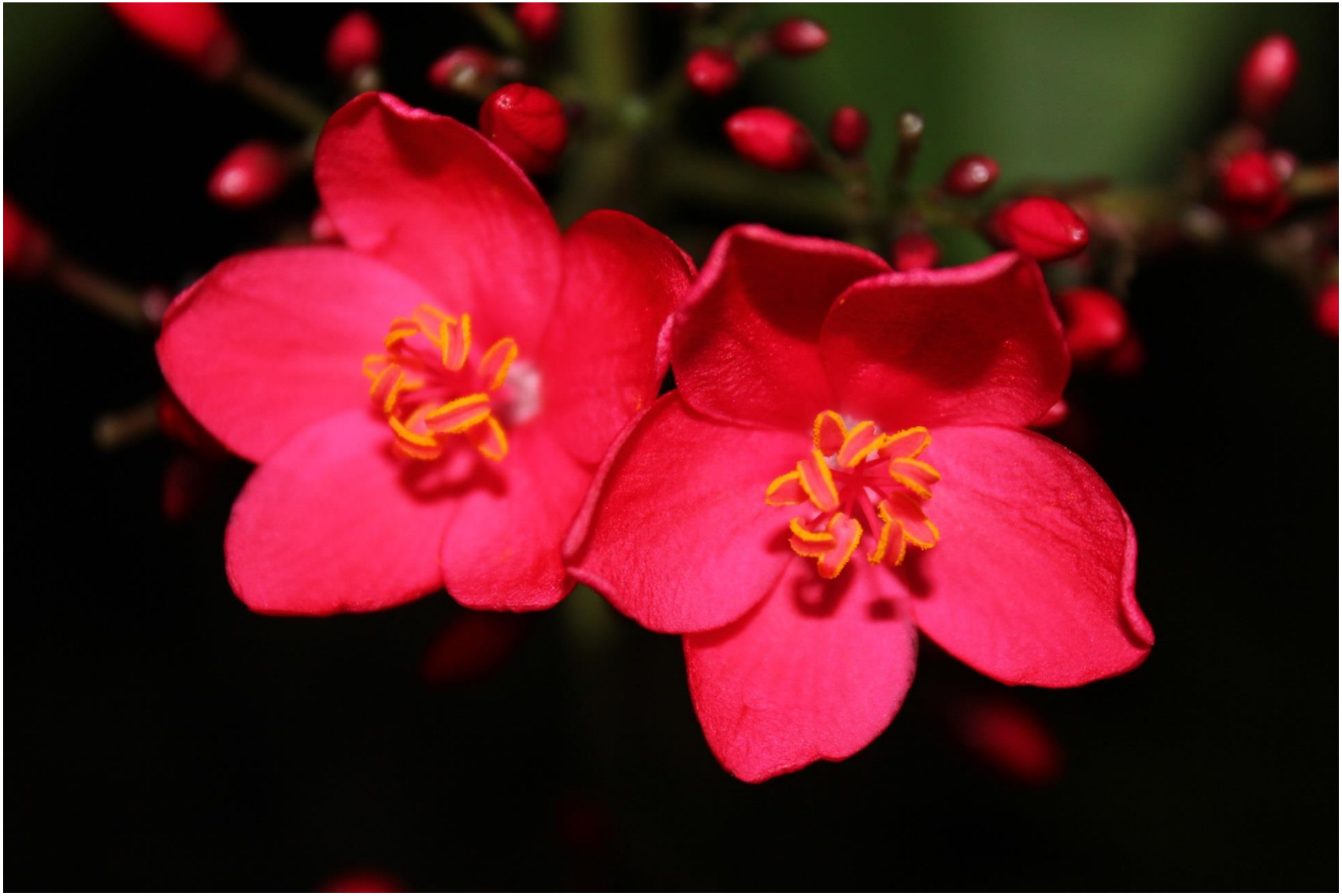

Parent's approval for a license is needed if the person is:

A) **under 15,**

B) **under 18,**

C) **under 16,**

D) **under 21.**

- **B) under 18,**

29.

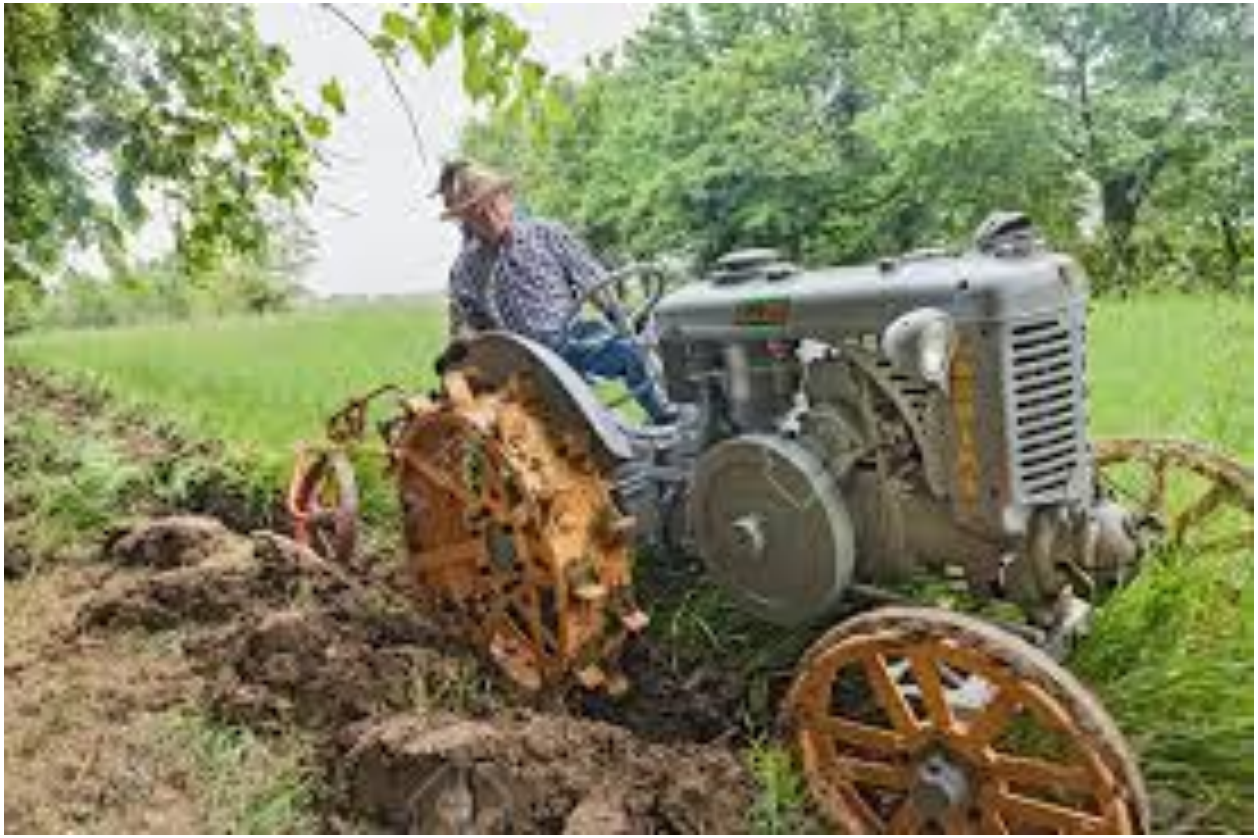

A farm work license is issued to a person:

A) Any 15 or older,

B) a fifteen year old who has completed an approved driver education course who needs the license to help his parents on the farm,

C) who works on a farm,

D) a 16 year old who lives on a farm.

- **B) a fifteen year old who has completed an approved driver education course who needs the license to help his parents on the farm,**

30.

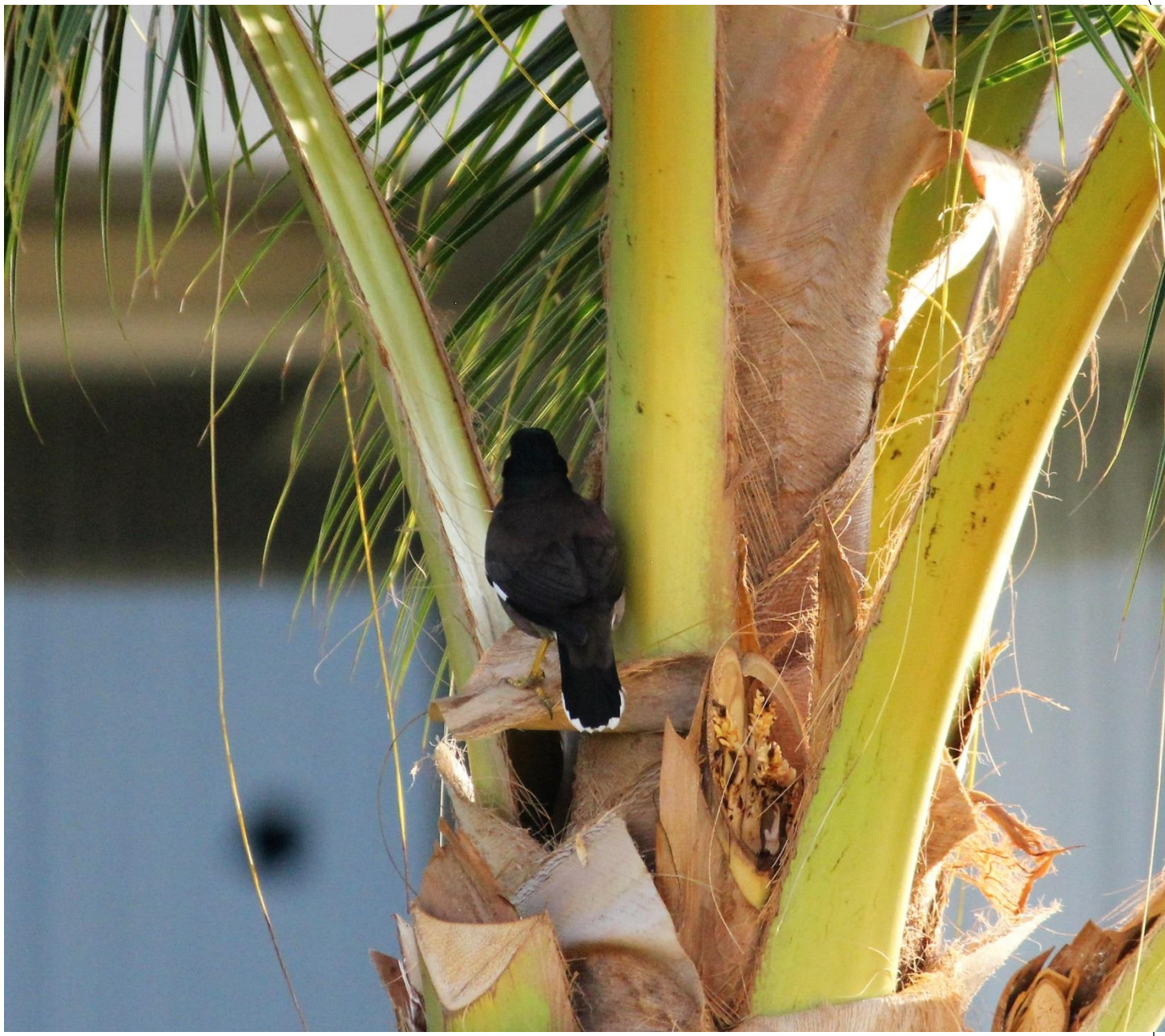

If you are a foreign exchange student, your host sponsors can sign your application for a permit or driver's license.

True or False

False

31. A permit for a class D license is valid for:

A) one year,

B) two years,

C) until you get your license,

D) six months.

- **B) Two years,**

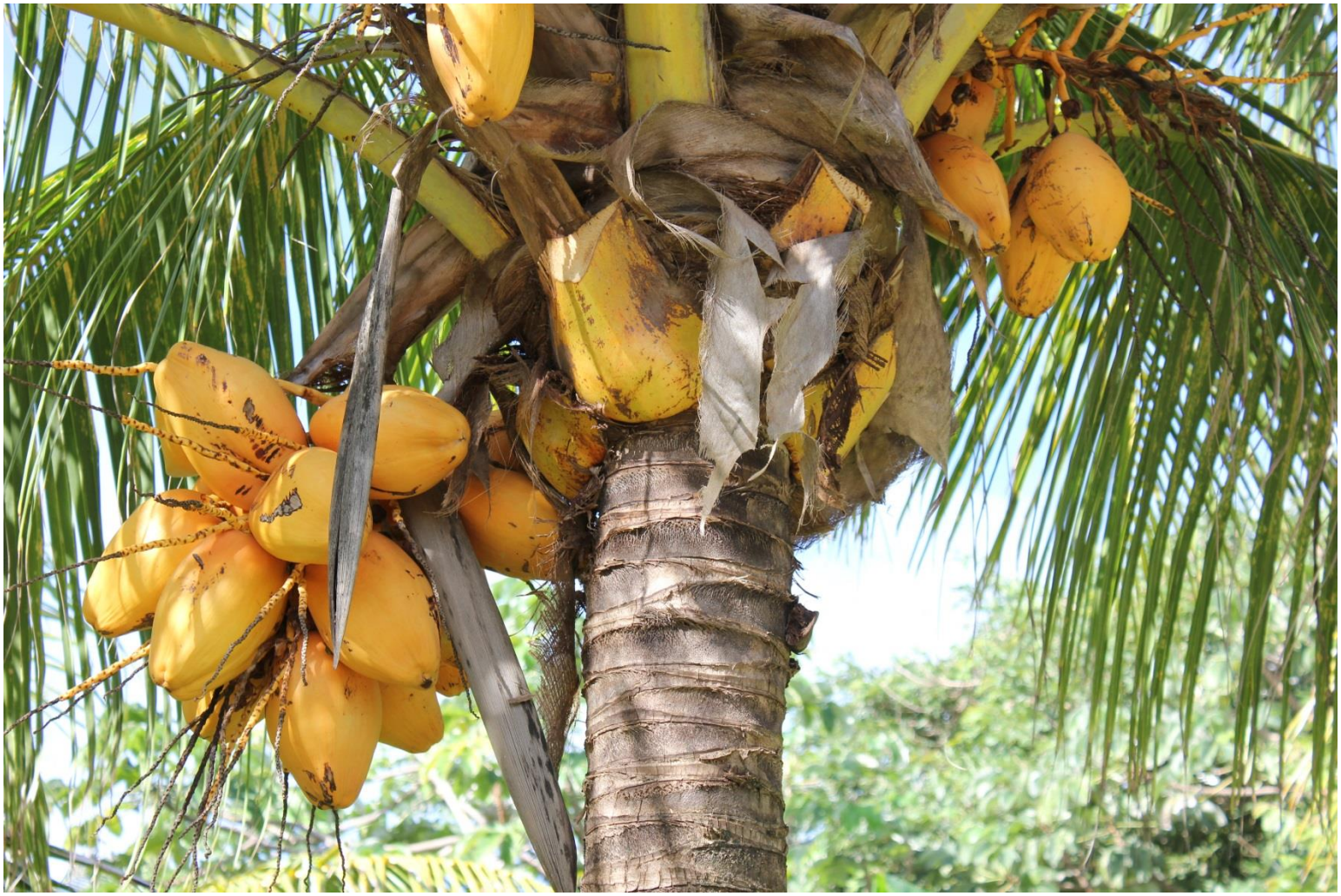

32. Which of the following is a cause of immediate failure while taking the road test.

A) accident,

B) dangerous action,

C) lack of cooperation,

D) a poor left turn, in which the examiner had to help you complete.

E) all of the above

- E) all of the above

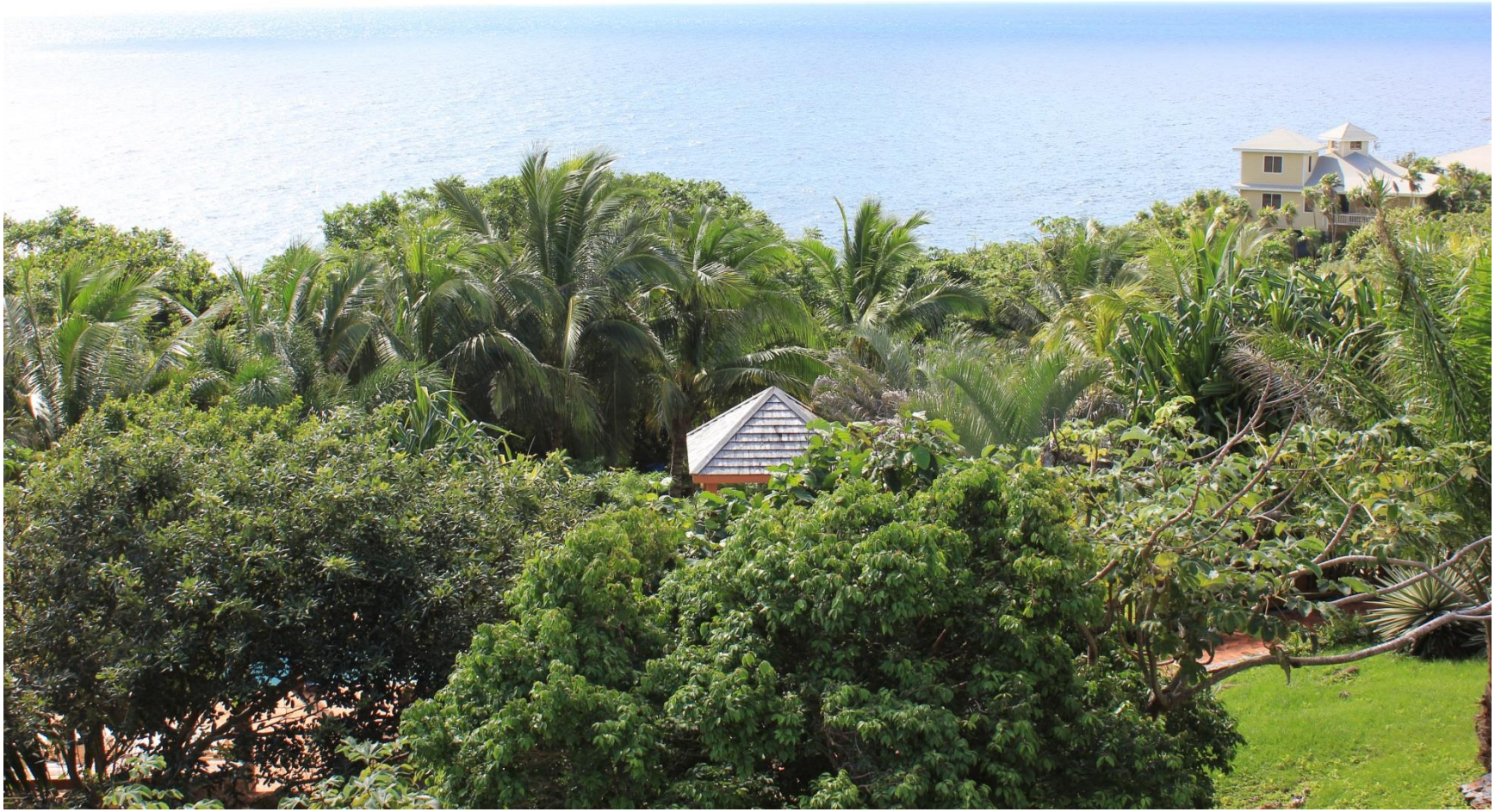

33. A stop sign means:

A) proceed cautiously if you don't see any other cars coming,

B) come to a complete stop,

C) slow down enough to see clearly,

D) slow down enough so that you almost stop.

- **B) come to a complete stop,**

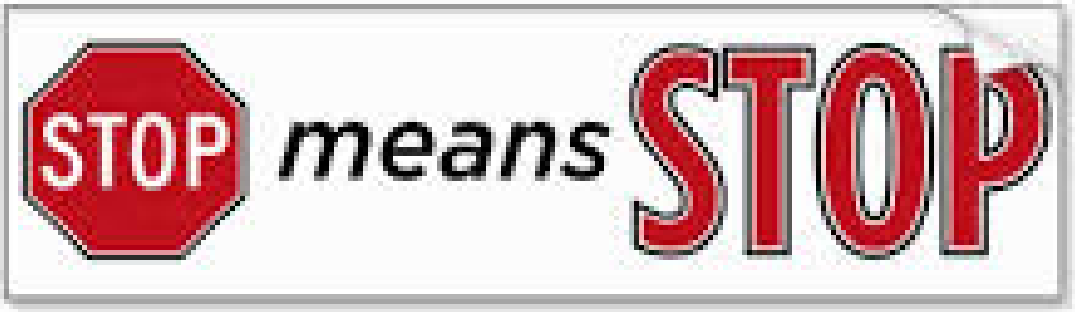

34. High-Occupancy Vehicle Lanes are for:

A. Vehicles carrying 2 or more people

B) Motorcycles

C) Buses

D) All of the above

D. All of the above

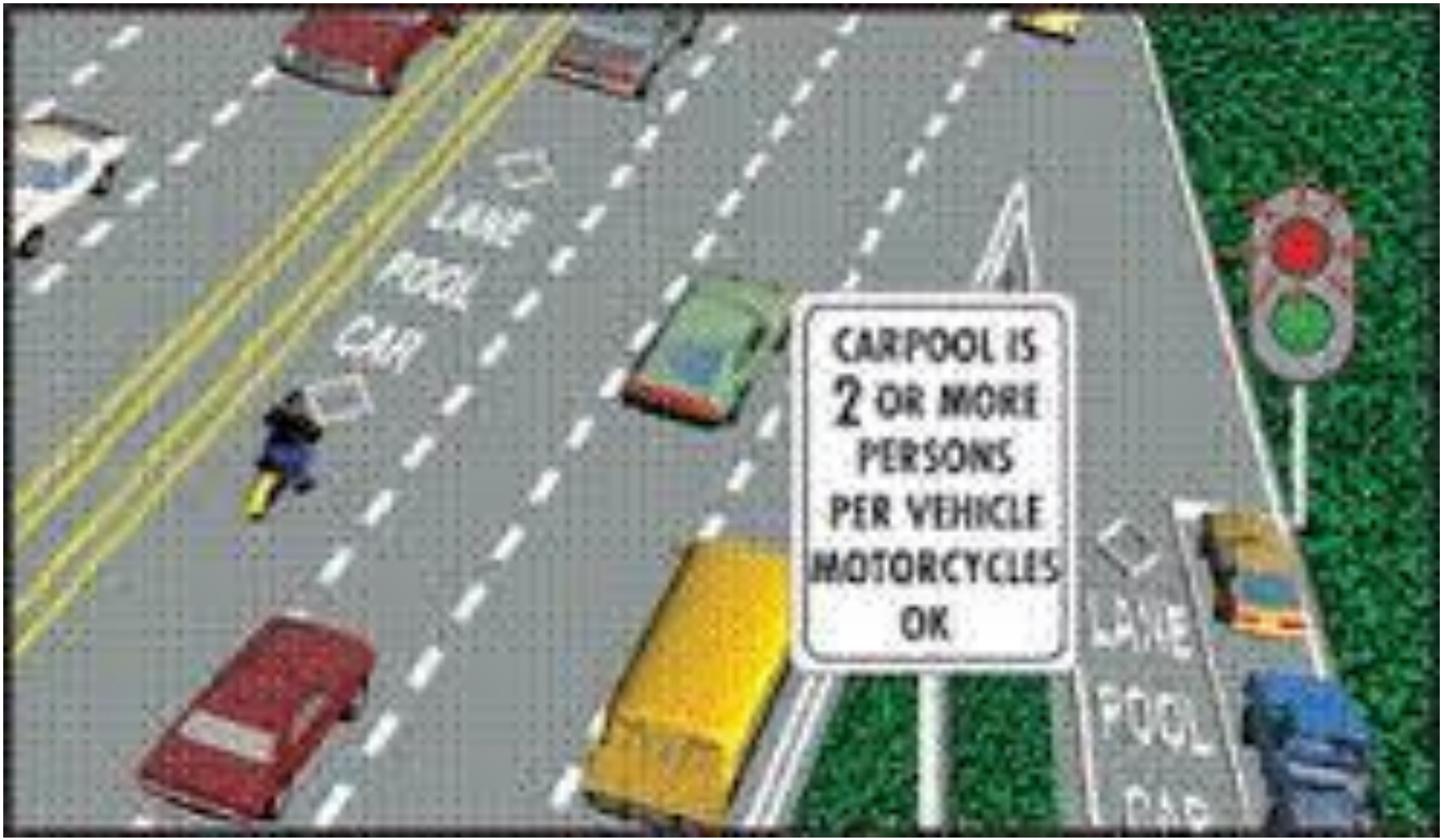

35. The key to sobering up is

A) coffee,

B) time,

C) fresh air,

D) cold shower

E) All of the above

- **B) time,**

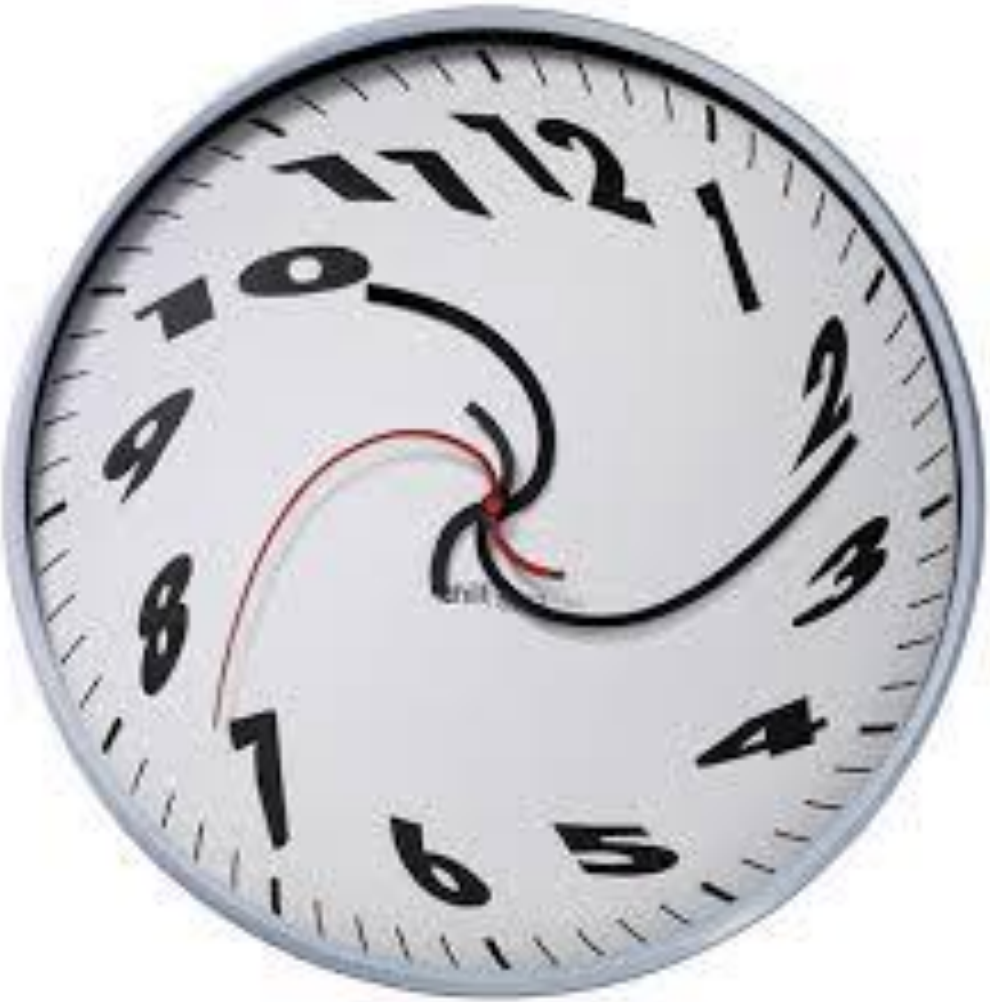

36. You are about to turn at an intersection and a pedestrian is in the crosswalk, who should have the right-of-way?

A) the pedestrian must yield the right of way,

B) the driver must stop and yield the right of way to the pedestrian,

C) traffic signals establish the right of way,

D) either you or the pedestrian have the right of way.

- **B) the driver must stop and yield the right of way to the pedestrian,**

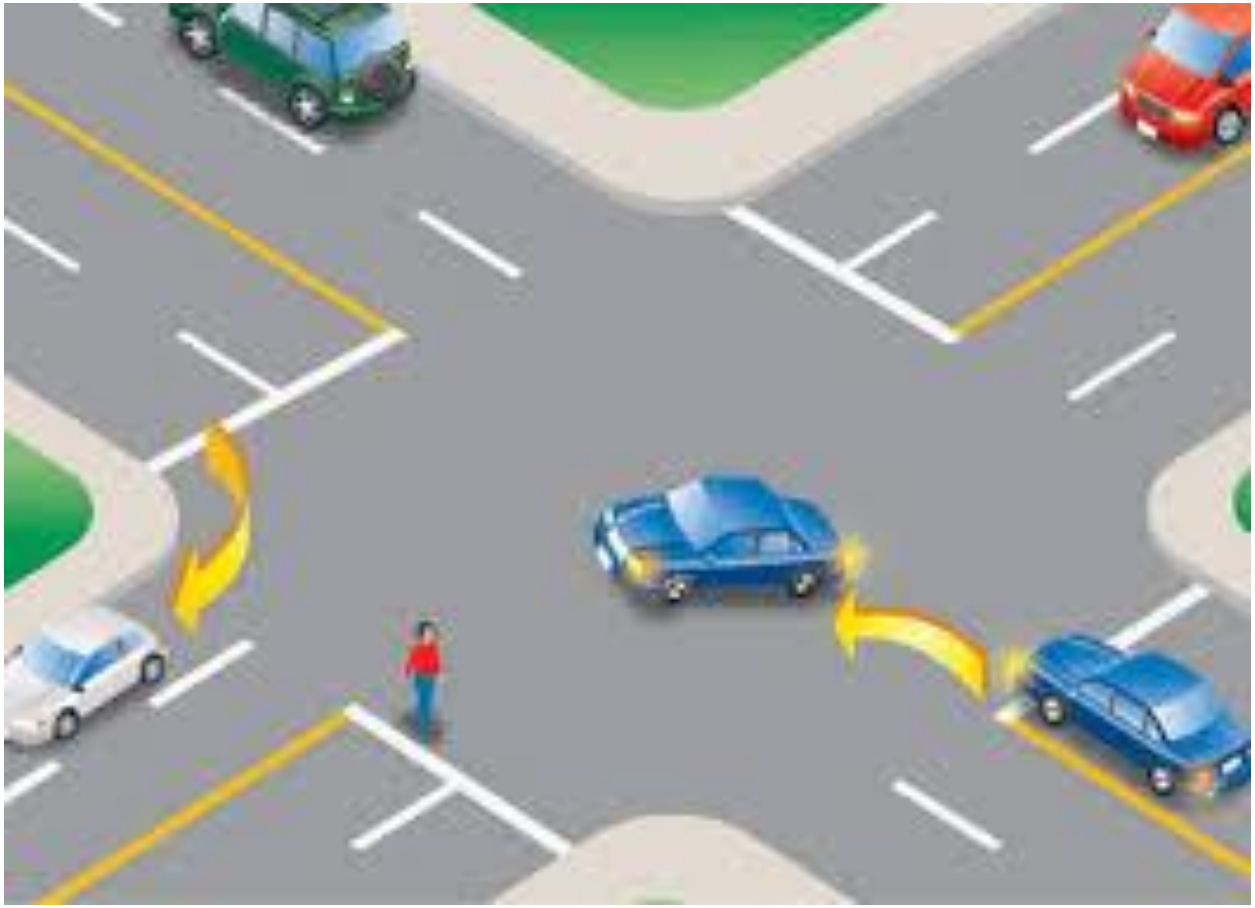

37. When two vehicles approach an uncontrolled intersection at approximately the same time,

A) the driver on the left must yield to the vehicle on right of way,

B) both drivers must come to a stop before proceeding, as neither has the right of way,

C) the driver on the left has the right of way,

D) the driver making the left turn has the right of way.

- A) the driver on the left must yield to the vehicle on the right

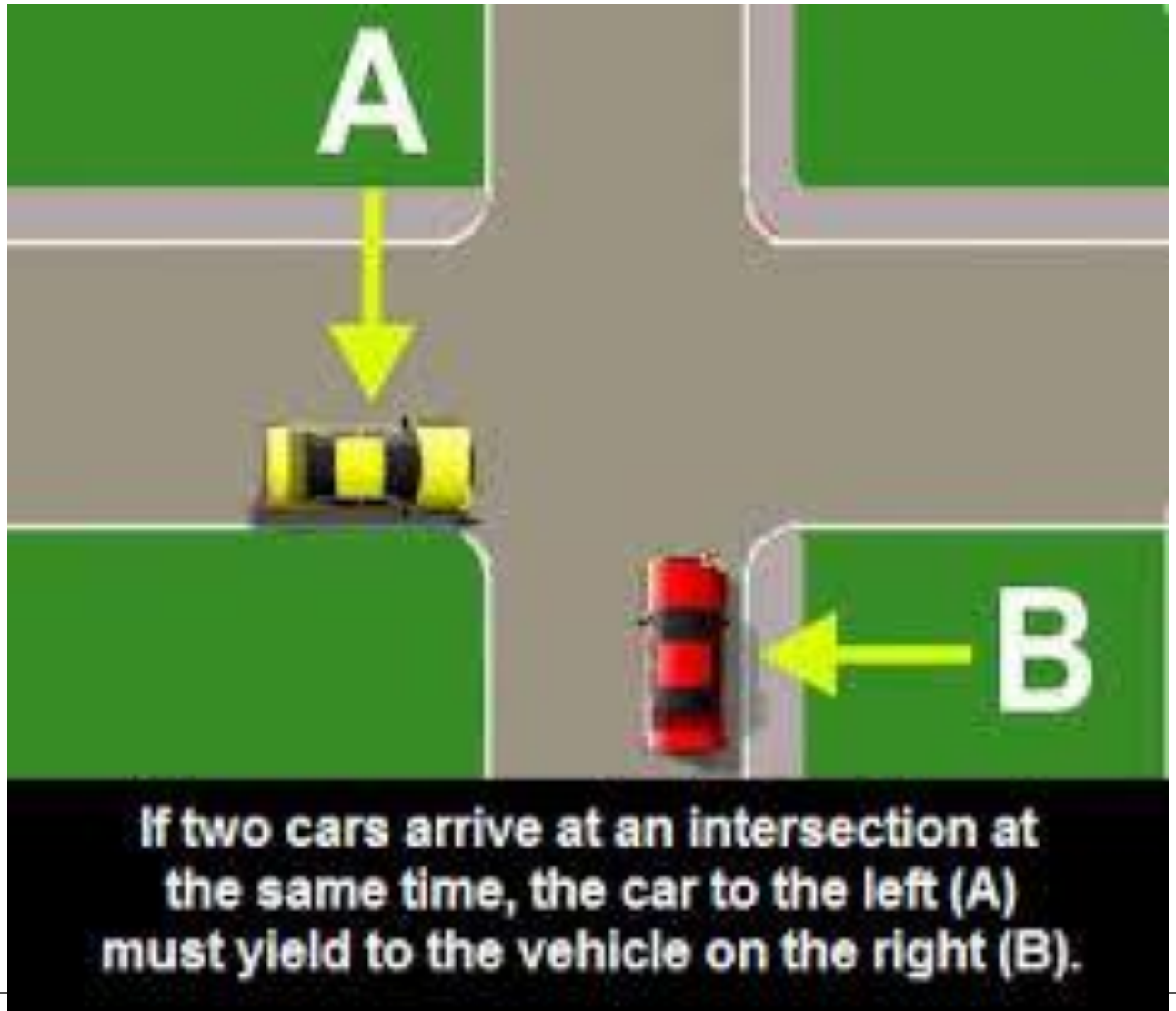

38. When a car runs off the pavement while going at high speed, the driver should

A) quickly turn wheels back onto pavement,

B) jam on the brakes and turn wheels to return to the pavement,

C) Ease off the accelerator, stay on the shoulder and gradually slow down.

A) **Ease off the accelerator, stay on the shoulder and gradually slow down.**

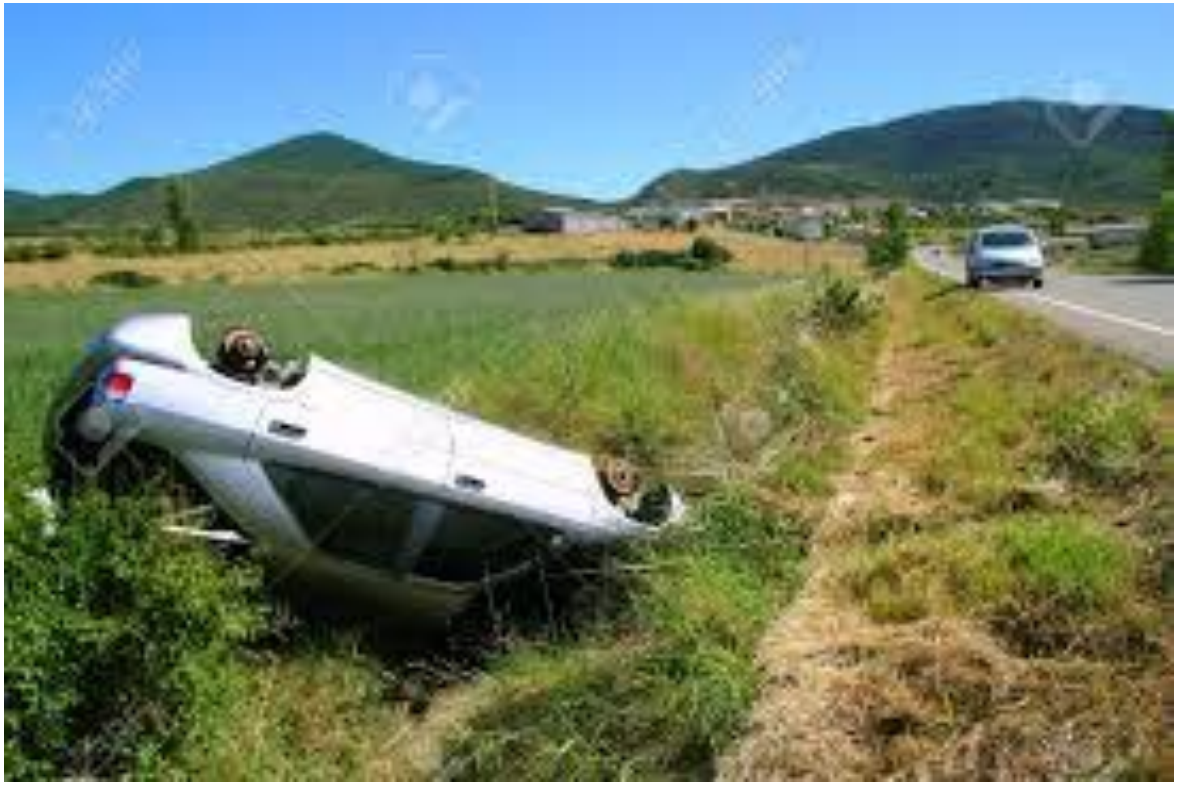

39. You may not pass within how many feet of any underpass or tunnel?

A) 1000,

B) 500,

C) 100,

D) 200.

C) 100,

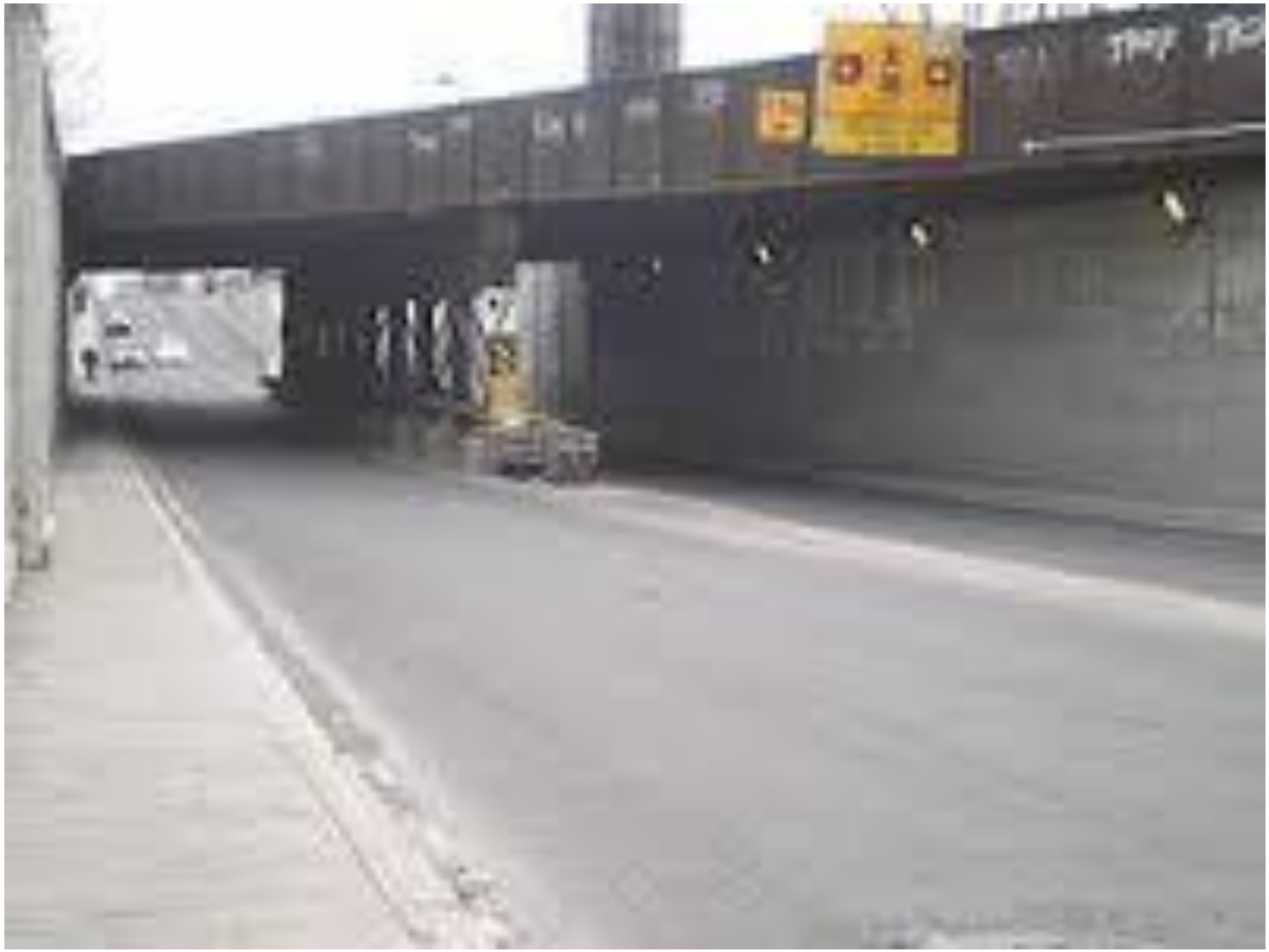

40. When approaching a “T ” intersection you must prepare to:

A) Turn right only

B) Turn left only

C) Turn either right or left

D) non of the above.

- C) Turn either right or left

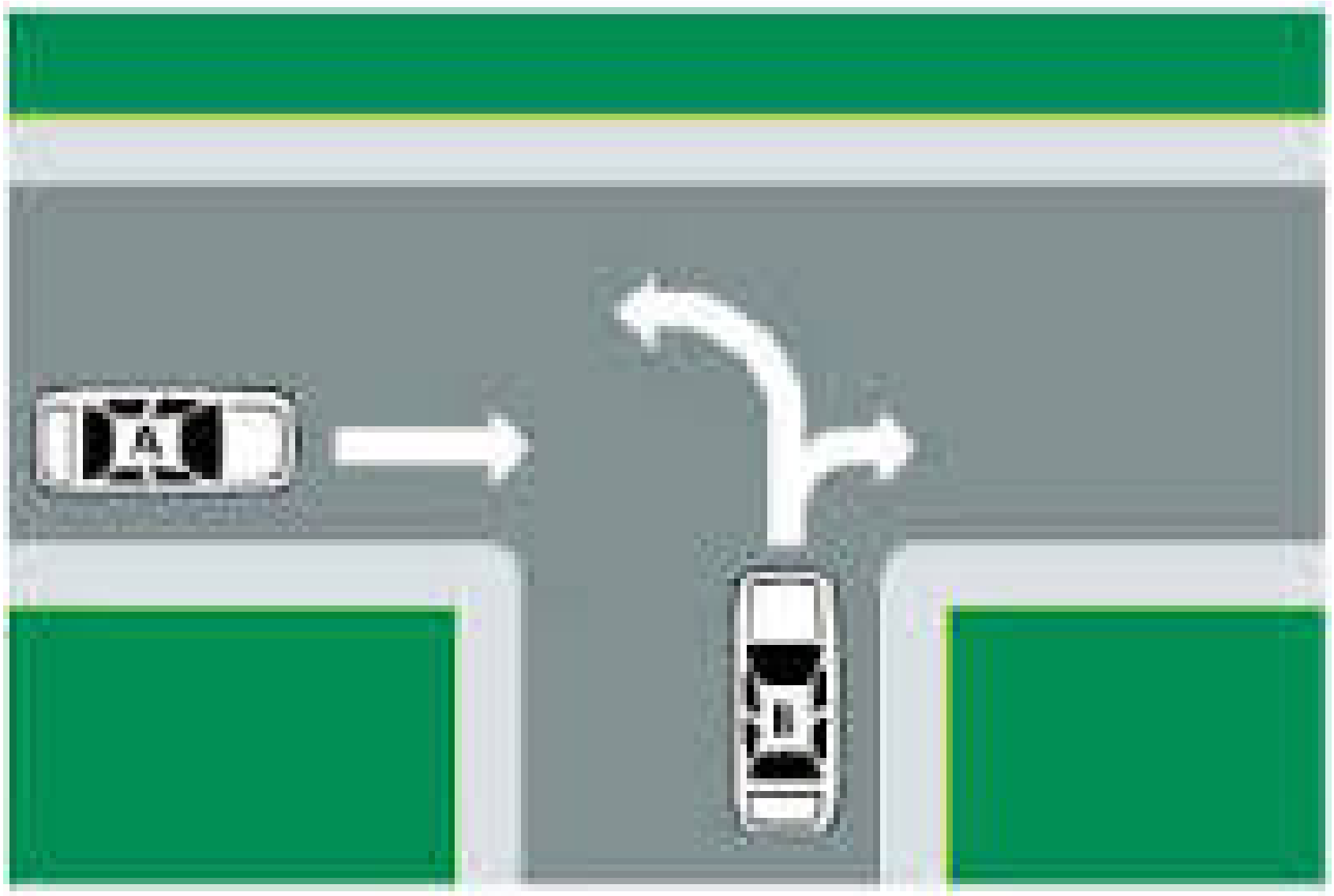

41 .Traffic signs are coded by

A) color,

B) shape,

C) message or symbol,

D) all of the above.

- D) all of the above.

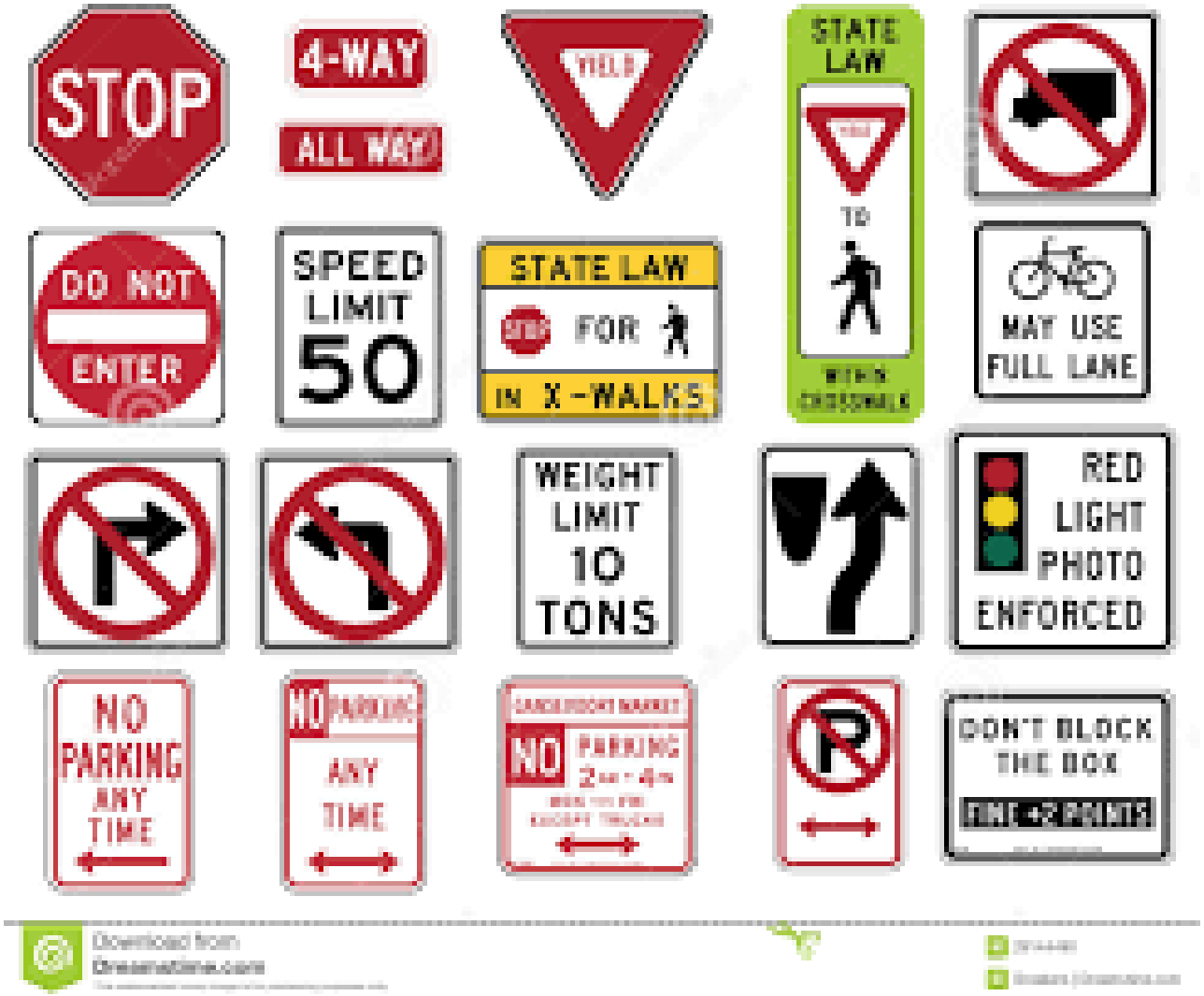

42. It is possible to be killed in a crash when traveling at speeds as low as 12 mph.

- **T or F**

- **True**

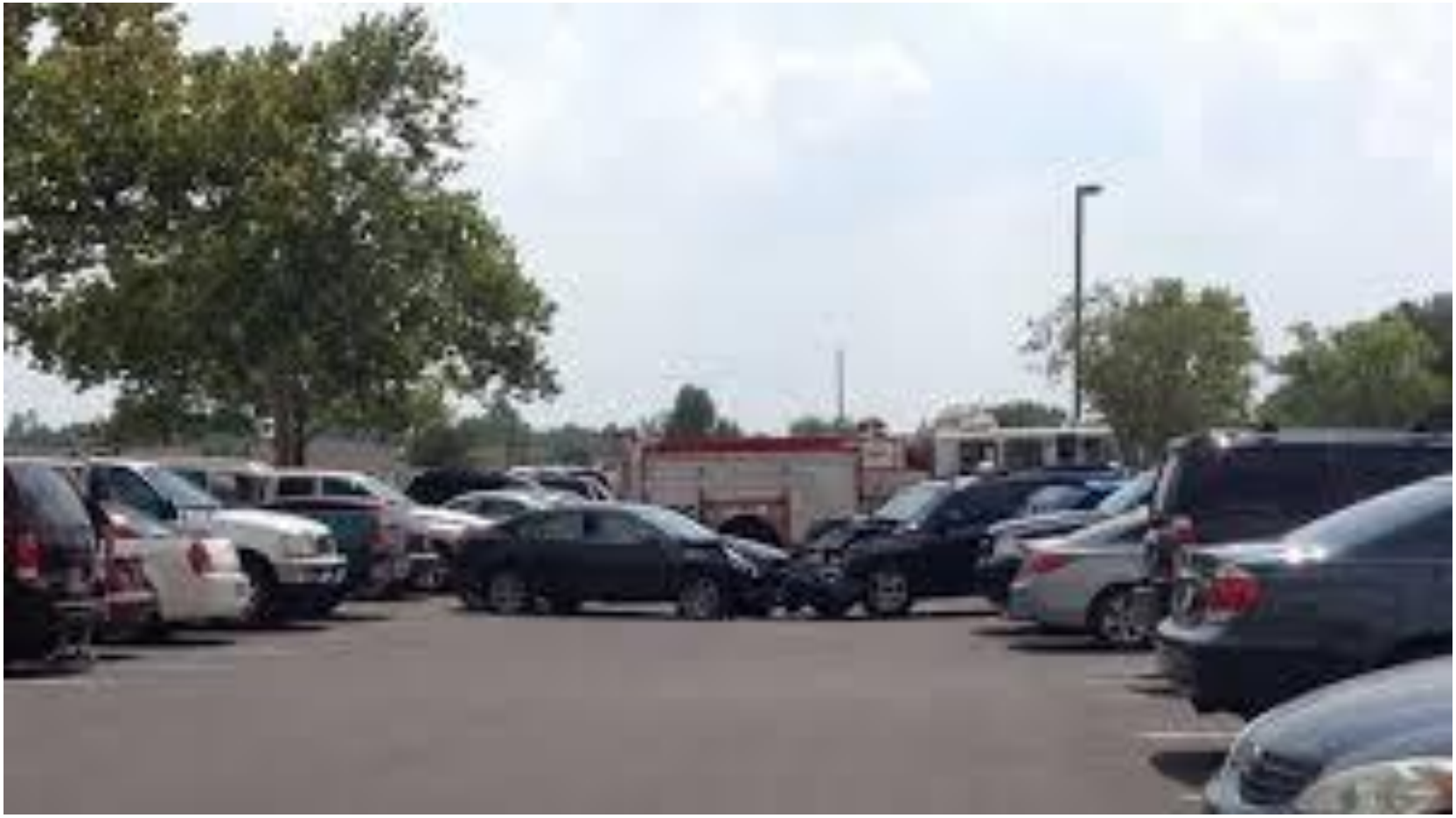

43.

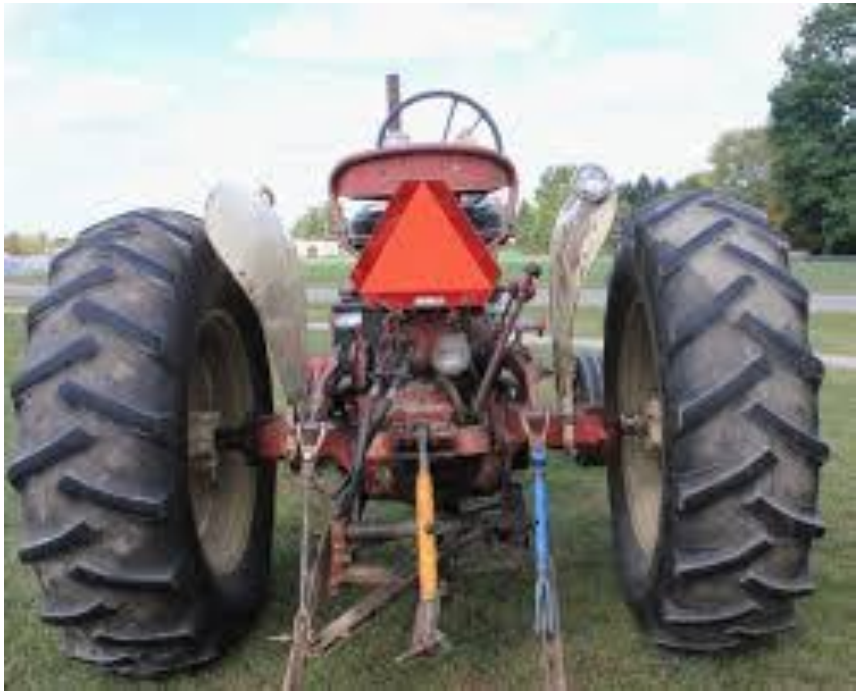

A slow moving vehicle sign must be on all vehicles that travel at a maximum speed of

A) 35 mph,

B) 40 mph,

C) 30 mph,

D) 15 mph.

- C) 30 mph,

- 30 mph or less
- Farm implements and horse-drawn vehicles
- Reduce your speed and prepare to change lanes

44.

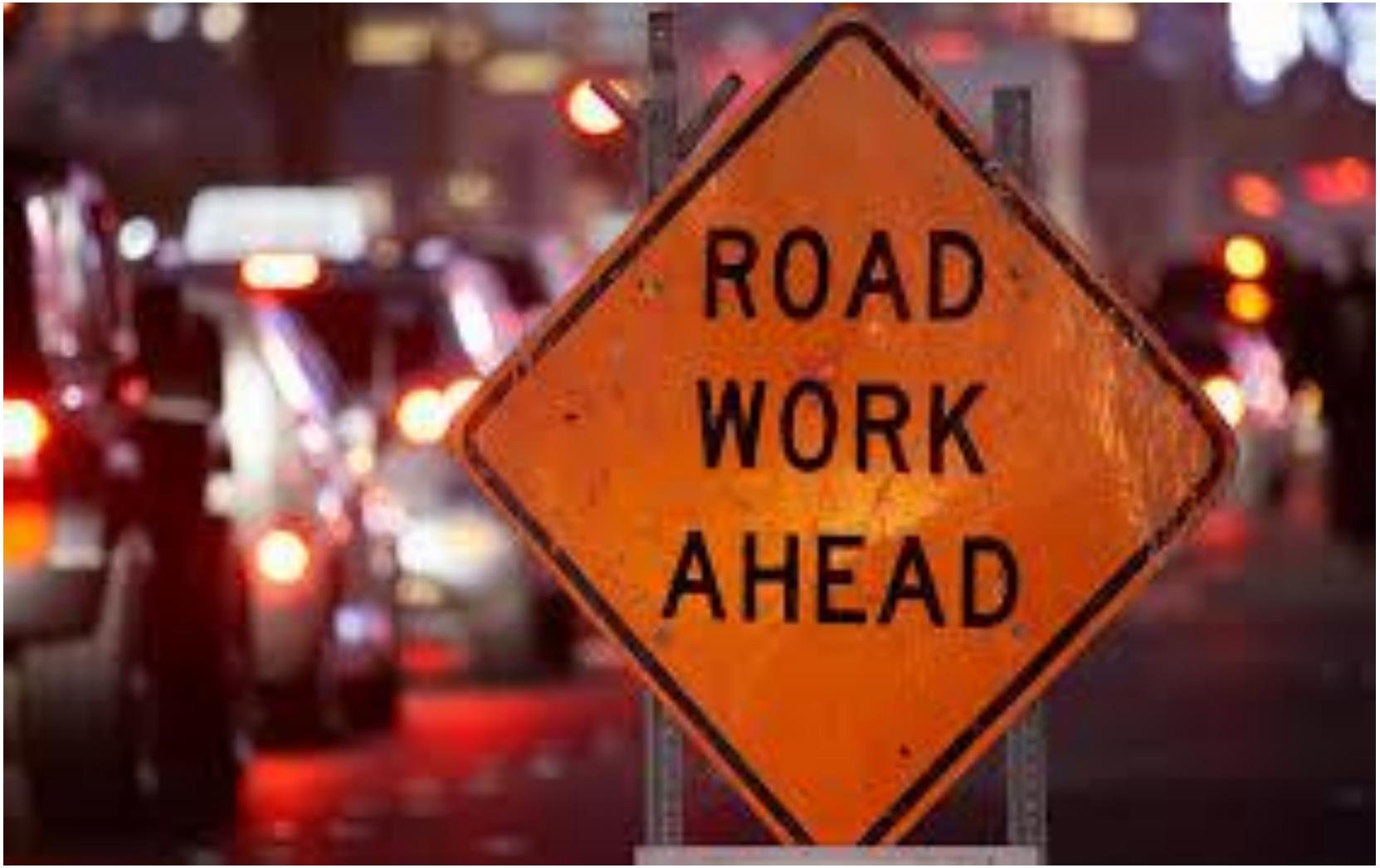

The only warning signs that are orange and black are:

A) **construction warning signs,**

B) **curve sign,**

C) **railroad warning signs,**

D) **slow moving vehicle signs.**

- **A) construction warning signs**,

45.

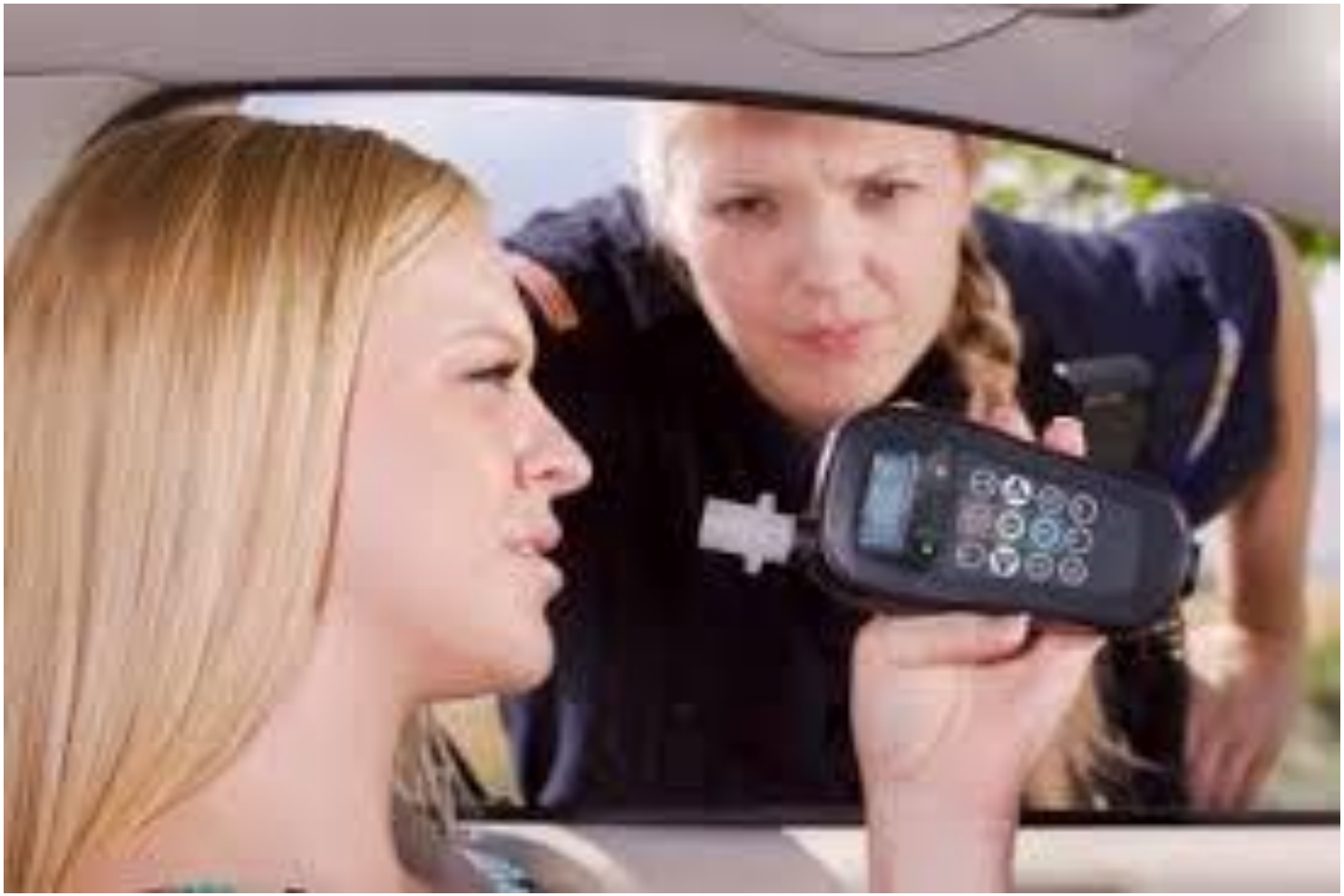

“Implied consent” means that when a driver applies for a license he:

A) automatically gives his consent for a chemical test if suspected of driving while under the influence,

B) consents to taking a road and written test,

C) implies that he is qualified to drive,

D) implies that he will not drink and drive.

- A) automatically gives his consent for a chemical test if suspected of driving while under the influence,

46.

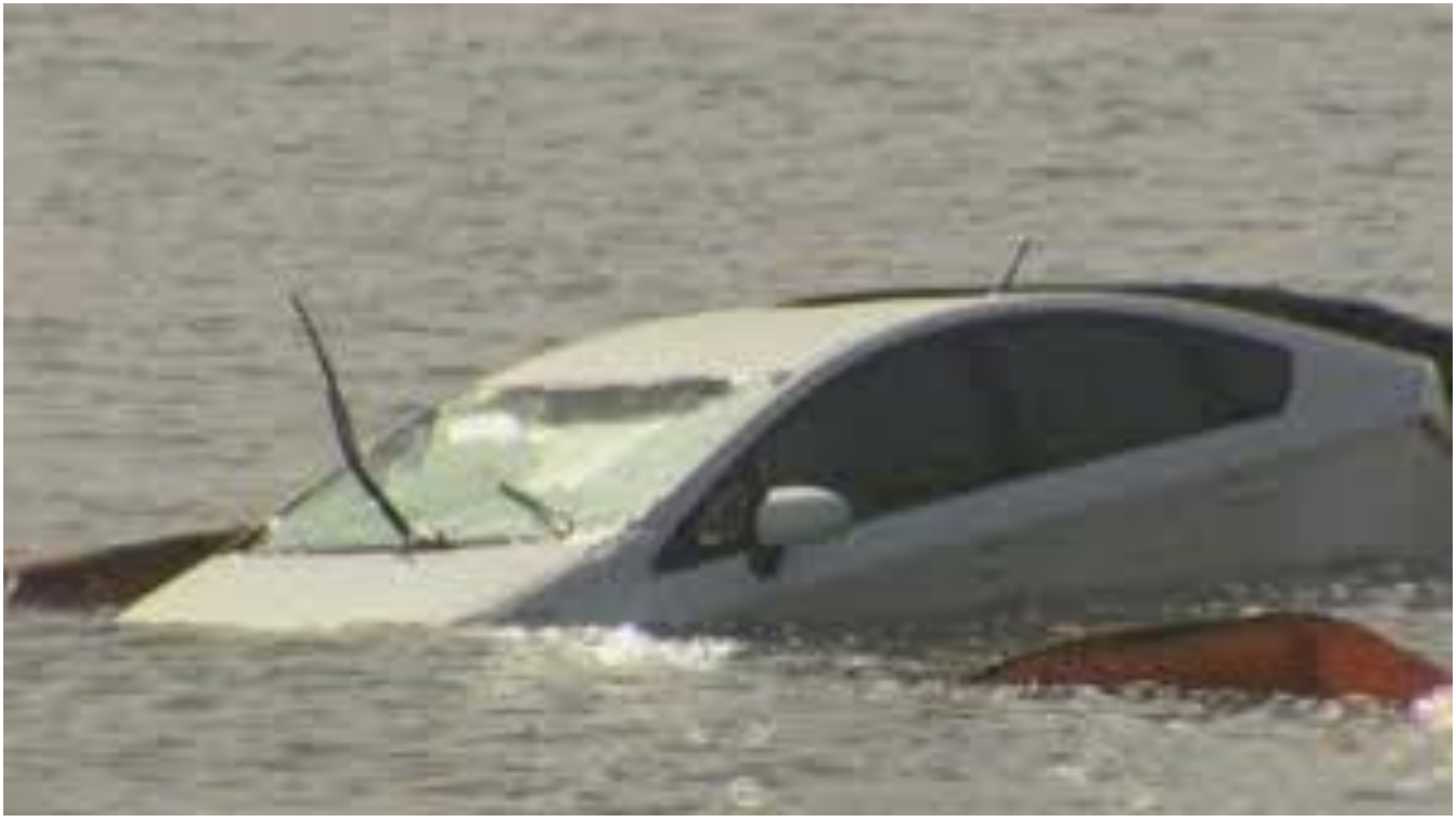

Most vehicles will float on the surface of water for:

A) 10 seconds or less

B) 30-60 seconds

C) 5 minutes

D) Most newer vehicle will float

- **B) 30-60 seconds**

47.

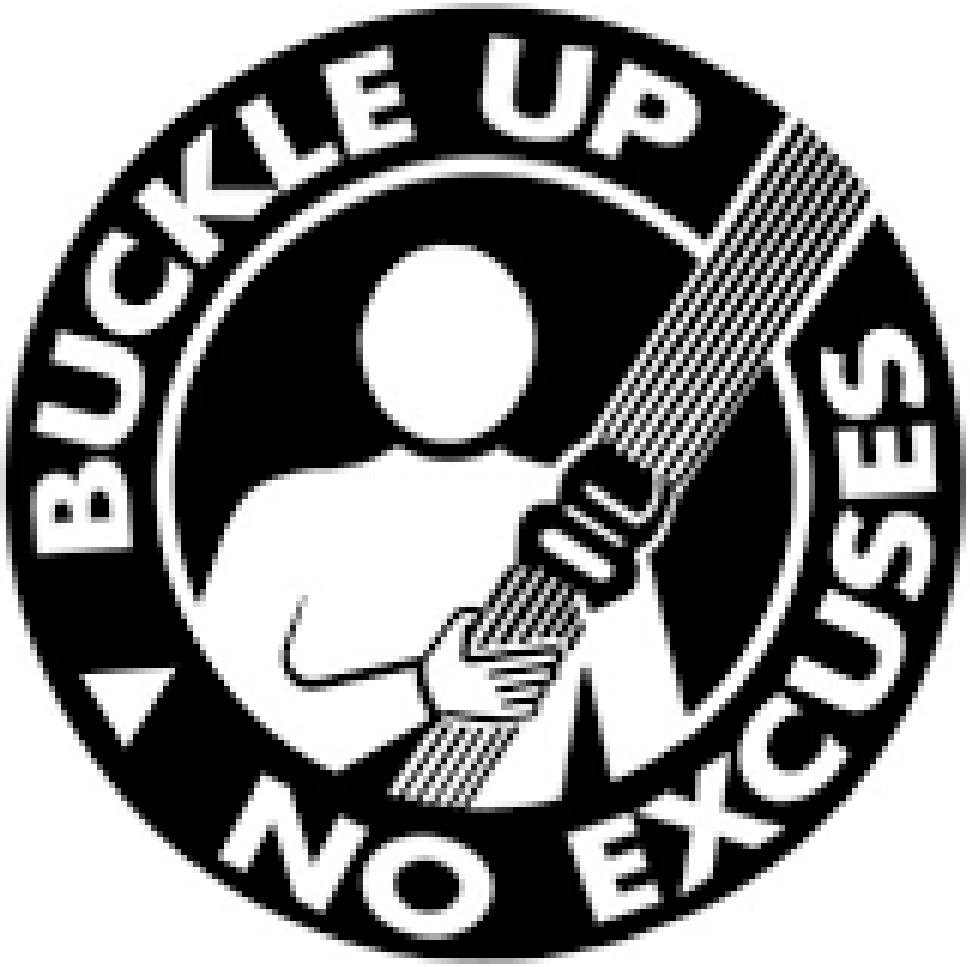

Seat belts must be worn

A) on all trips both long and short,

B) only when driving over 20 mph,

C) only when driving on rural highways or freeways,

D) only where traffic is congested.

- A) on all trips both long and short

48.

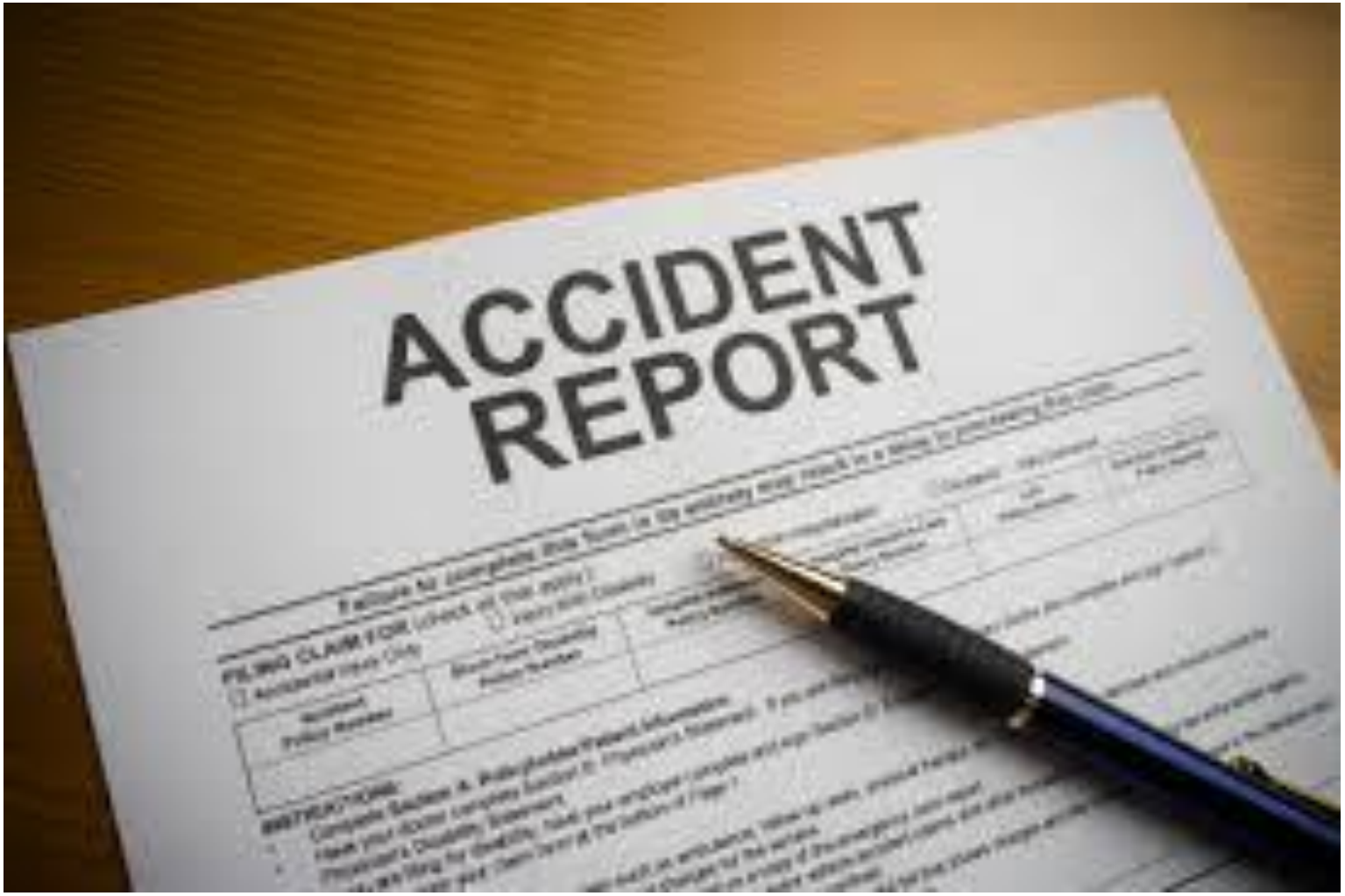

Who is required to make a written report to the Minnesota Commissioner of Public Safety in an accident in which there is someone killed or injured or property damage of $1,000 or more?

A) the driver of each vehicle involved in the accident,

B) only the driver who caused the accident,

C) every person in every vehicle involved,

D) only the officer who investigates the accident.

- **A) the driver of each vehicle involved in the accident,**

49.

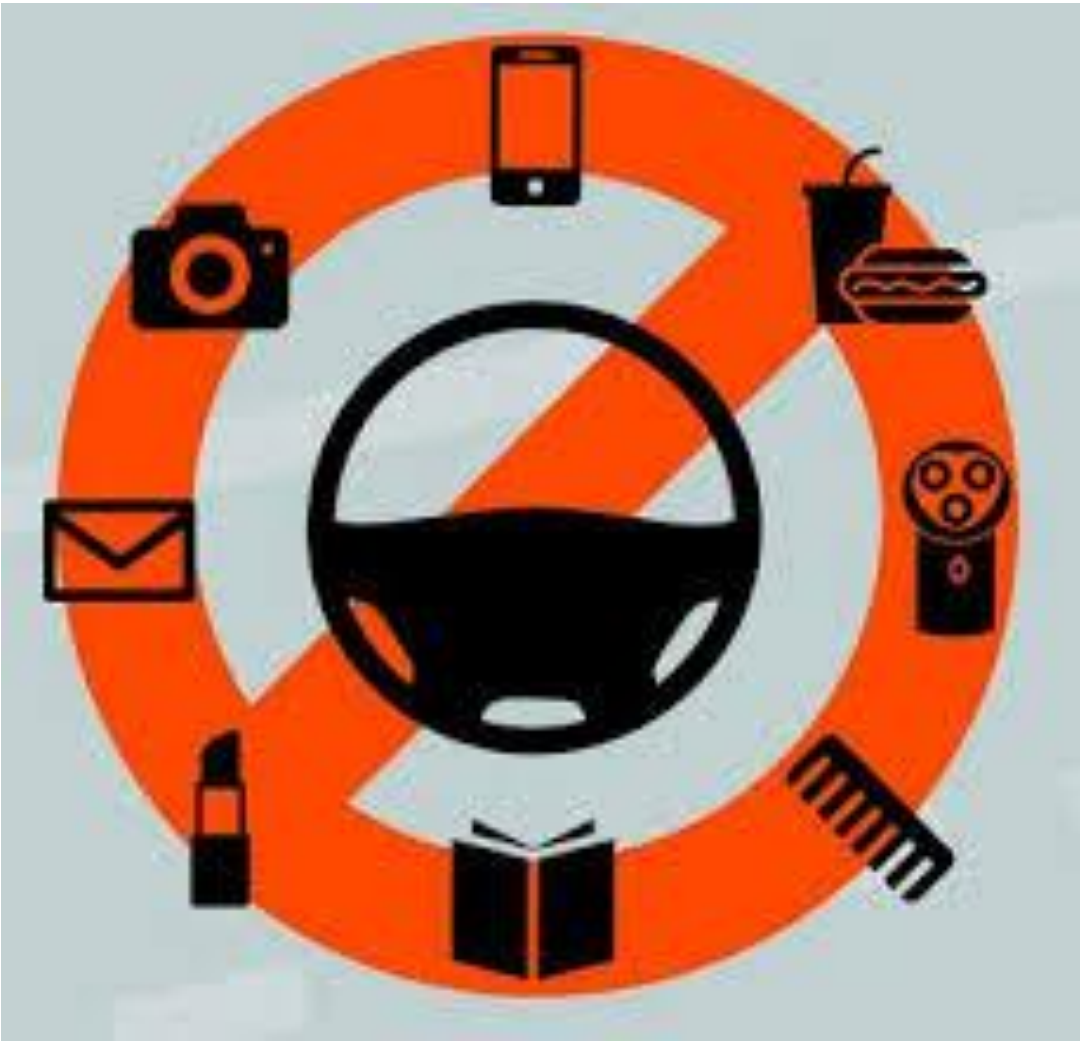

The most frequent cited cause of multiple-vehicle crashes among driver's up to the age of 64 is:

A) Alcohol usage

B) Distracted driving

C) Disobeying speed limits

D) Falling asleep at the wheel

- **B) Distracted driving**

50.

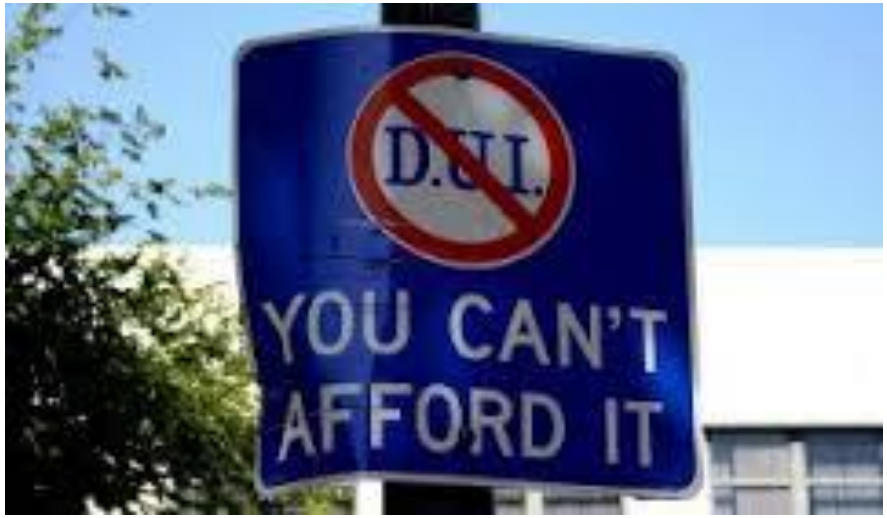

If you are convicted of driving while under the influence, your first conviction could result in

A) revocation of driver license for not less than 90 day

B) up to 90 days in jail,

C) a fine of not more than $1000,

D) all of the above,

E) none of the these.

D) all of the above,

A) revocation of driver license for not less than 90 days, 30 if you plead guilty

B) up to 90 days in jail,

C) a fine of not more than $1000,

No work permit until 15 day waiting period has passed

51.

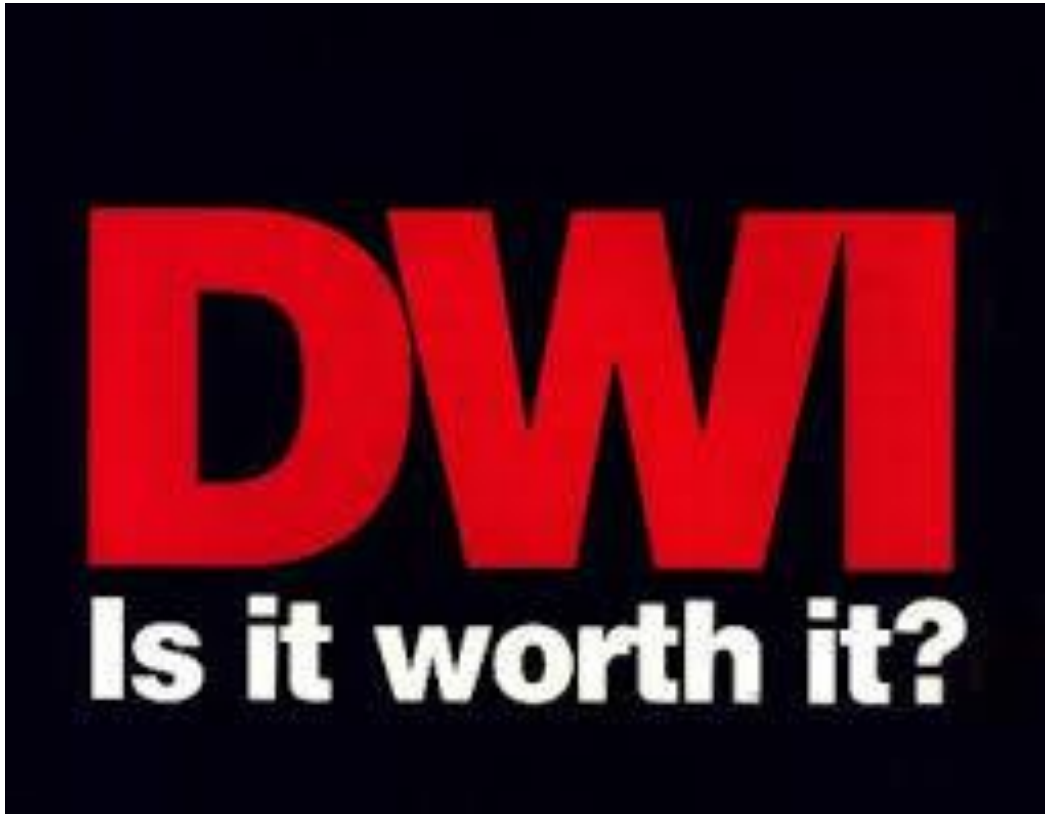

If you are convicted of driving while under the influence and plead guilty your license will be revoked for:

A) 90 days
B) 30 days
C) 60 days

B) 30 days

The revocation goes from not less than 90 days to 30 days

52.

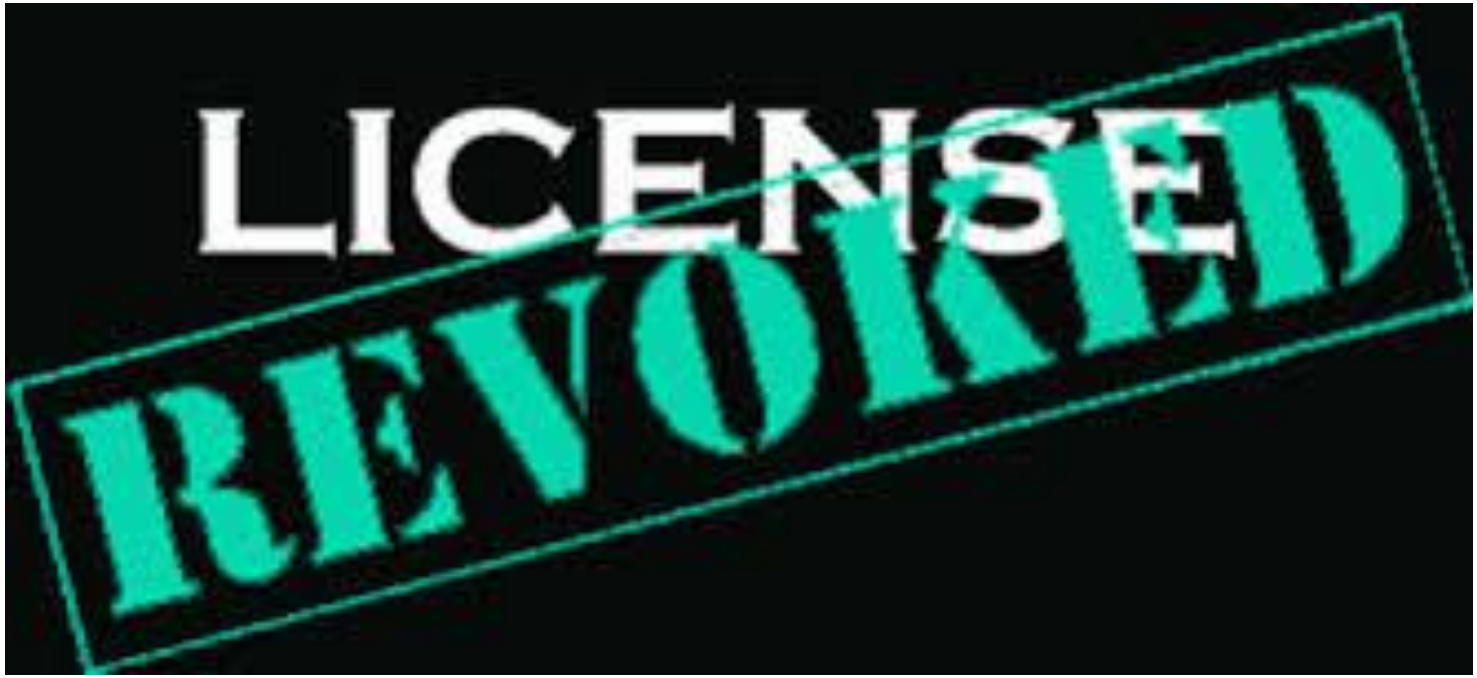

Which of the following can cause revocation:

A) Convicted of manslaughter resulting from the operation of a motor vehicle,

B) gave false information on the driver license application,

C) convicted of driving while under the influence,

D) A & C,.

- D) A & C
- A) Convicted of manslaughter resulting from the operation of a motor vehicle,
- C) convicted of driving while under the influence,

53.

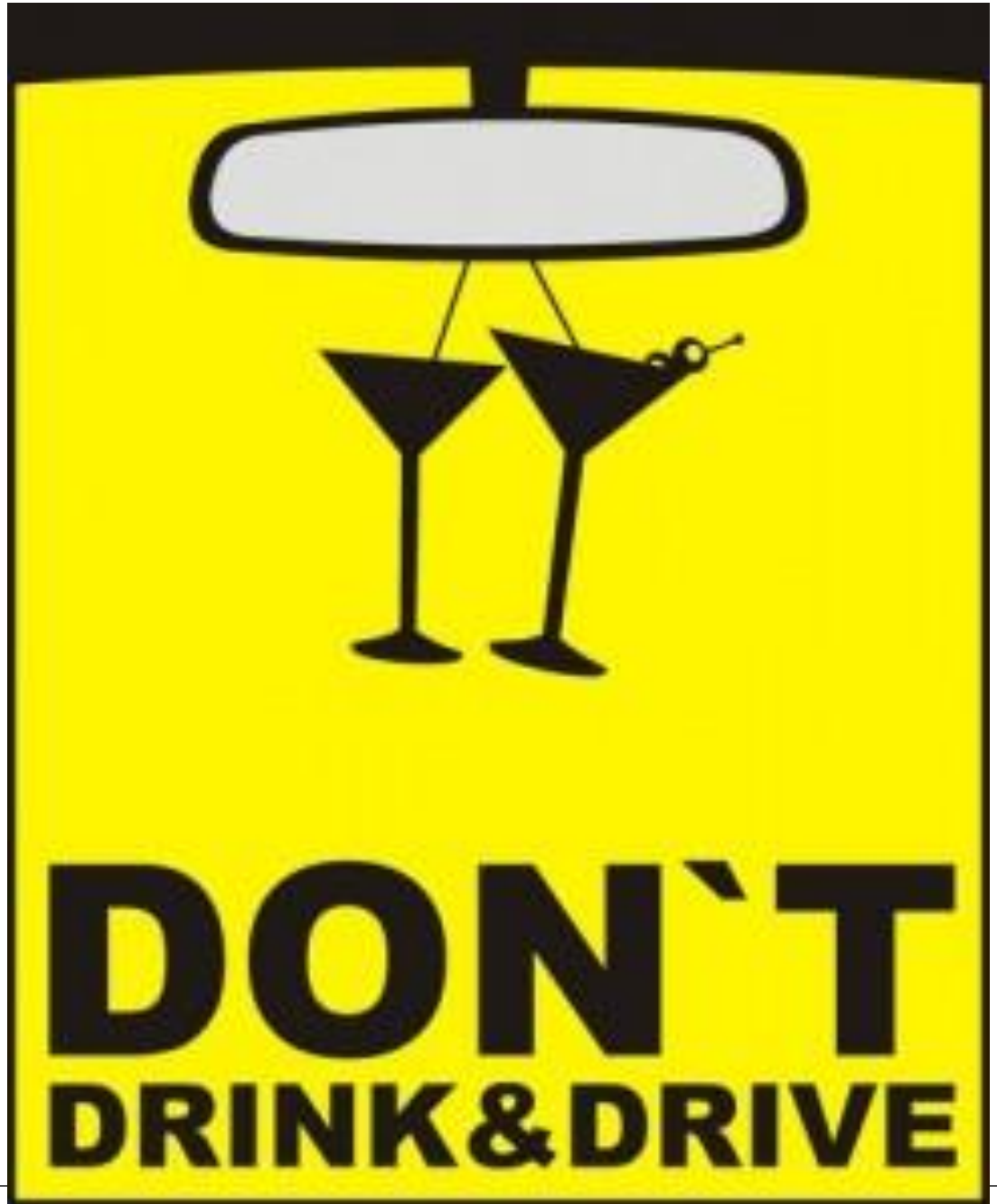

You can be charged for driving while impaired with a BAC as low as.

A) .08

B) .15

C) .04

D) .20

- C).04

54. Changeable message boards are used to:

A) warn drivers of accidents and stalled vehicles,

B) provide information on traffic flow conditions.

C) advise drivers of actions to be taken, such as reduce speed, or leave freeway,

D) none of these

E) all of these.

- **E) all of these.**

- **A) warn drivers of accidents and stalled vehicles,**
- **B) provide information on traffic flow conditions.**
- **C) advise drivers of actions to be taken, such as reduce speed, or leave freeway,**

55.

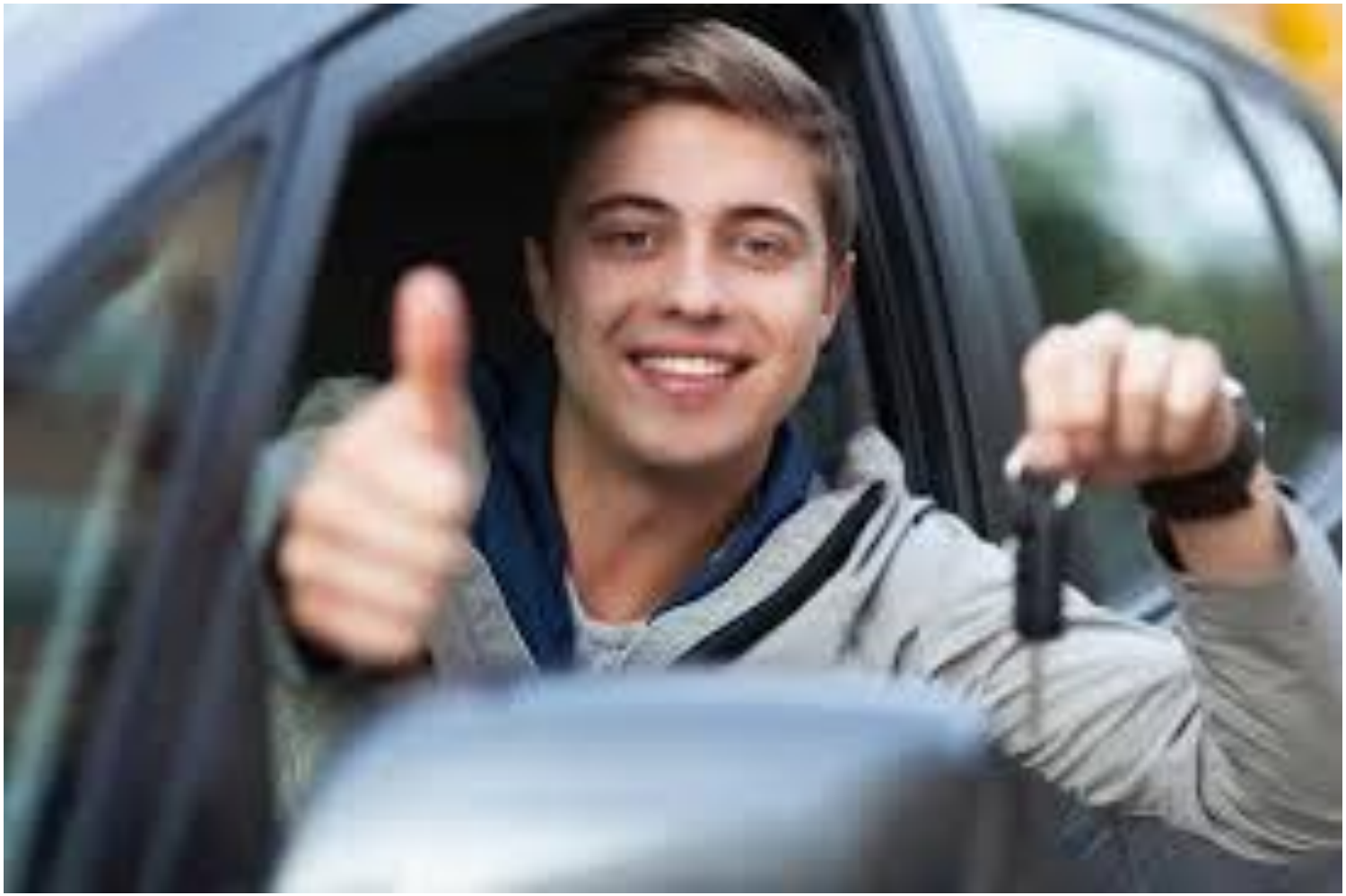

If you are 18 years of age and under you must posses a class D permit for _____ before you may take the road test.

A) 3 month

B) 6 month

C) one year

D) one week

- B) 6 month

56.

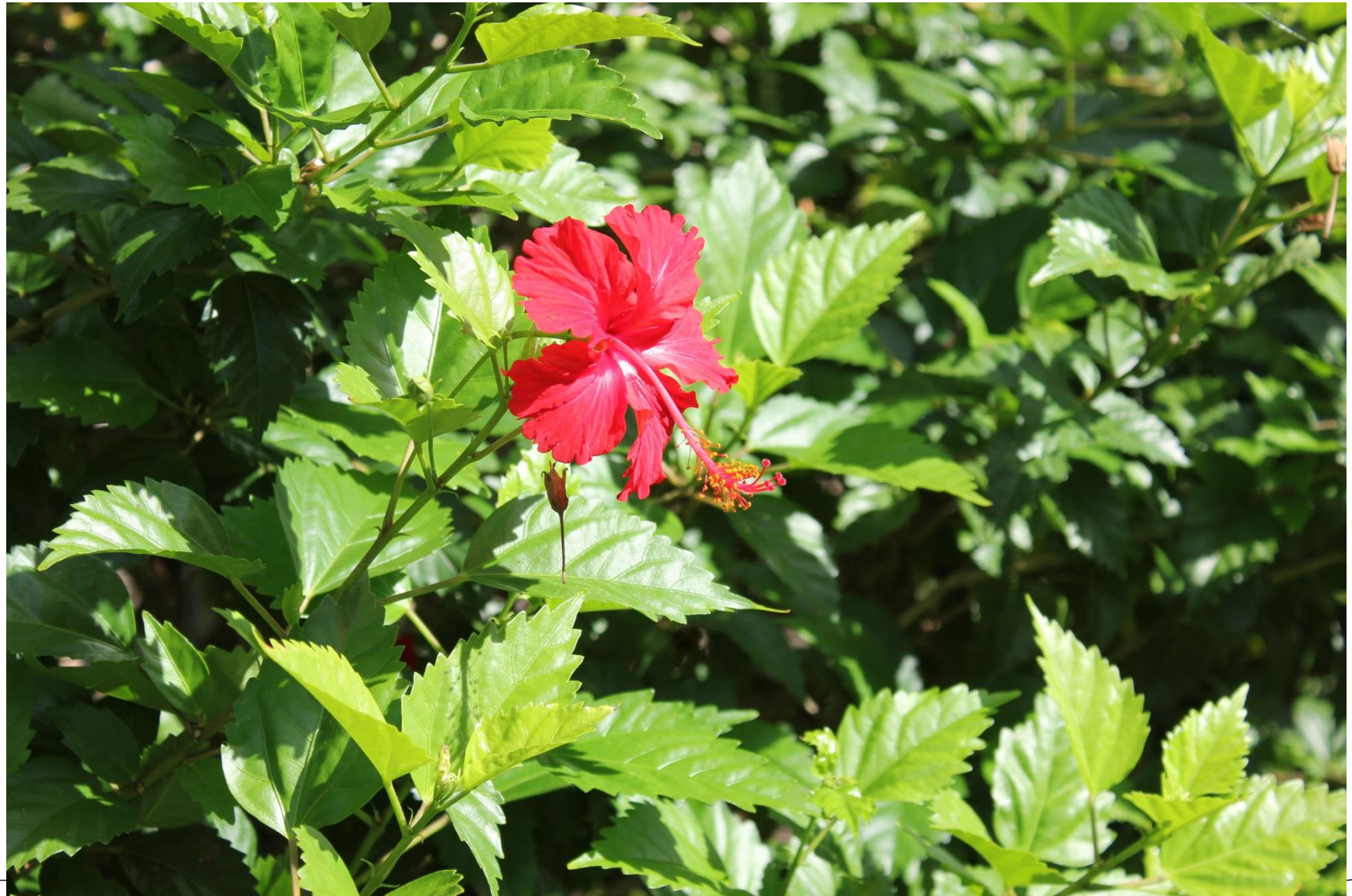

Persons convicted in court of driving an uninsured motor vehicle can get license revoked for up to _____ days.

A) 30 days

B) 90 days

C) 180 days

D) 1 year

- **D) 1 year**

57. A peace officer may request a driver to consent to a test of his blood, breath, or urine to determine the alcoholic content of his blood when he (the driver)

A) is under arrest for driving under the influence,

B) has been in a personal injury or property damage accident,

C) has been stopped for a traffic violation,

D) Both A & B,

E) all of these.

- **D) Both A & B**

- **A) is under arrest for driving under the influence,**
- **B) has been in a personal injury or property damage accident,**

58.

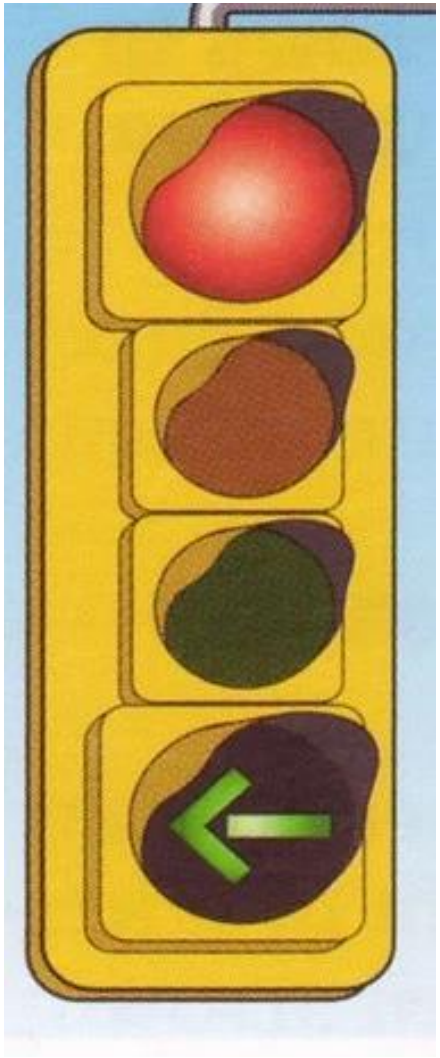

When a red light and green arrow pointing to the left are on at the same, it means:

A) you can turn left after stopping
B) You can turn left without stopping
C) pedestrians can turn left
D) the traffic light may be broken.

- **B) You can turn left without stopping**

59.

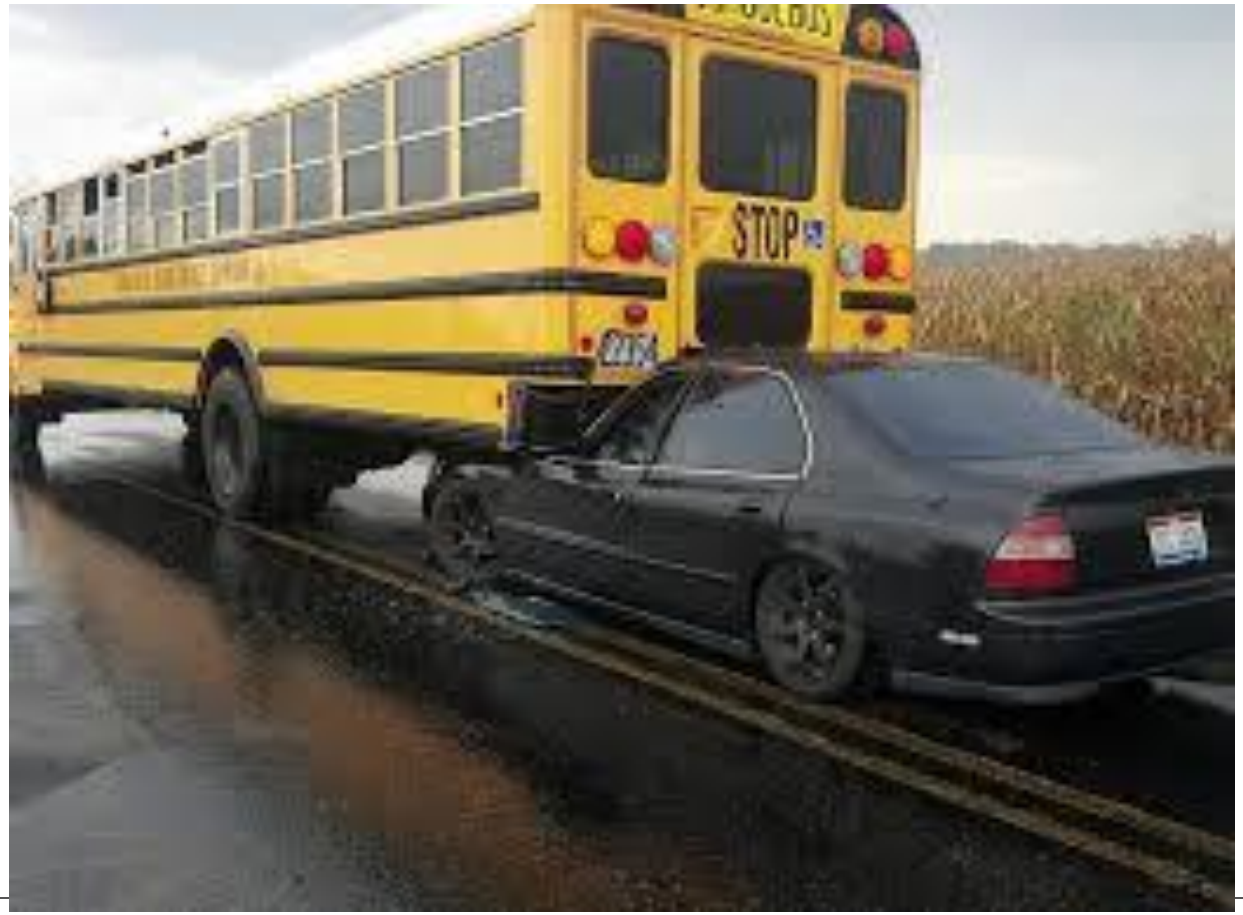

If you are convicted of a gross misdemeanor for failing to stop for a school bus your license can be:

A) Suspended

B) You would get a limited license

C) License disqualification

D) Revocation

- D. Revocation

60.

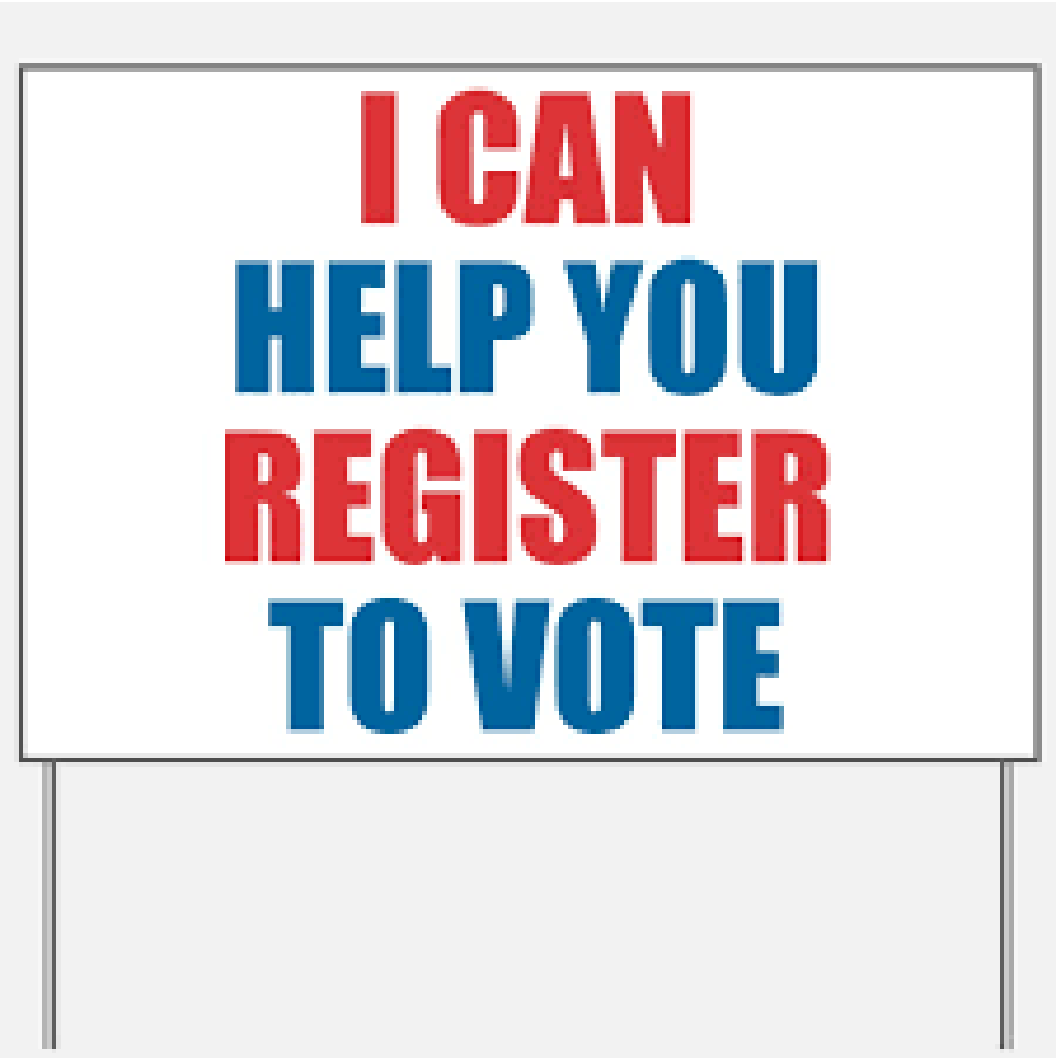

You can register to vote at the same time you apply for a driver's license.

- True
- False

- True

61.

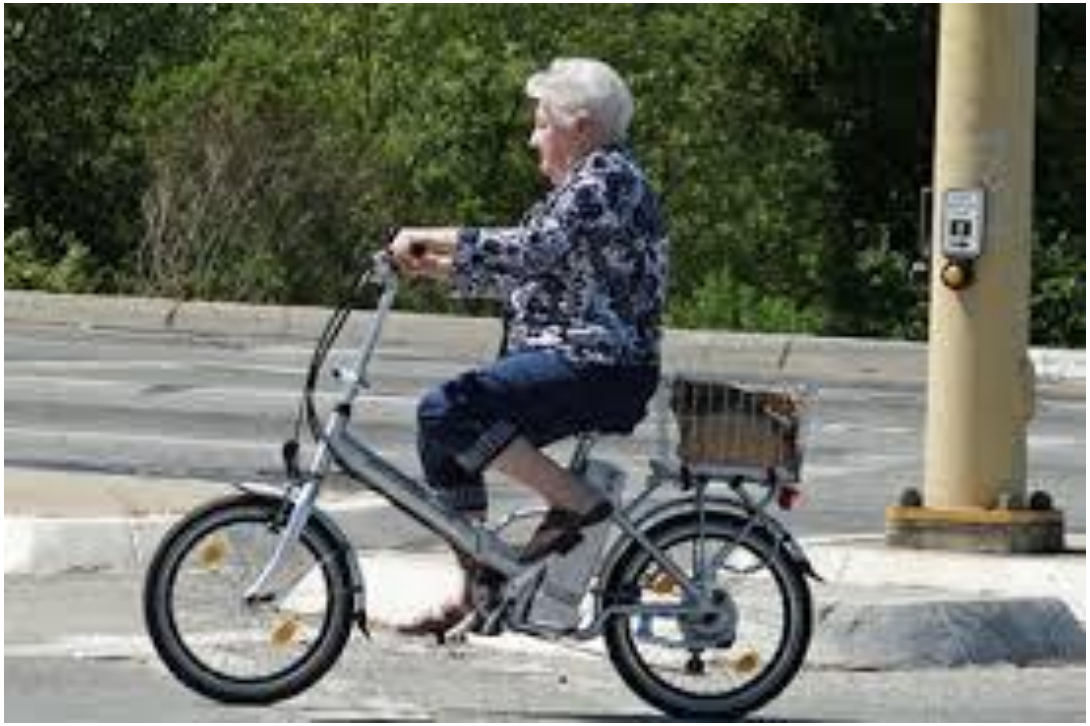

It is illegal to drive a motorized bike on:

A) a bike path,

B) a freeway,

C) Shoulder of a highway

D) both A & B.

- C) both A & B.

a bike path,

a freeway,

62.

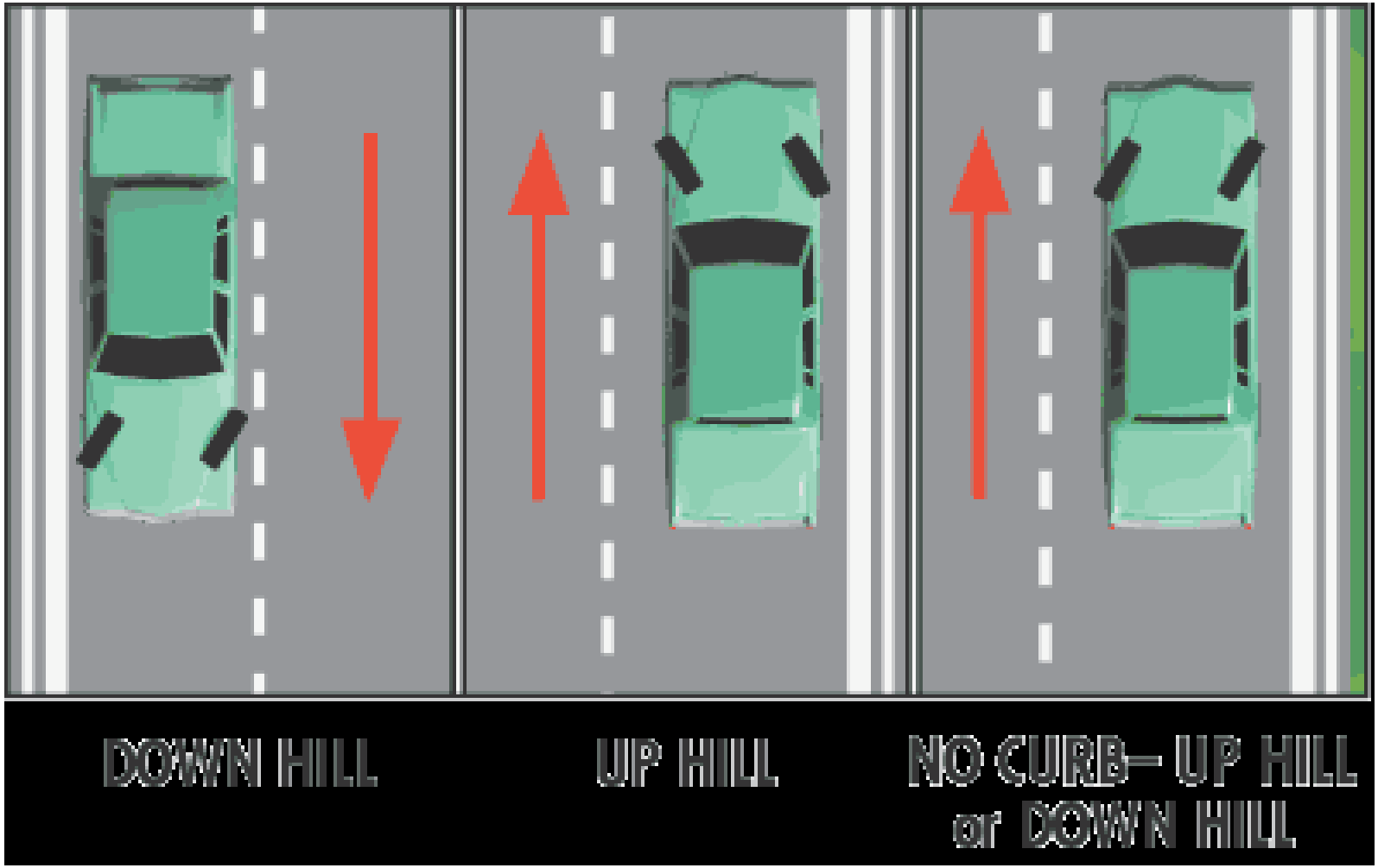

When leaving a vehicle parallel parked on a hill with a curb, which way should you turn the front wheels?

A) Away from the curb on upgrades, toward the curb on downgrades,

B) straight ahead on both downgrade and upgrade,

C) toward curb on upgrade and downgrade,

D) away from the curb on both upgrades and downgrades.

- A) Away from the curb on upgrades, toward the curb on downgrades,

63.

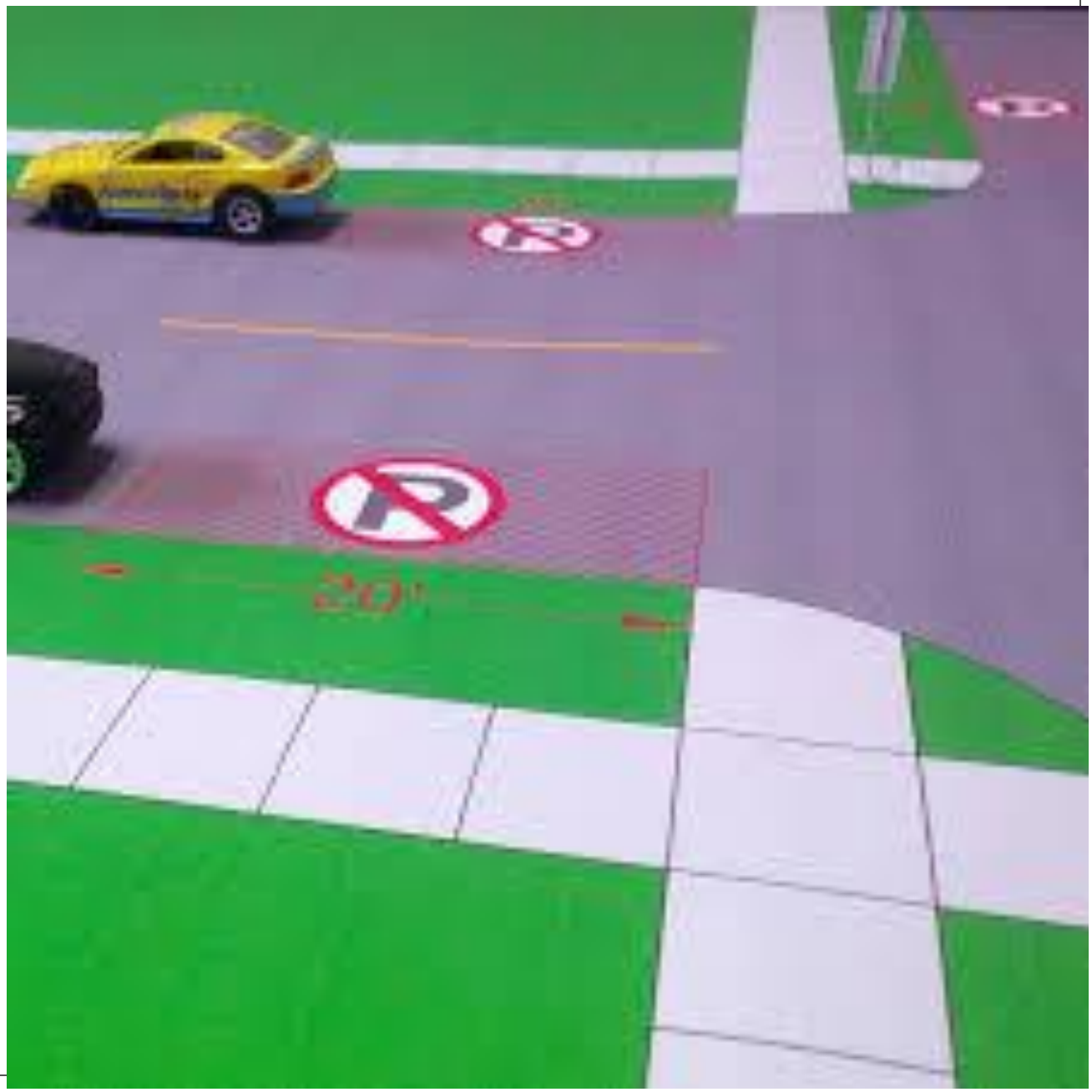

You may not park within how many feet from a crosswalk?

A) 30 ft.,

B) 10 ft.,

C) 50 ft.,

D) 20 ft.

- D) 20 ft.

64.

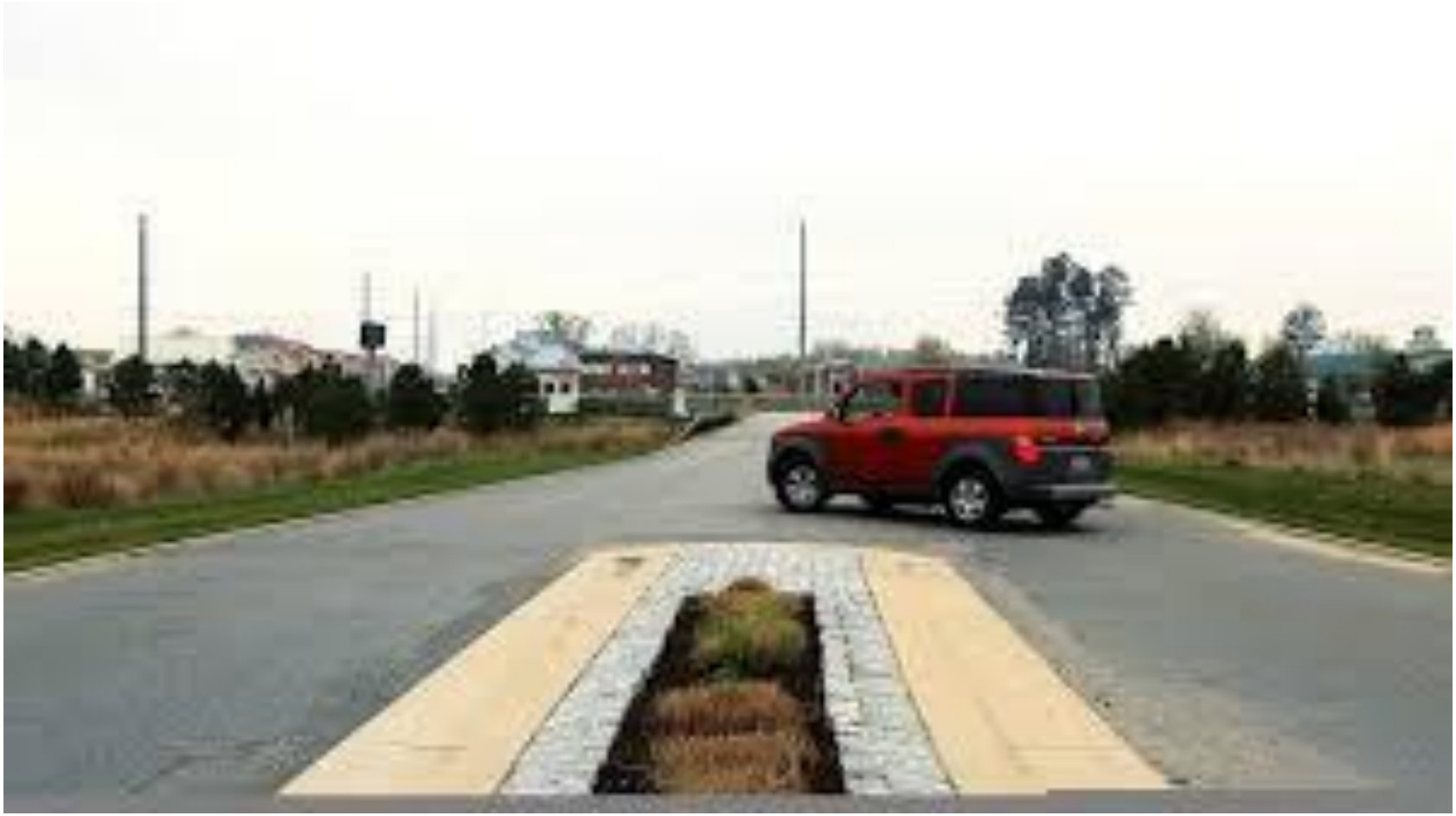

“U” turns cannot be made unless you can be seen by other drivers within:

A) 500 ft.,

B) 100 yards,

C) 1000 ft.,

D) 100 ft.

- C) 1000 ft.,

65.

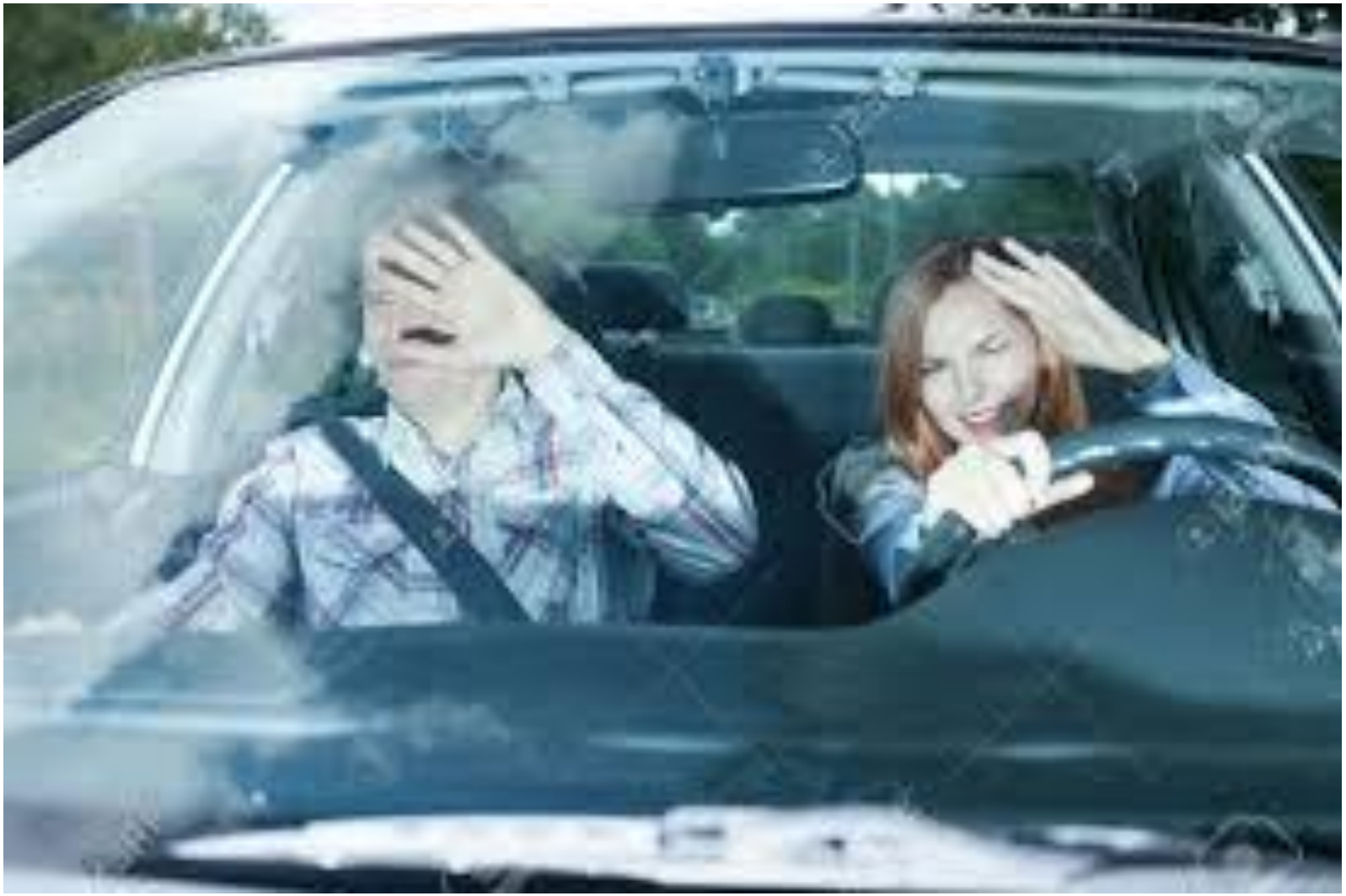

You must dim your headlights within how many feet of meeting and following another vehicle?

A) 500 ft. meeting 100 ft following,

B) 1000 ft meeting 500 ft. following,

C) 1000 ft meeting 100 ft. following,

D) 1000 ft. meeting 200 ft. following.

- D) 1000 ft. meeting 200 ft. following.

66.

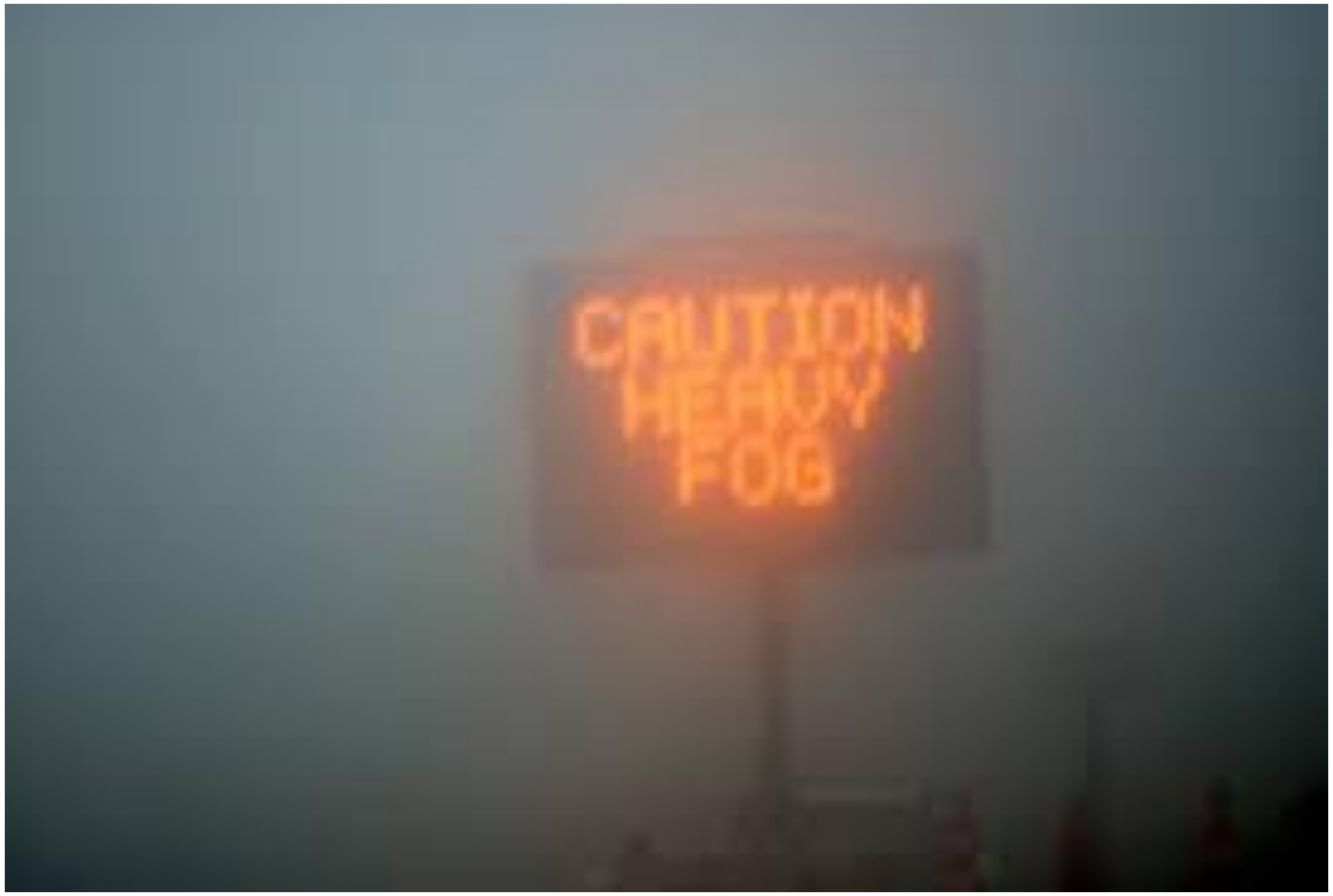

Headlights must be turned on from sunset until sunrise or when visibility is limited to:

A) 100 ft.,

B) 500 ft.,

C) 50 ft.,

D) 1000 ft.

- **B) 500 ft.,**

67.

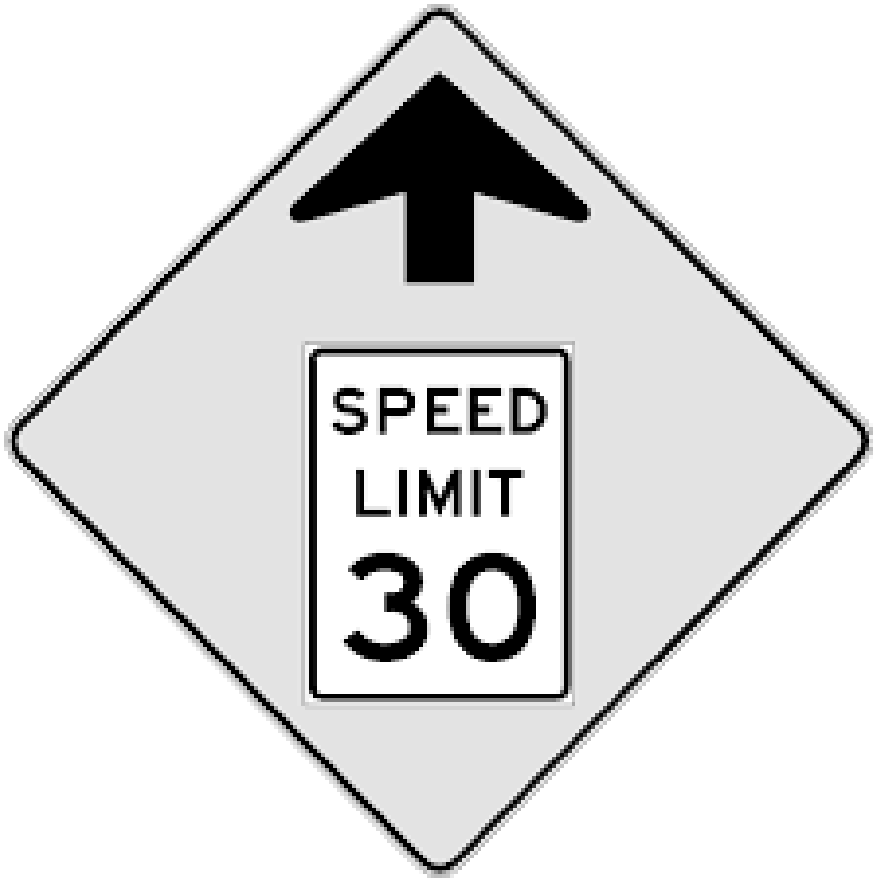

The statutory speed limit for urban areas is

A) 15 mph,

B) 30 mph,

C) 20 mph,

D) 45 mph.

- **B) 30 mph,**

68. The fee for a class D regular license is:

A) $11.00

B) $18.50

C) $25.25

D) $16.00.

- C) $25.25

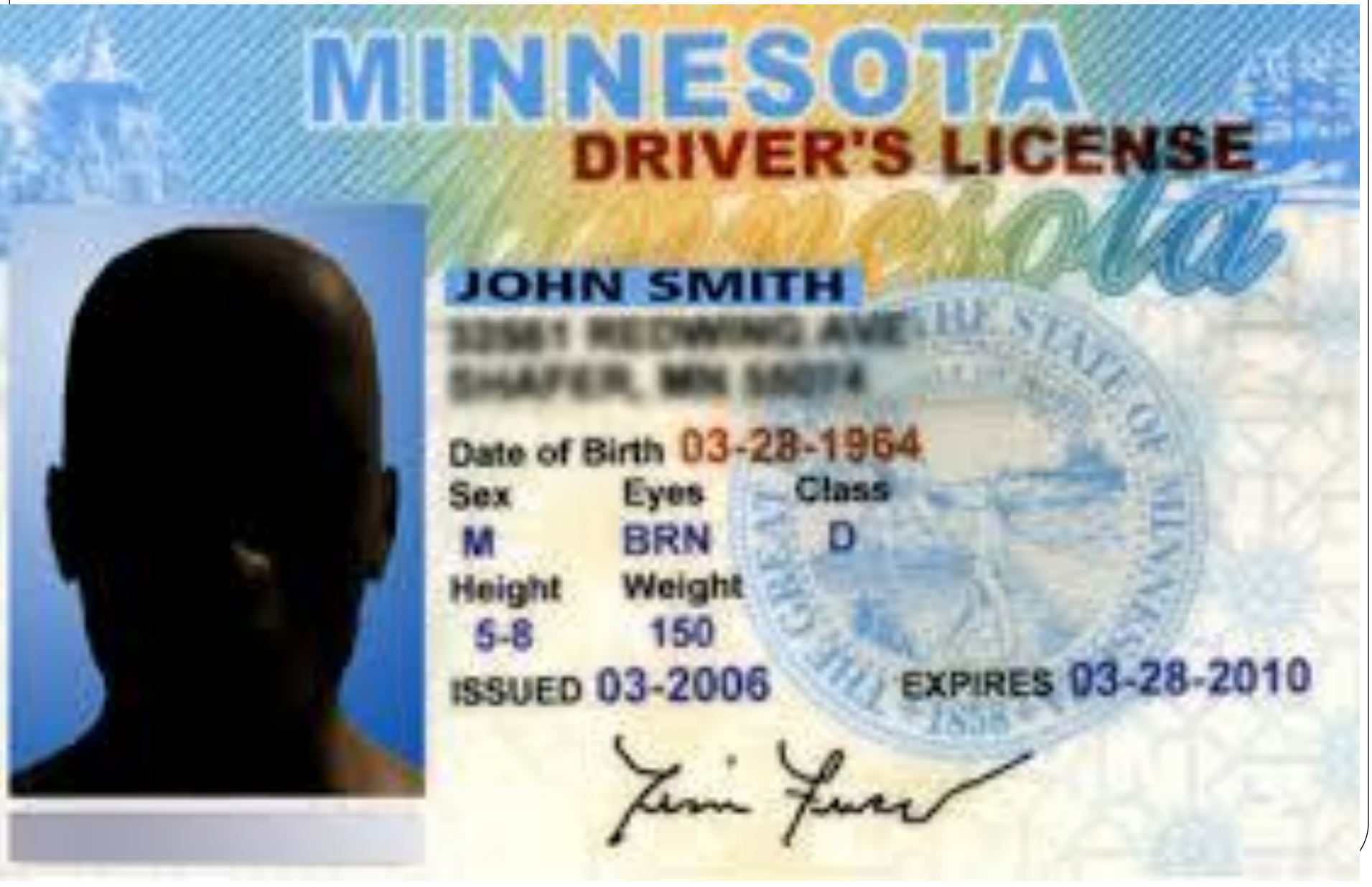
MINNESOTA
DRIVER'S LICENSE
JOHN SMITH
Date of Birth 03-28-1964
Sex
M
Eyes
BRN
Class
D
Height
5-8
Weight
150
ISSUED 03-2006
EXPIRES 03-28-2010

69. Minnesota law make it unlawful to operate a motor vehicle with a blood alcohol level of _____ or more?

A) .08%

B) 1.0%

C) .15%

D) .01%

- **A) .08%**

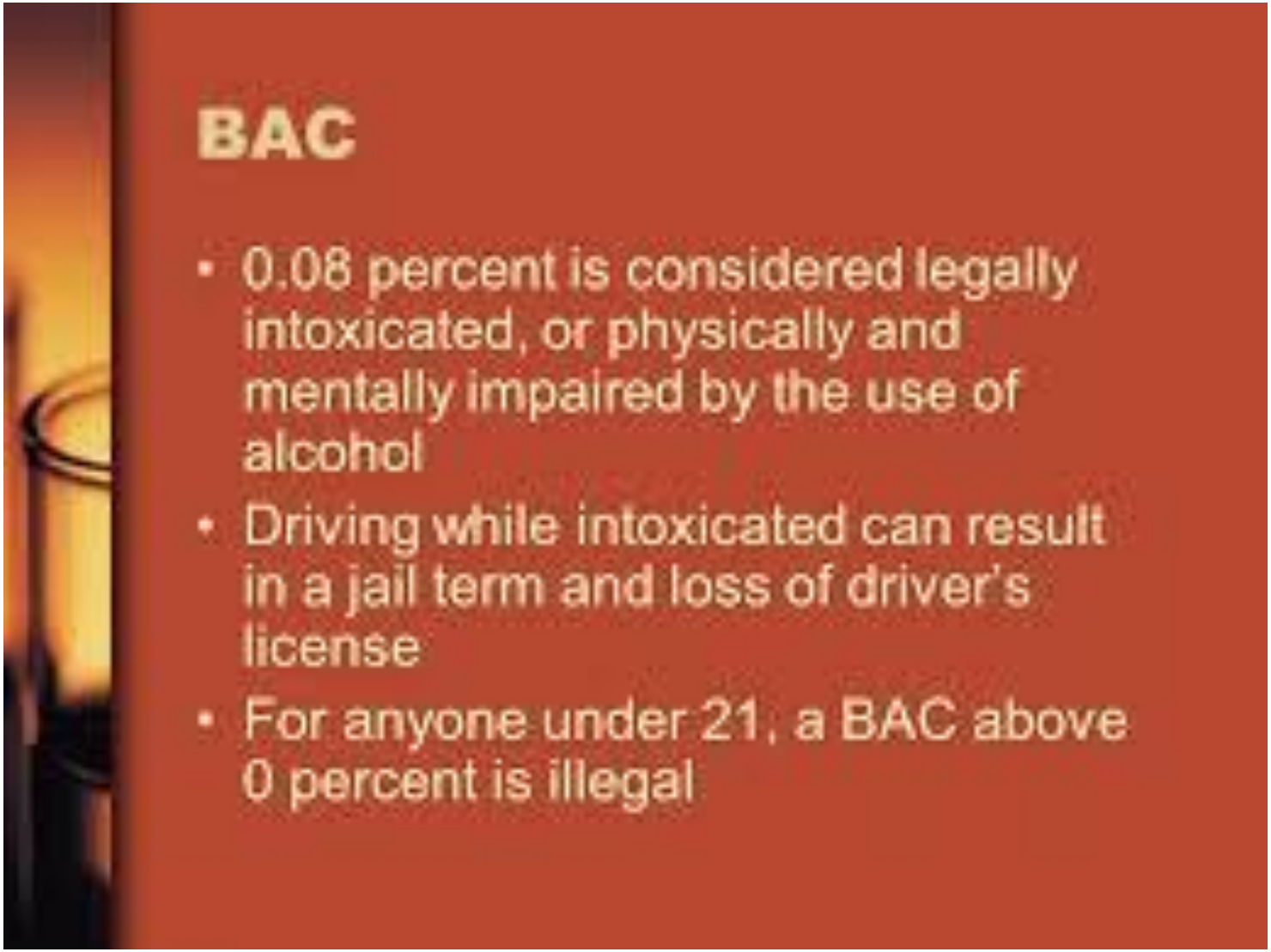
BAC
• 0.08 percent is considered legally intoxicated, or physically and mentally impaired by the use of alcohol
• Driving while intoxicated can result in a jail term and loss of driver's license
• For anyone under 21, a BAC above 0 percent is illegal

70.

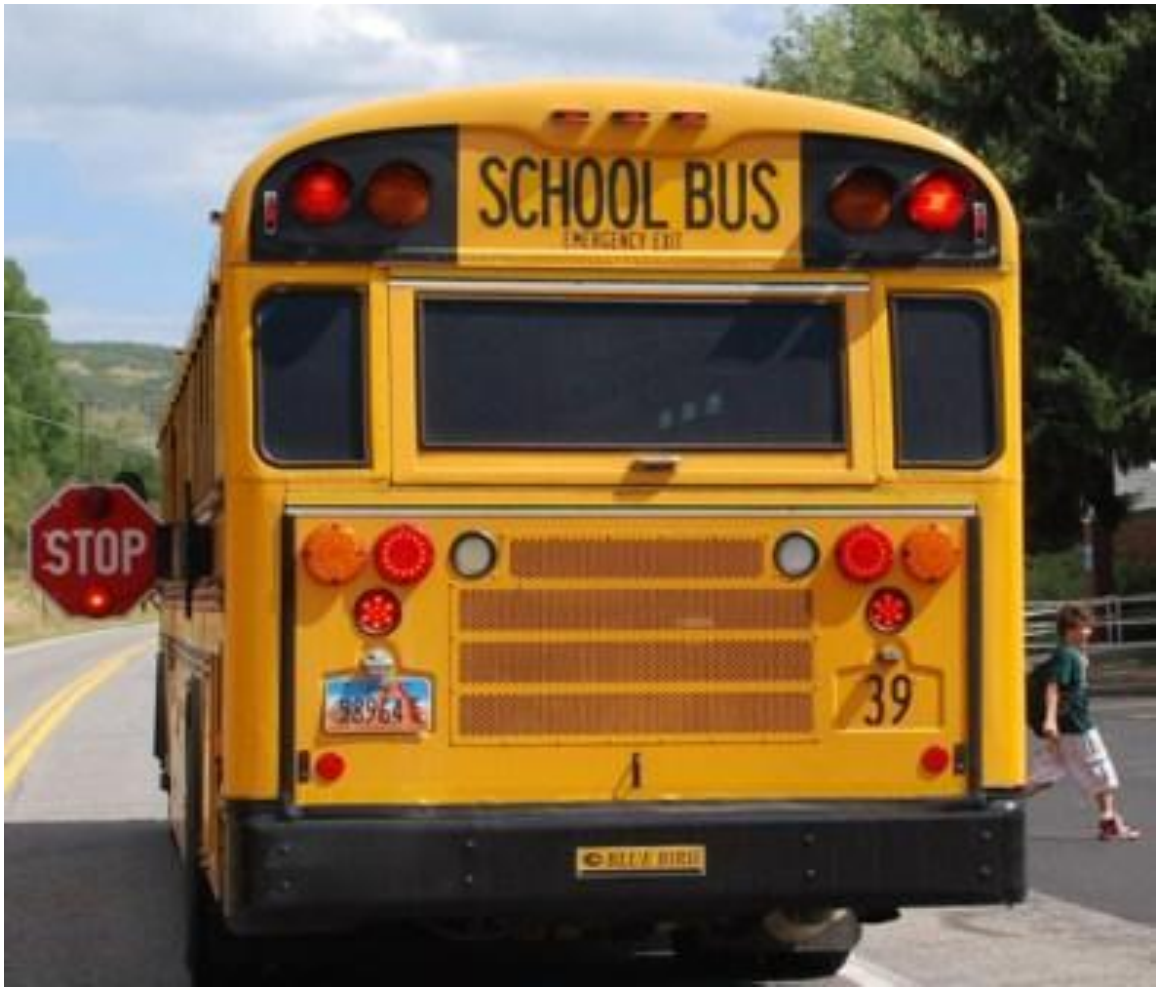

When meeting or following a school bus, you must stop when:

A) the amber lights are flashing,

B) the stop arm is out and red lights are flashing lights are flashing,

C) anytime the bus stops,

D) you don't have to stop.

- B) the stop arm is out and red lights are flashing lights are flashing,

71.

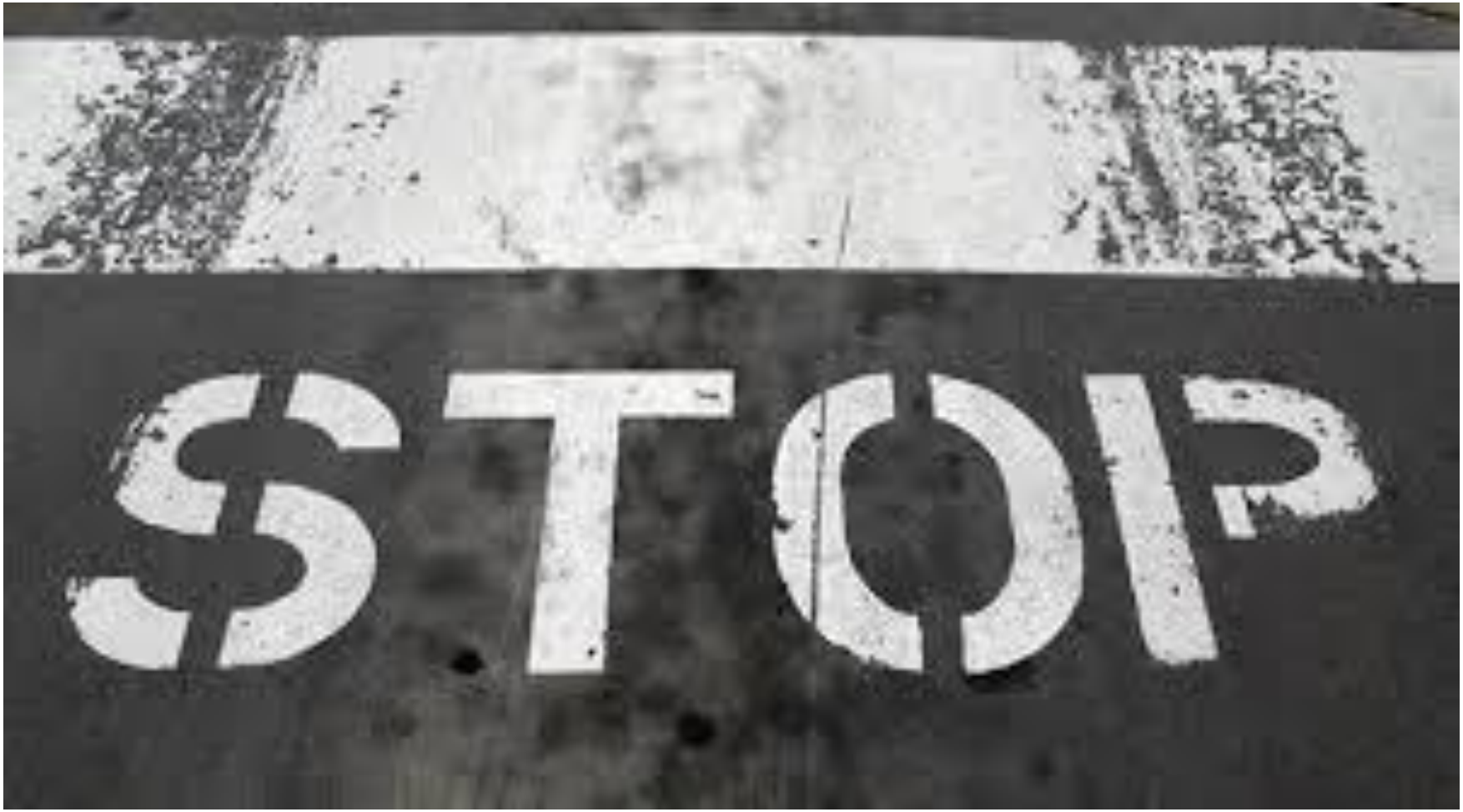

When coming from a driveway or alley you must:

A) Stop on the crossing roadway,

B) You just have to slow down,

C) Stop before the sidewalk,

D) you don't have to stop unless a car or pedestrian is coming.

- C) Stop before the sidewalk,

72.

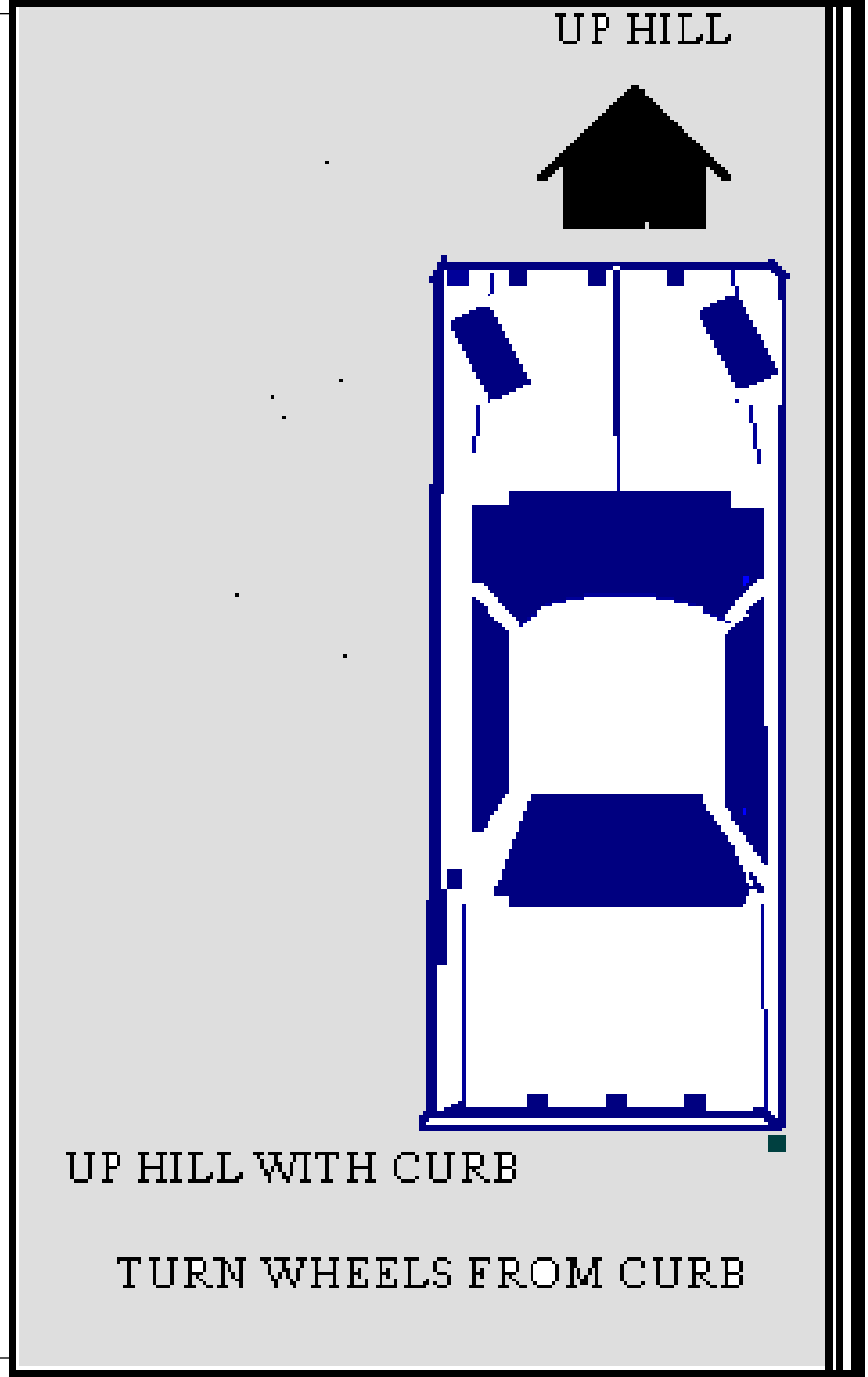

When parking uphill with a curb, which direction should the wheels be turned?

A) Right or towards the curb

B) Left or away from the curb

C) Keep wheel straight

B. Left or away from the curb

73.

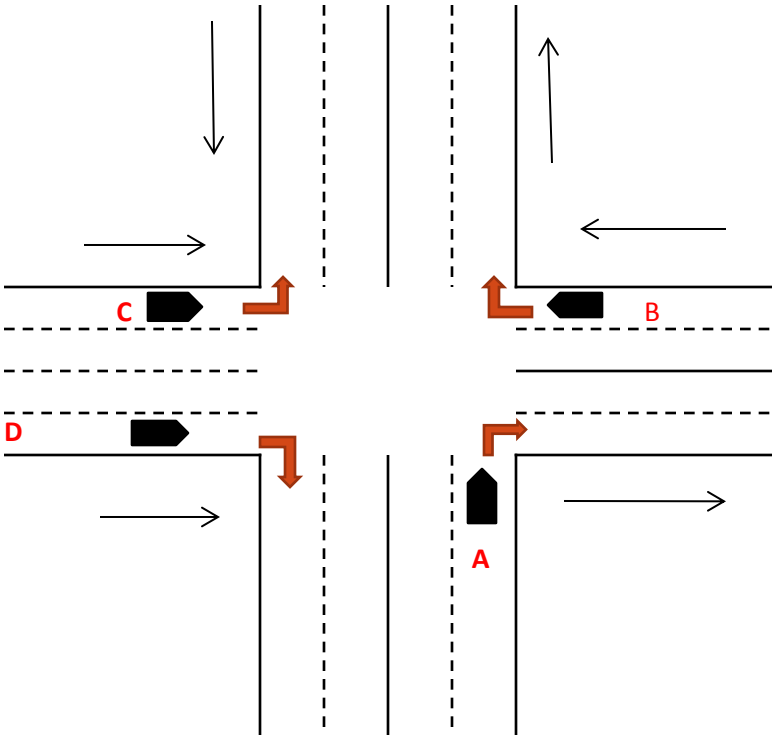

Which car is not making a proper turn?

- **Car C is going on the wrong side of the street**

74. Which lane should the red car enter when making a left turn?

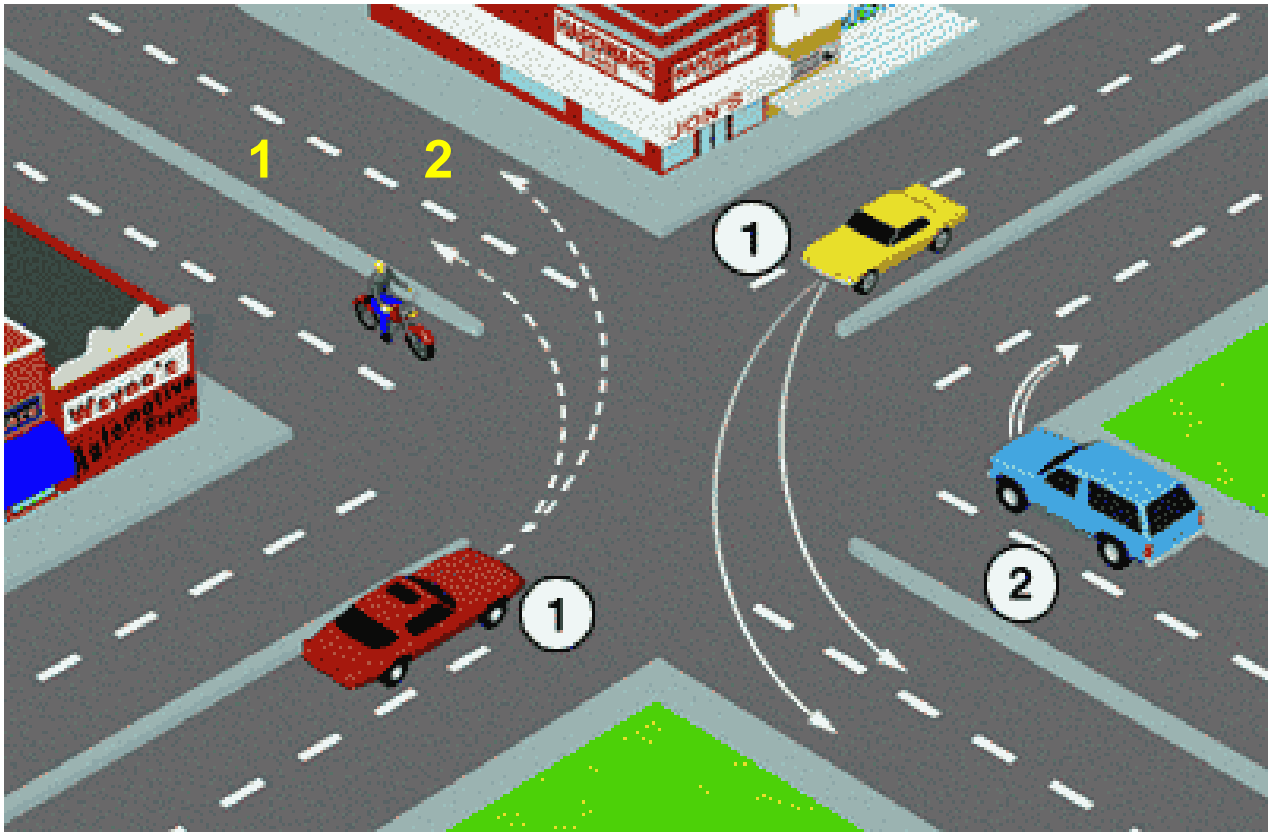

- **Lane #1 The lane nearest the centerline**

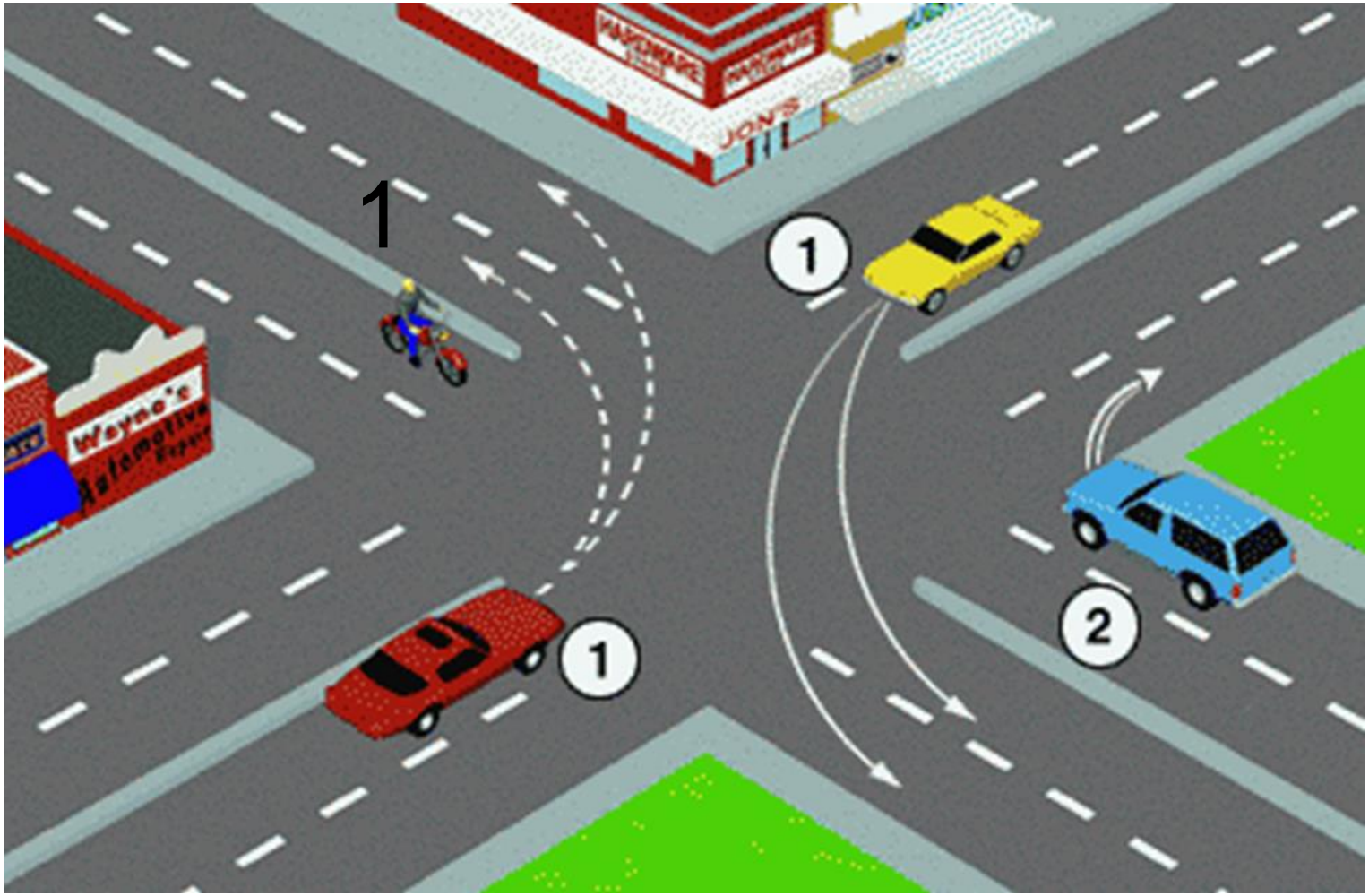

75.

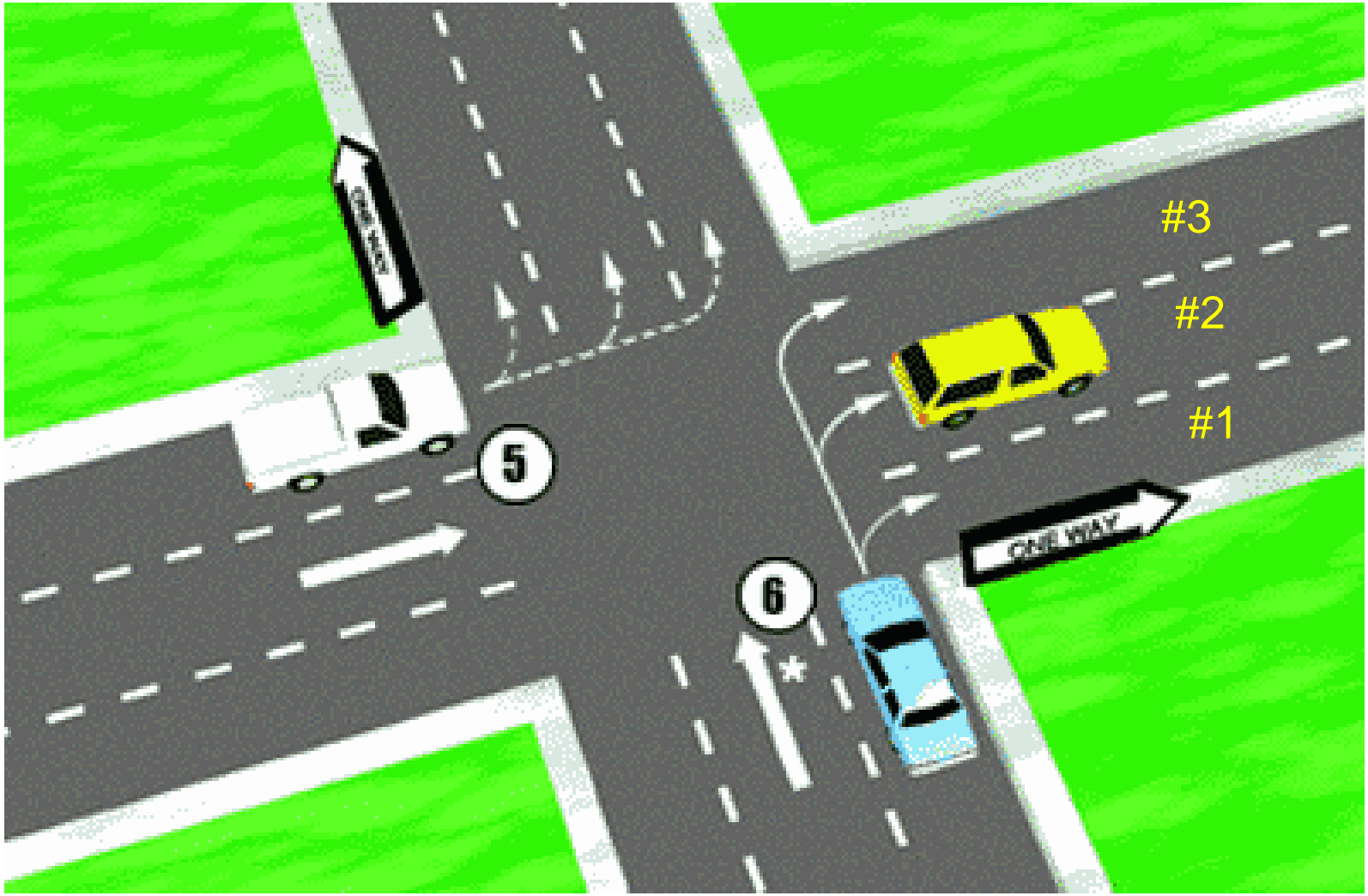

Which Lane should the blue car enter?

- **Lane #1**

76.

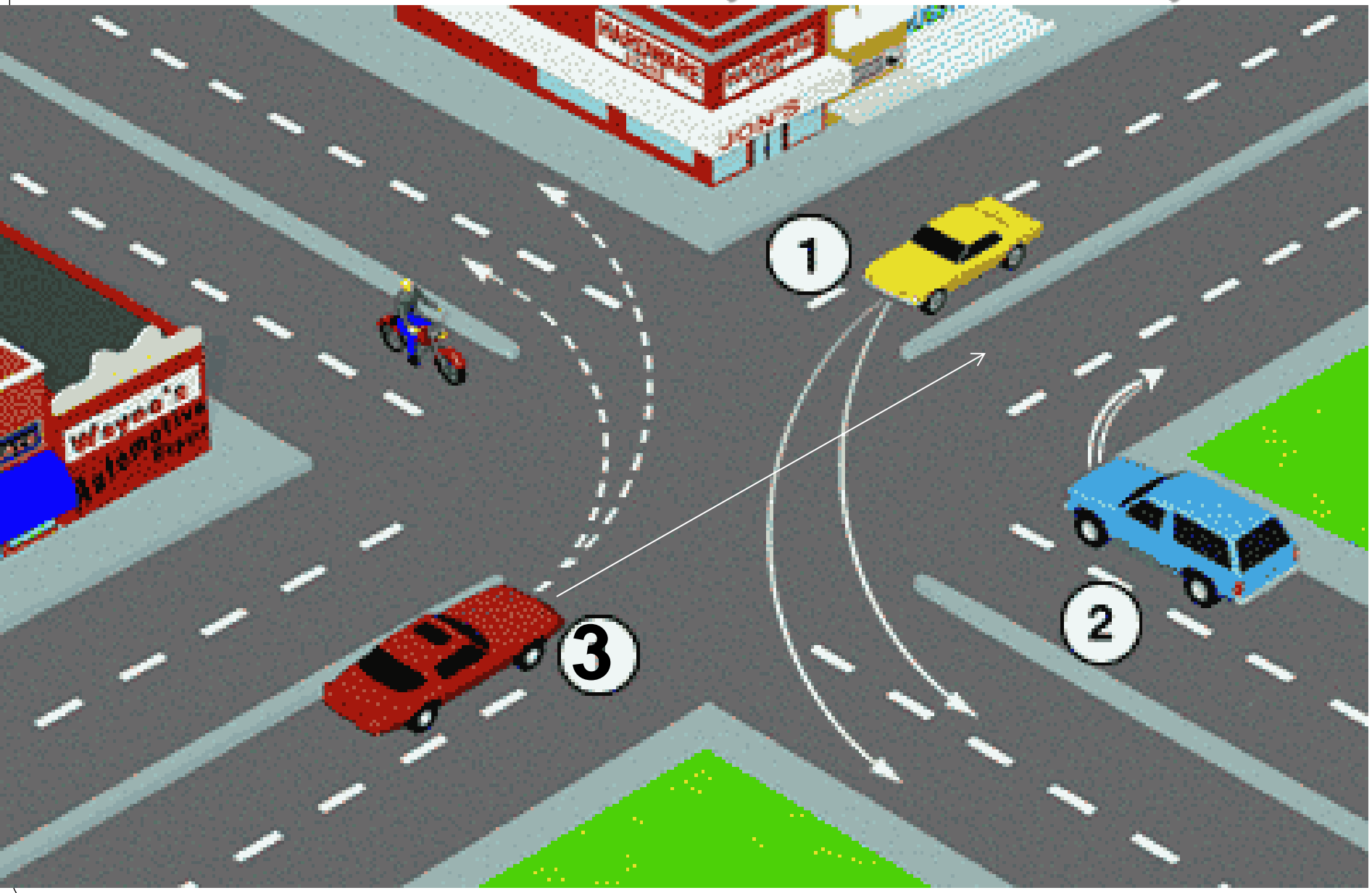

Which vehicles should yield to the motorcycle?

- **The yellow car #1**

77. Where should the cars stop at this intersection?

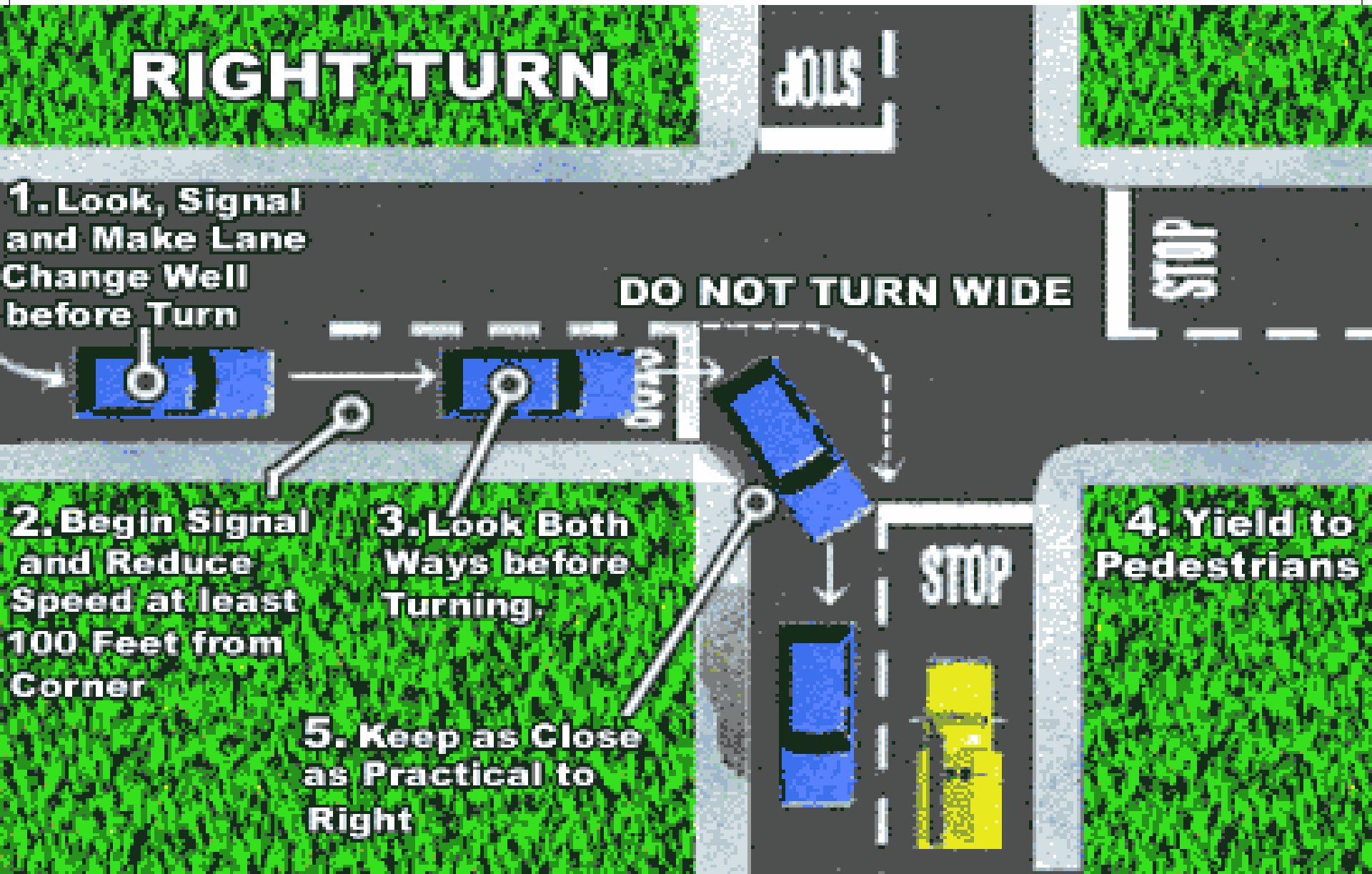

- At the stop lines

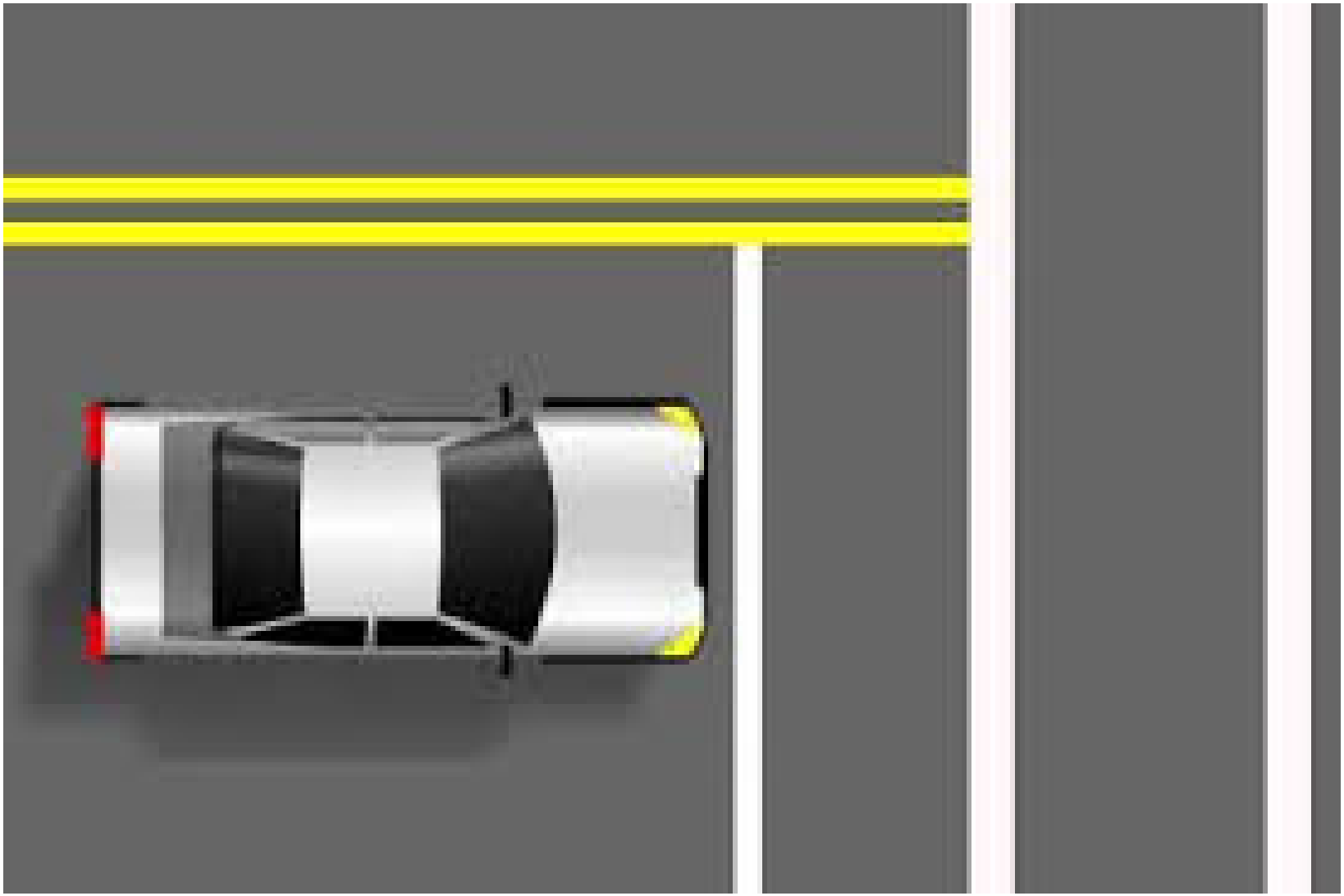

78.

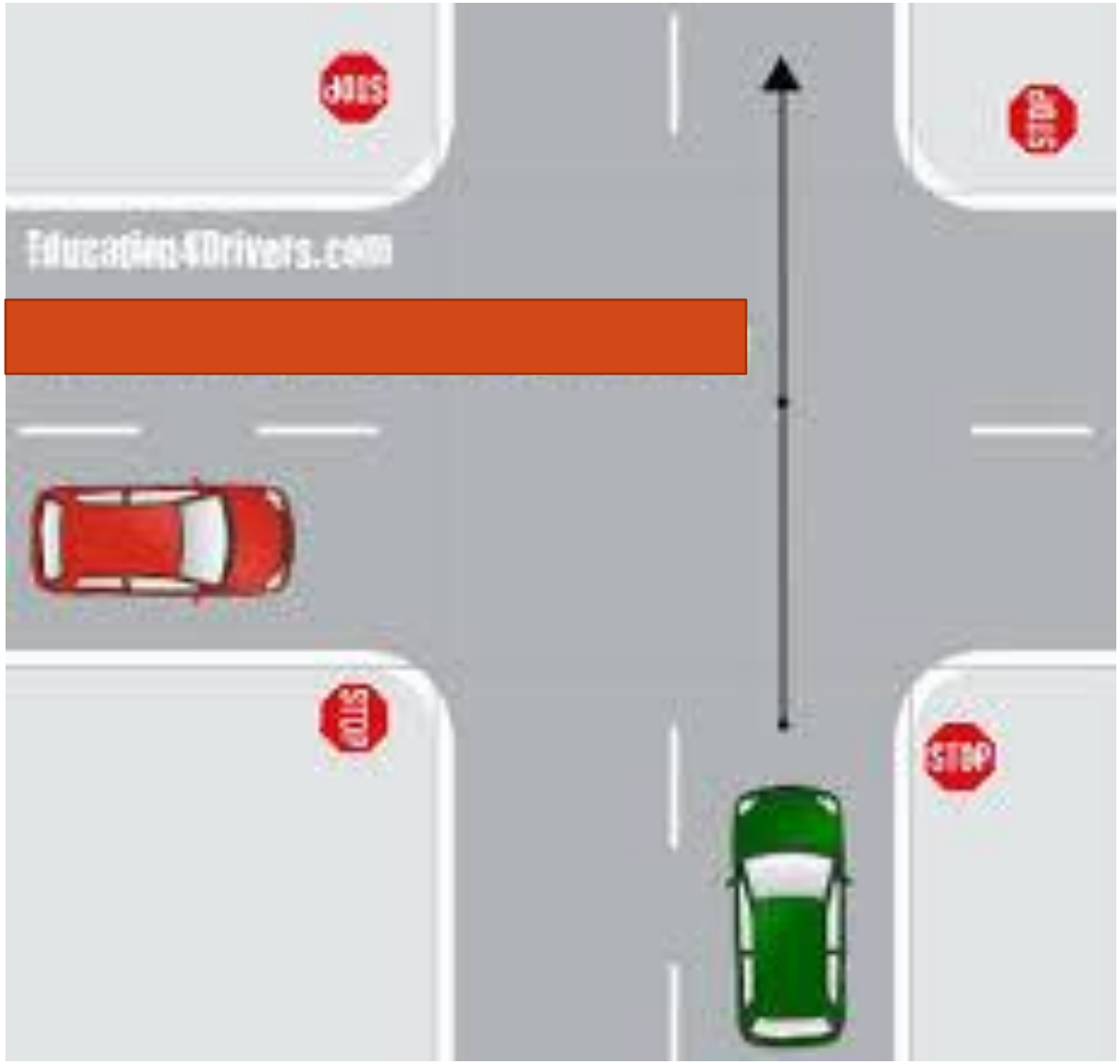

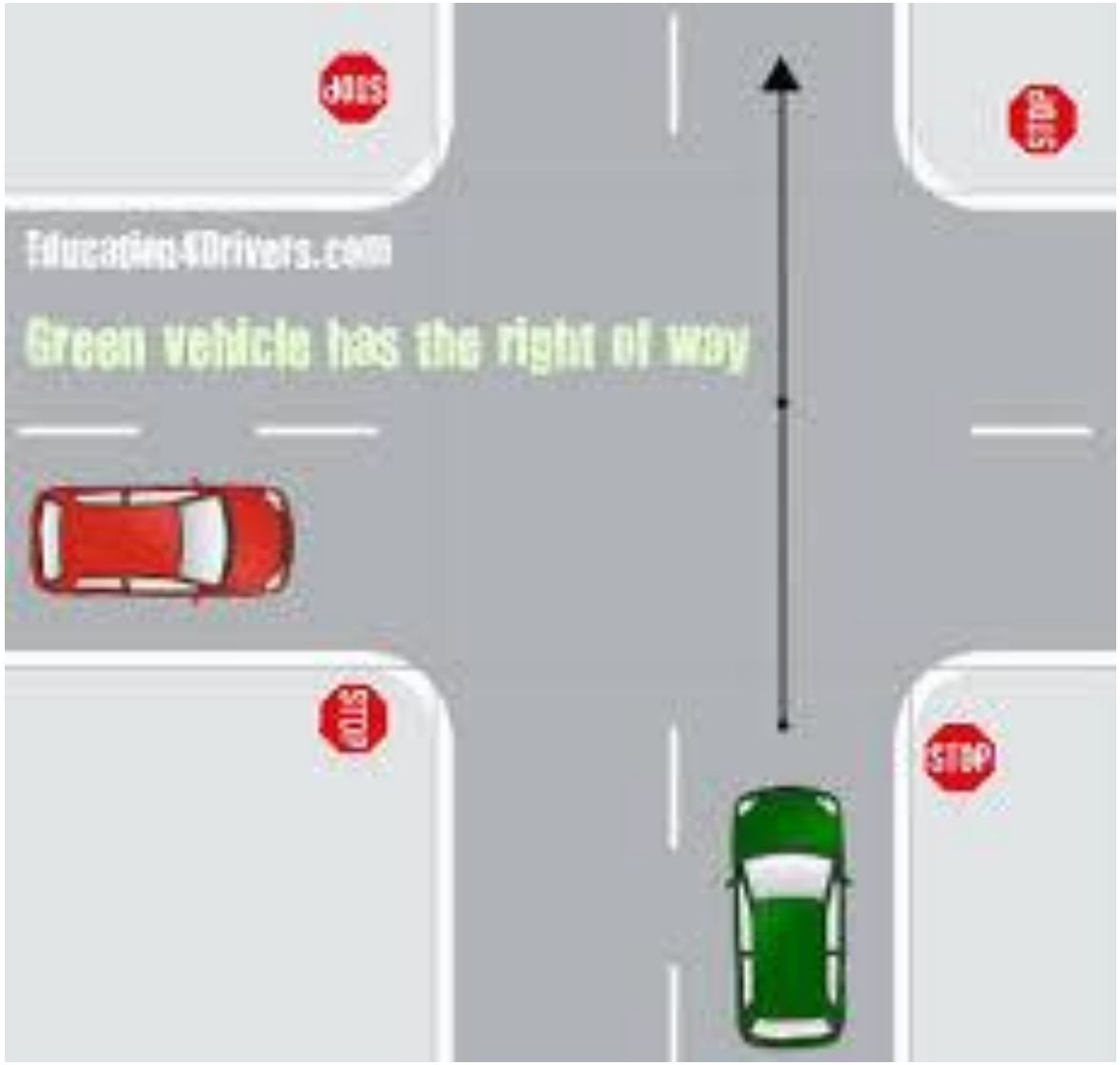

Which vehicle has the right-of-way?

Green car has the right of way

79.

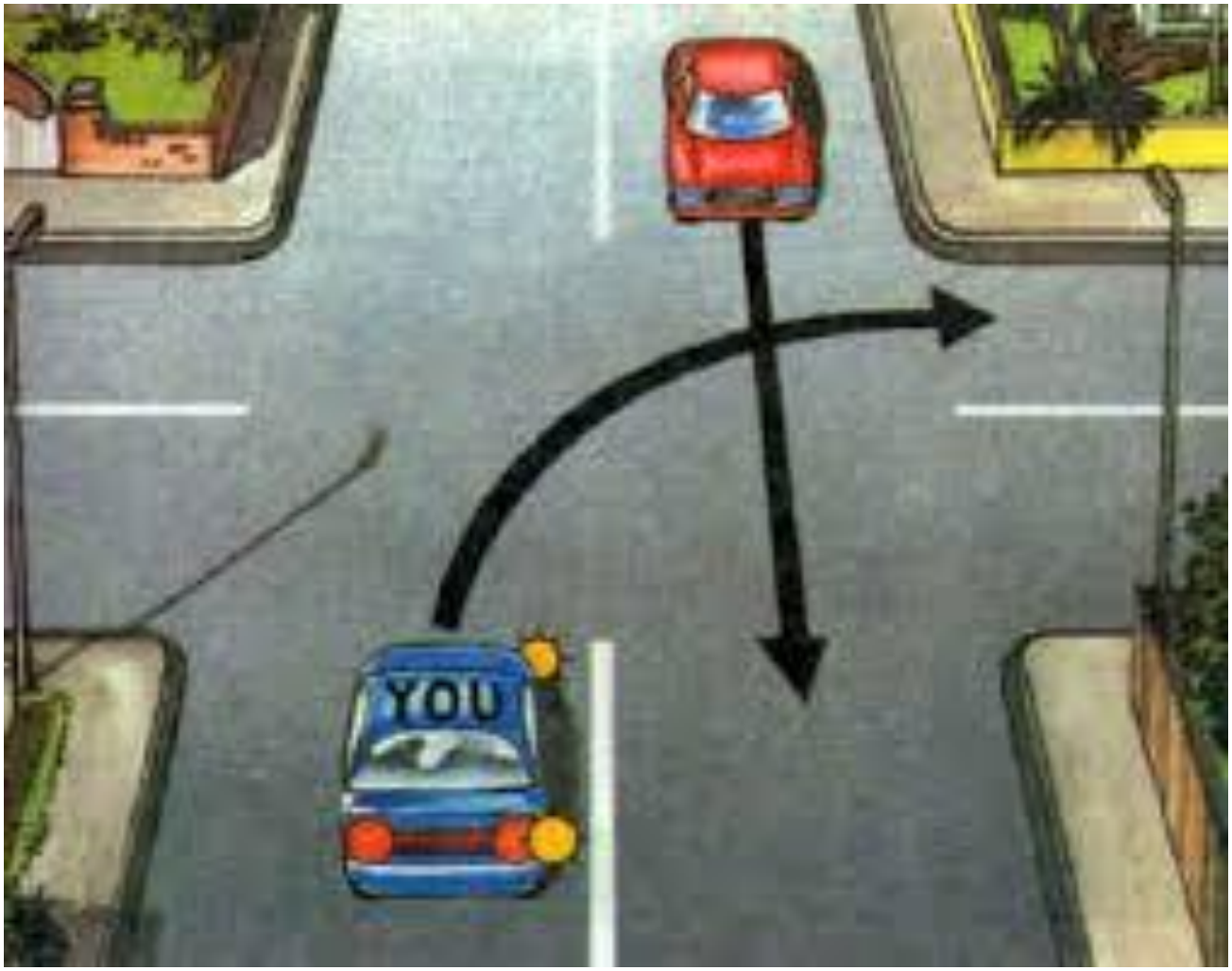

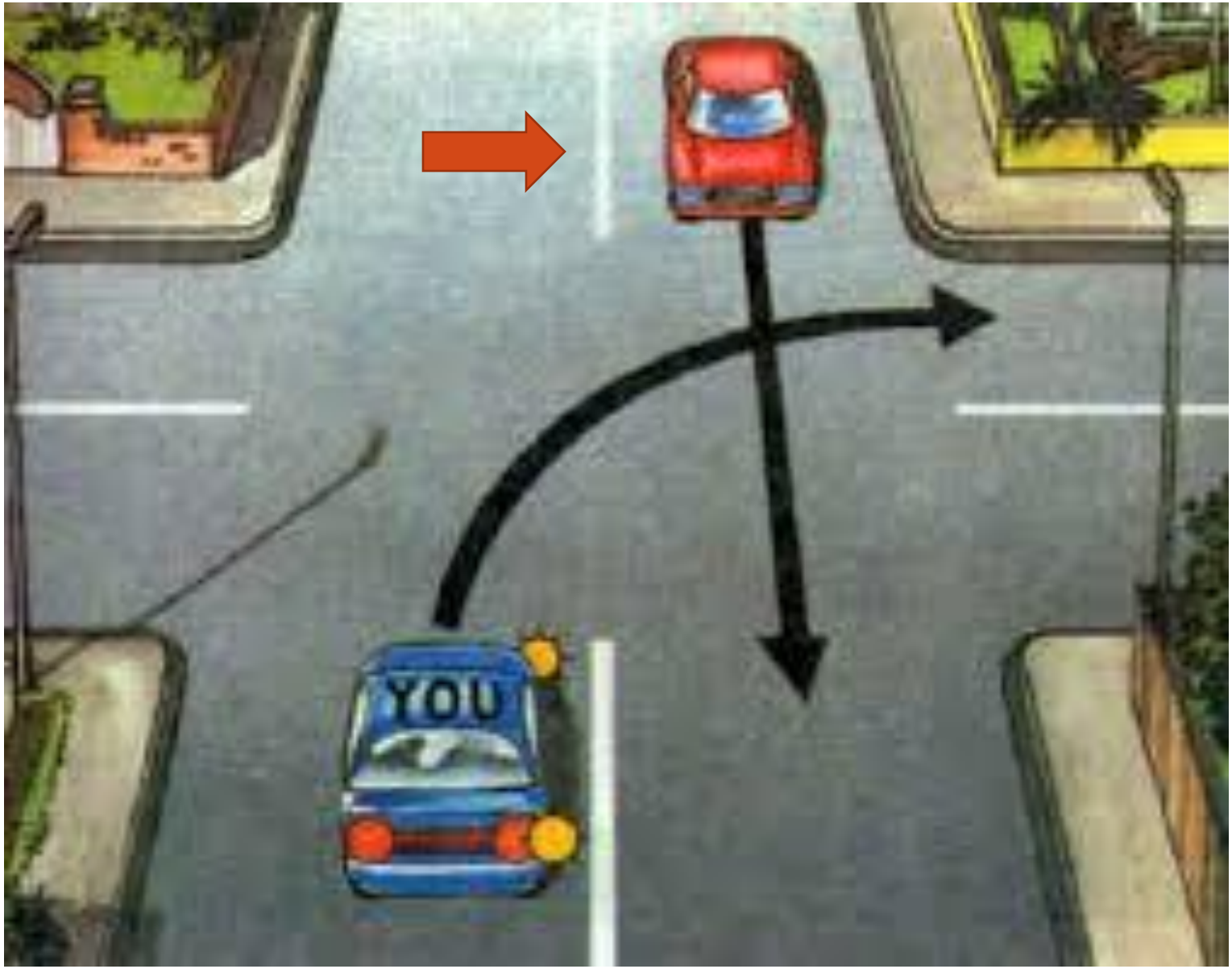

Who has the right-of-way?

YOU

80.

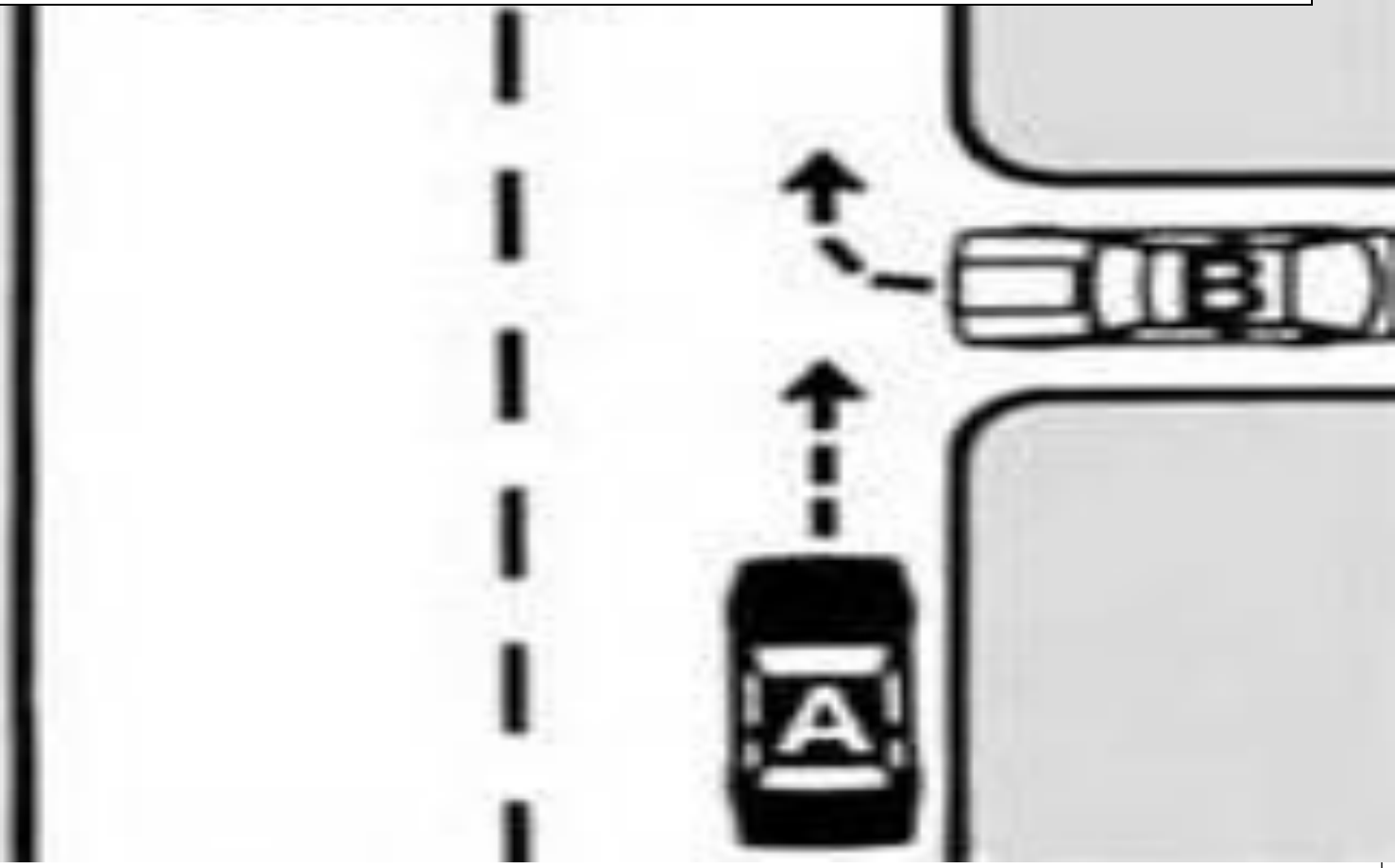

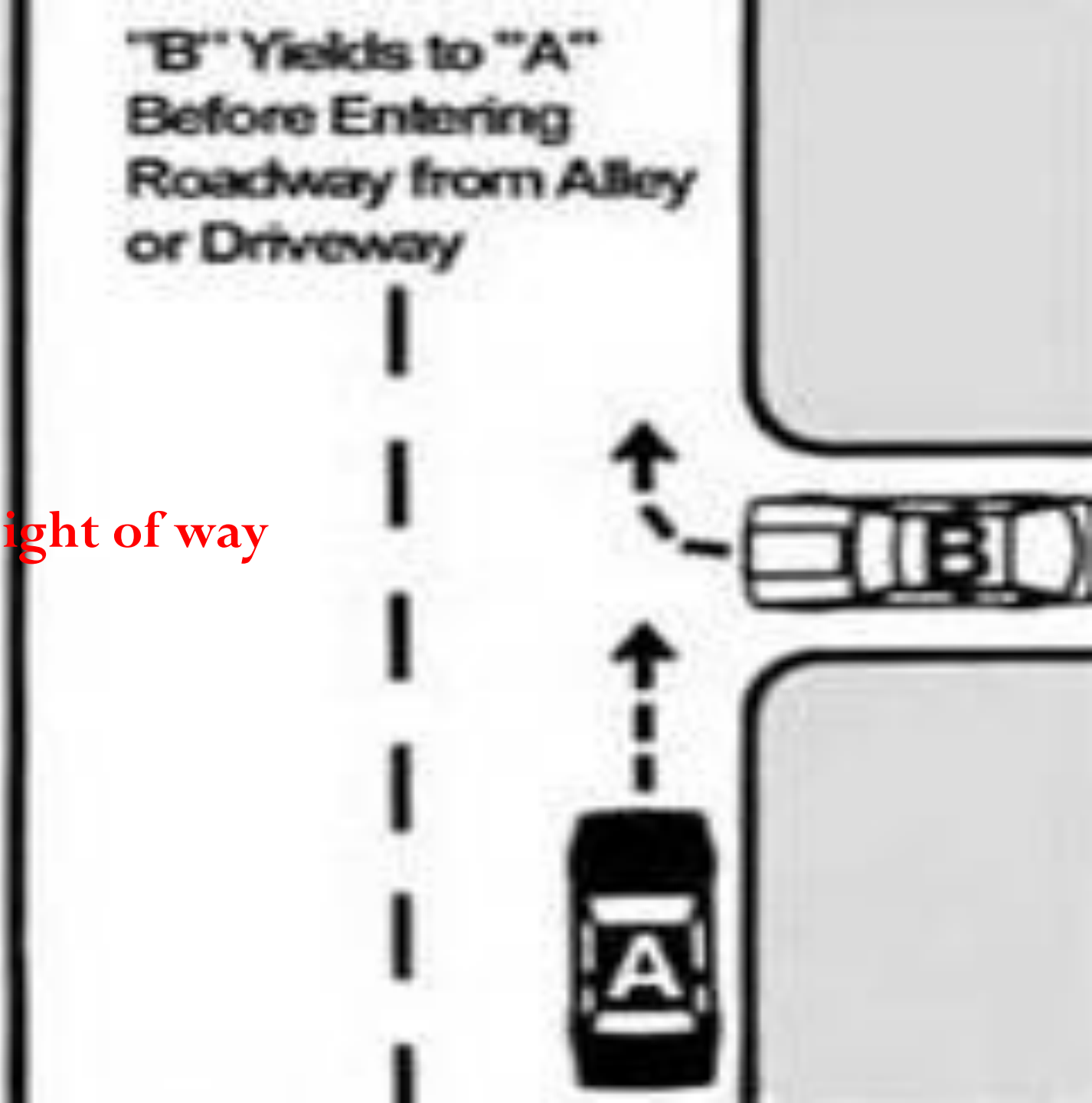

Who has the right-of-way ?

A- has the right of way

81.

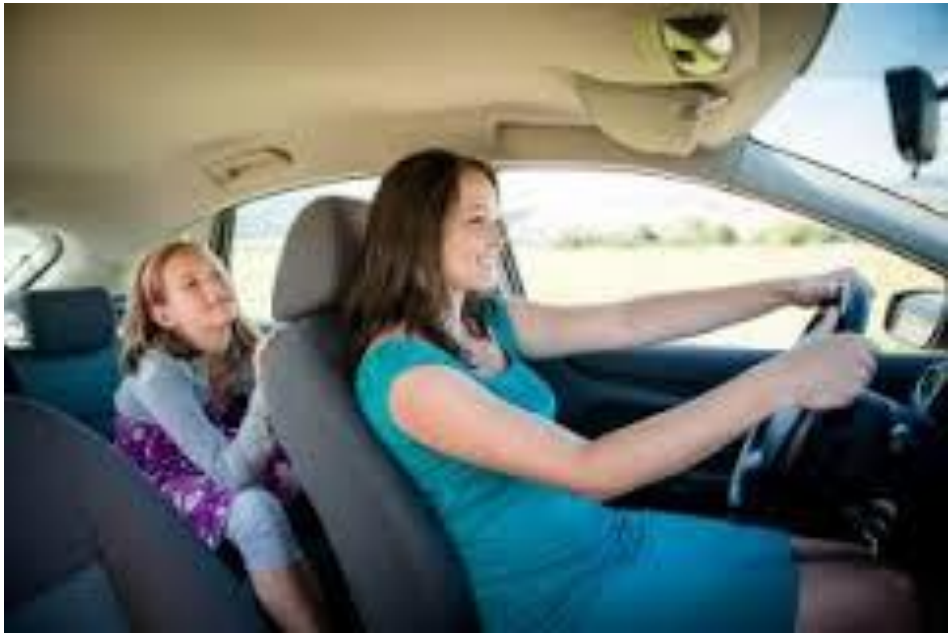

If a police officer observes any person not wearing a seat belt, he may stop the vehicle and give the driver a citation.T or F

True

It is now a primary law and you can be stopped for not complying with the seat belt law.

82.

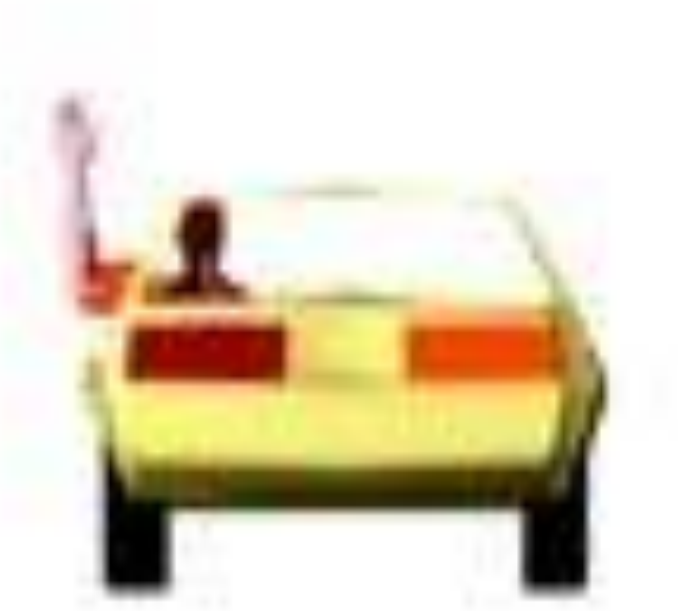

What is the driver signaling?

- **B – A right turn**

83. The advisory speed for this curve is 25 mph. T or F

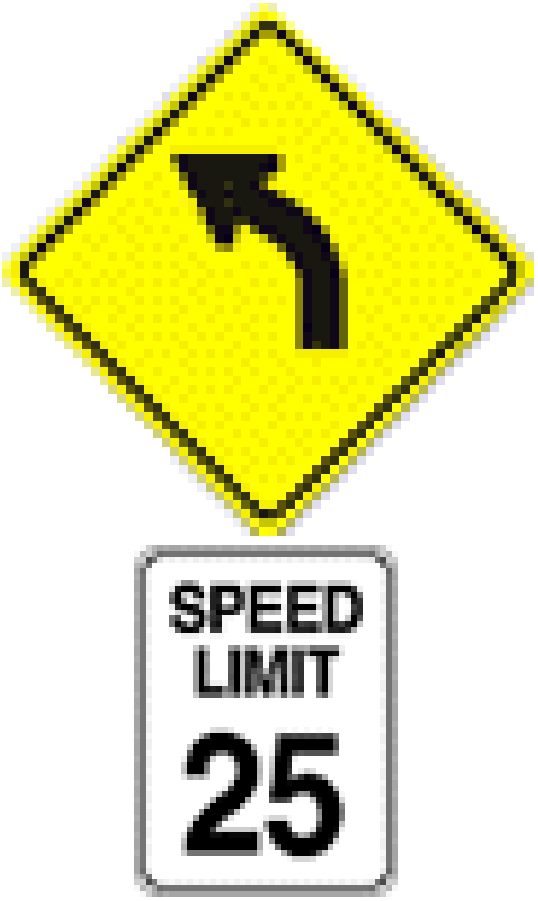

- **True**

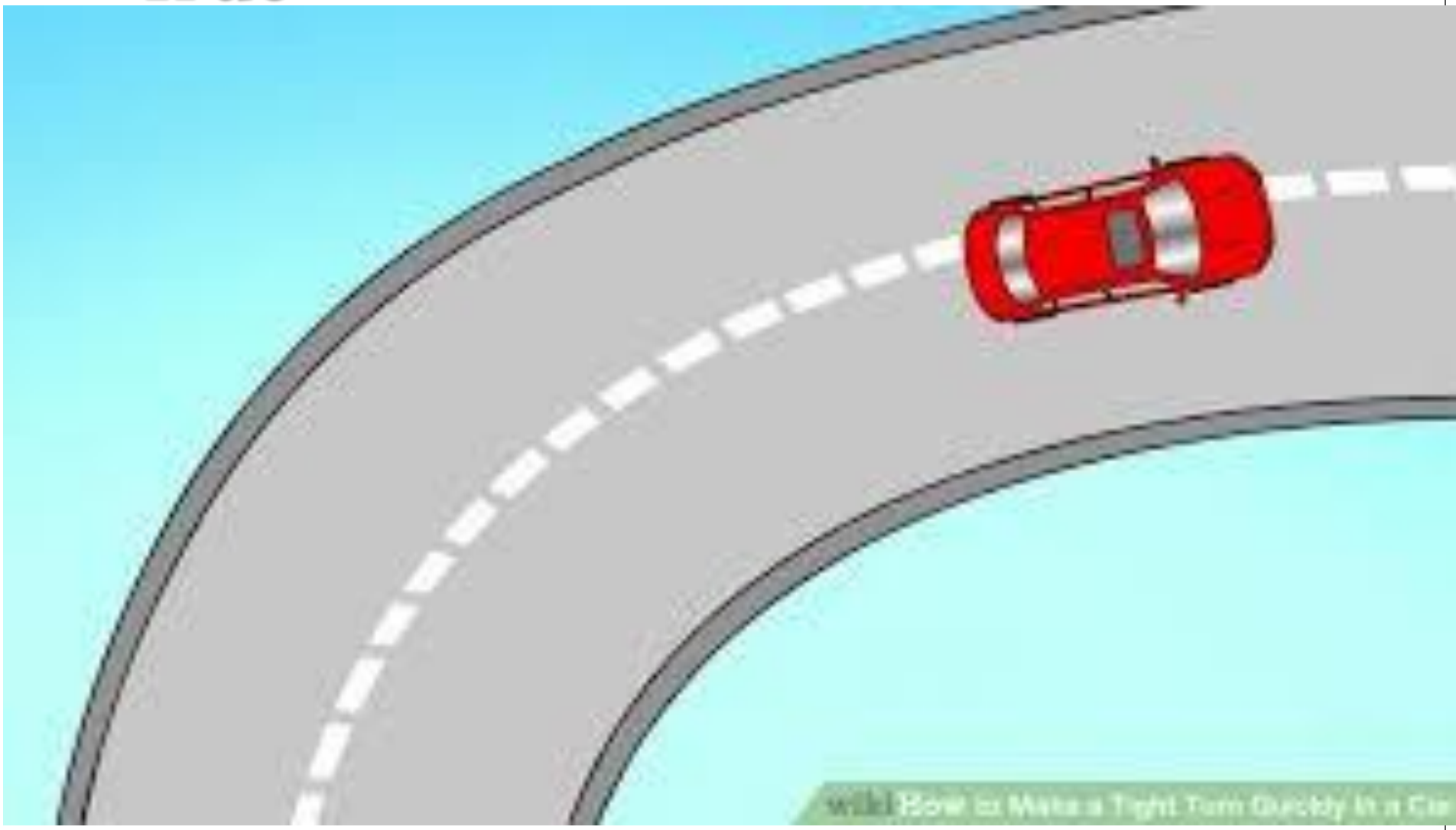

84.

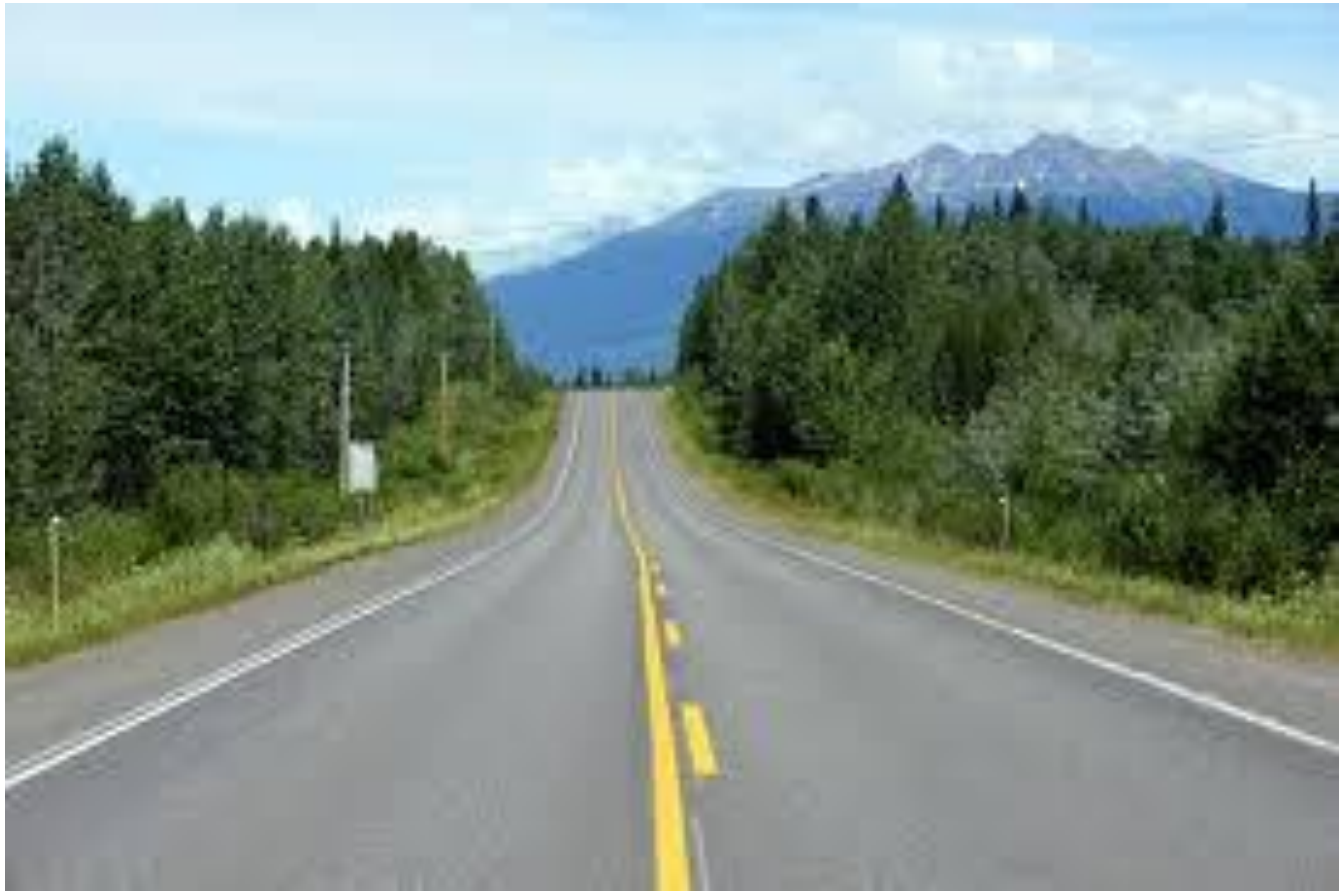

You may increase your speed from 55 mph to 65 mph if you are making a legal pass on a two lane highway with a posted speed of 55mph.

- true

New (Speed in Passing Zone) law

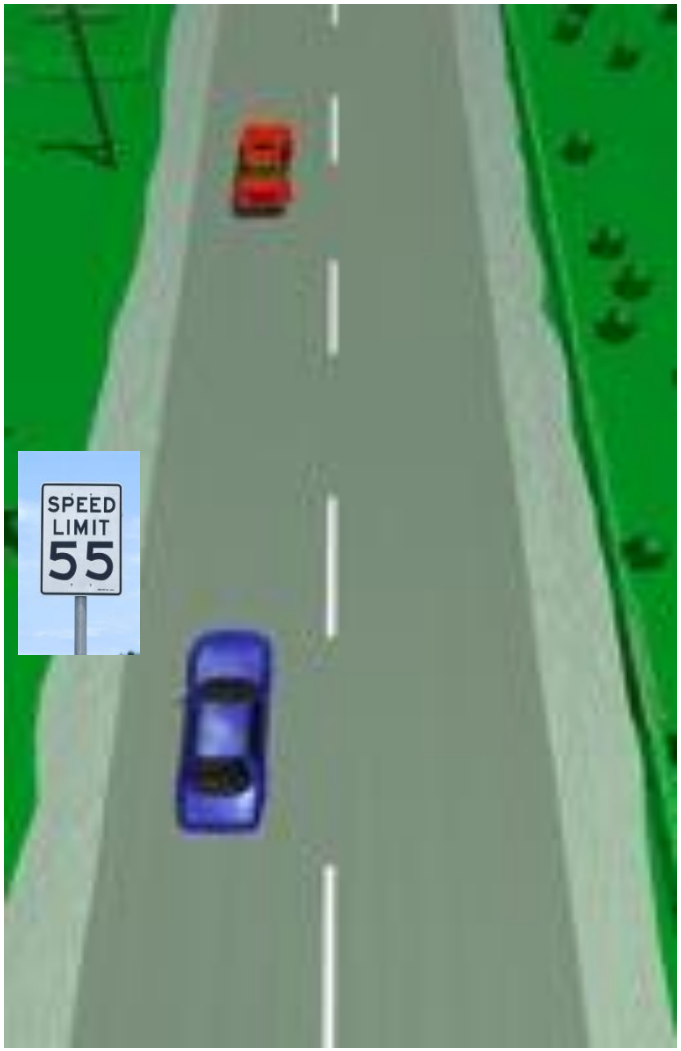

In this diagram the blue car could increase his speed to 65mph in order to complete the passing of the red car.

85.

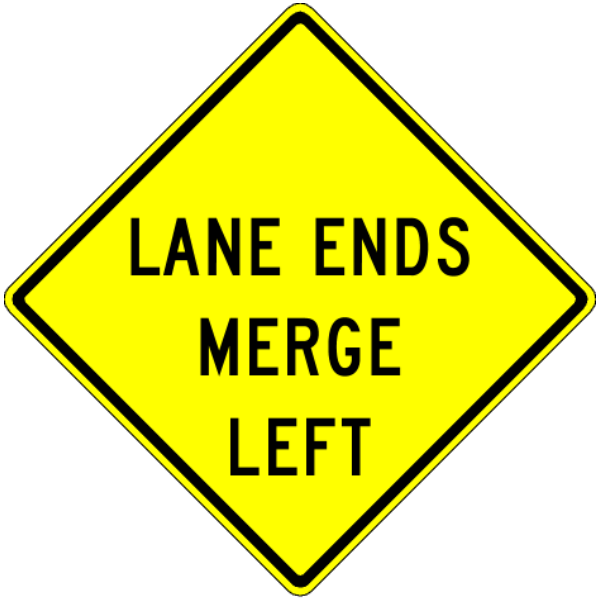

All traffic signs this shape warns me to be alert and use extra caution. T or F

W9-2L

Sign image from the Manual of Traffic Signs <http://www.trafficsign.us/>
This sign image copyright Richard C. Moeur. All rights reserved.

- **True - It is a warning sign.**

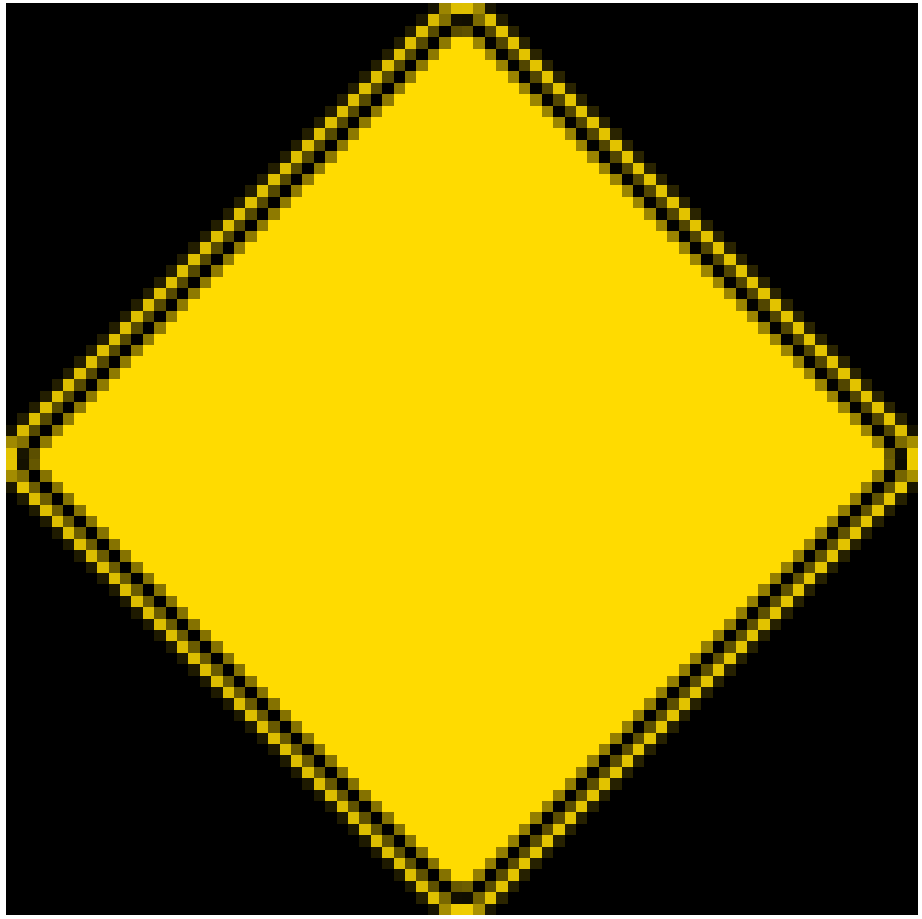

86.

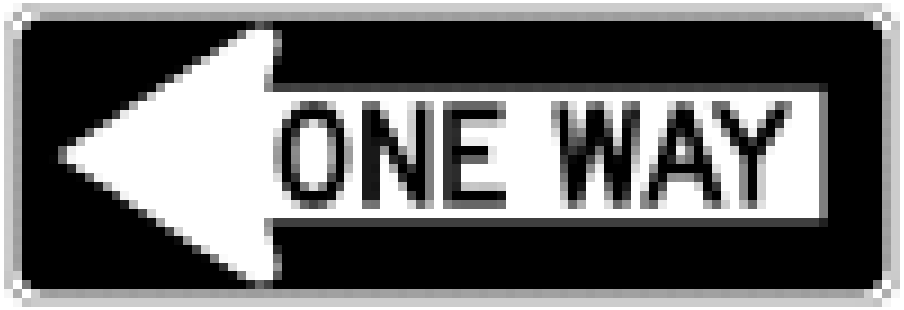

You may travel only in the direction of the arrow. T or F

- **True - You are on a one-way road.**

87. All round signs are stop signs.

T or F

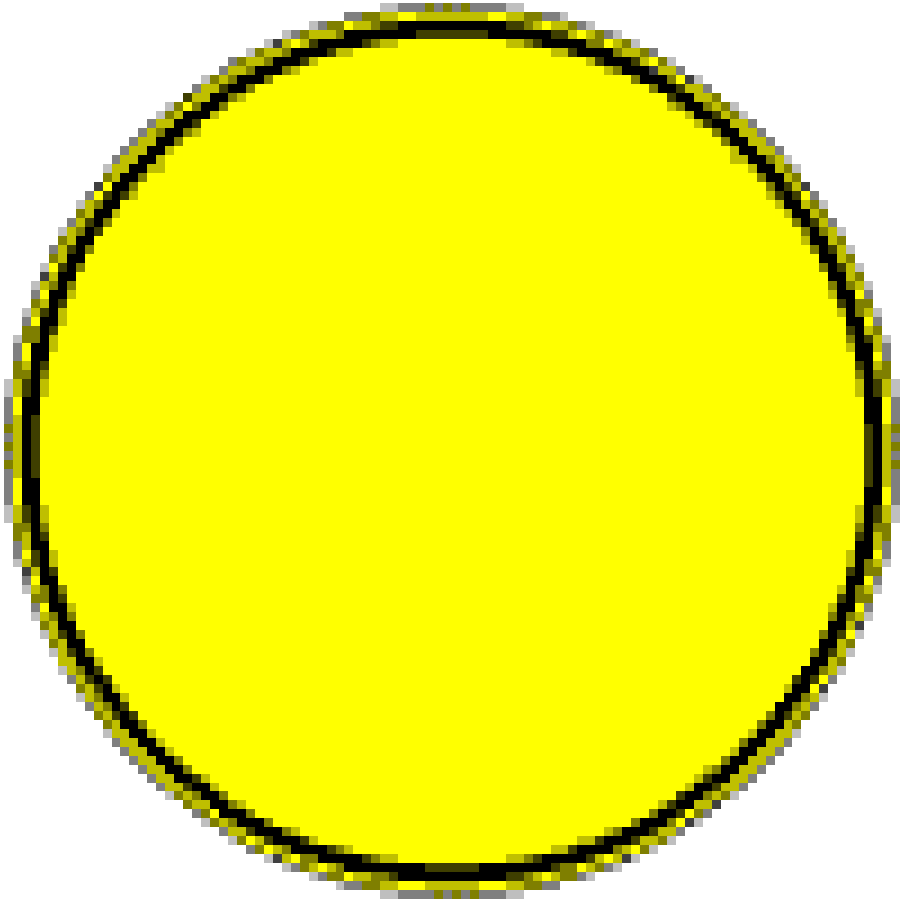

- **False - They are RR Xing signs.**

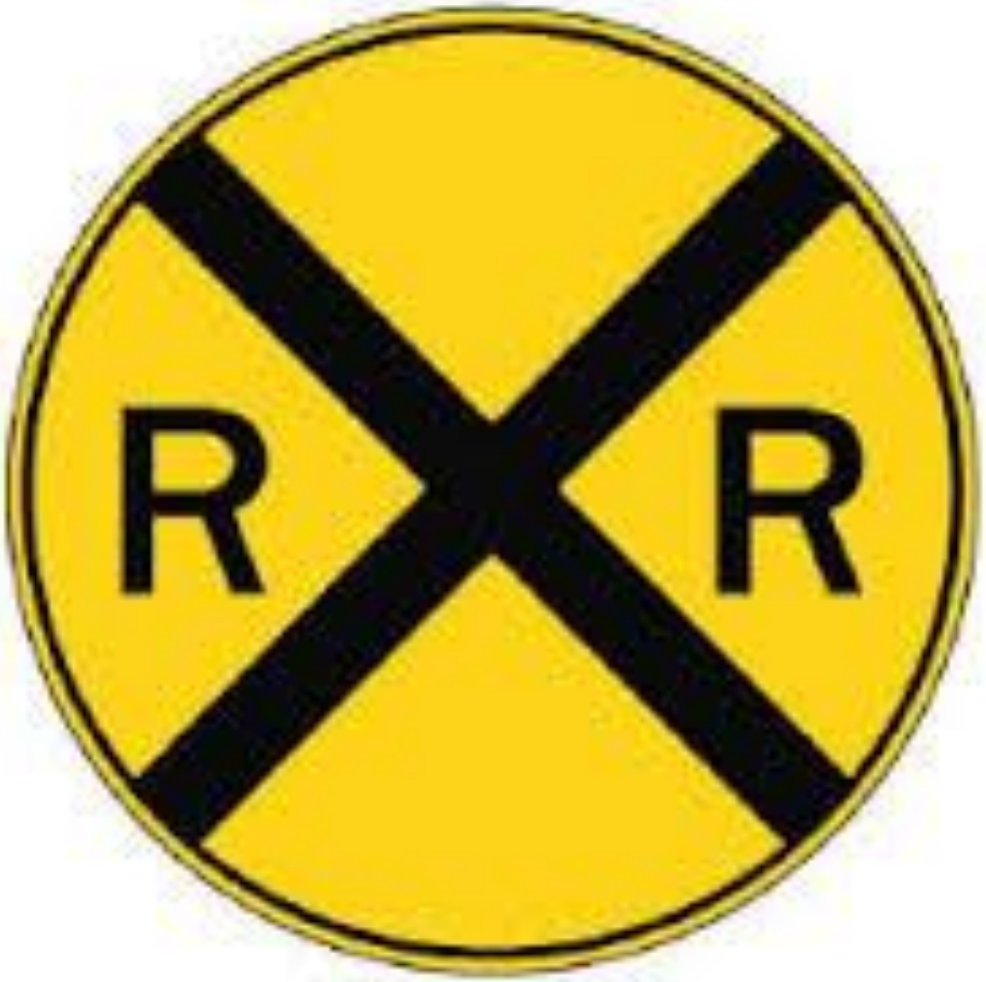

88. You are coming to an area where the divided highway ends. T or F

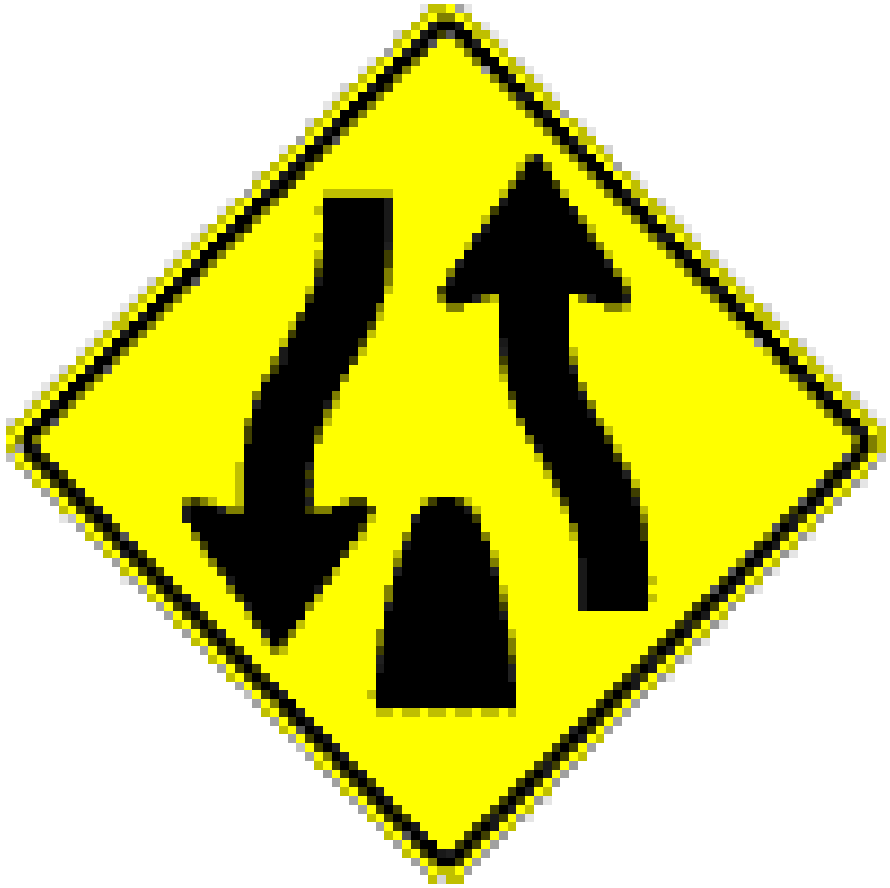

- **True**

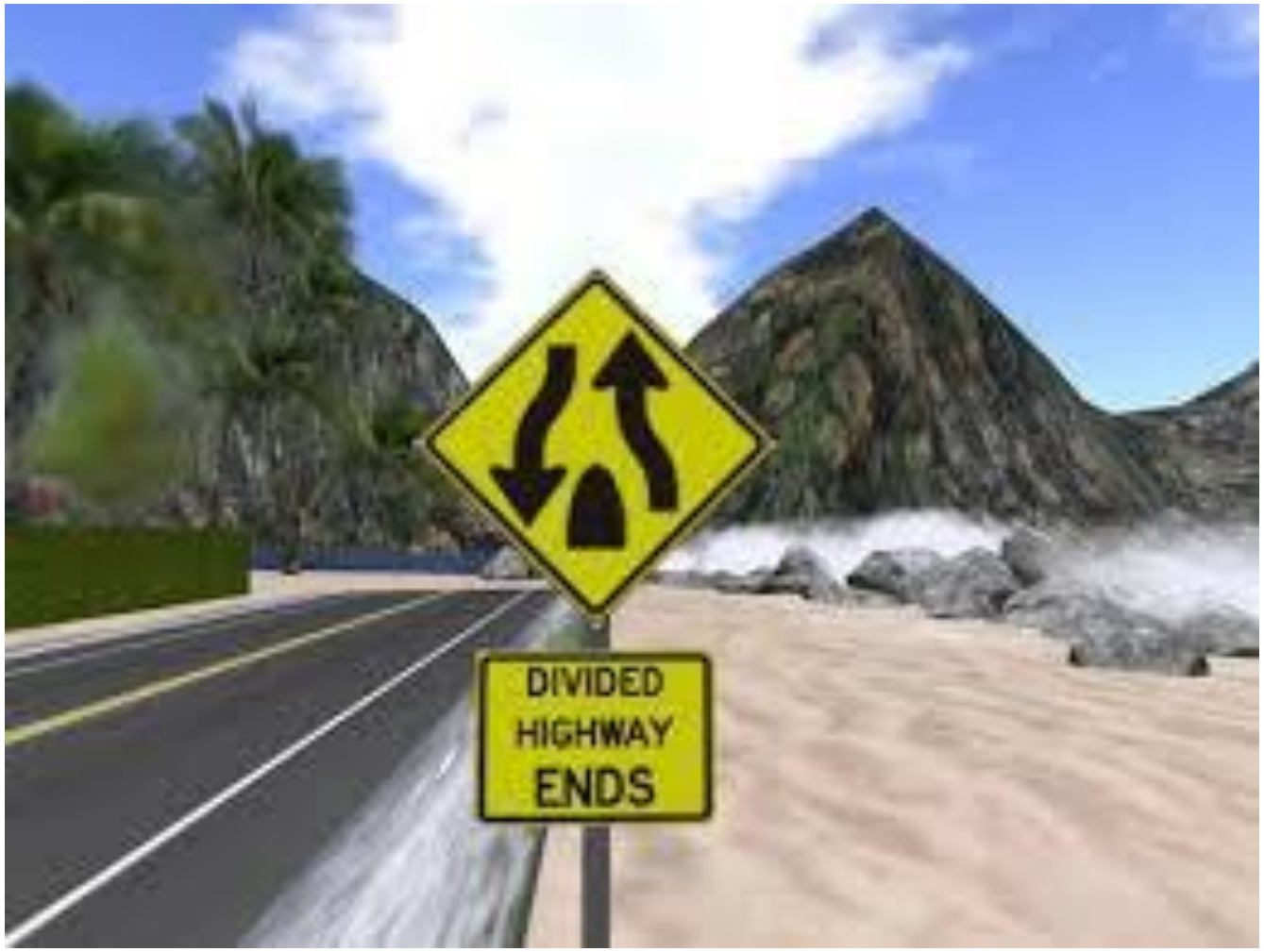

89. Signs of this shape are called guidance and informational signs. T or F

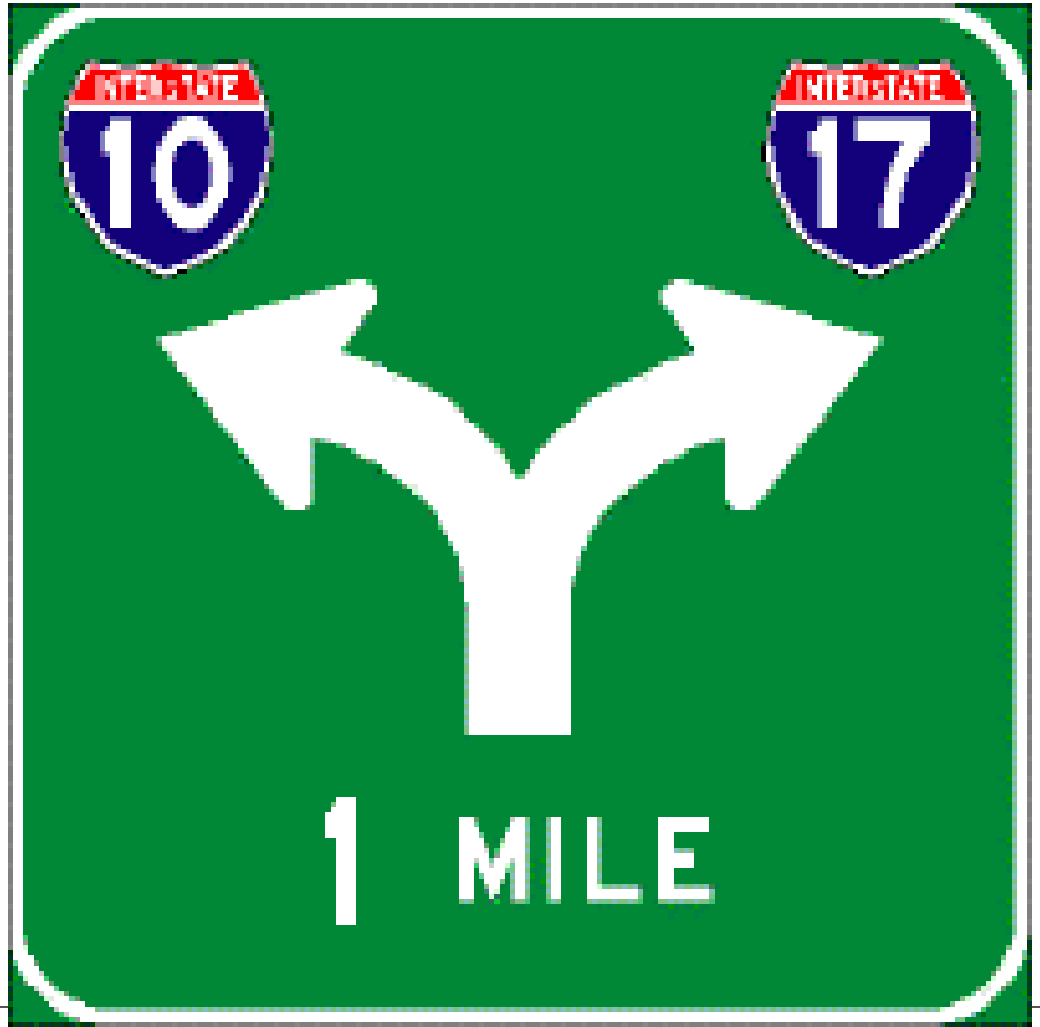

- **True**

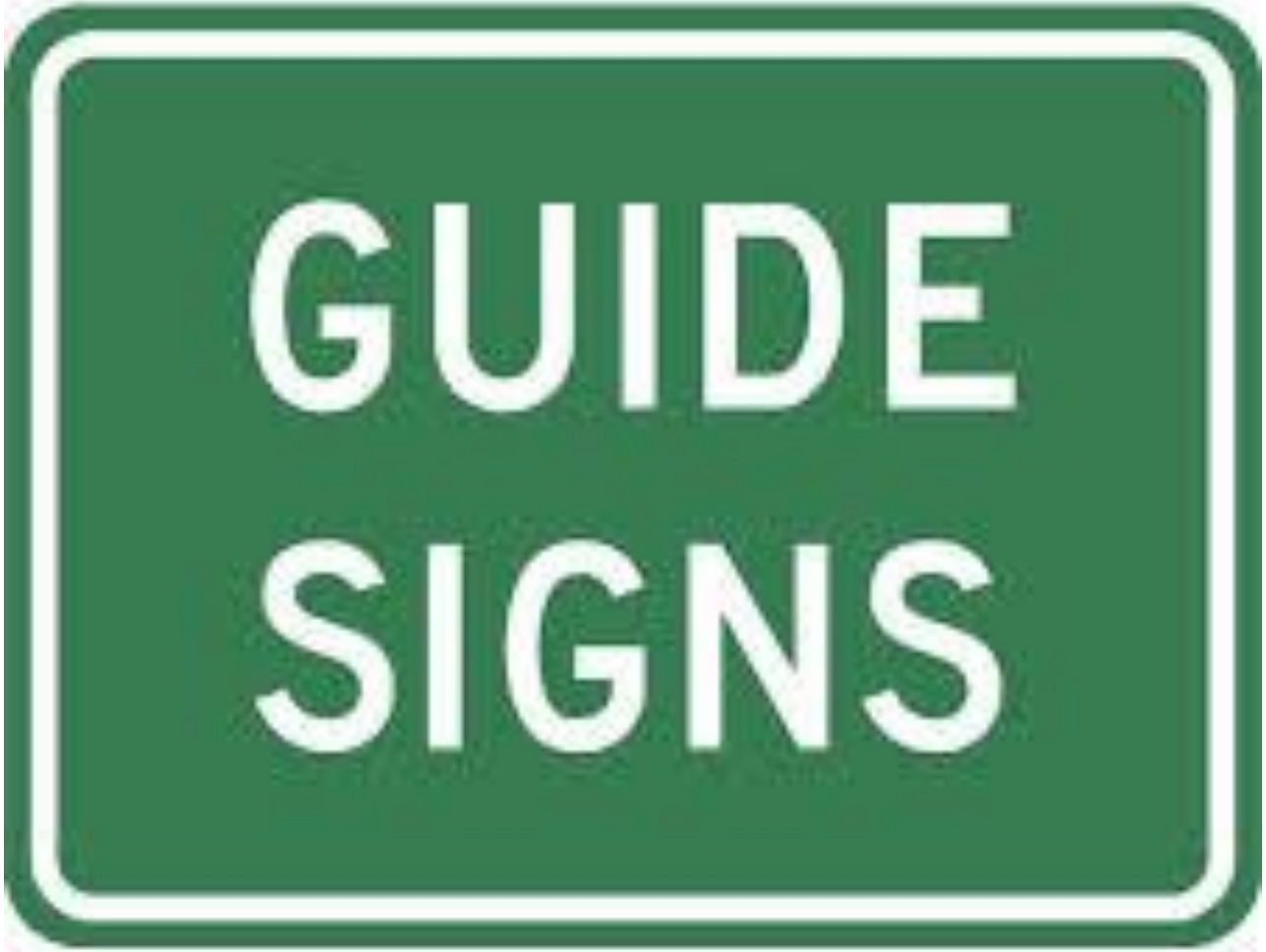

90. I may always go 55mph on this road.T or F

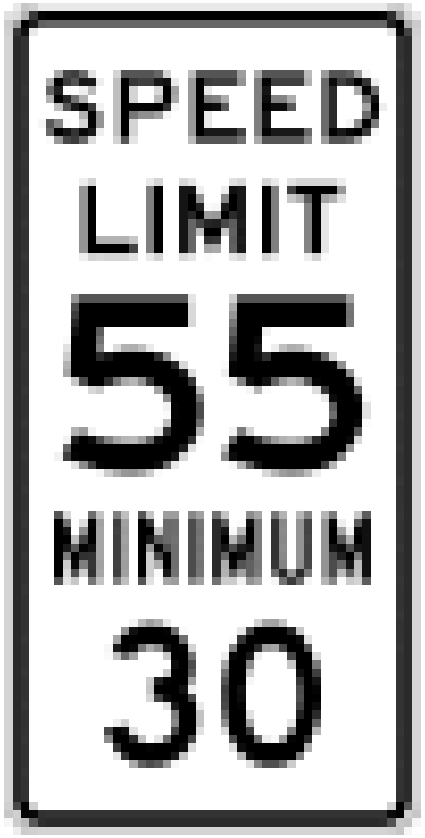

- **False- Only under normal driving conditions.**

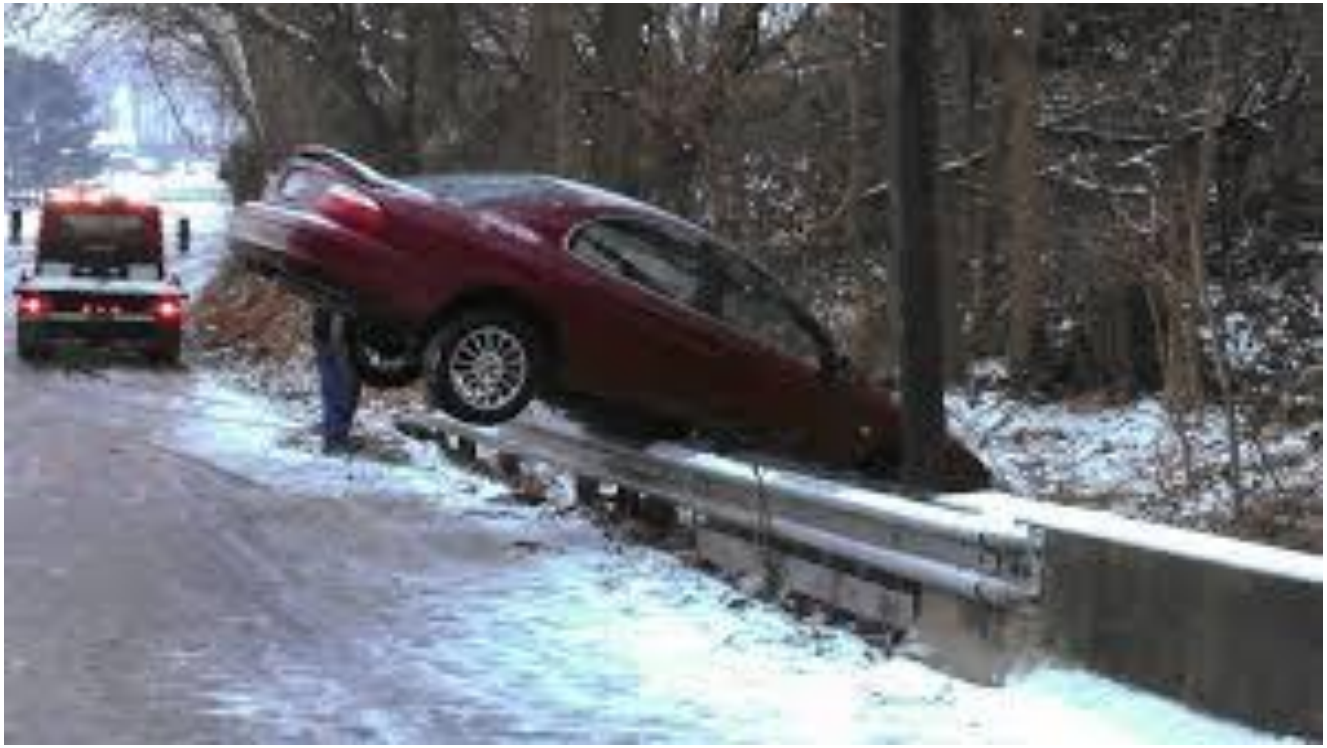

91.

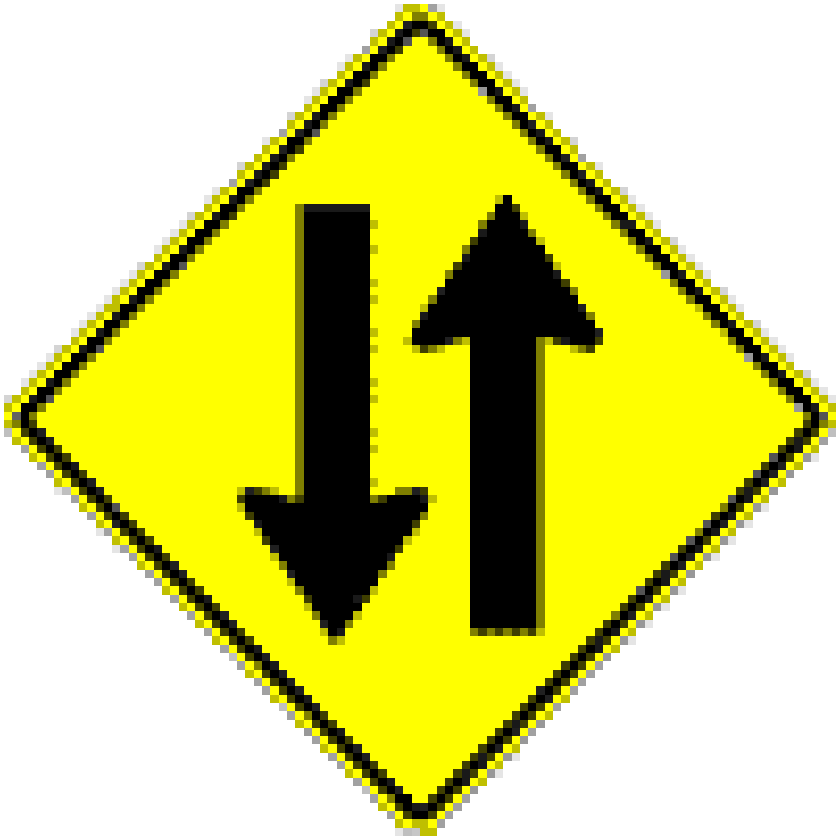

You are entering a two way road with traffic moving in both directions. T or F

- **True – You will find this sign when a divided highway ends and you are on a two way road.**

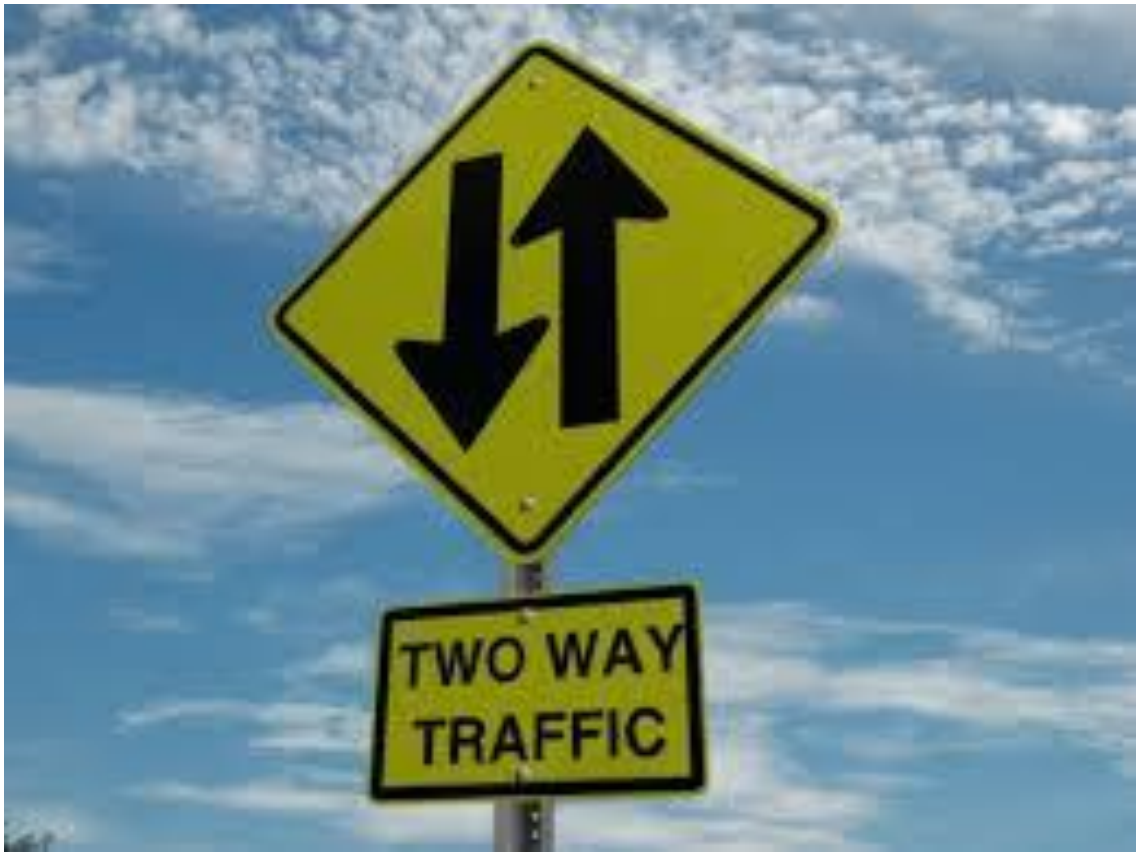

92. A no passing zone is effect for the blue car on the right T or F

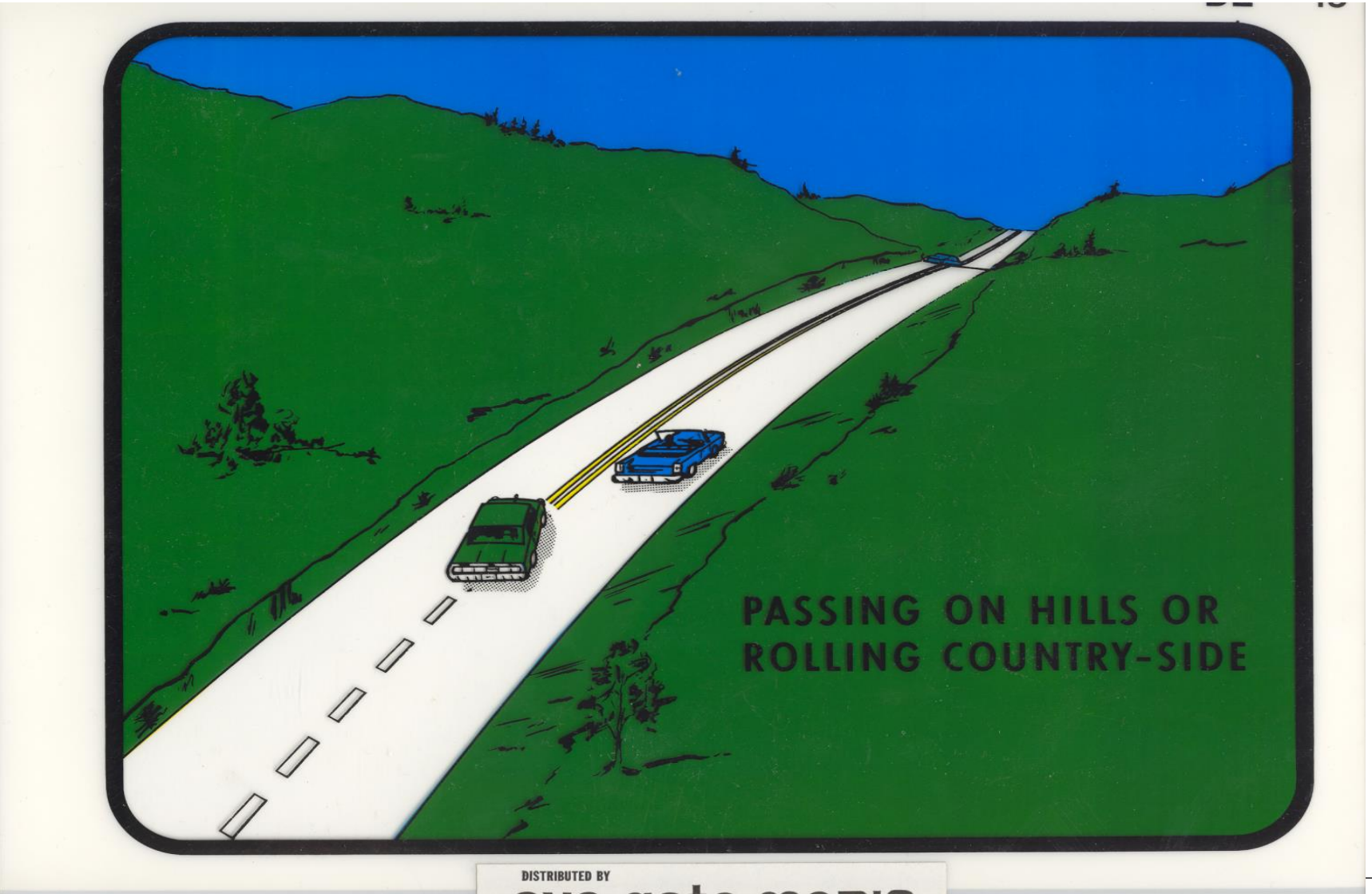

- **True**

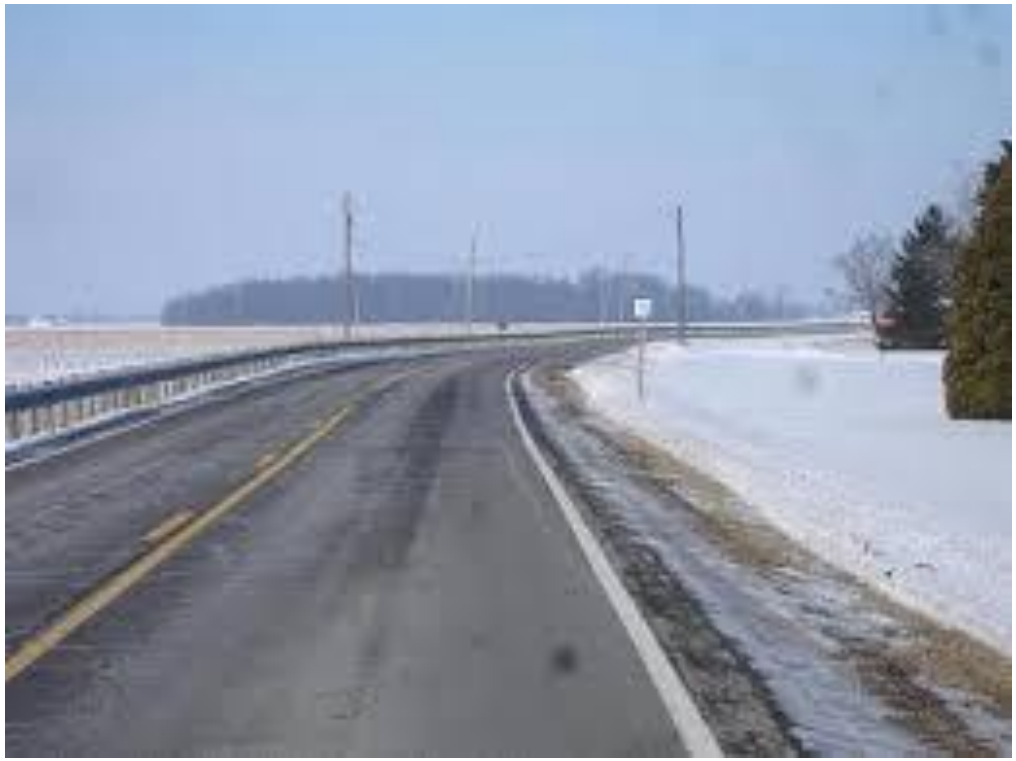

93. What maneuvers are prohibited at a "Reduced Conflict Intersection"

A. Right turns

B. Left turns

C. Going straight across

D. Both B and C

Both B and C

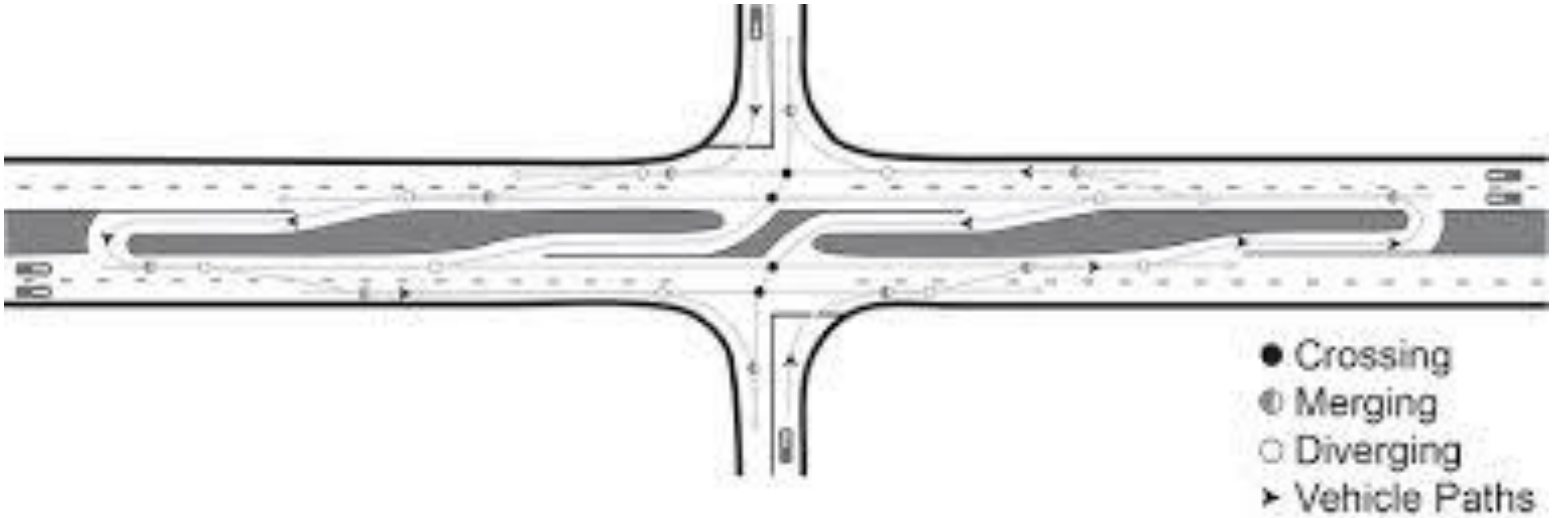

94. This is a yield sign. T or F

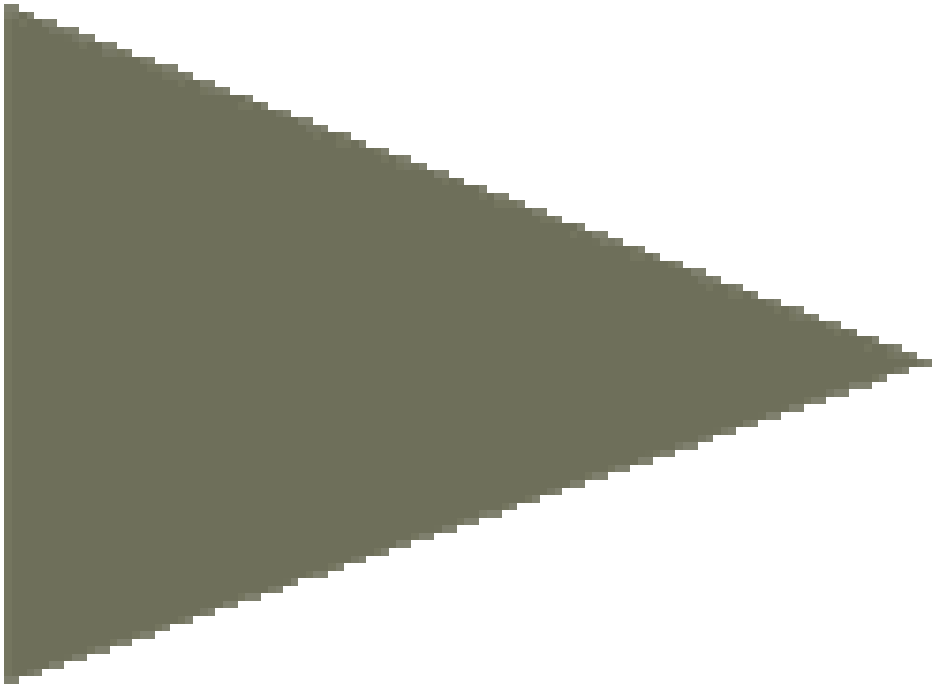

- **False – No passing zone sign**

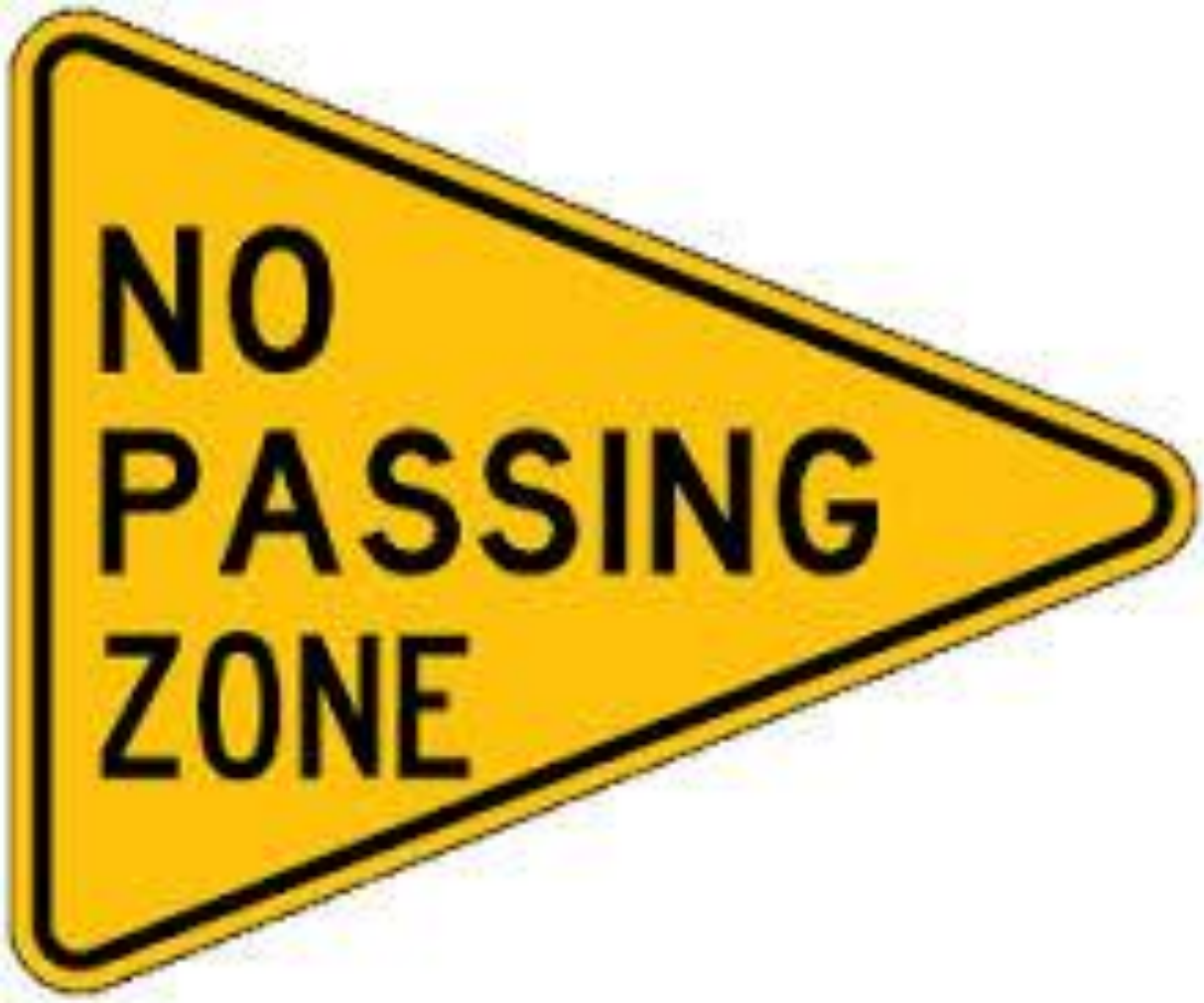

95. You may not turn on a red light at this intersection. T or F

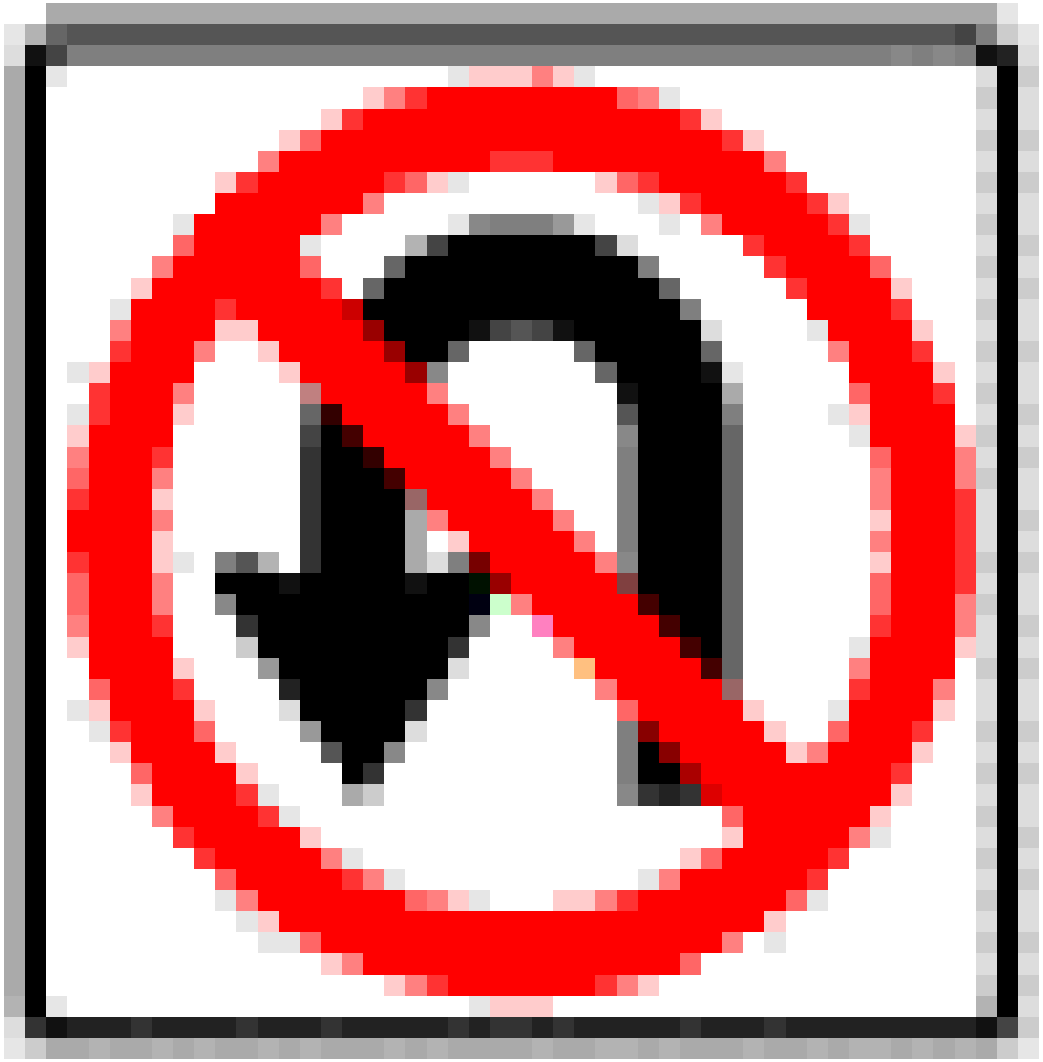

- False no U-turn

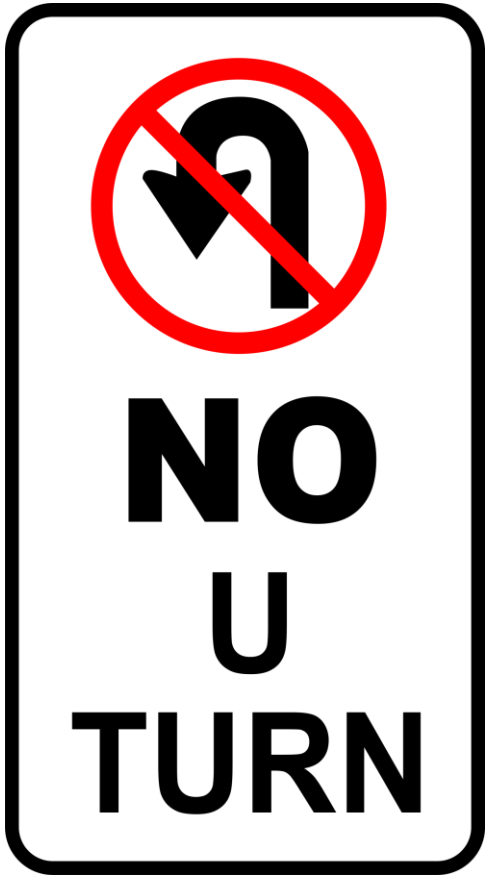

96. This sign means you may not drive under 30 mph

T or F

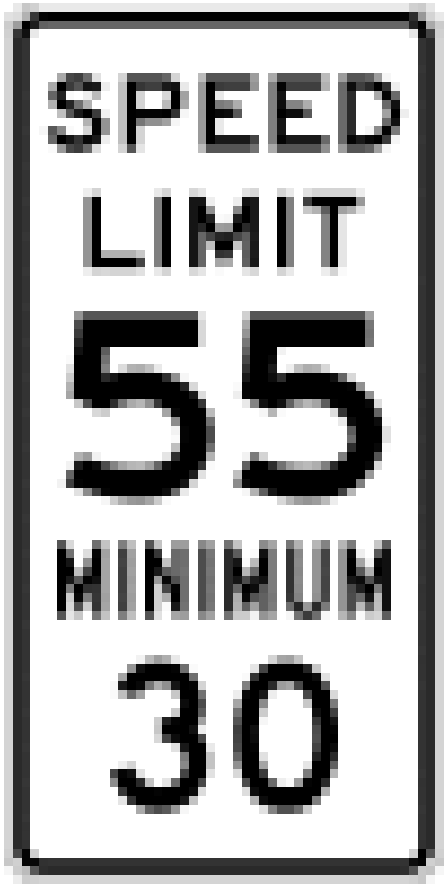

- **true –**

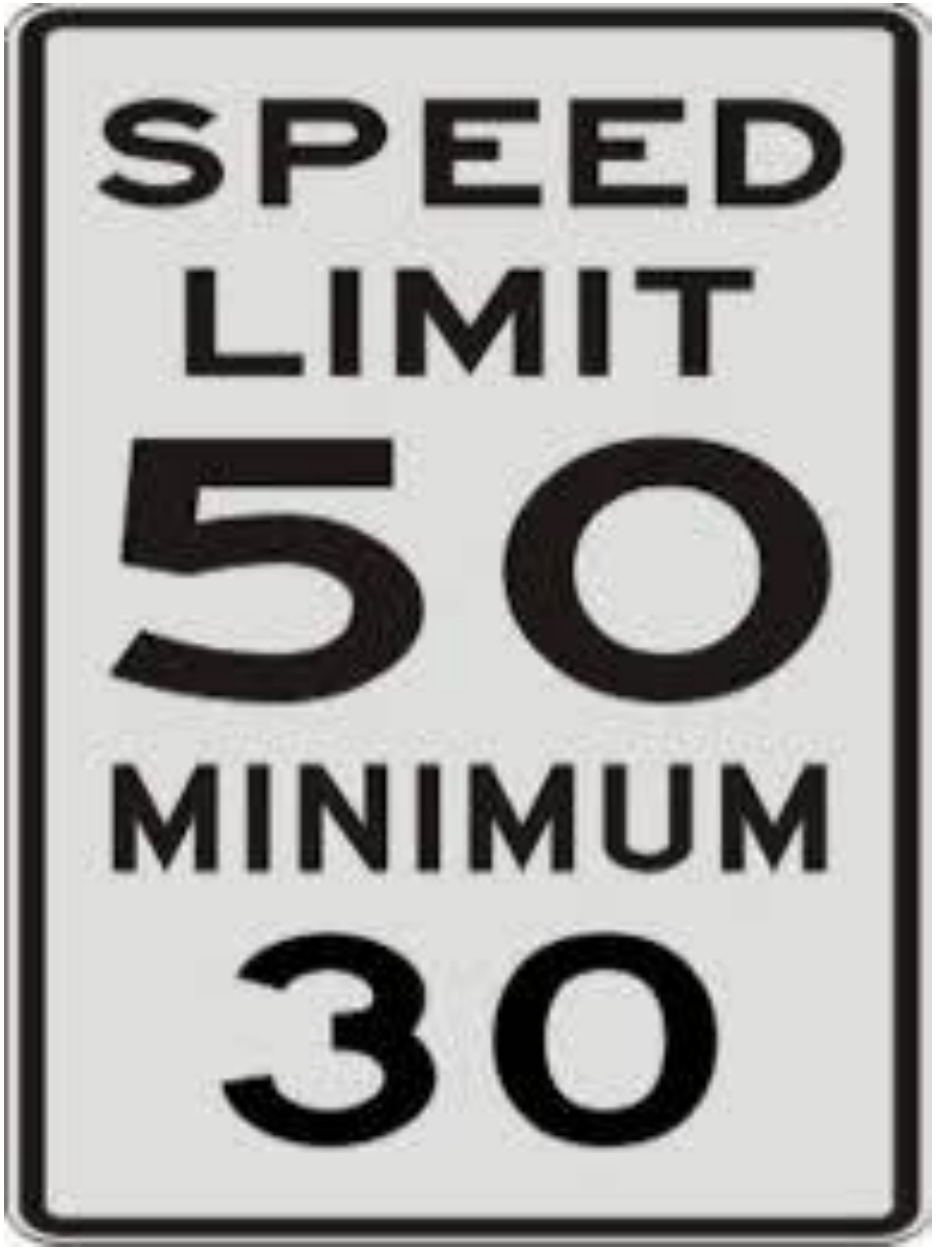

97. This road is slippery when wet.

T or F

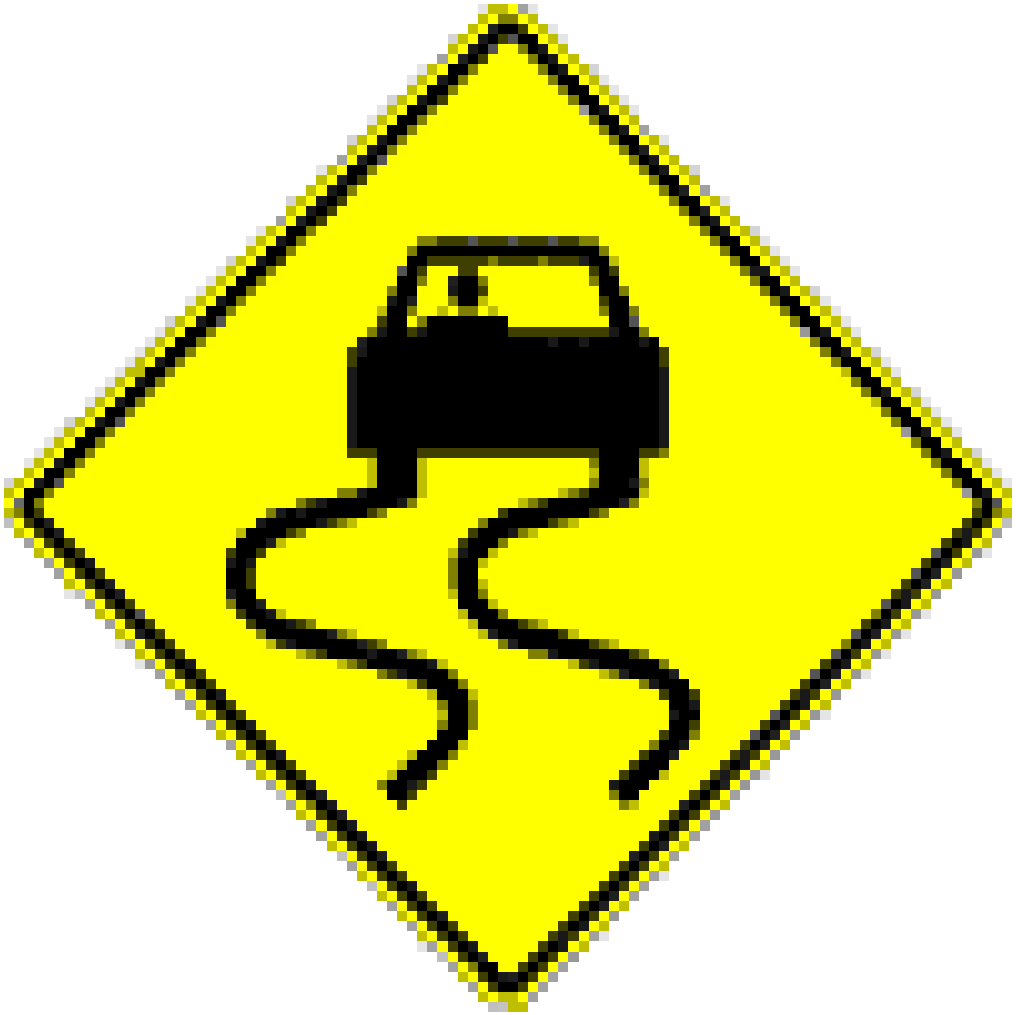

- True

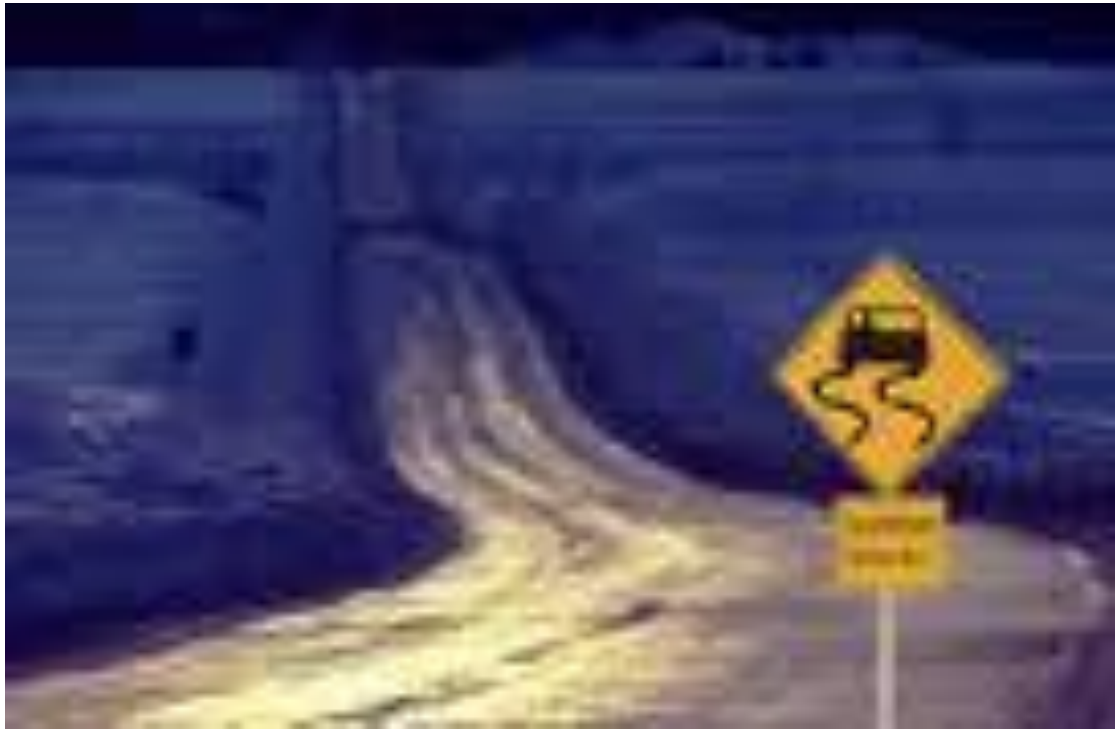

98. Another road enters from the right. T or F

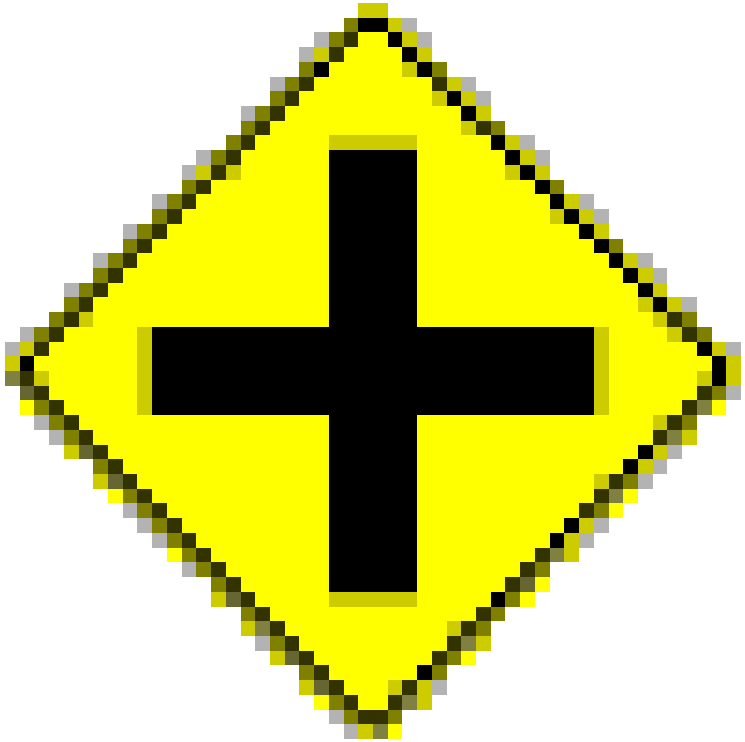

- **False – Crossing road**

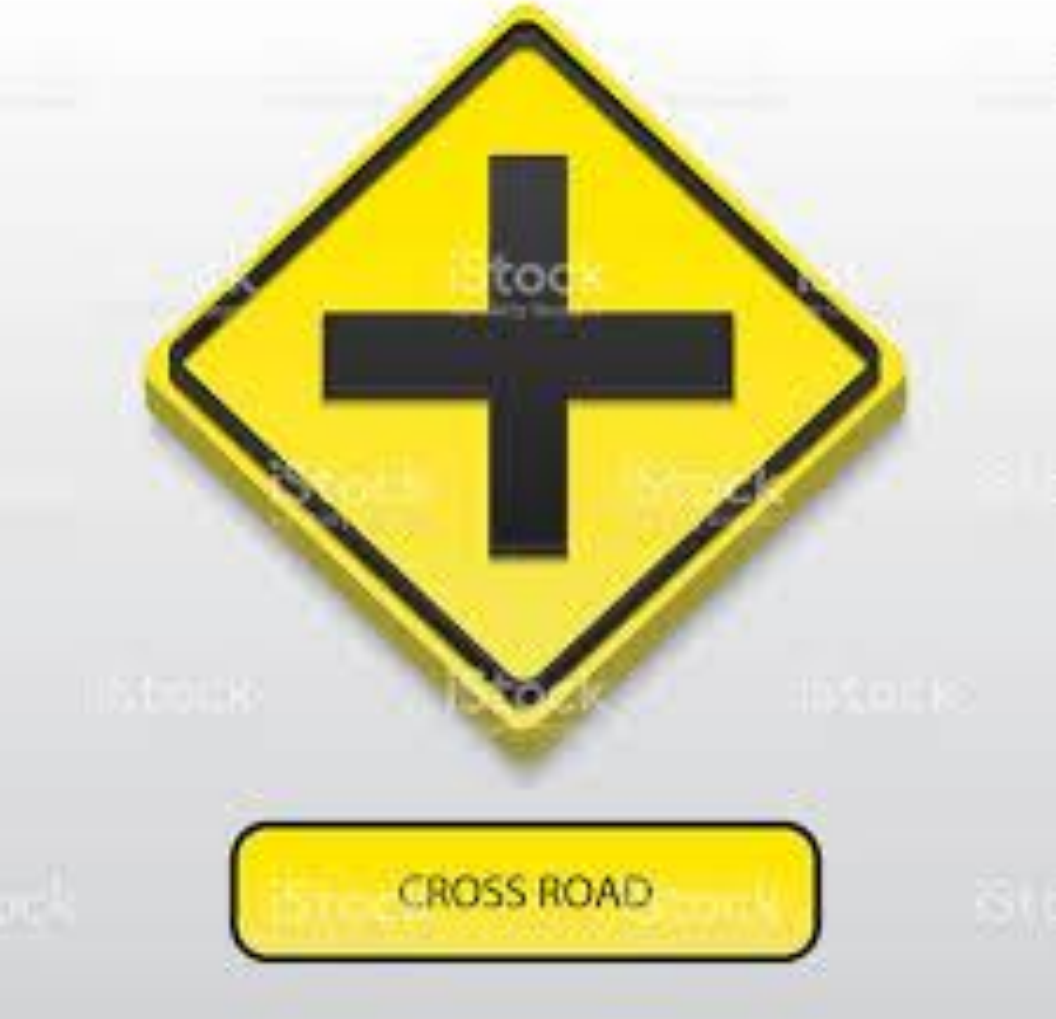

99. This sign means there is a winding road ahead. T or F

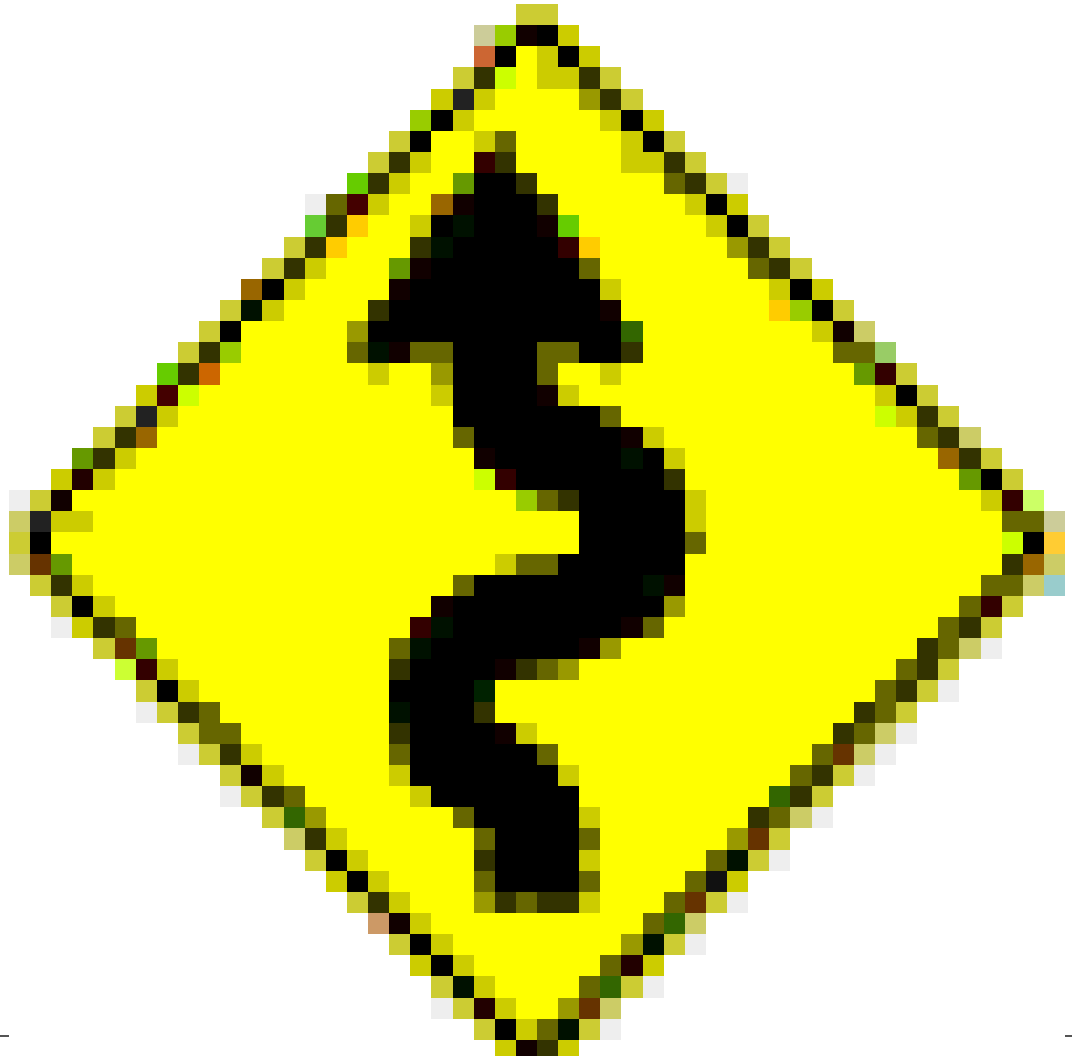

- True

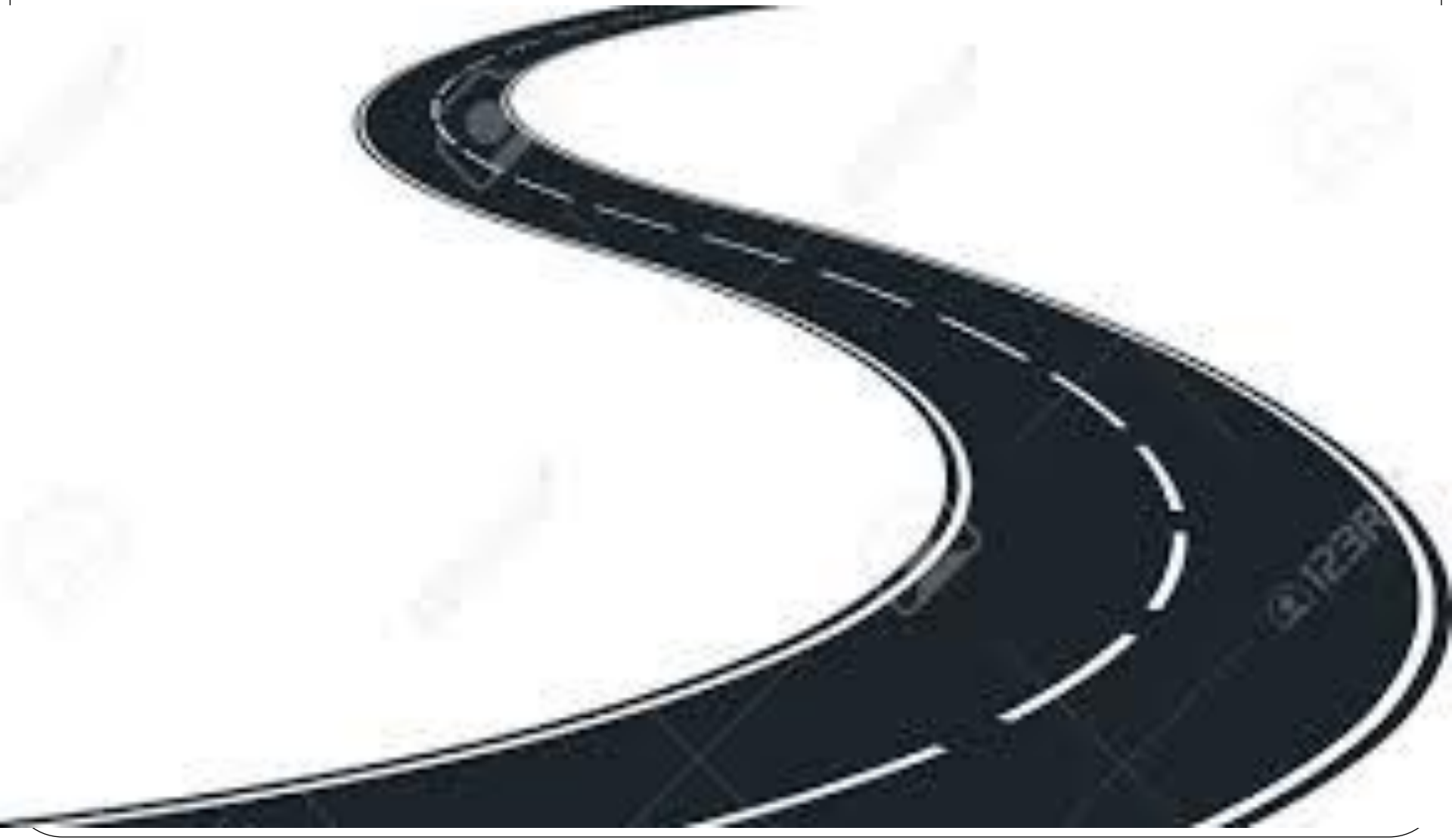

100. Stay to the right of the median. T or F

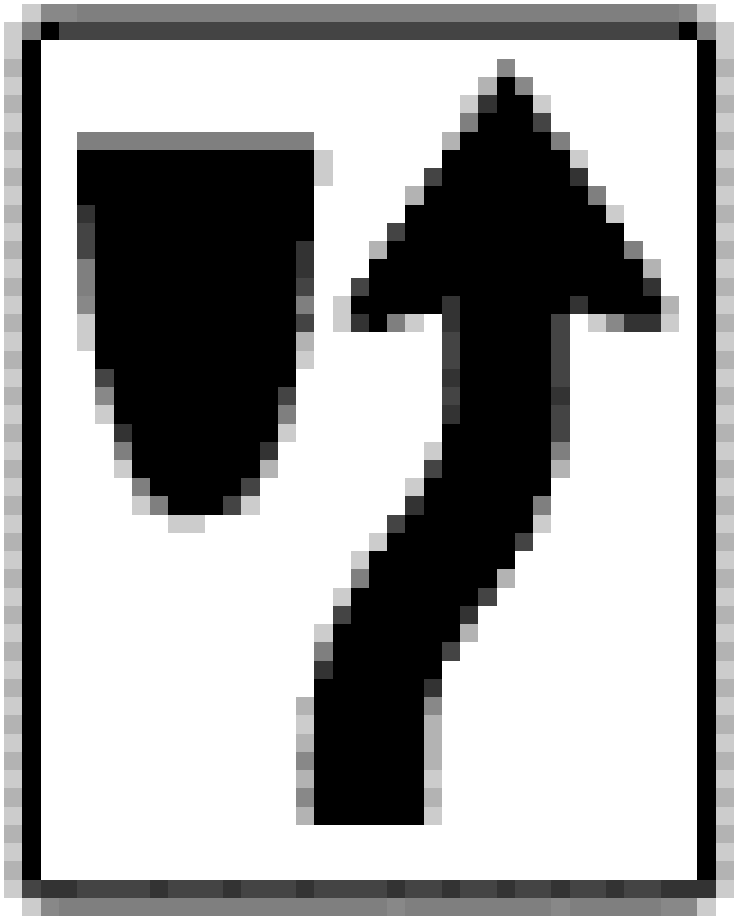

- **True.**

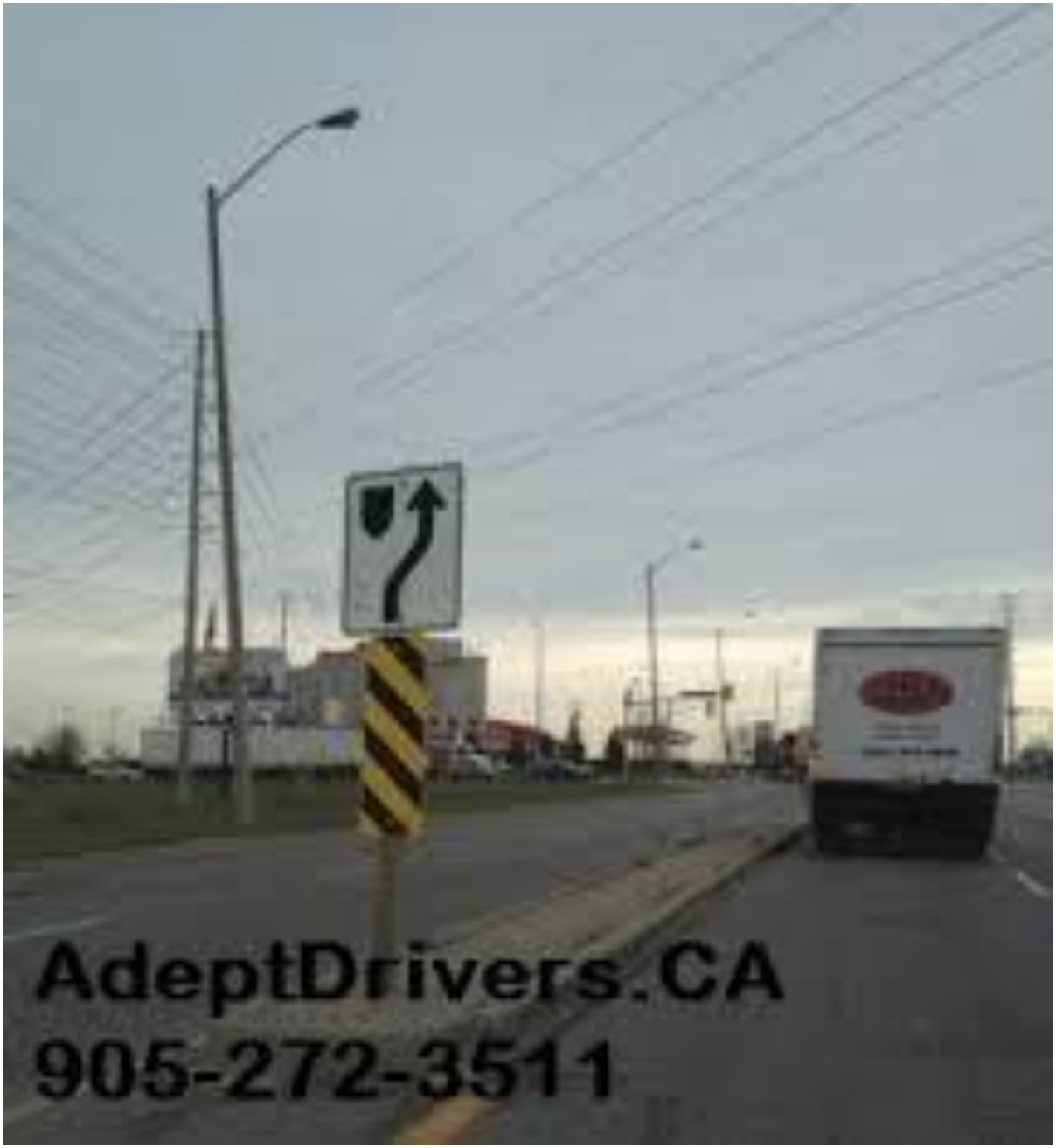

101. This sign is brown with white lettering. T or F

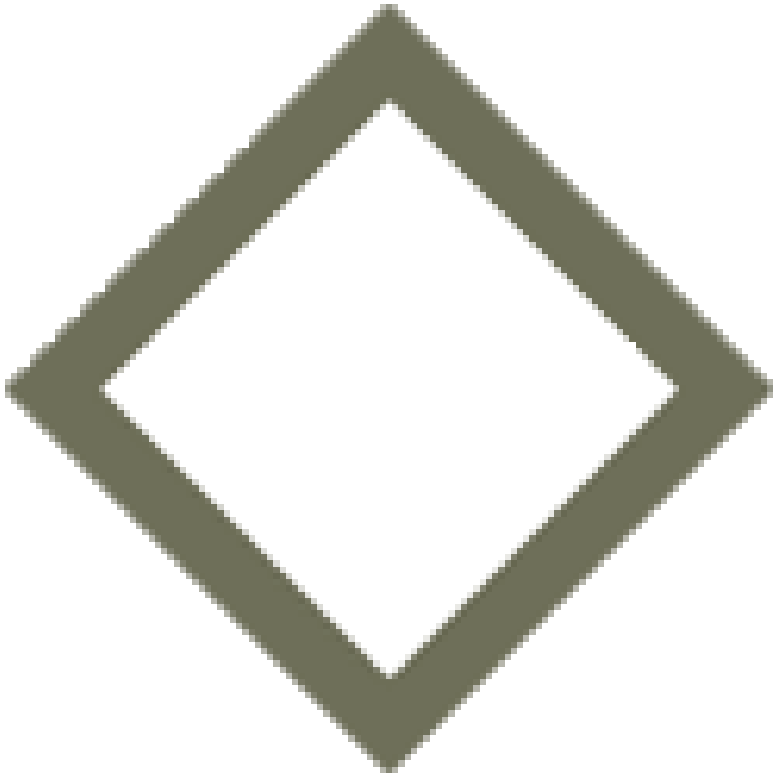

- **False**

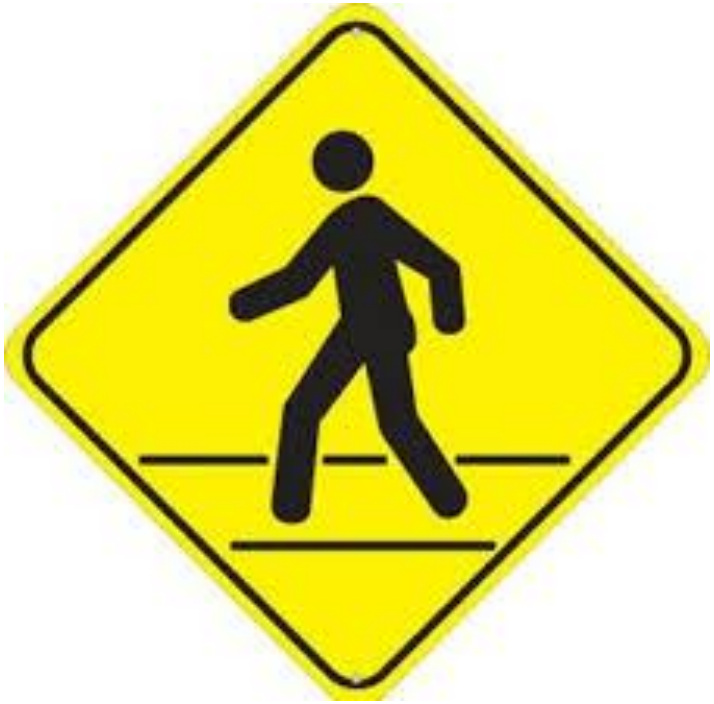

102.

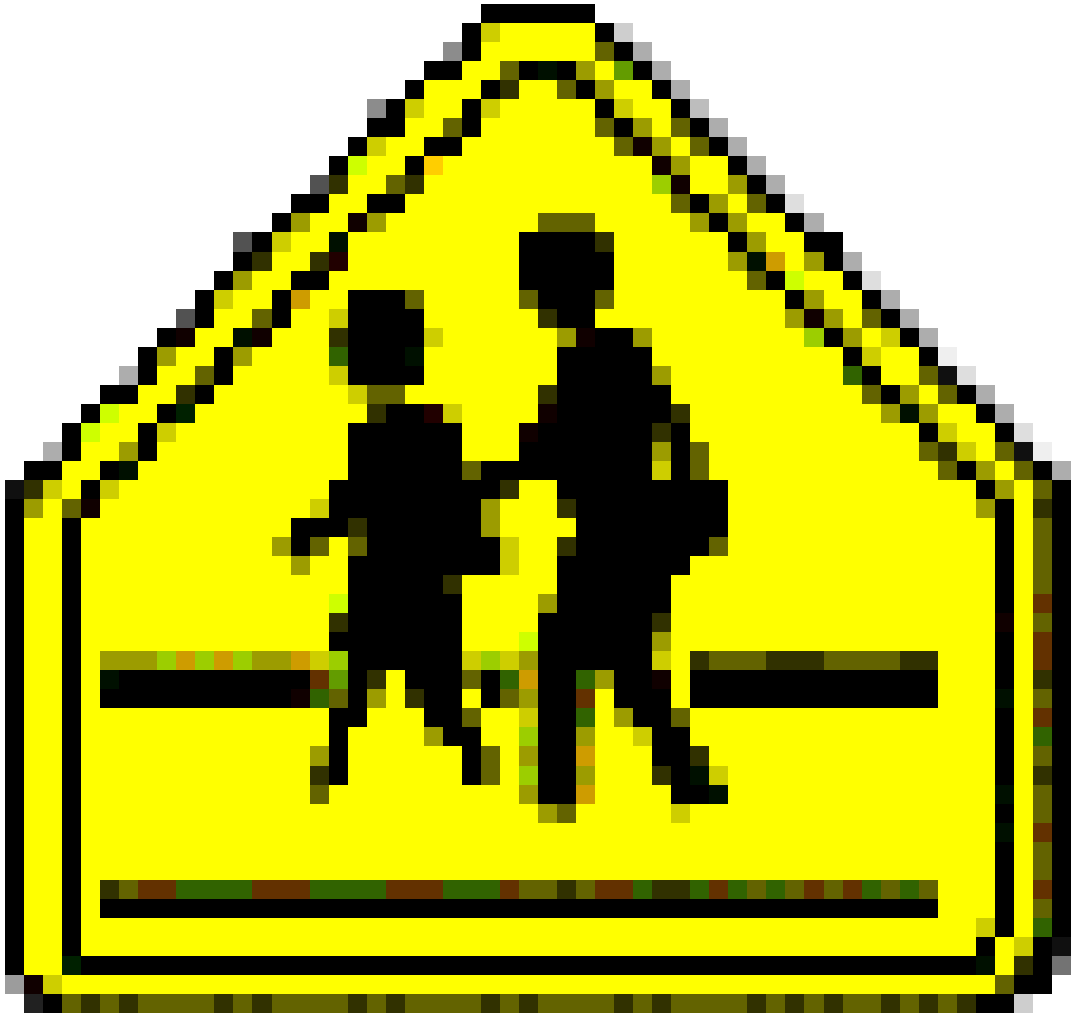

I only have to be careful during school days. T or F

- False – Always be cautious at warning signs

103. I must come to a complete stop at this sign at all times. T or F

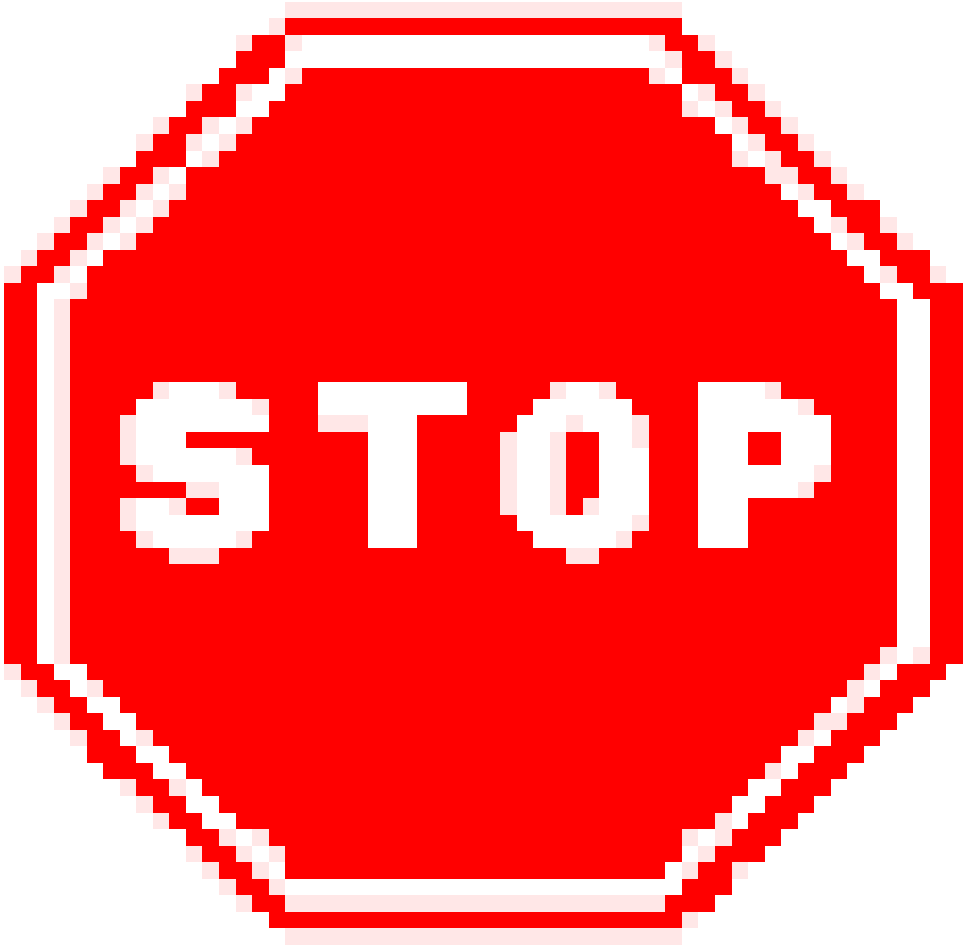

- **True**

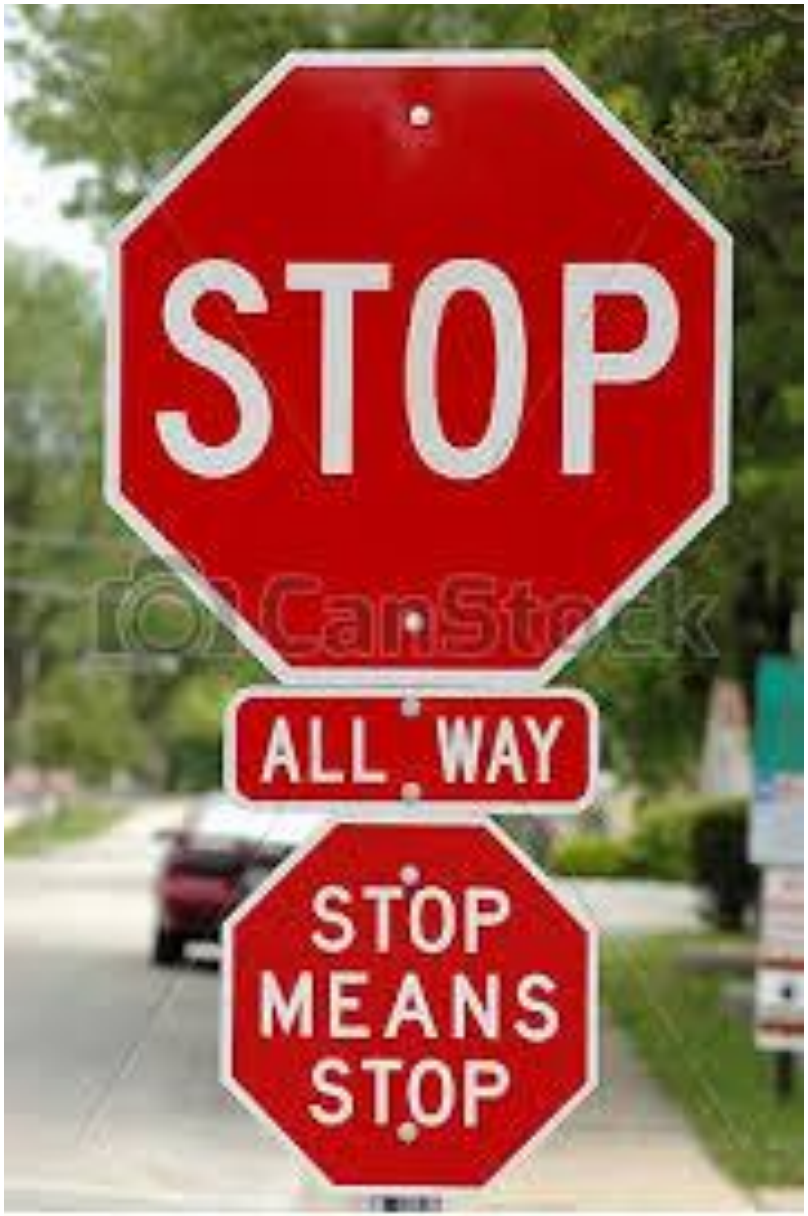

104. This sign means I only have to slow down if I see men working. T or F

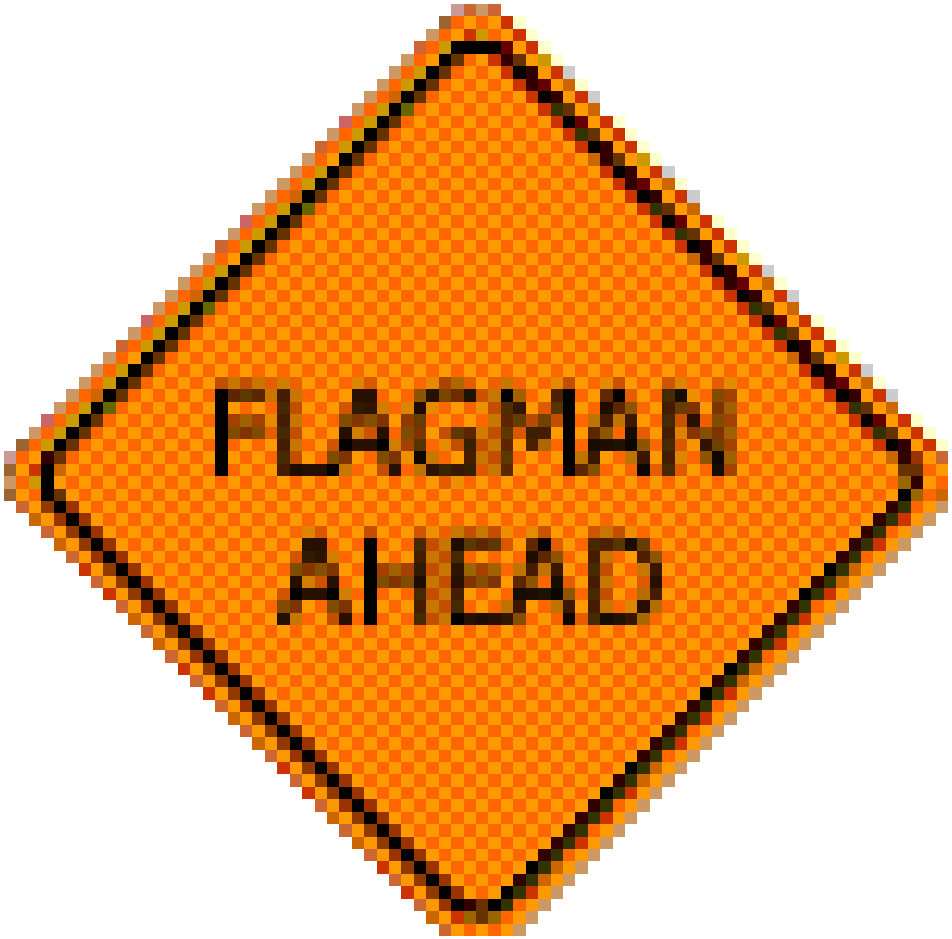

- **False – Always drive cautiously at construction signs.**

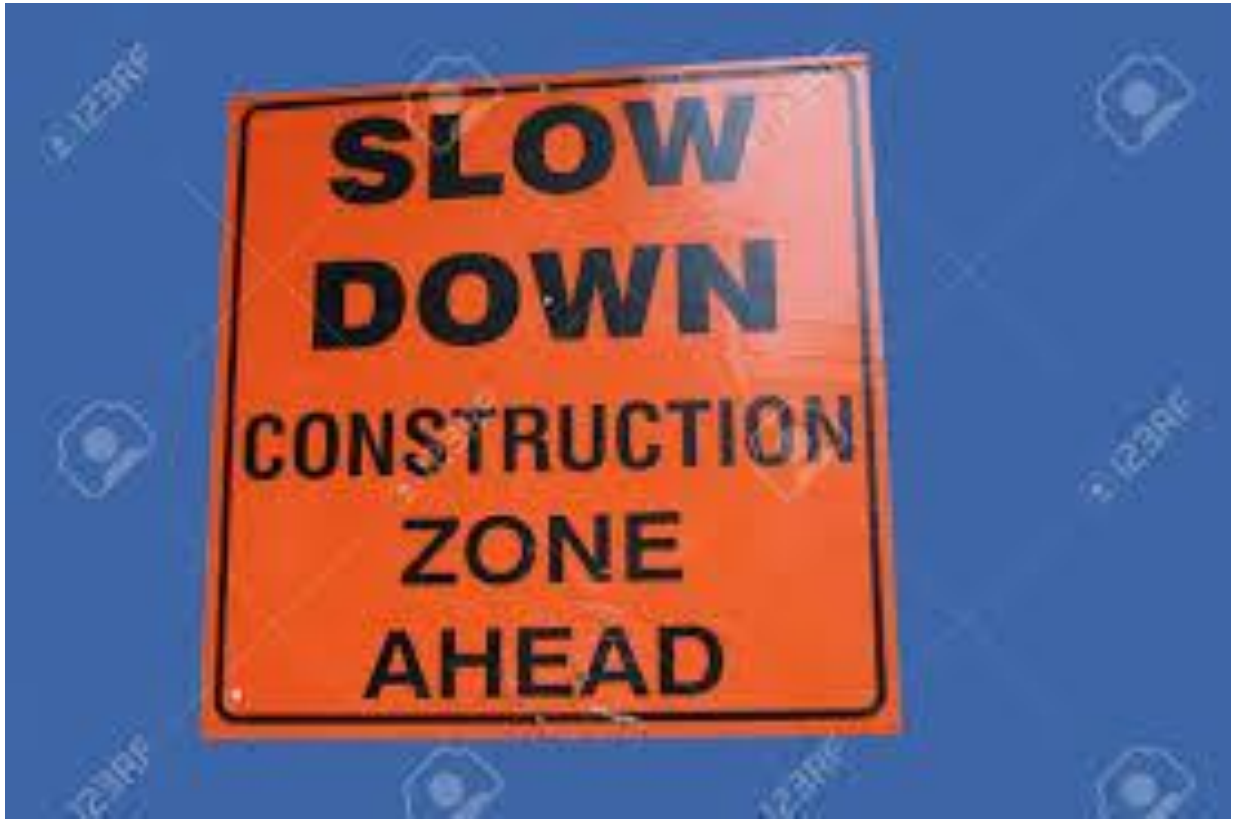

105.

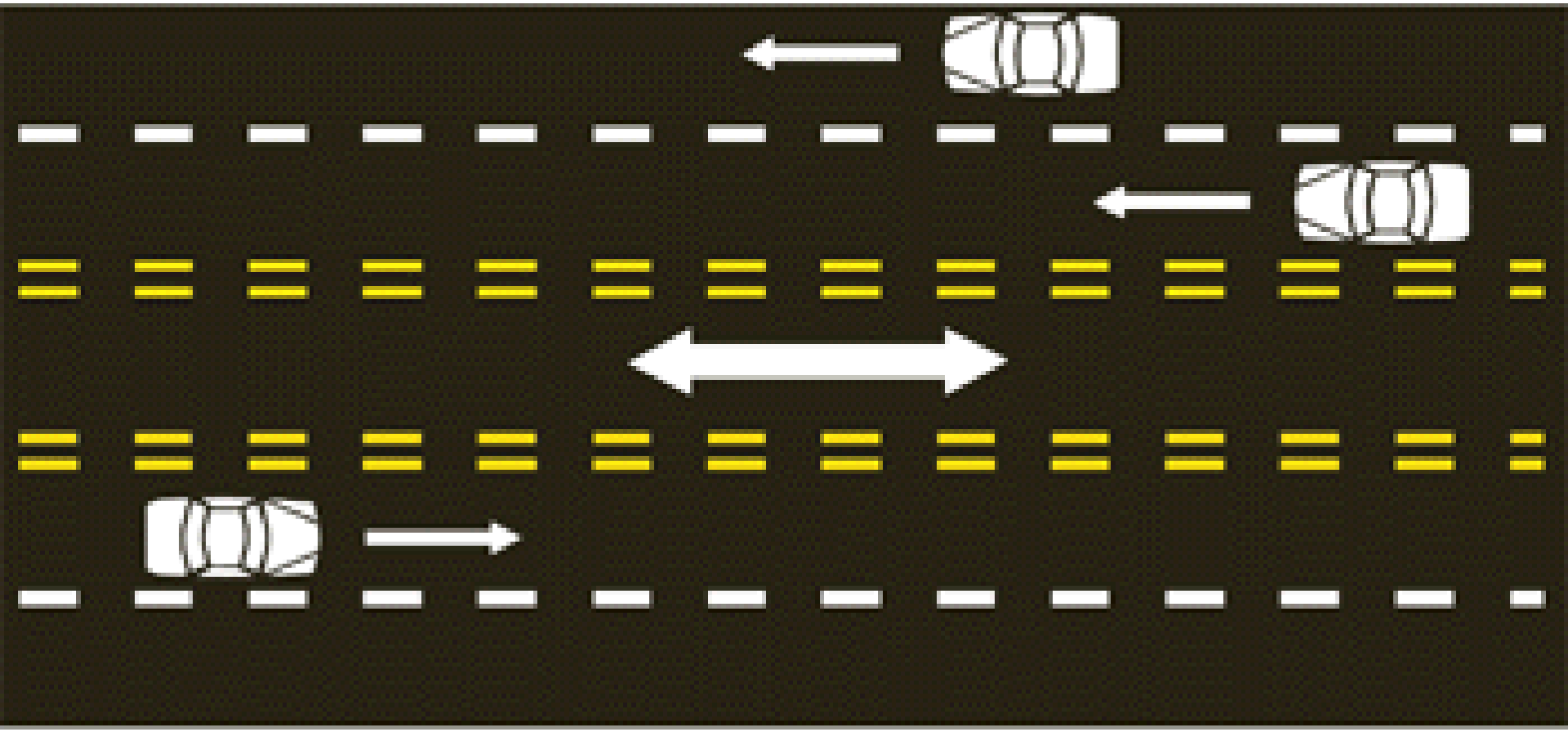

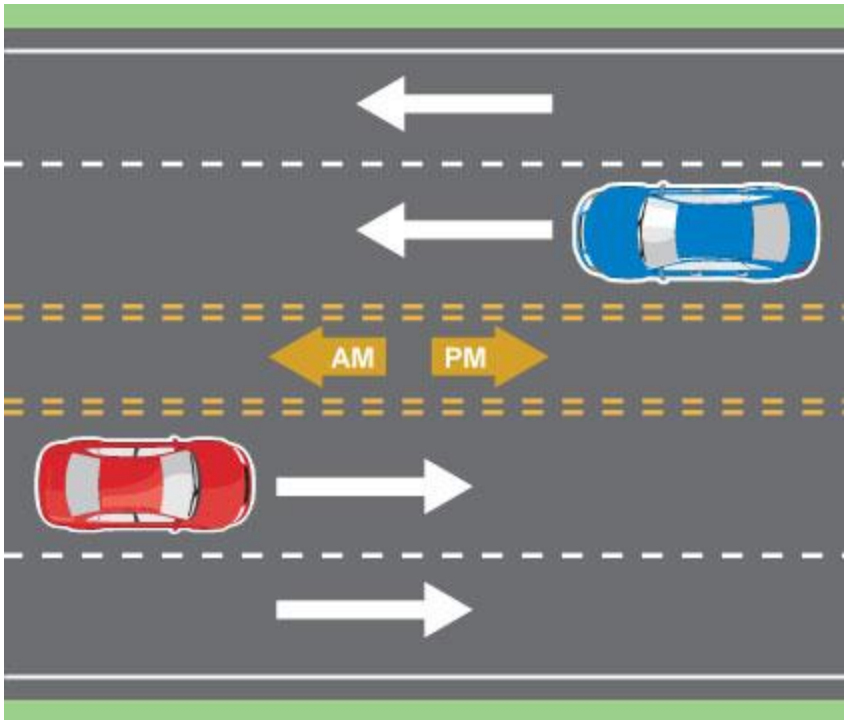

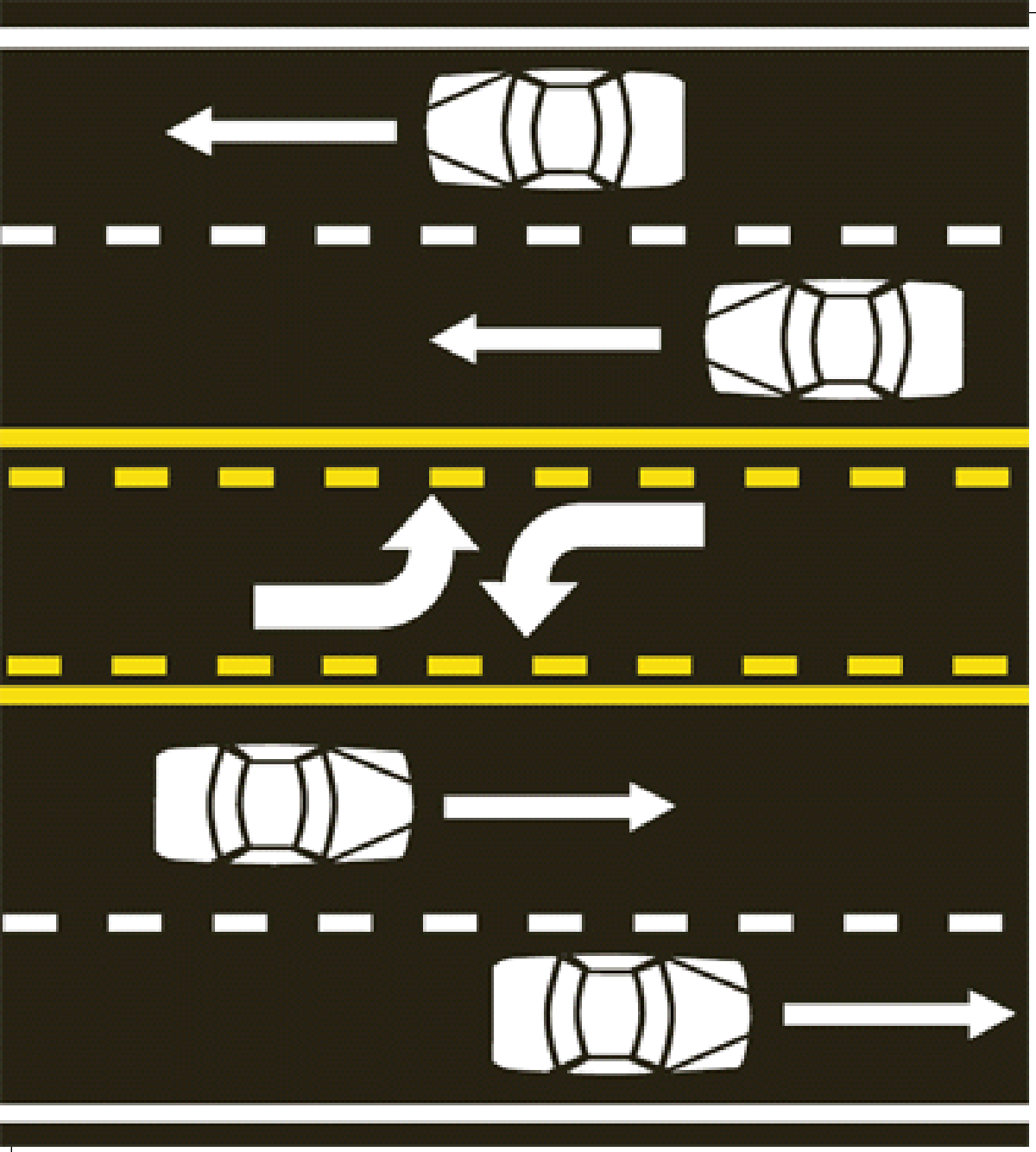

What kind of lane is the center lane?

a. Left turn lane b. passing lane c. reversible lane

C -Reversible lane

106.

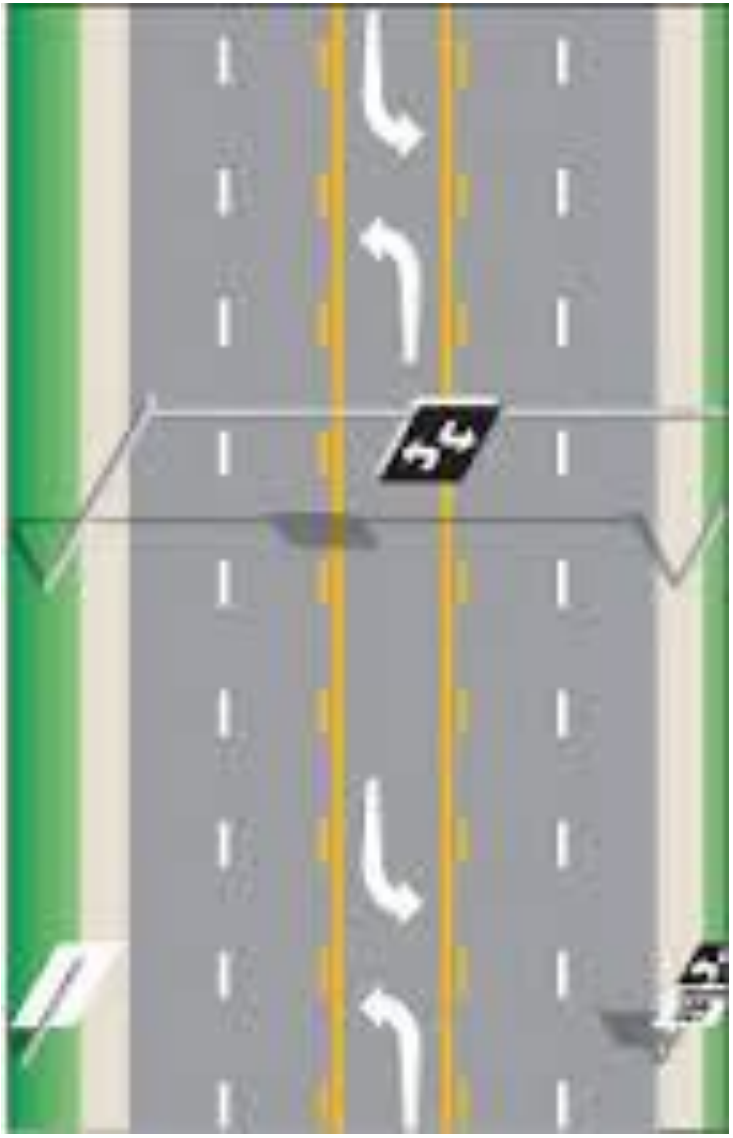

The center lane is for left turns only. T or F

True

107.

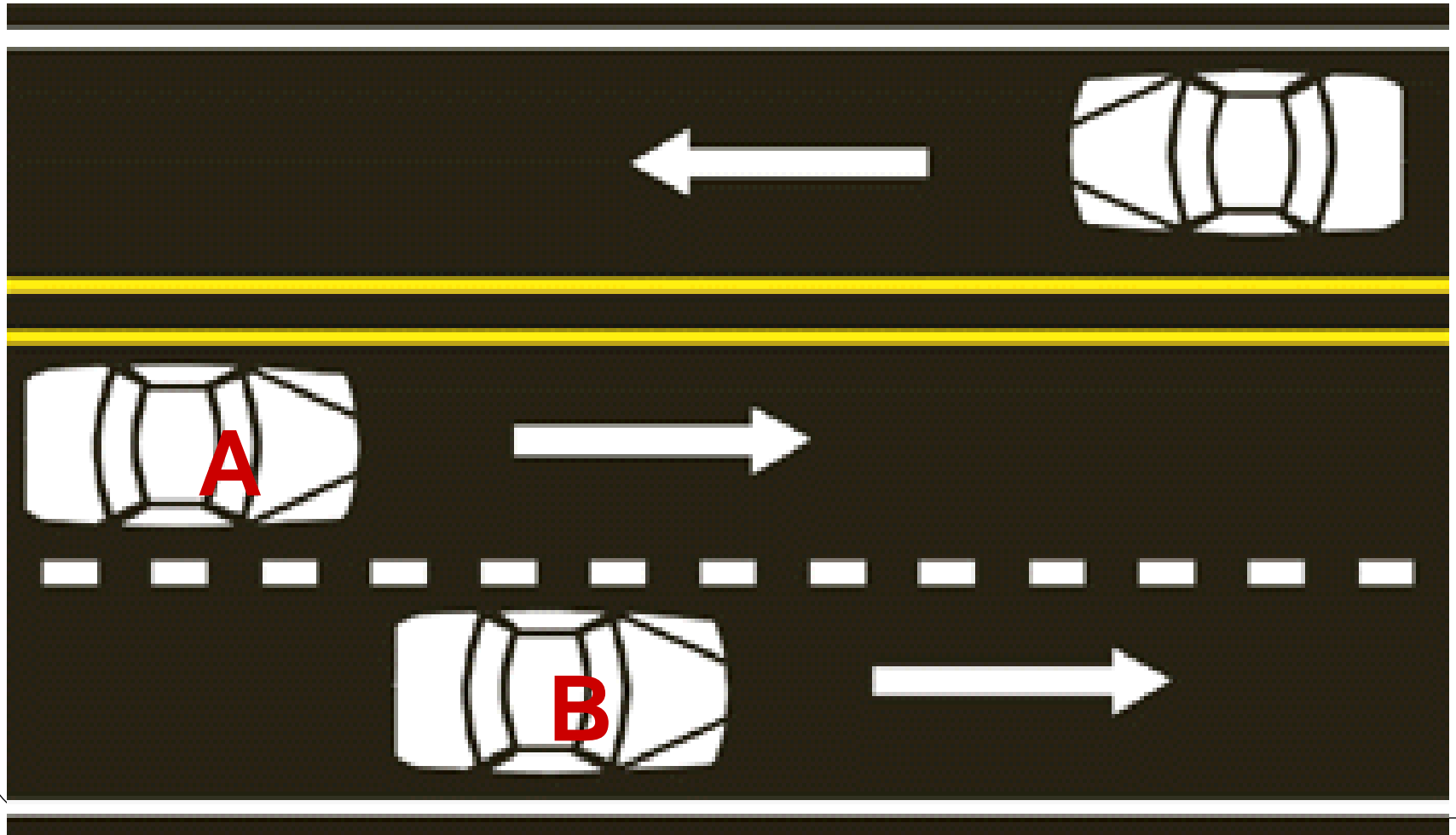

Cars A and B can change lanes and pass on their side of the road.

T or F

- **True**

108.

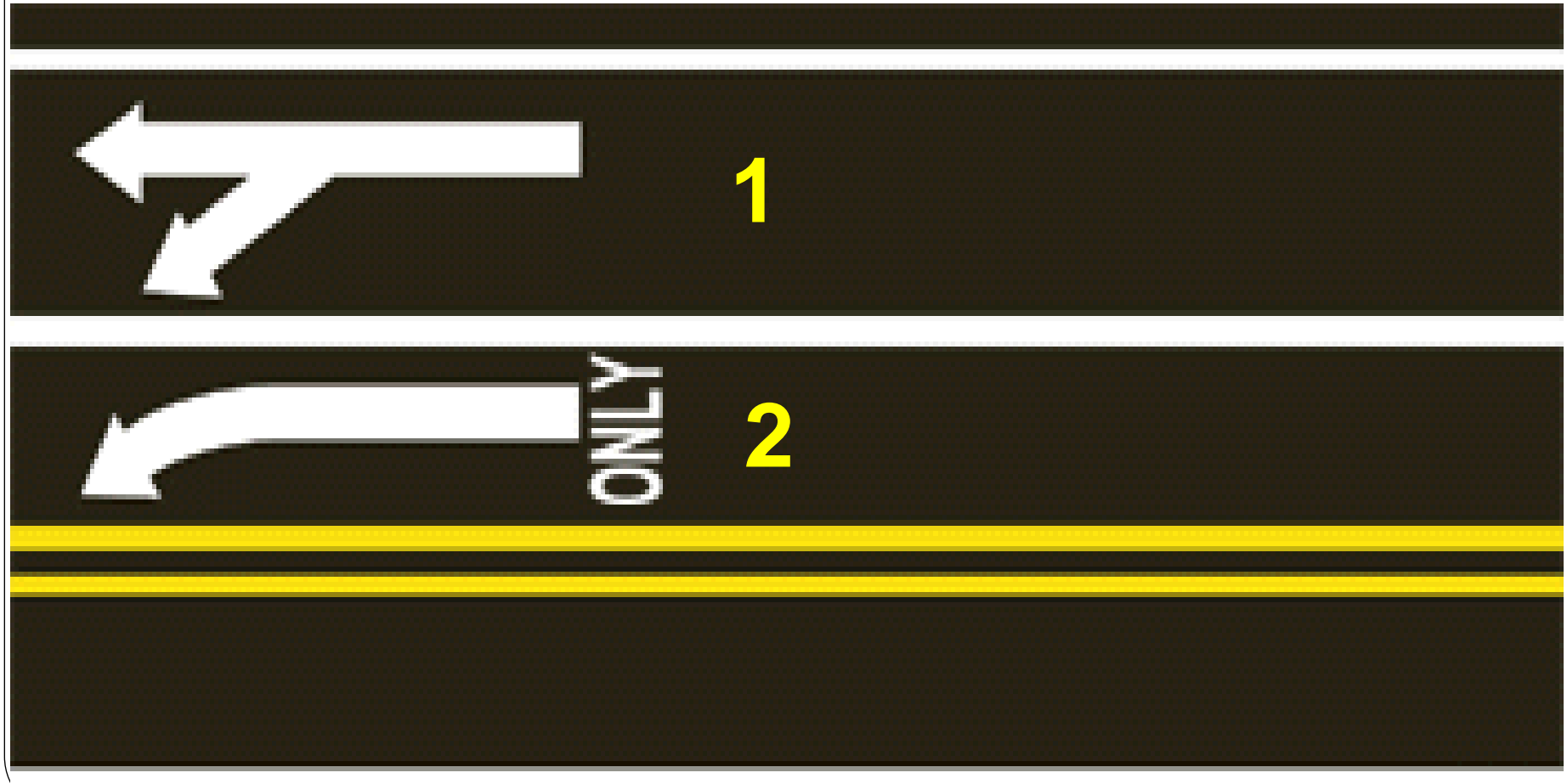

Traffic in the lane one can go straight or left at the intersection.

T or F

True

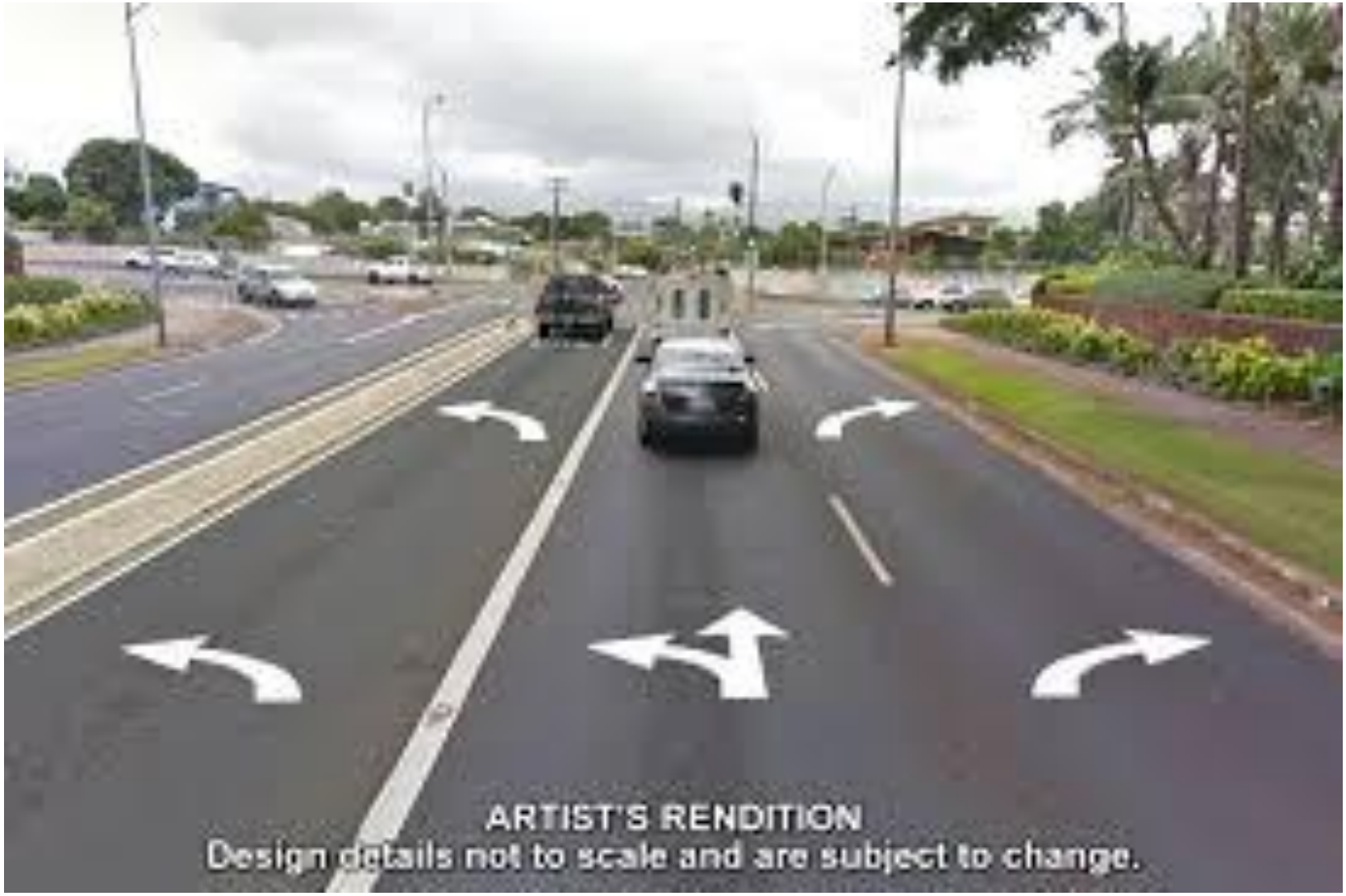
ARTIST'S RENDITION
Design details not to scale and are subject to change.

109.

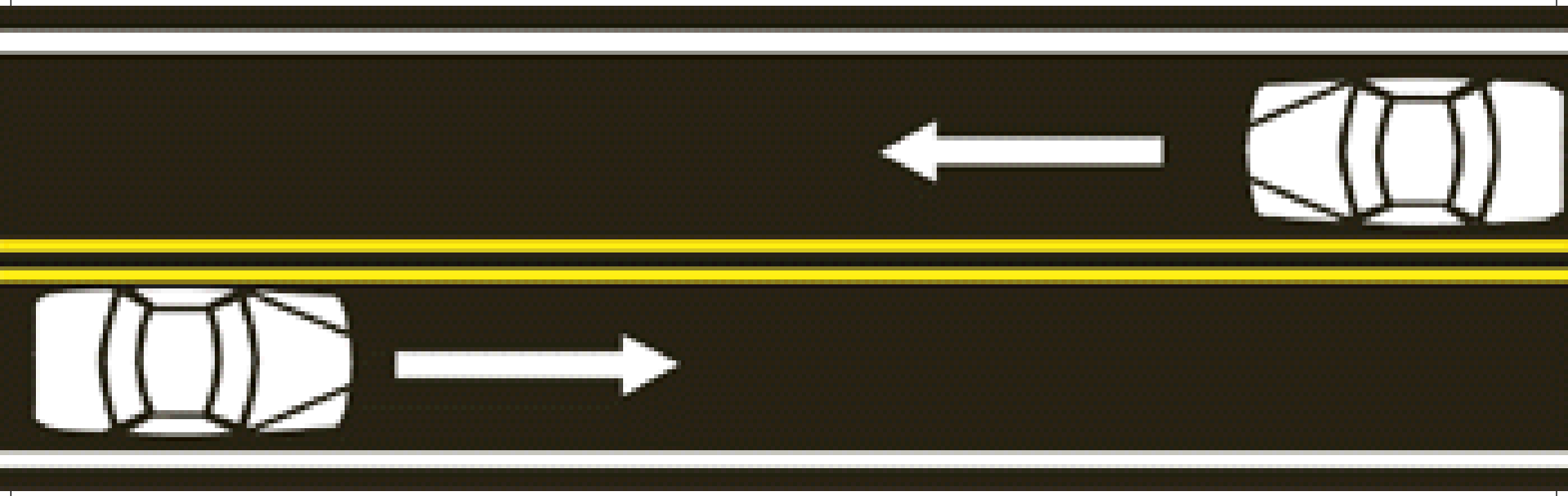

Passing is permissible if you can see for at least 500 feet.

T or F

False

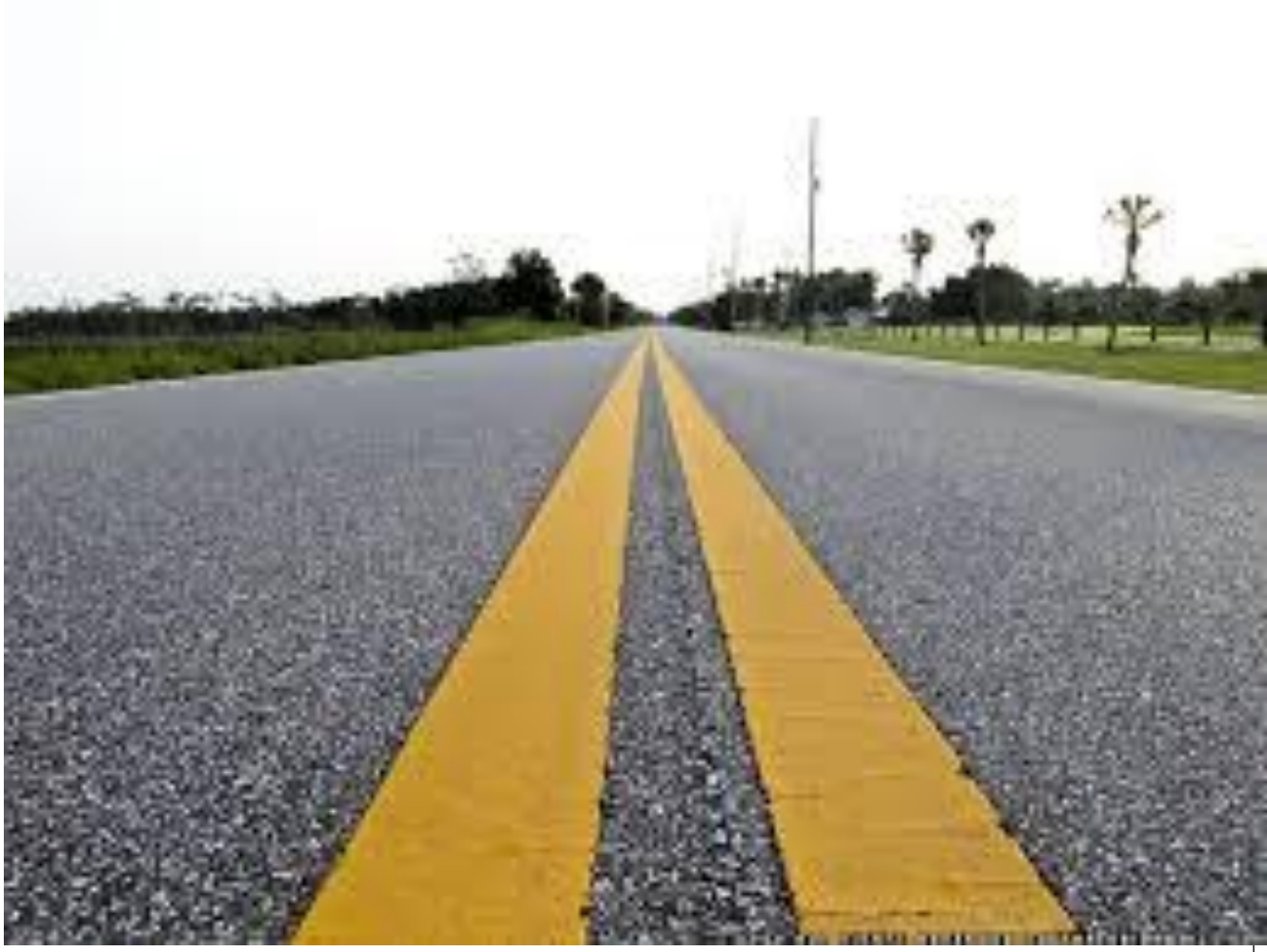

110.

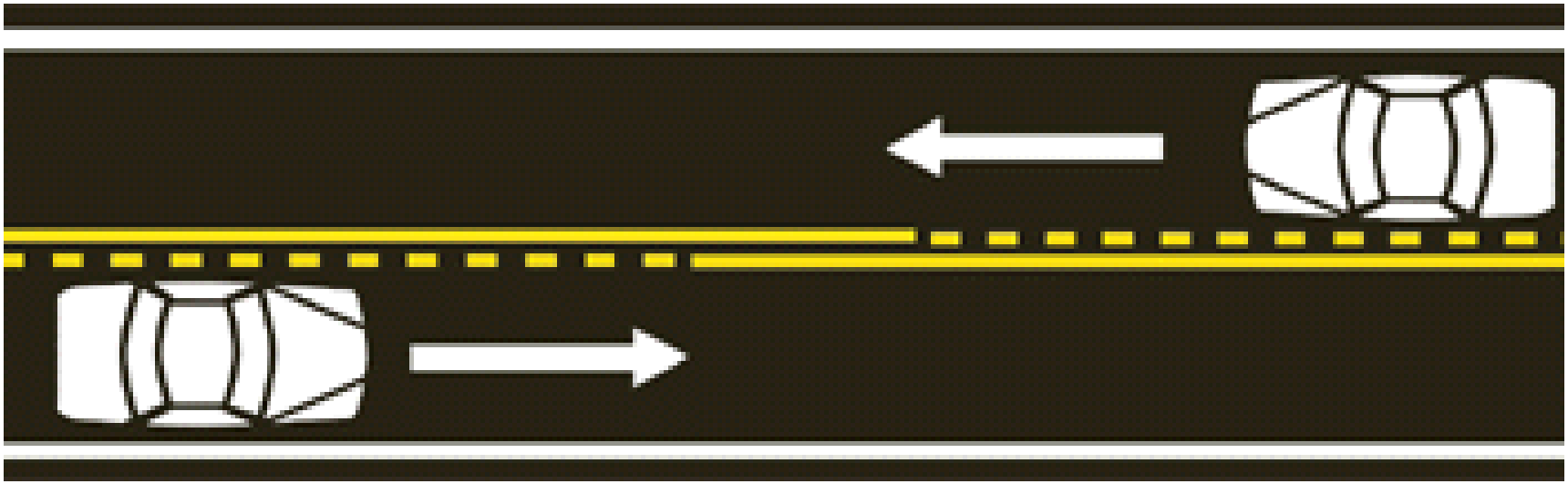

Both vehicles are approaching a no passing zone.

T F

True

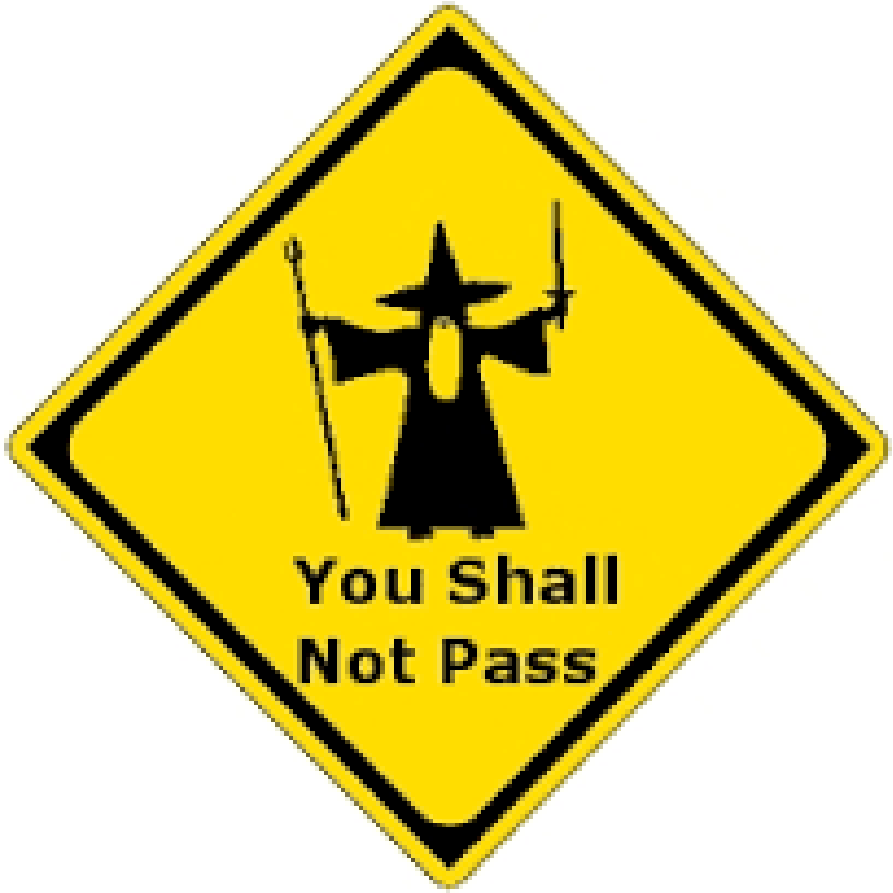

111. The shape of this sign is usually a guide and information sign.

T F

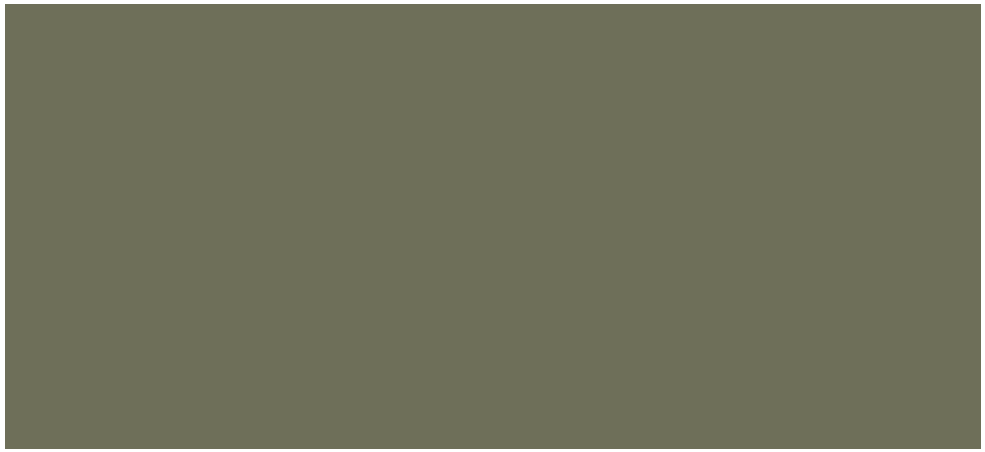

True

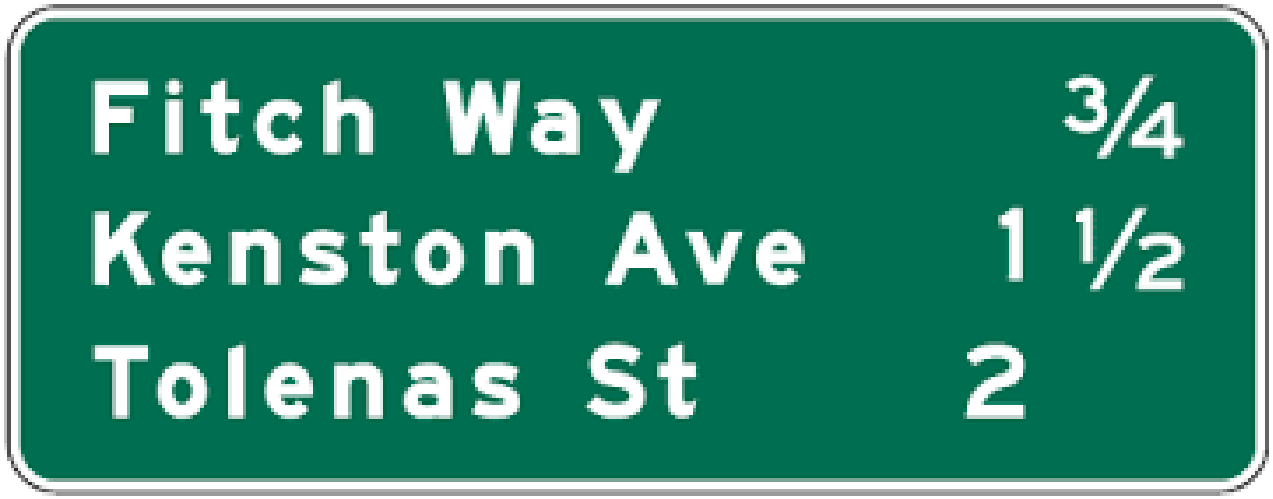

112.

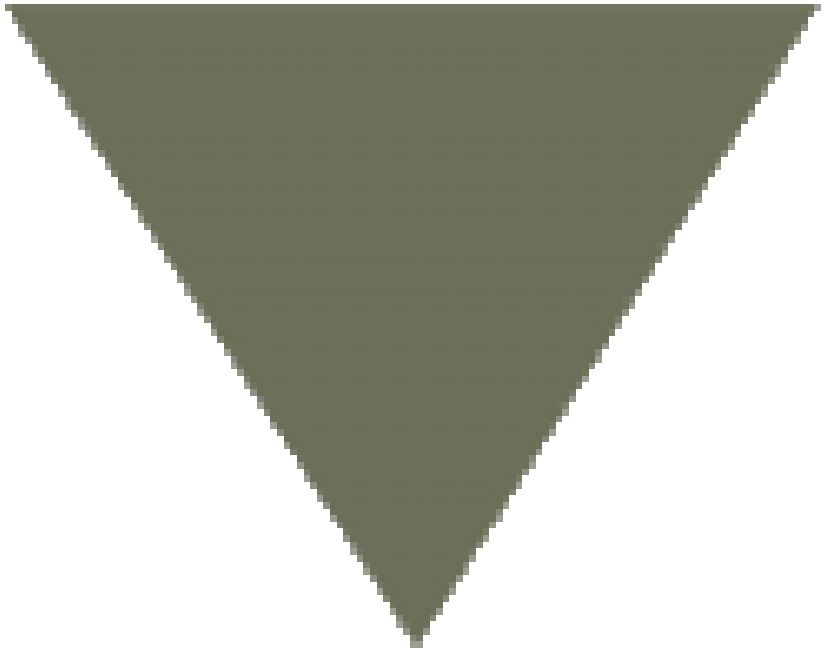

This shape will be found on slow moving vehicles. T F

False – It is a yield sign

113.

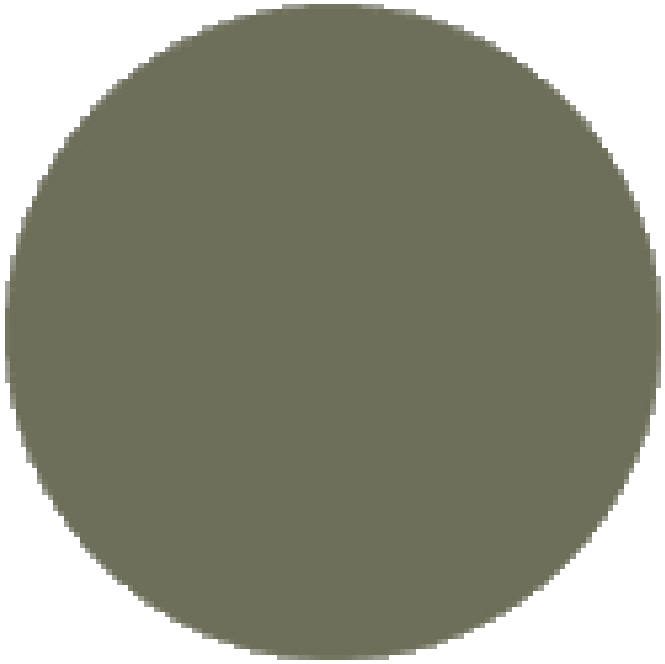

This shape is found at rail road crossings. T or F

True

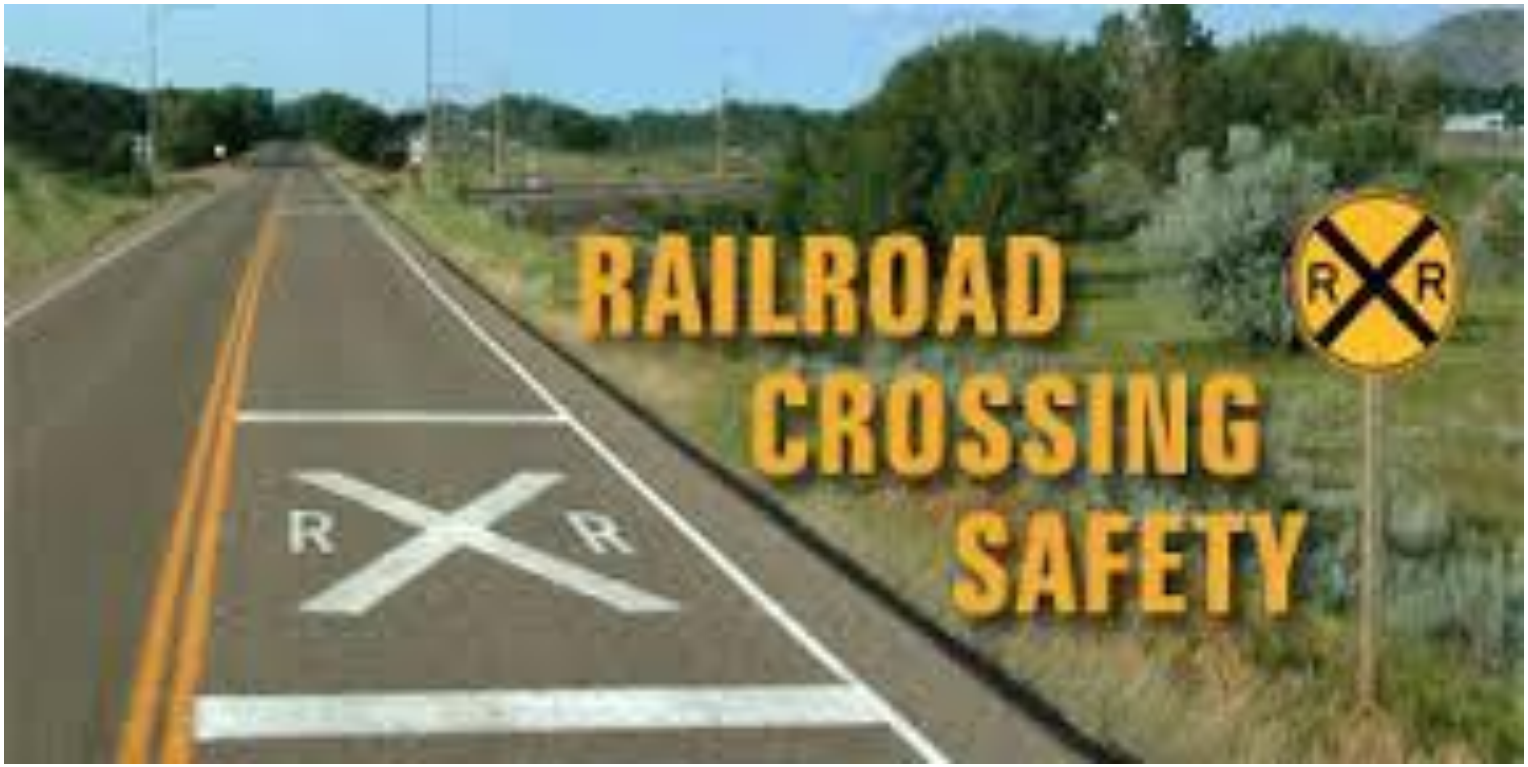

114.

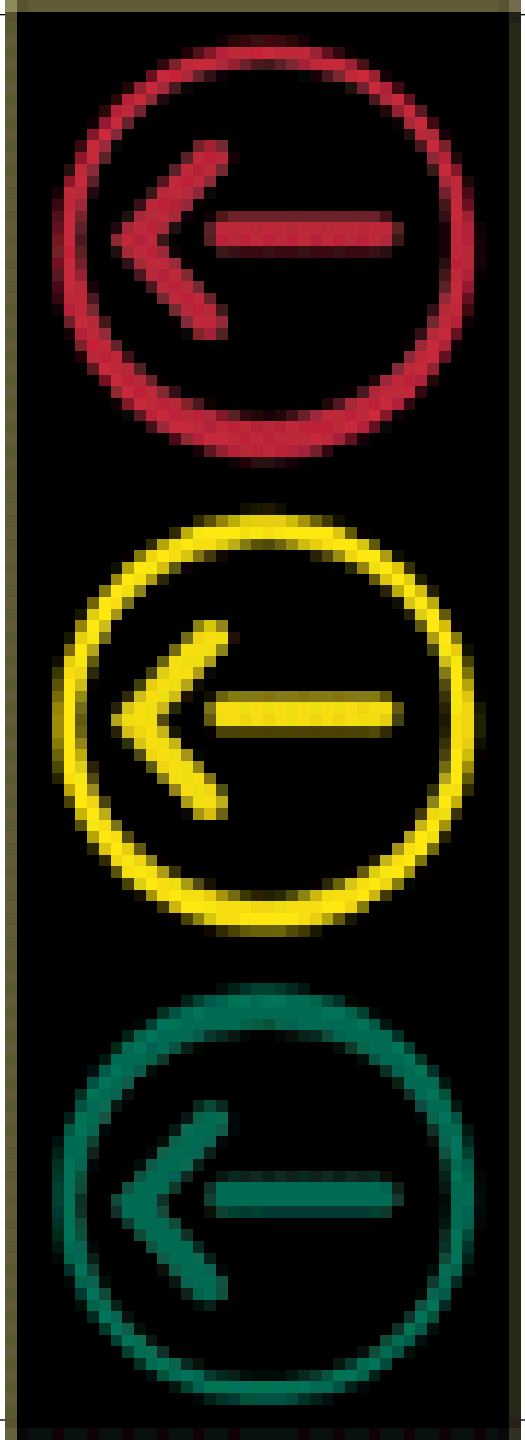

The yellow arrow means the protected turn is about to end. T or F

True

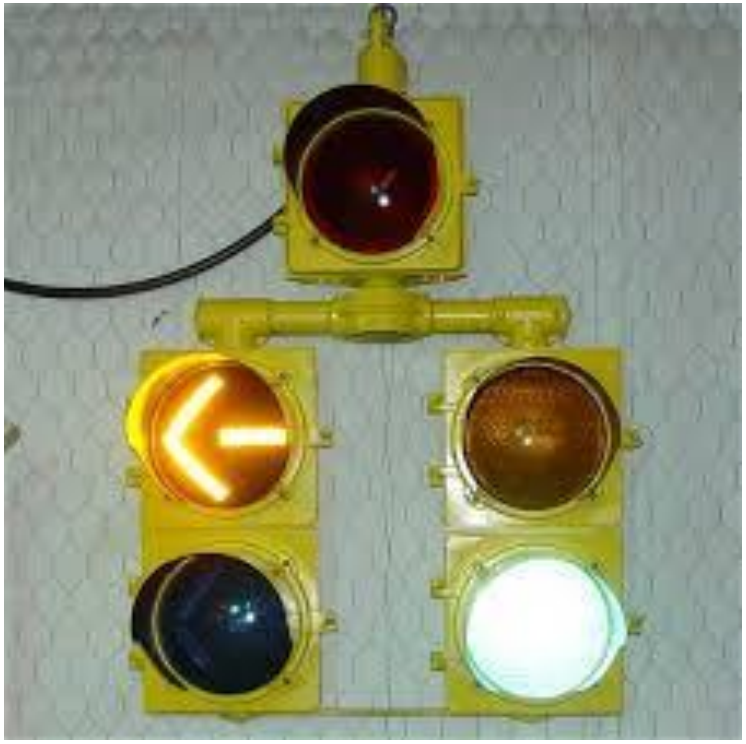

115.

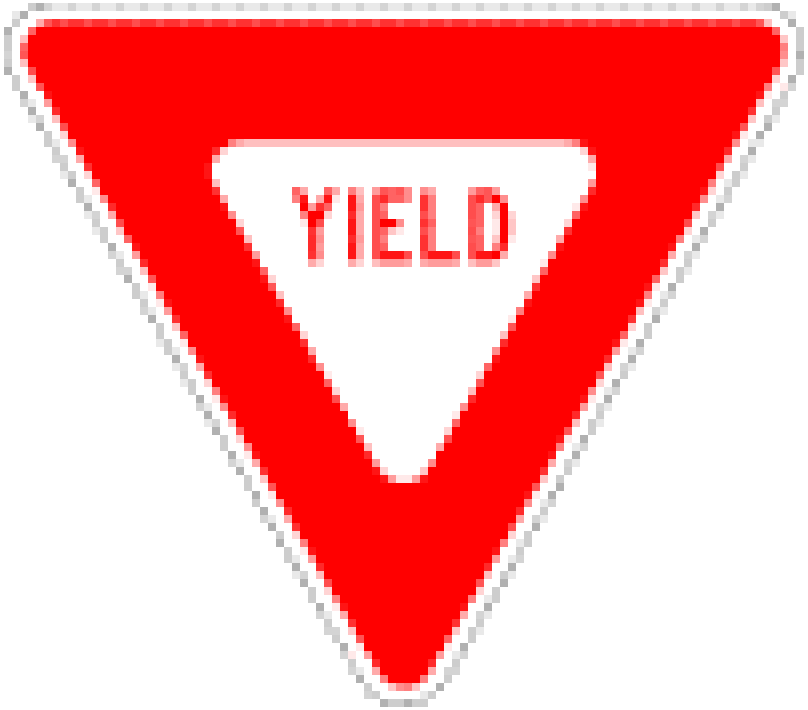

This is a warning sign.

T or F

False - it is a regulatory sign

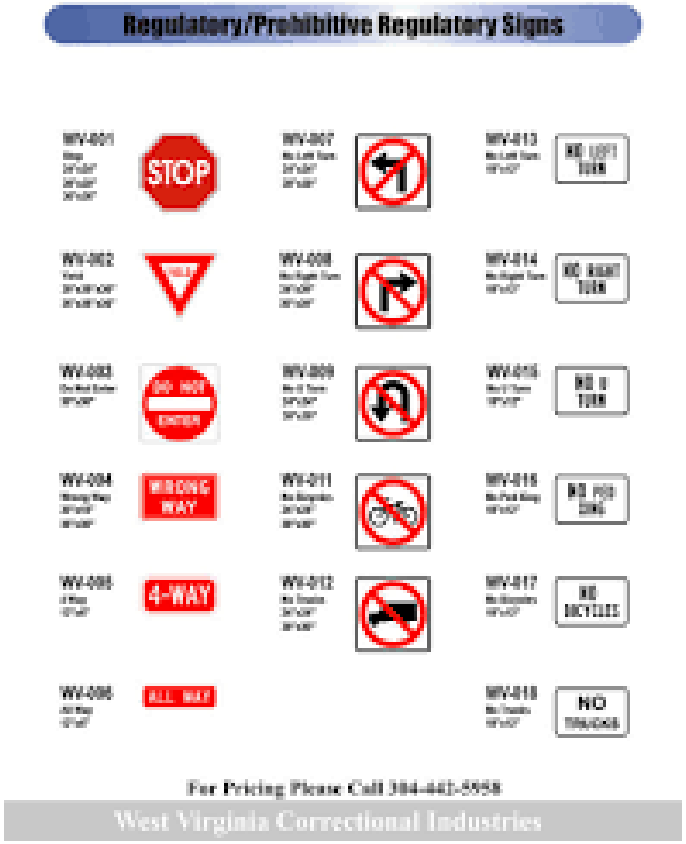

116.

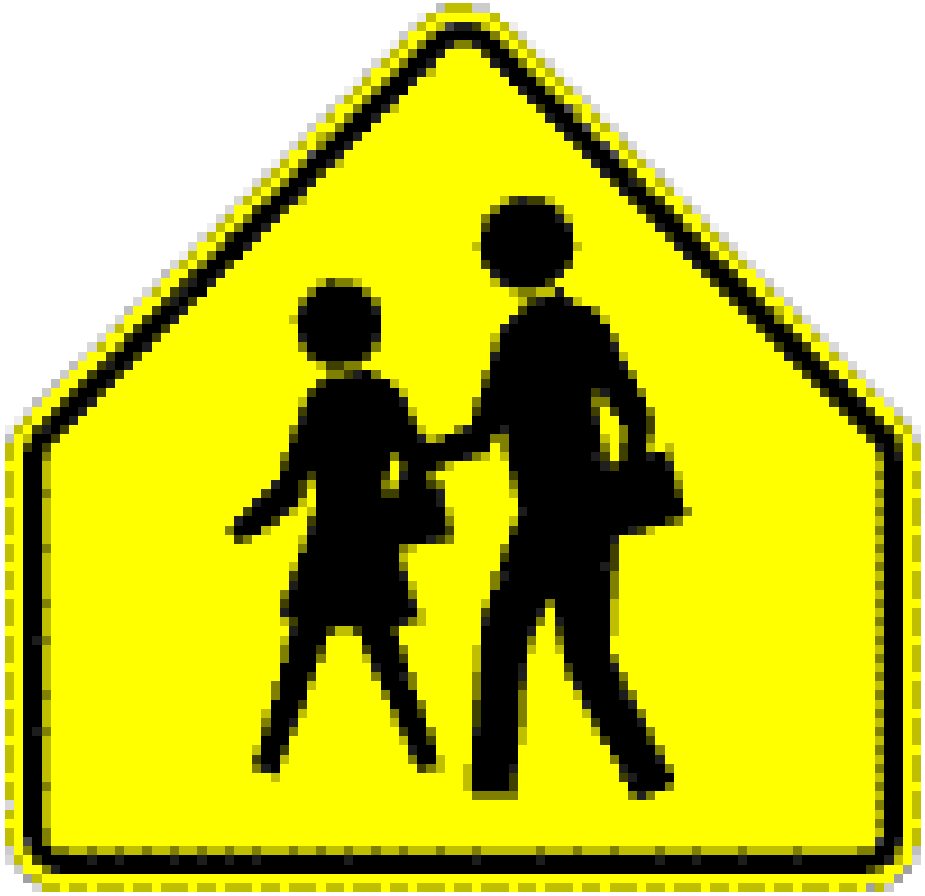

This is a school zone sign.

T or F

True

117.

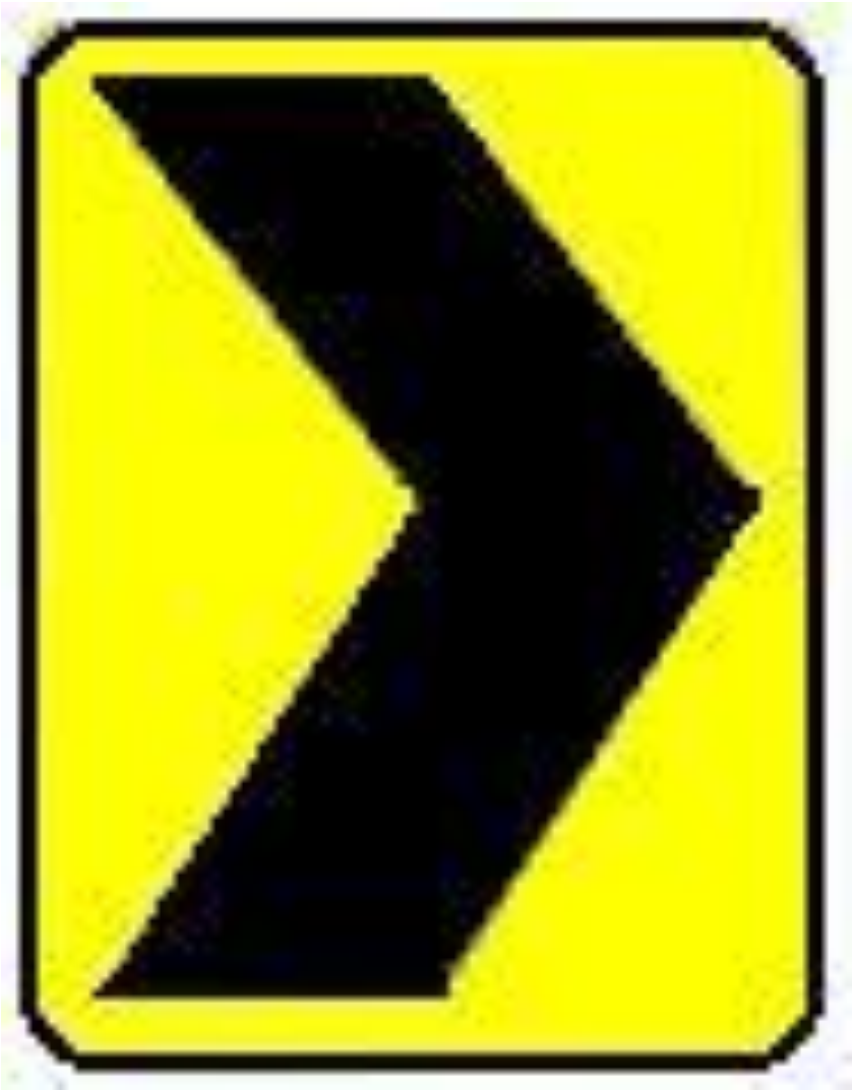

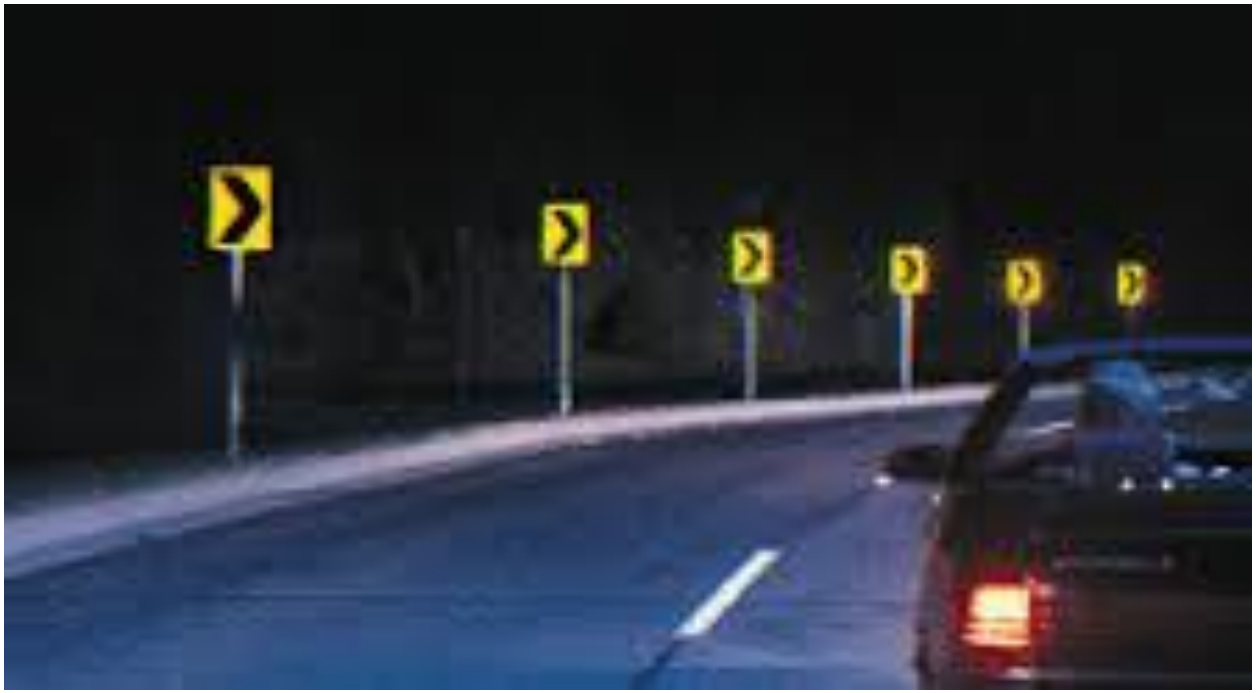

Denotes curve ahead. Slow to a safe speed.

T or F

True

118.

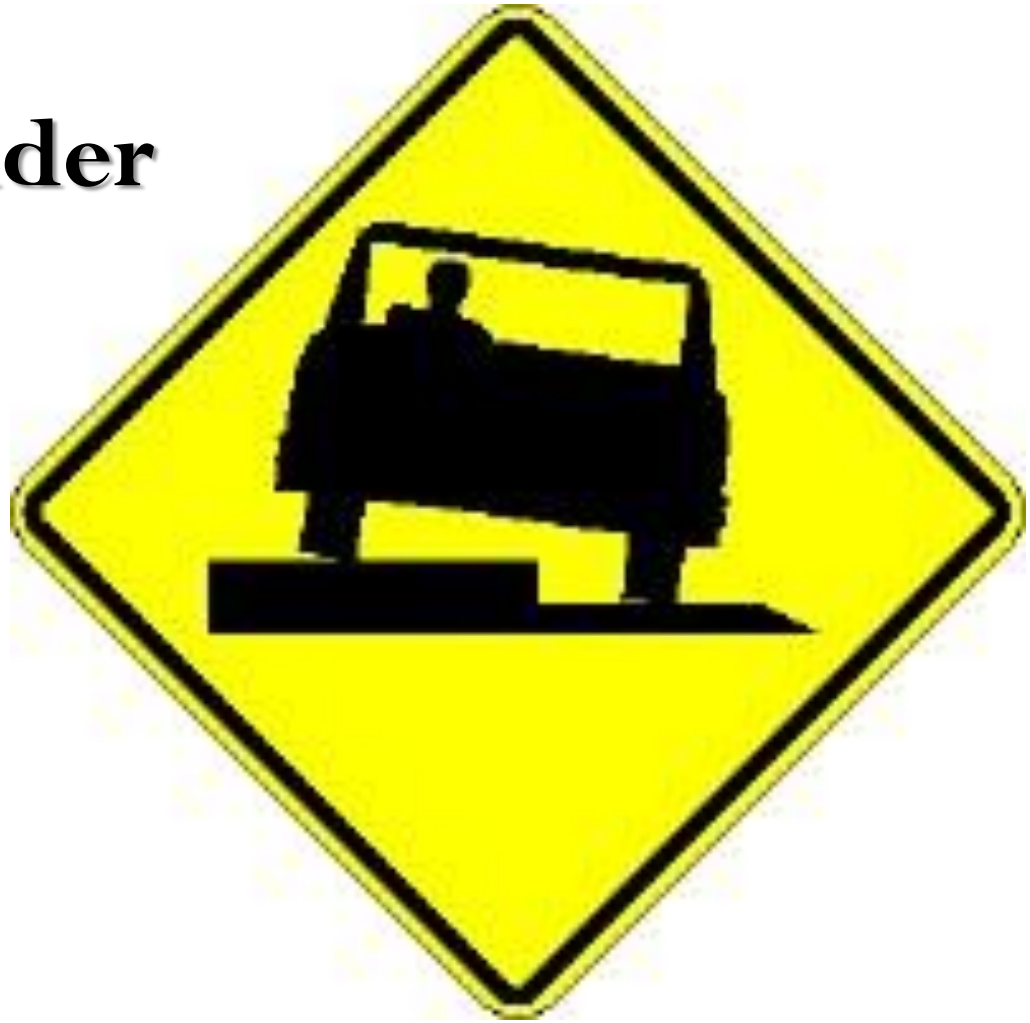

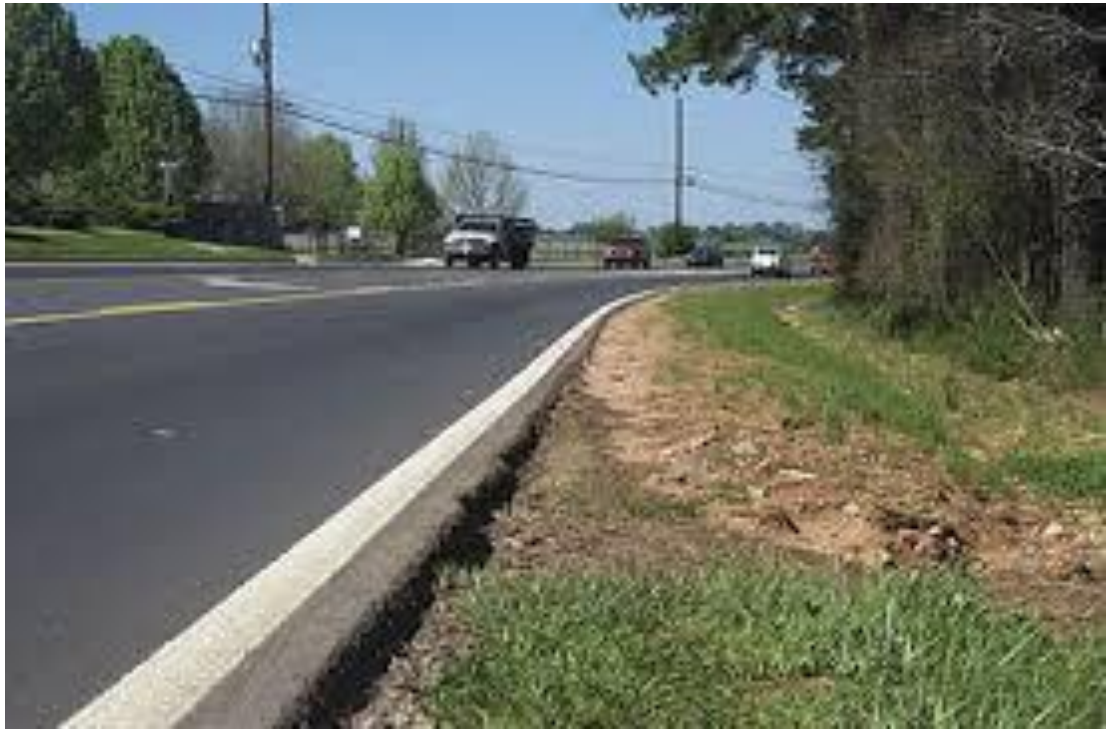

Low shoulder

T or F

True

119.

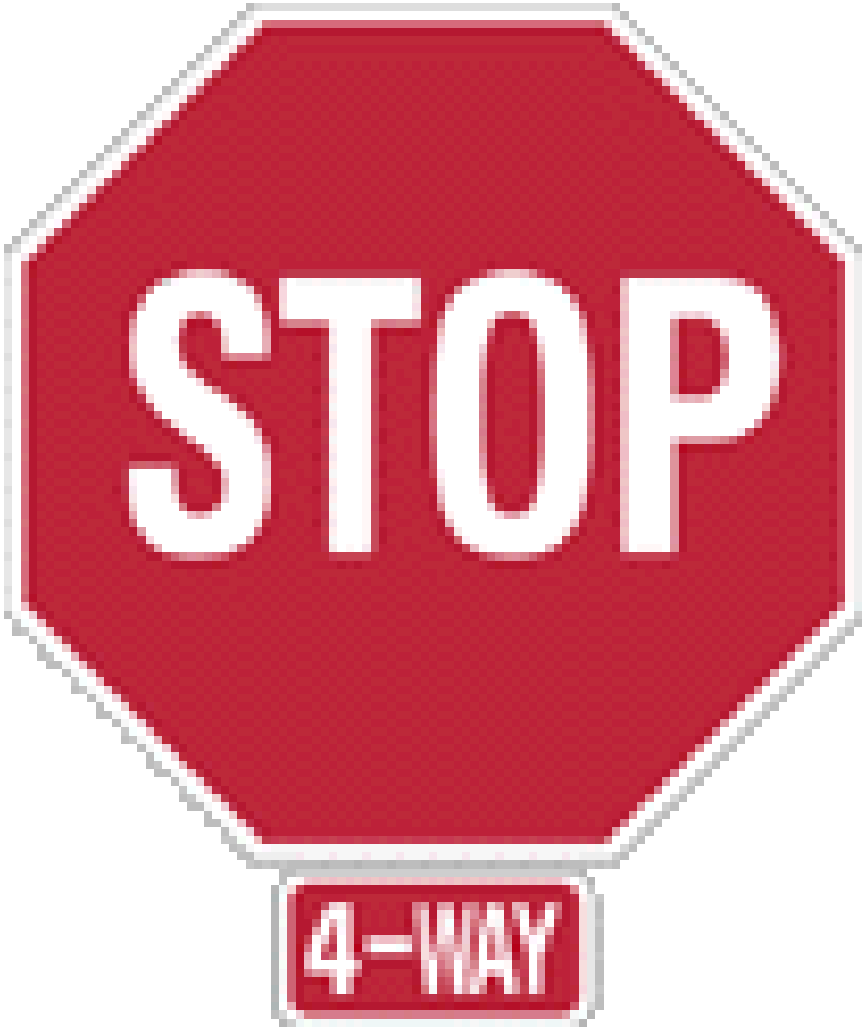

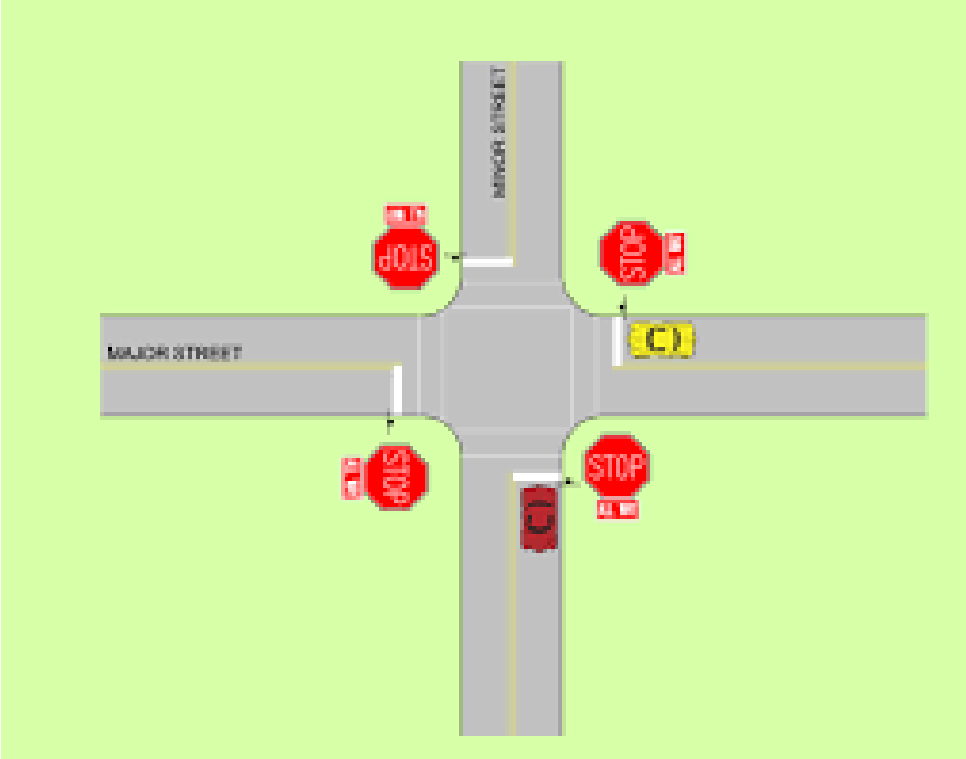

This is an all way stop.T or F

True

120.

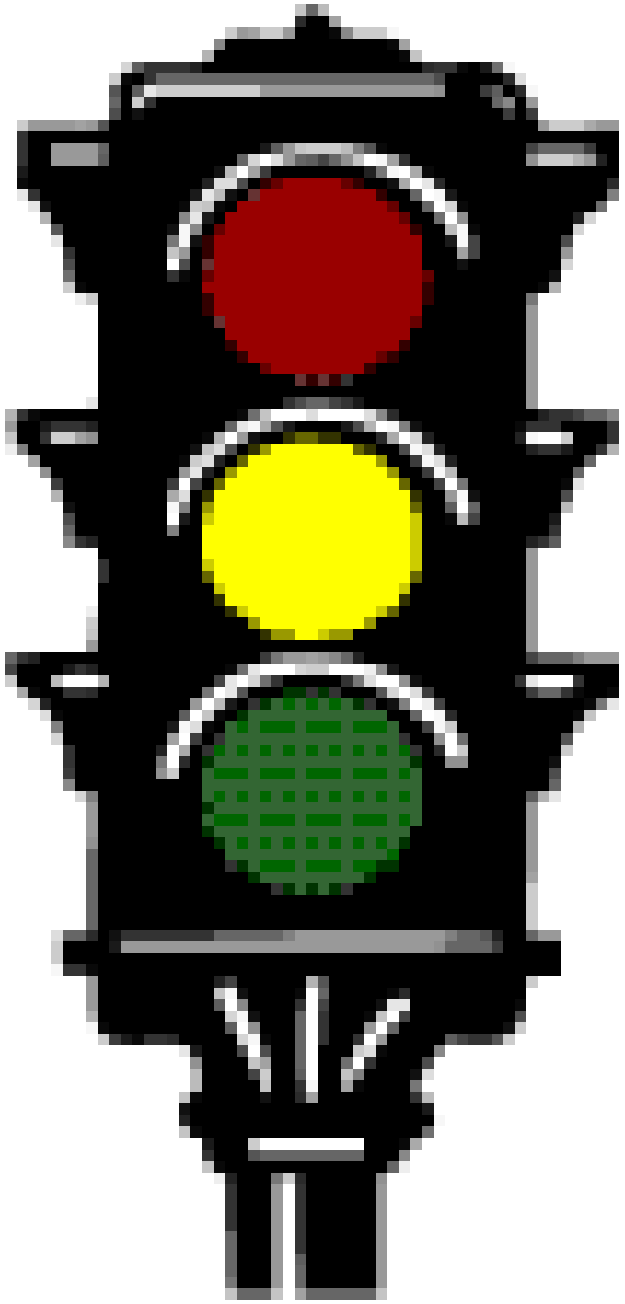

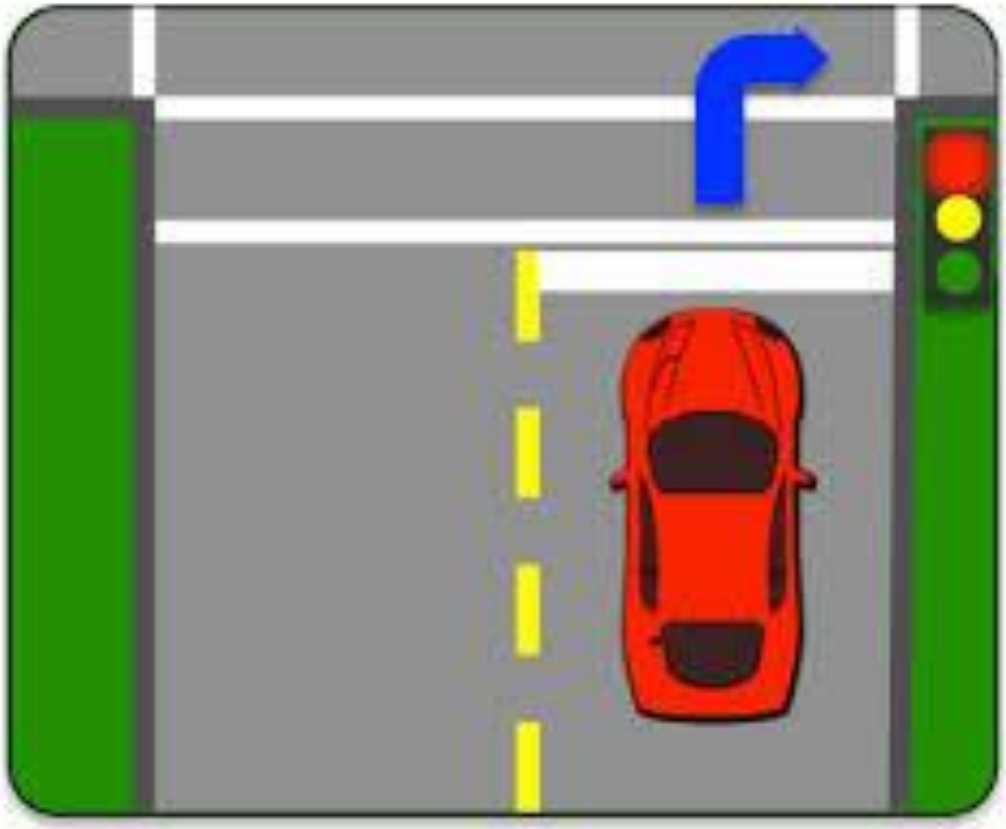

You may make a turn on red if you slow down and yield to other traffic.

T or F

False,

You must stop first

121.

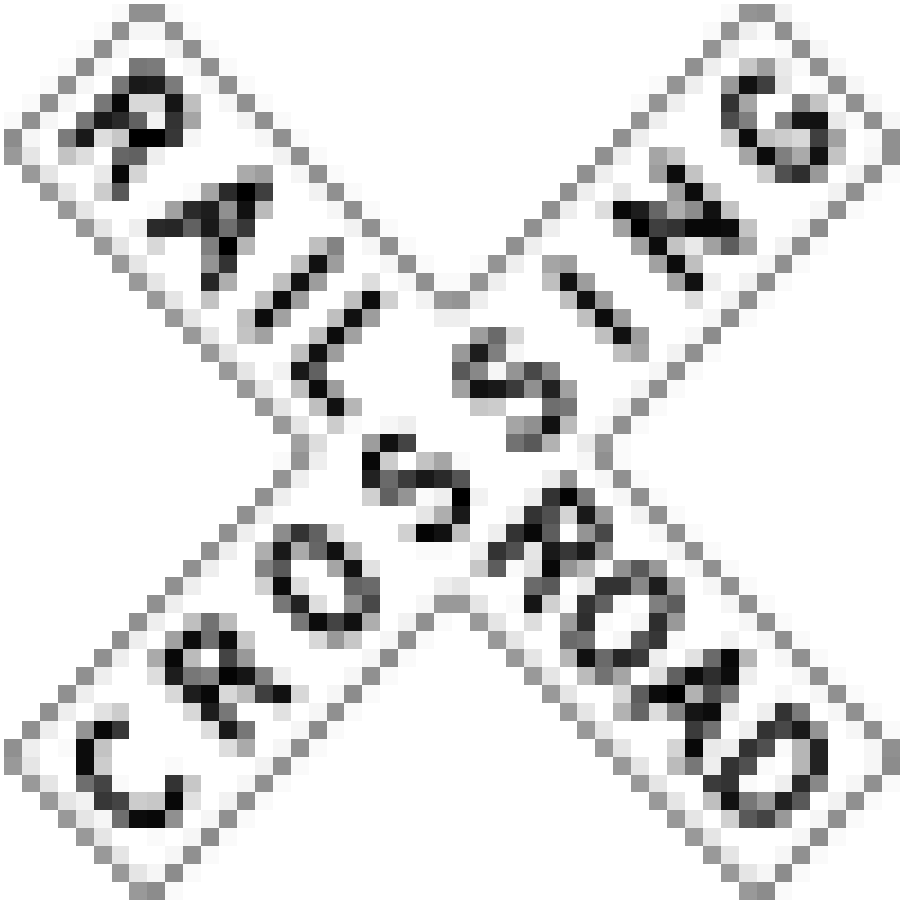

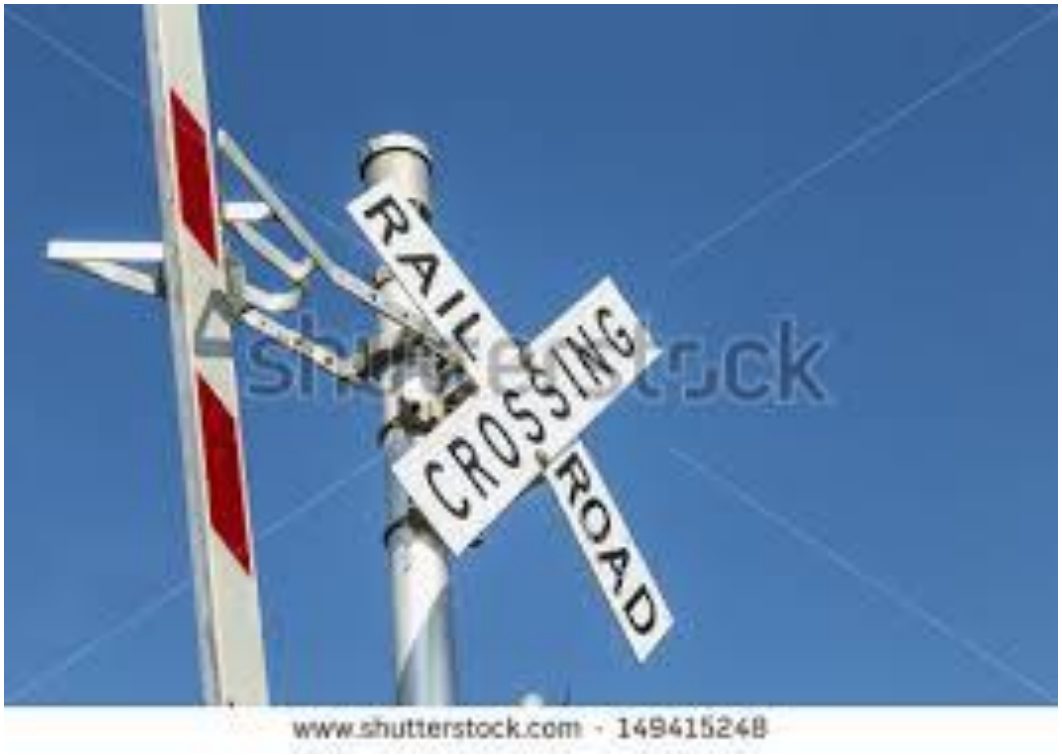

This is a railroad warning sign.

T or F

True

122.

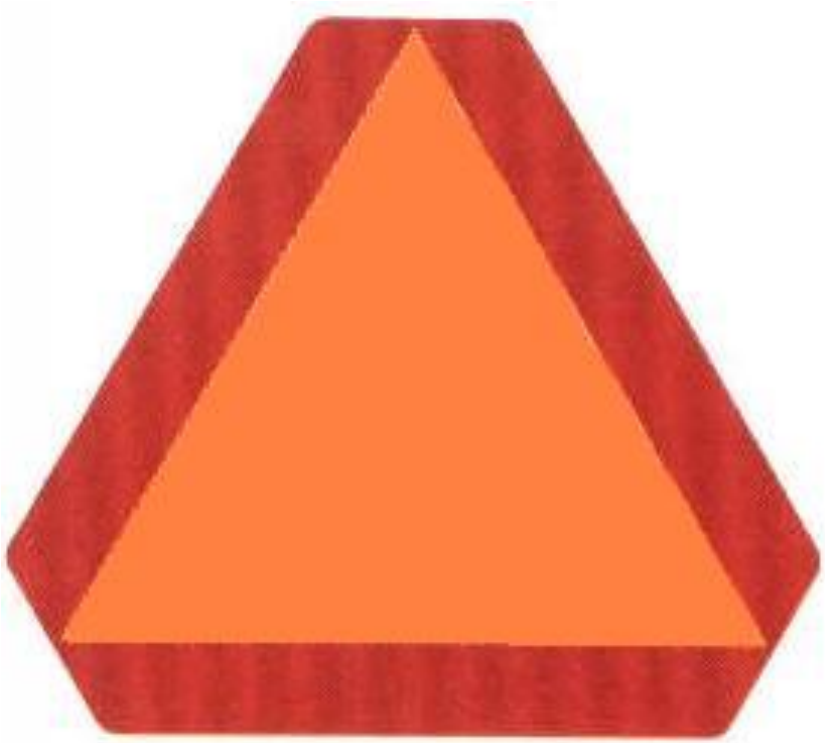

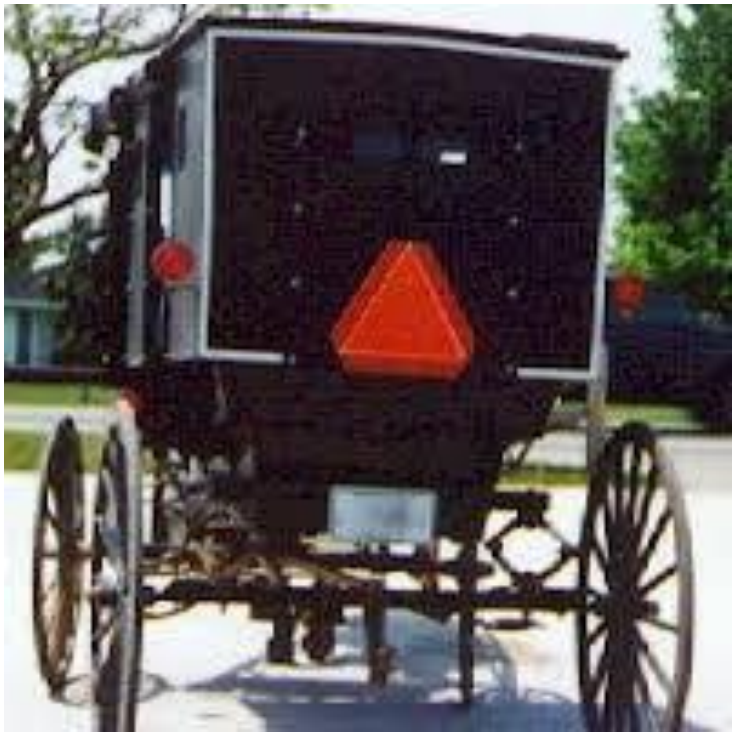

This is for all vehicles that travel 30 mph or less.

T or F

True

123.

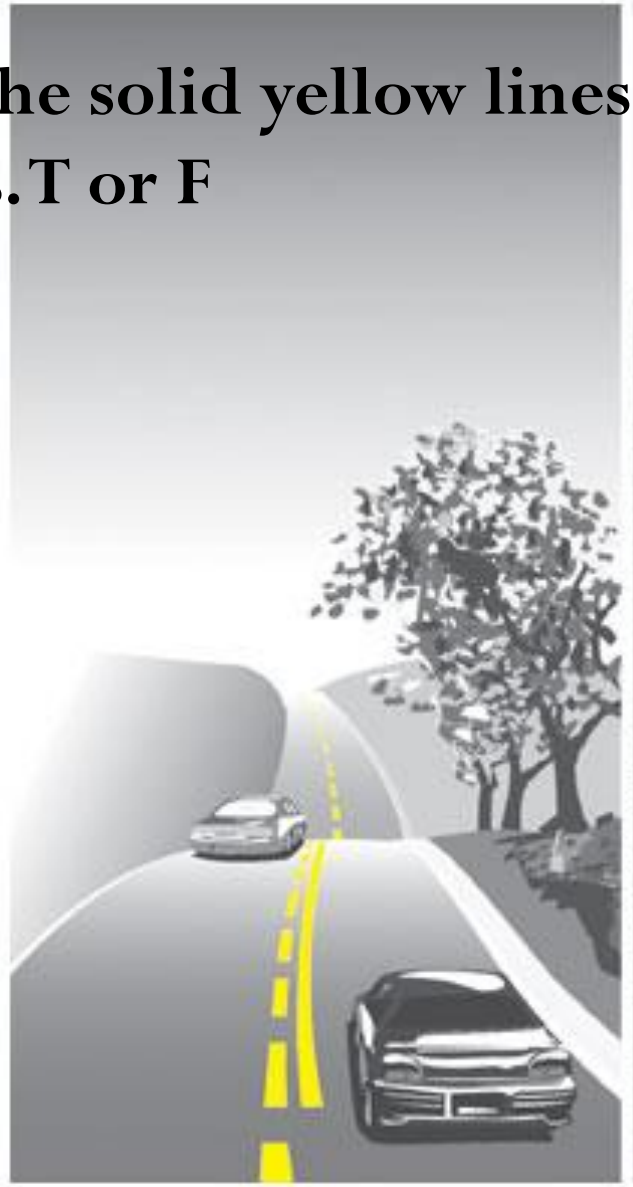

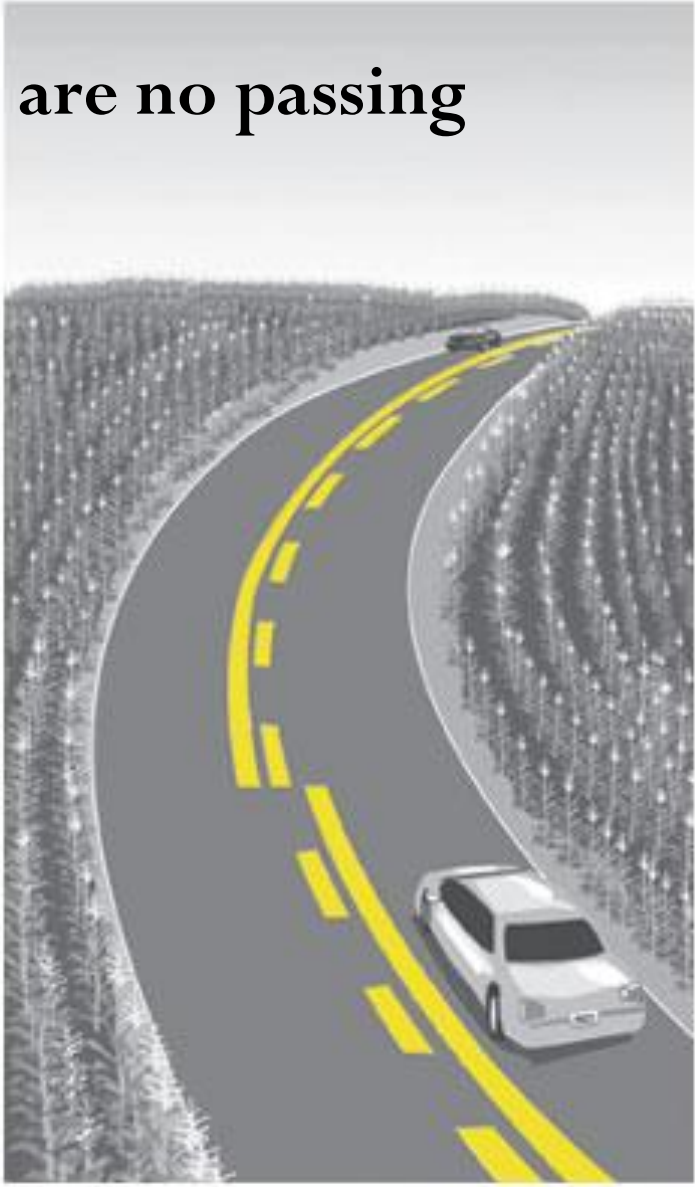

The solid yellow lines are no passing zones. T or F

True

124.

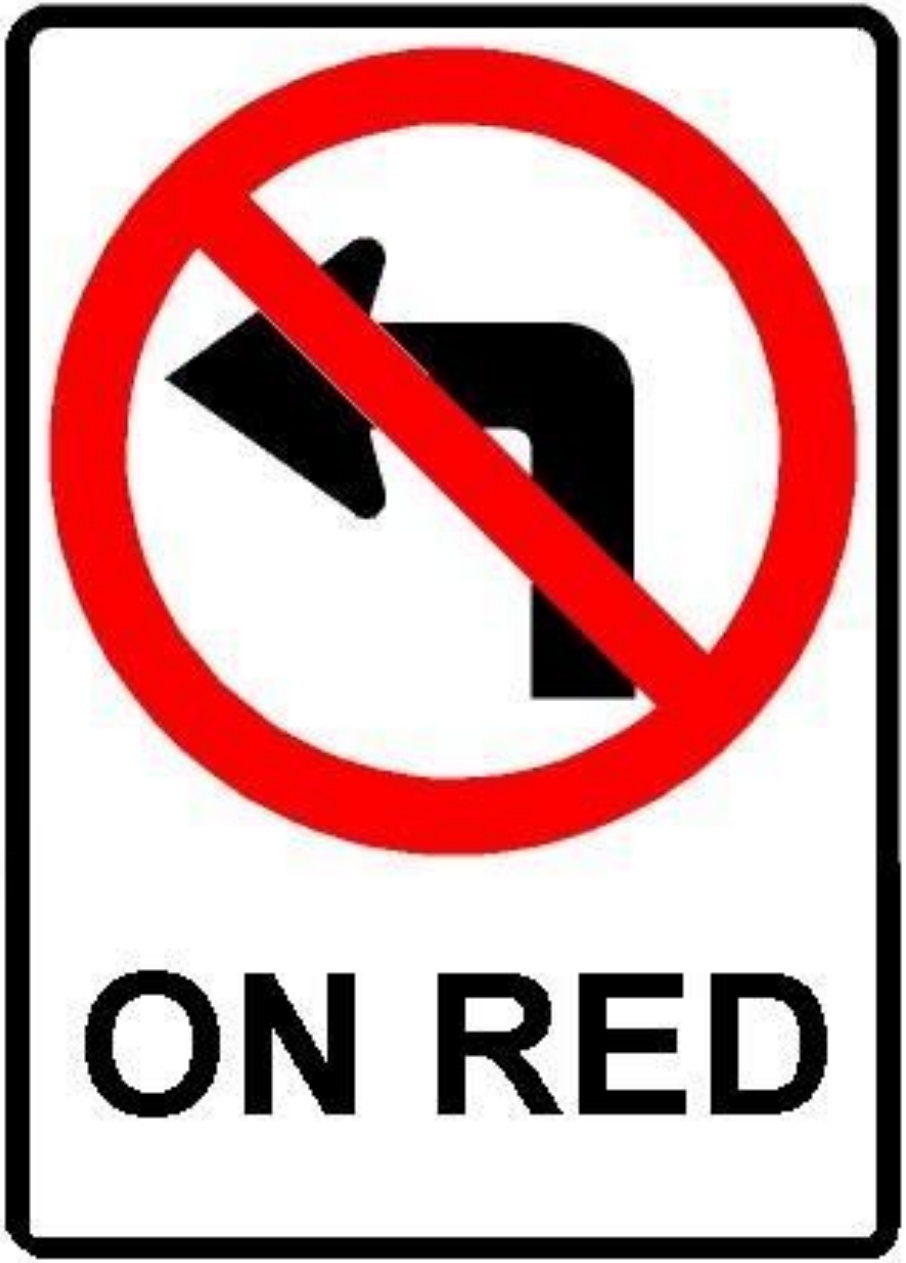

This sign will be found at an intersection.

T or F

True

125. Which intersection is safest? A or B

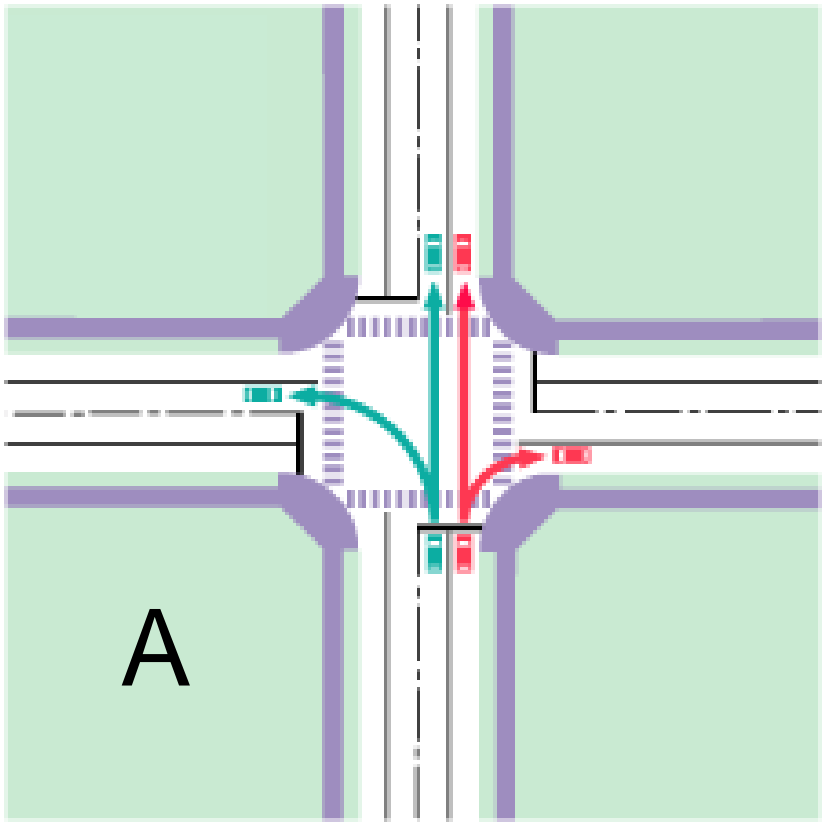

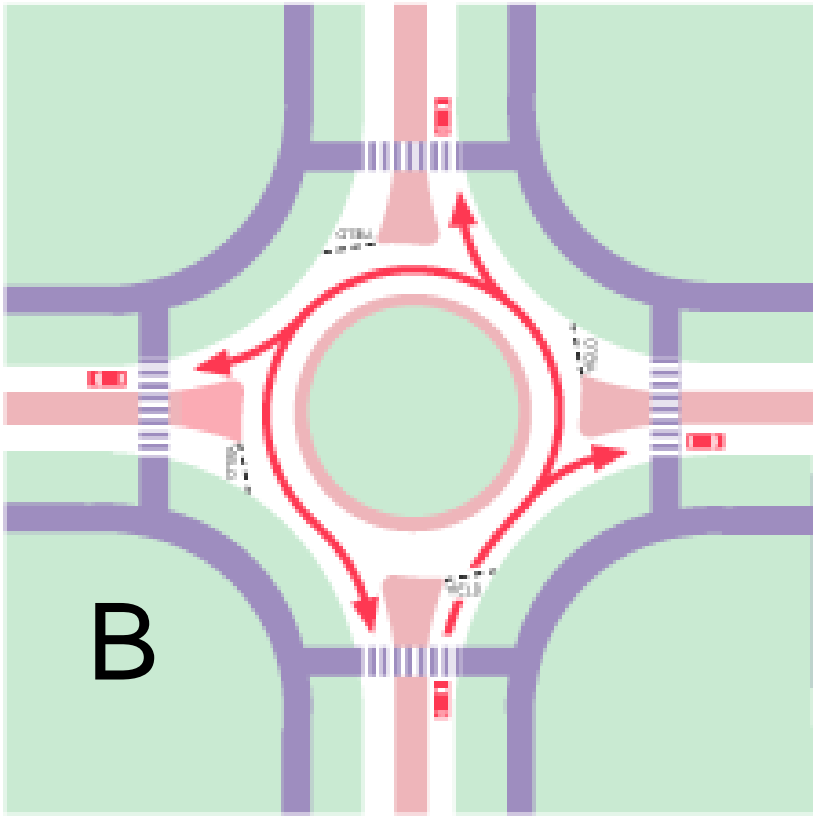

B

The Roundabout

126.

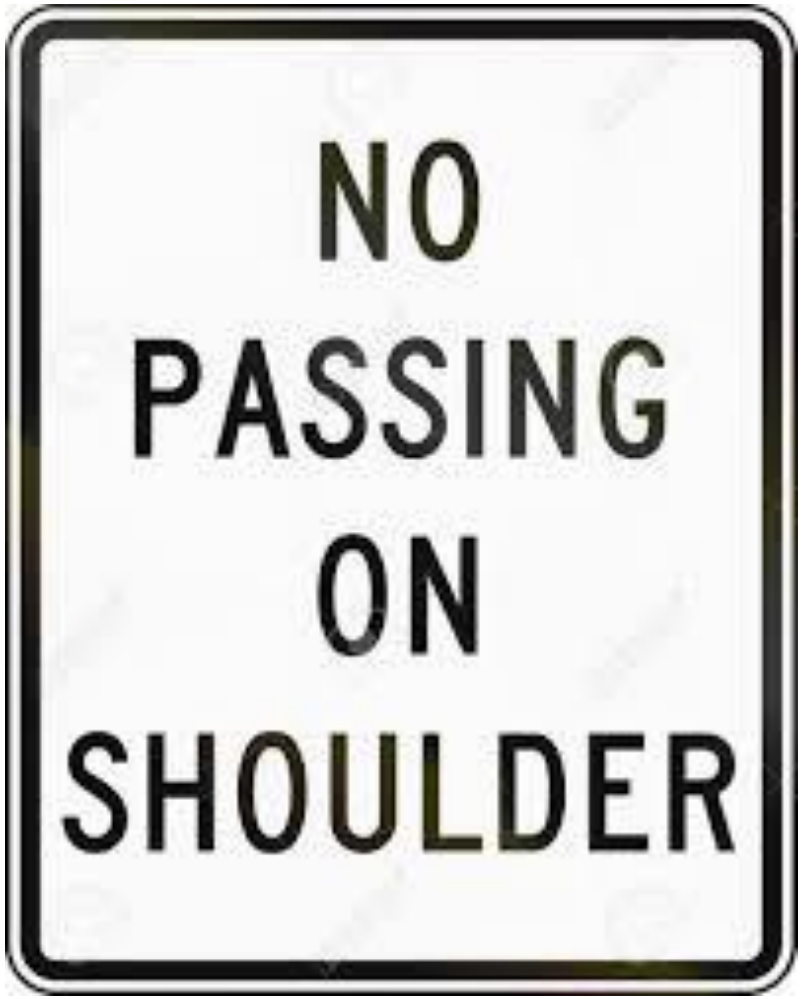

A driver may pass another vehicle by driving on the shoulder of the road.

True* or *False

- **False**

127. It is permissible to make a right turn against a red signal light after stopping and yielding to other vehicles and pedestrians.

True* or *False

- **True**

128.

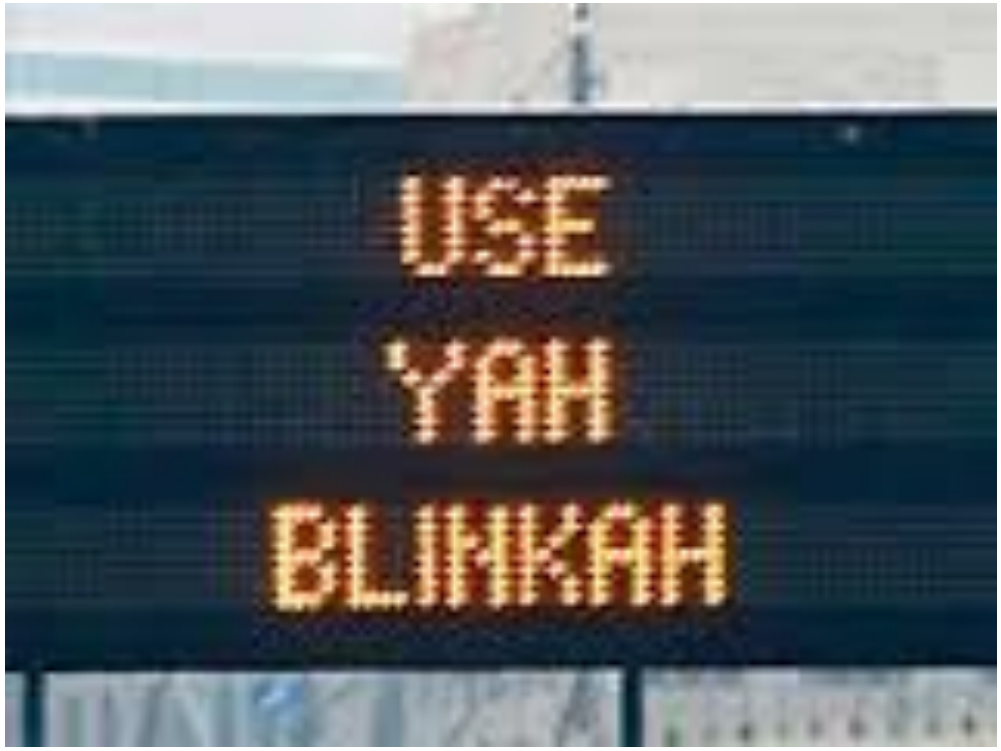

A driver must signal when changing lanes.

True or *False*

- **True**

129. A driver may proceed immediately when waiting at an intersection and the traffic signal light turns green.

True* or *False

- **False - You must yield to other traffic legally in the intersection**

130.

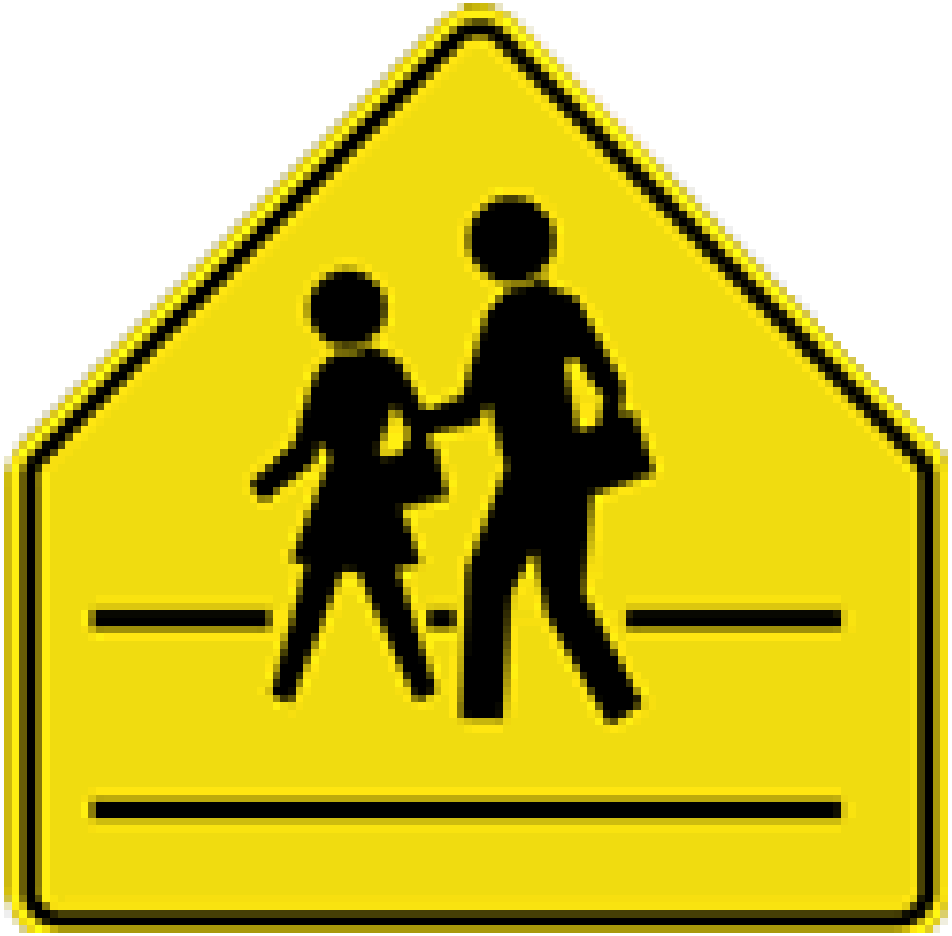

This sign my be fluorescent yellow-green in color. T or F

- **True**

131. This is a pentagon shape. T F

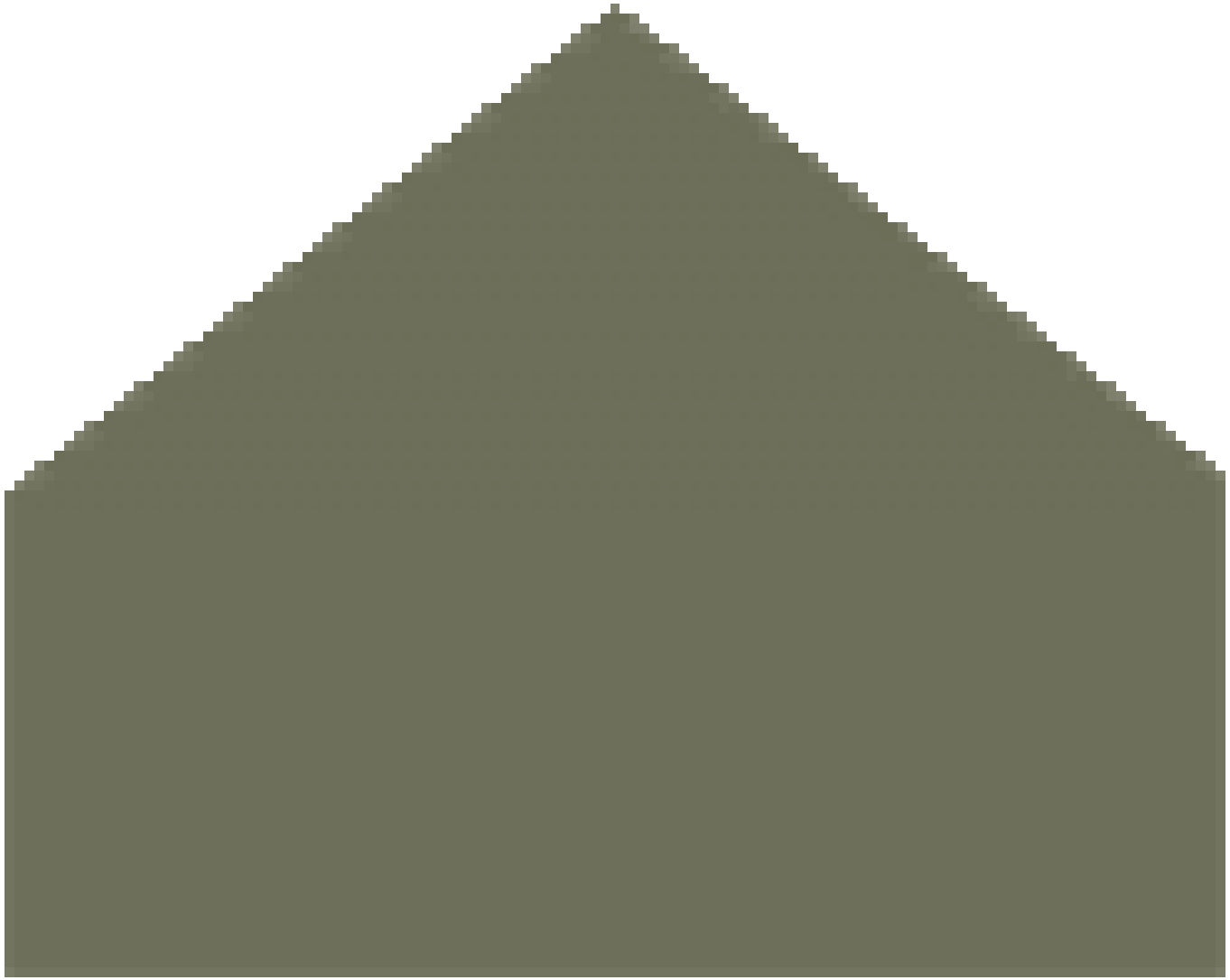

True School zone or school crossing

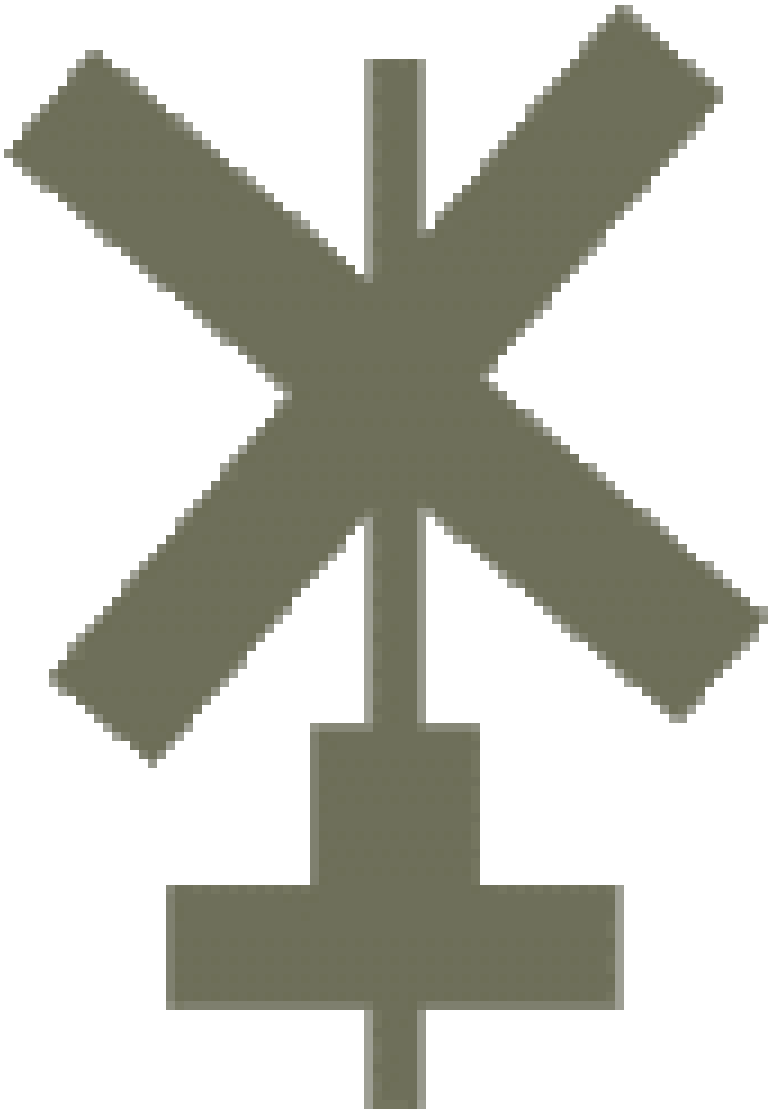

132.

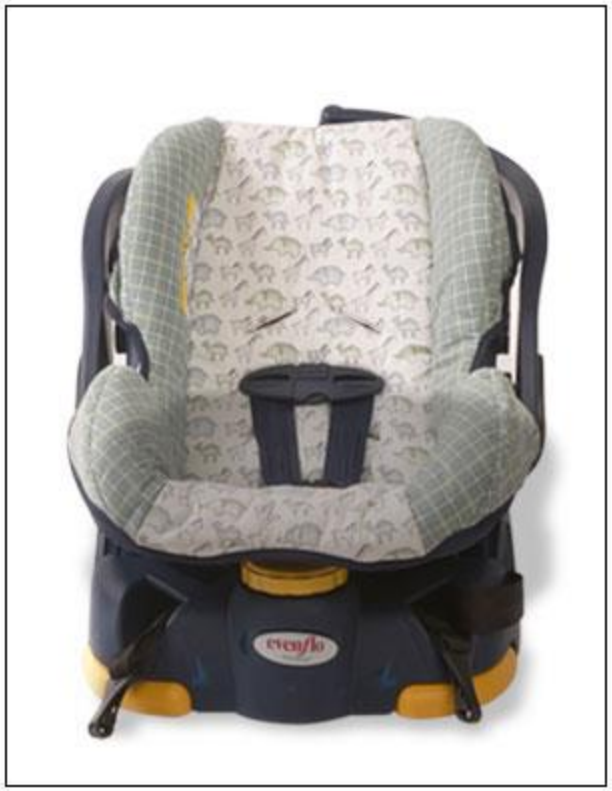

This sign is a railroad crossing sign and it denotes the number of tracks.

T F

True

133. The rear facing infant seat is for infants at least one year old and under 20lbs. T or F

- **True**

- **134.**

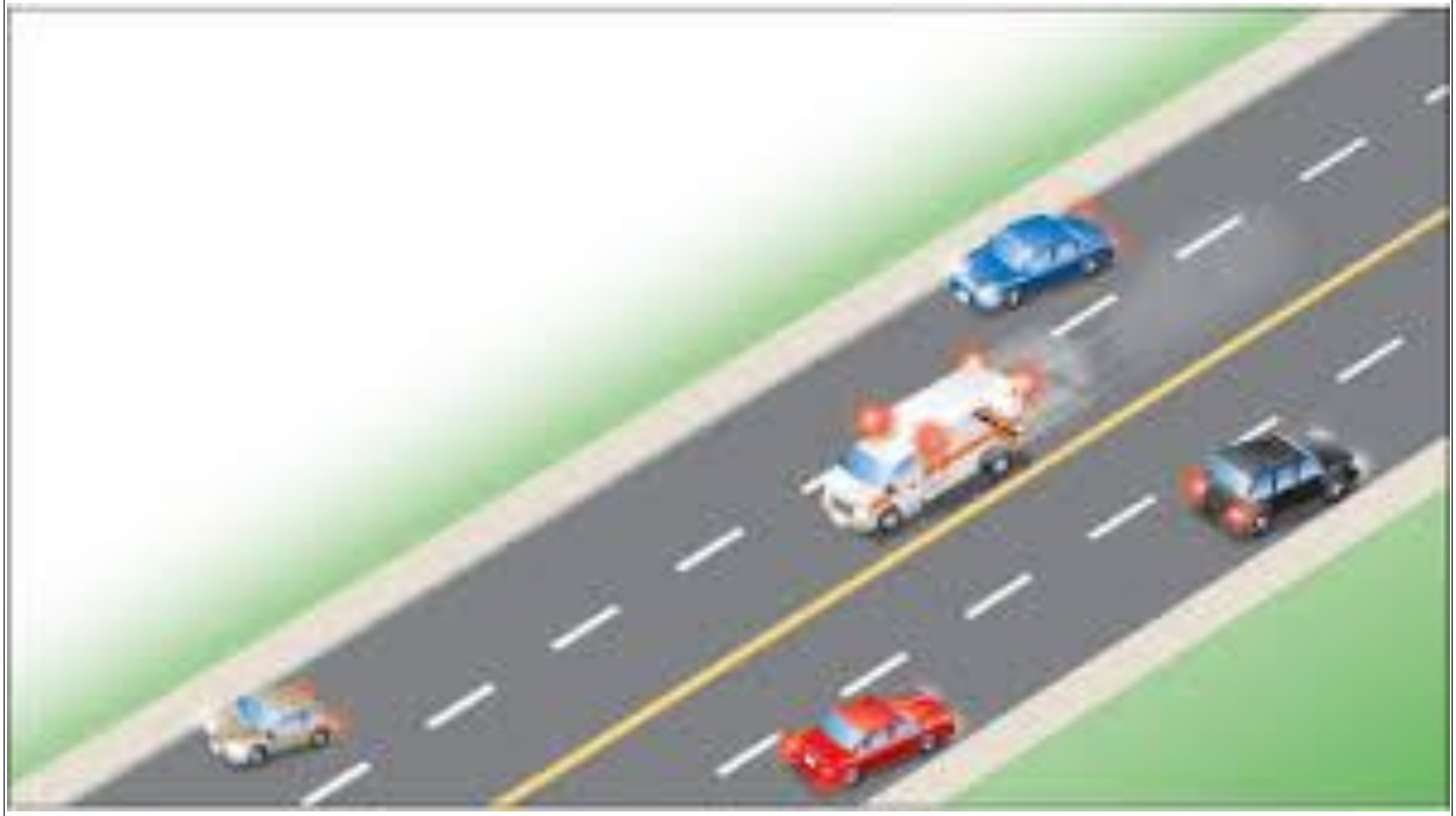

When an emergency vehicle using its sirens and flashing lights approaches a vehicle, the driver should pull to the right-hand edge of the roadway and stop,
- ***True* or *False***

- **True**

135.

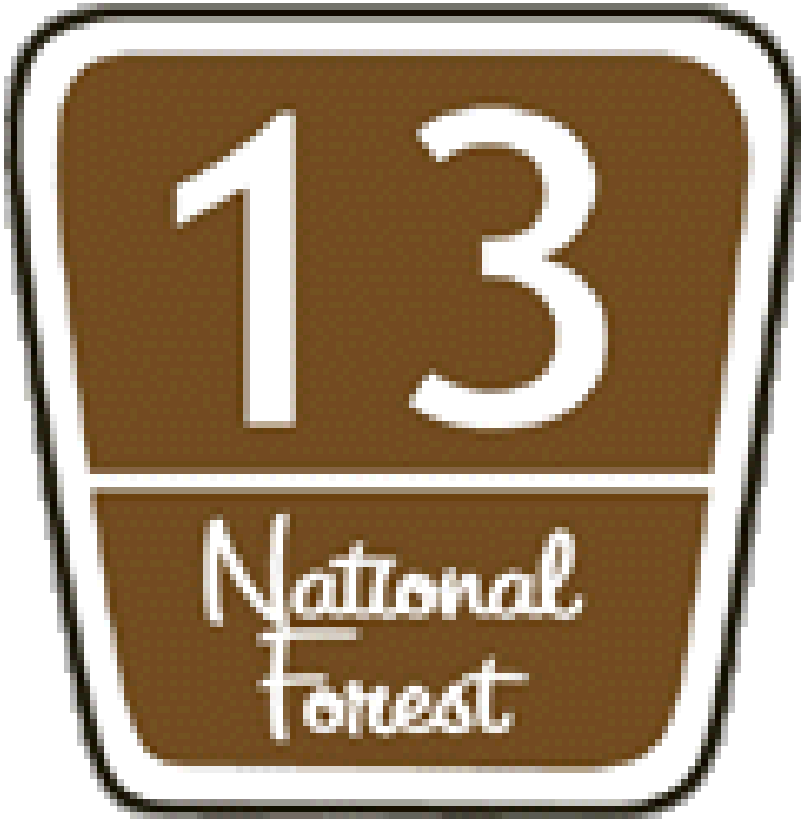

What is the color of recreational signs?

A) Blue and white

B) Green and white

C) Brown and white

D) Black and white

- C

- **136.**

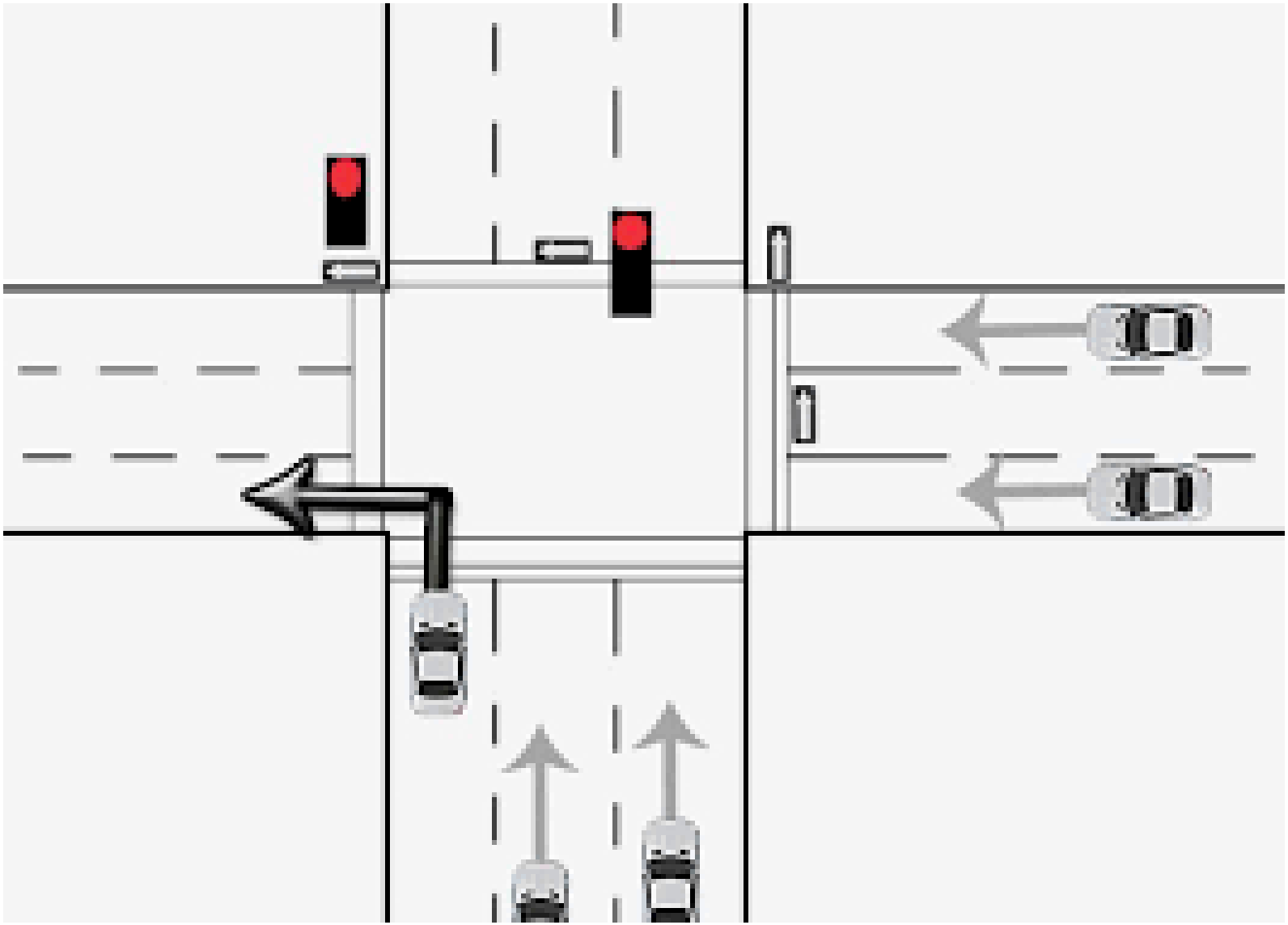

After making a proper stop and yielding to traffic or pedestrians within the intersection, it is permissible for drivers on a one-way street to turn left at a red light onto another one-way street that moves traffic to the left.

  True* or *False

- **True**

137. Which of the following contains the most amount of alcohol?

A) 12 oz beer

B) 5oz glass of wine

C) a shot of whiskey

D)They all contain the same amount of alcohol

- D

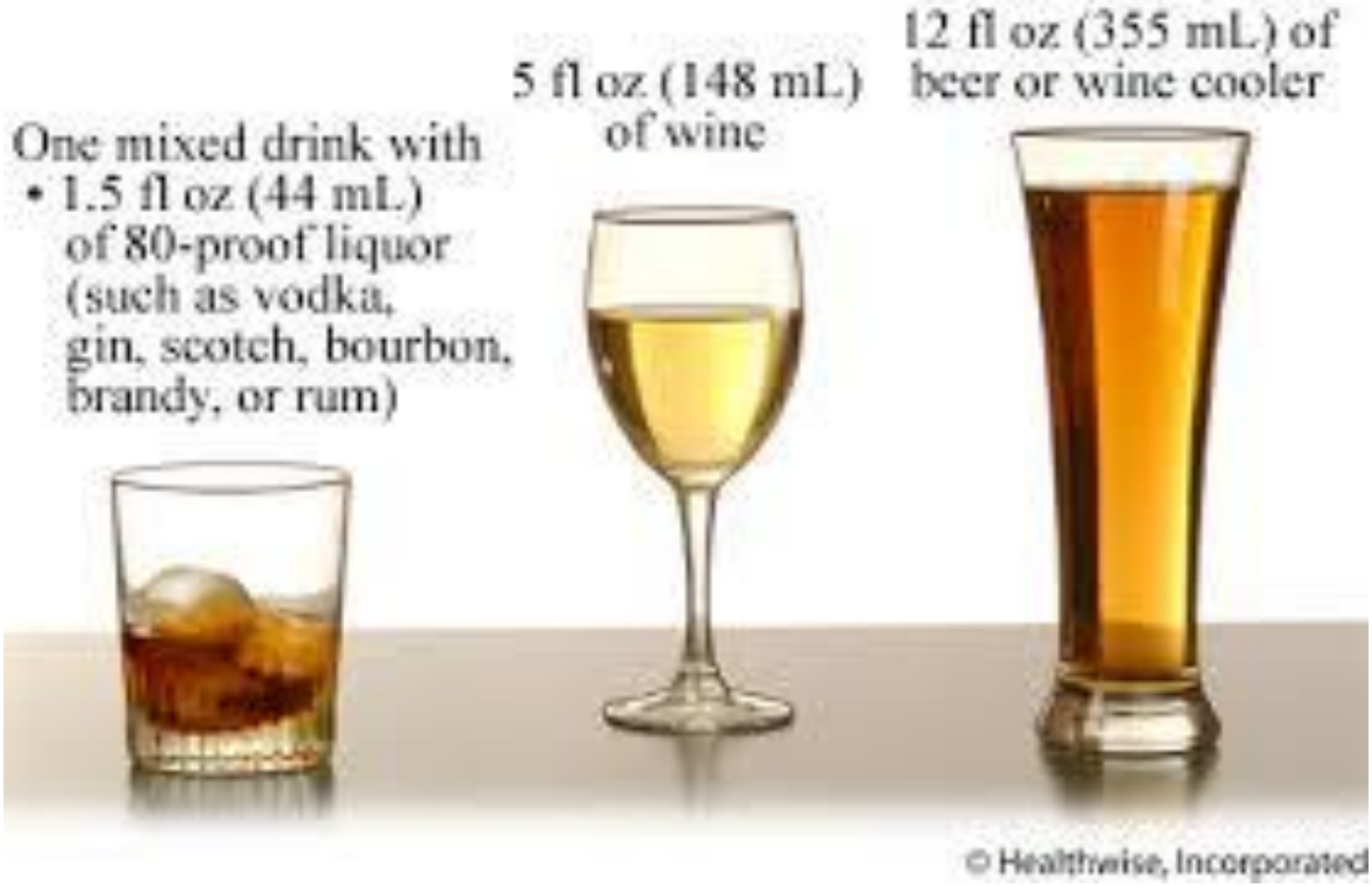
One mixed drink with
• 1.5 fl oz (44 mL) of 80-proof liquor (such as vodka, gin, scotch, bourbon, brandy, or rum)
5 fl oz (148 mL) of wine
12 fl oz (355 mL) of beer or wine cooler
© Healthwise, Incorporated

138.

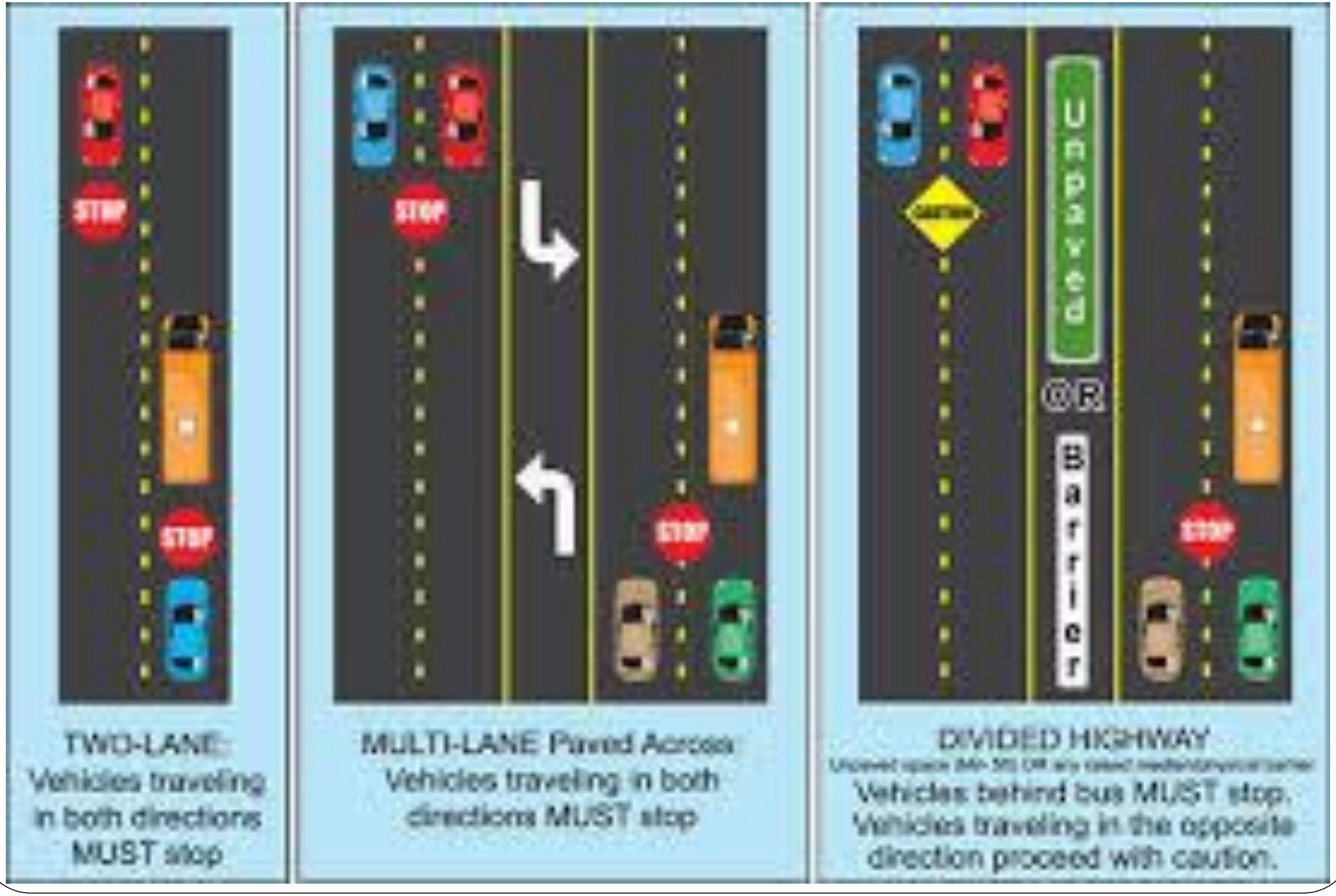

When on a two-lane roadway, drivers must stop their vehicles when approaching a stopped school bus with its red warning lights flashing and its stop signal arm extended.

True* or *False

- **True**

STOP
STOP
TWO-LANE:
Vehicles traveling in both directions MUST stop
STOP
STOP
MULTI-LANE Paved Across
Vehicles traveling in both directions MUST stop
Undivided
OR
Barrier
STOP
DIVIDED HIGHWAY
Vehicles behind bus MUST stop.
Vehicles traveling in the opposite direction proceed with caution.

139.

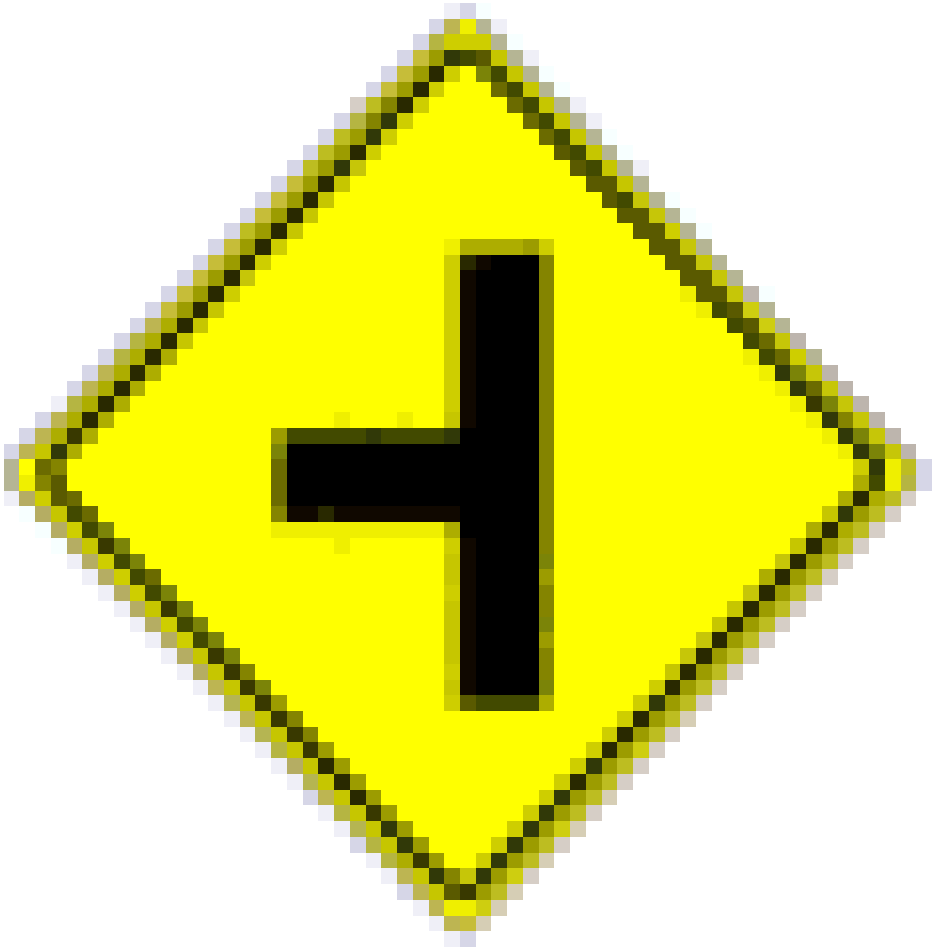

This sign means a roads enters from the left.

T or F

- True

140. This is a school crossing sign.

T or F

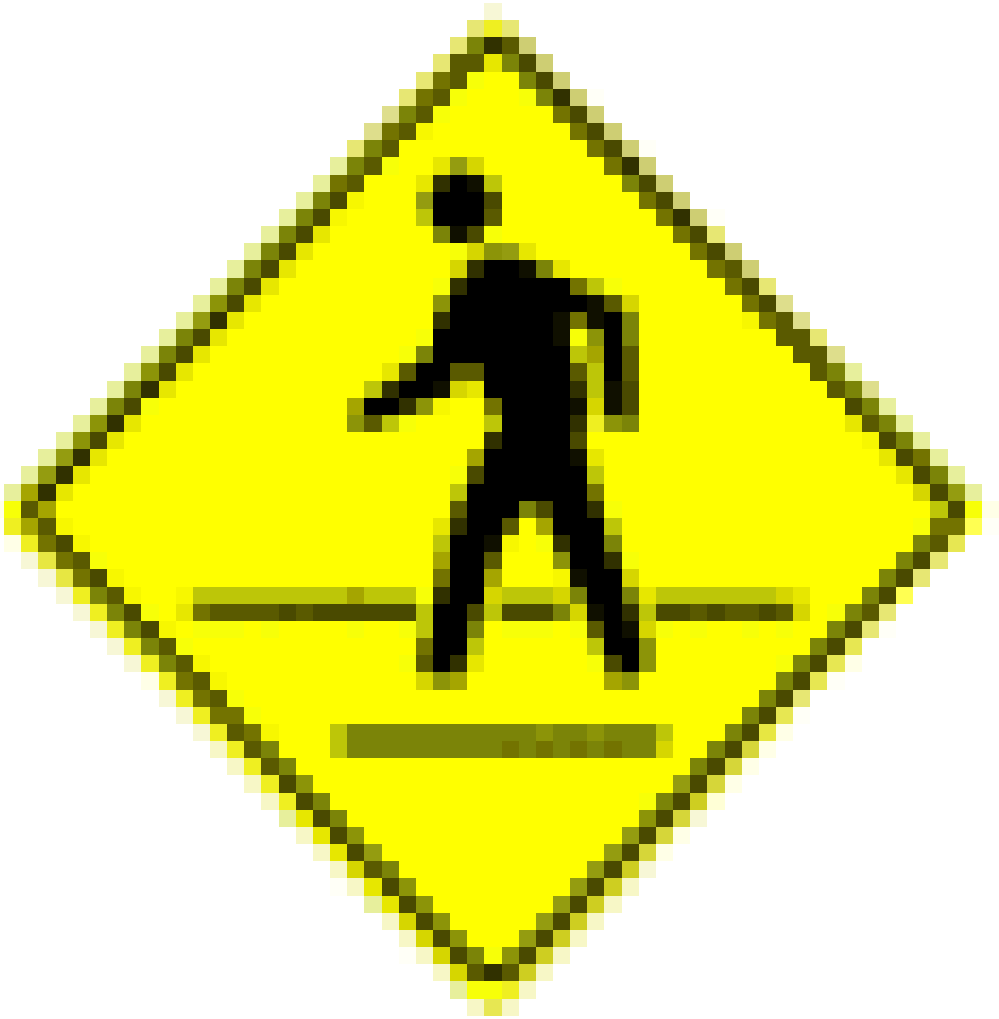

- False

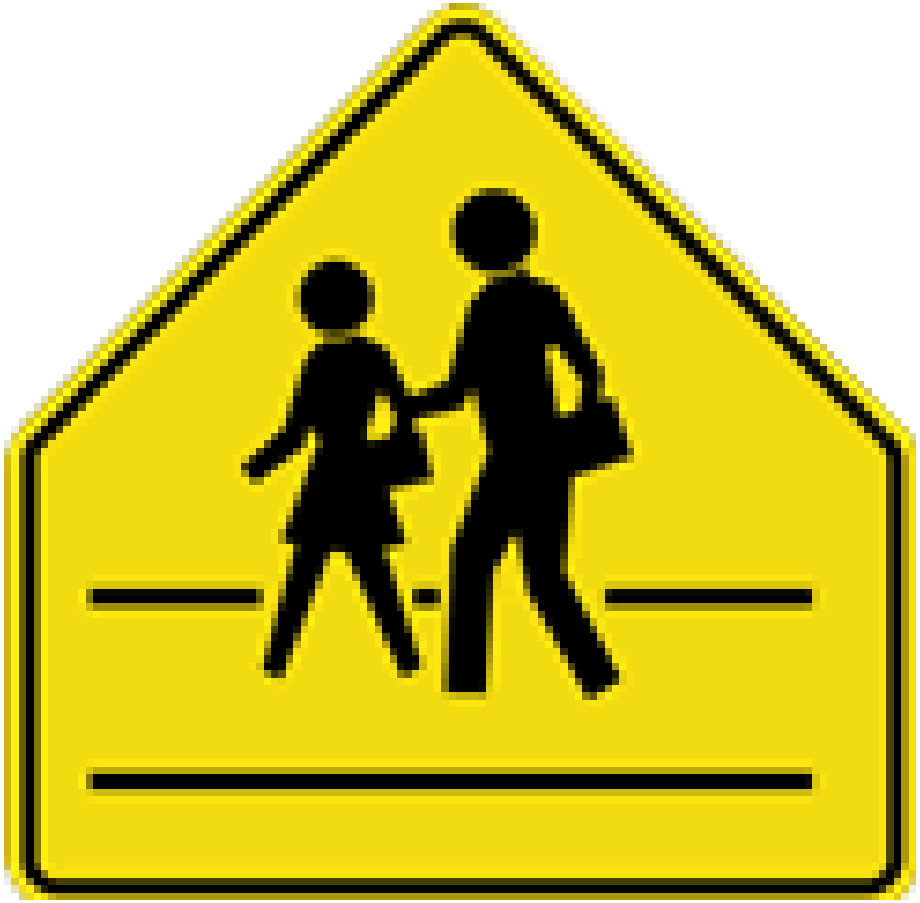

This is a school crossing Zone

141. You cannot go straight you must turn right or left. T or F

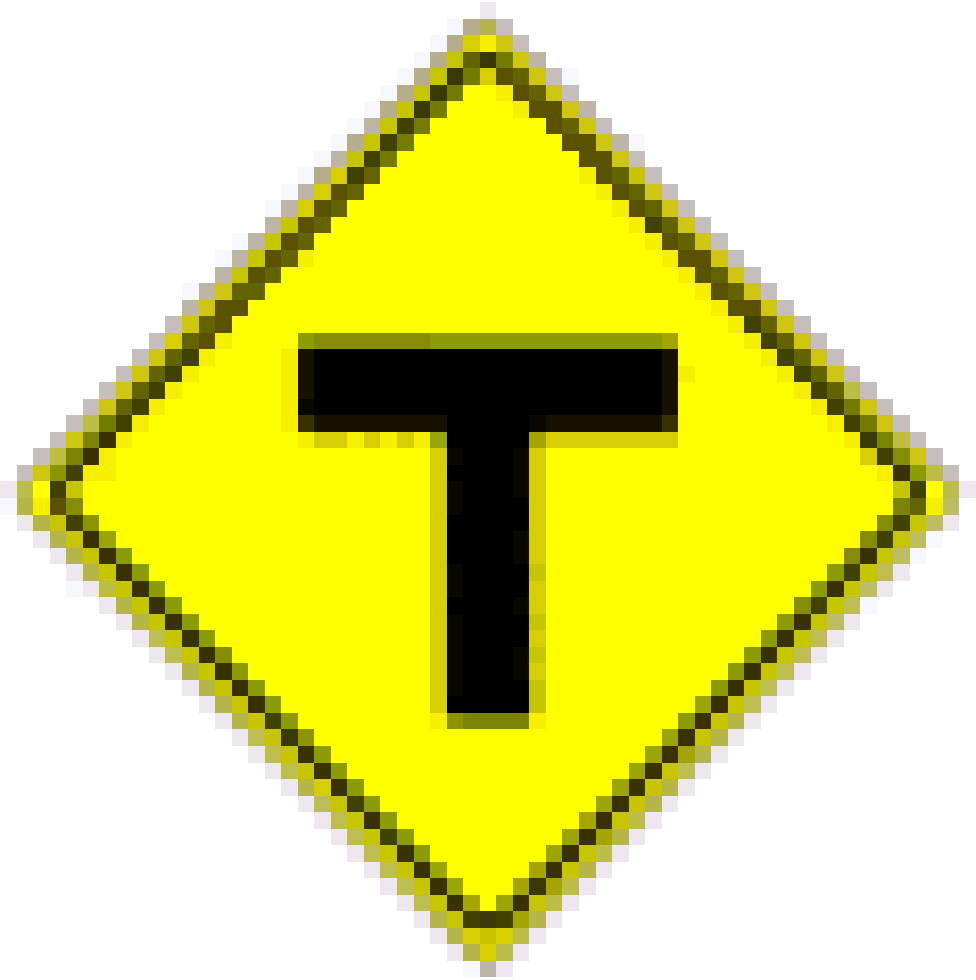

- **True**

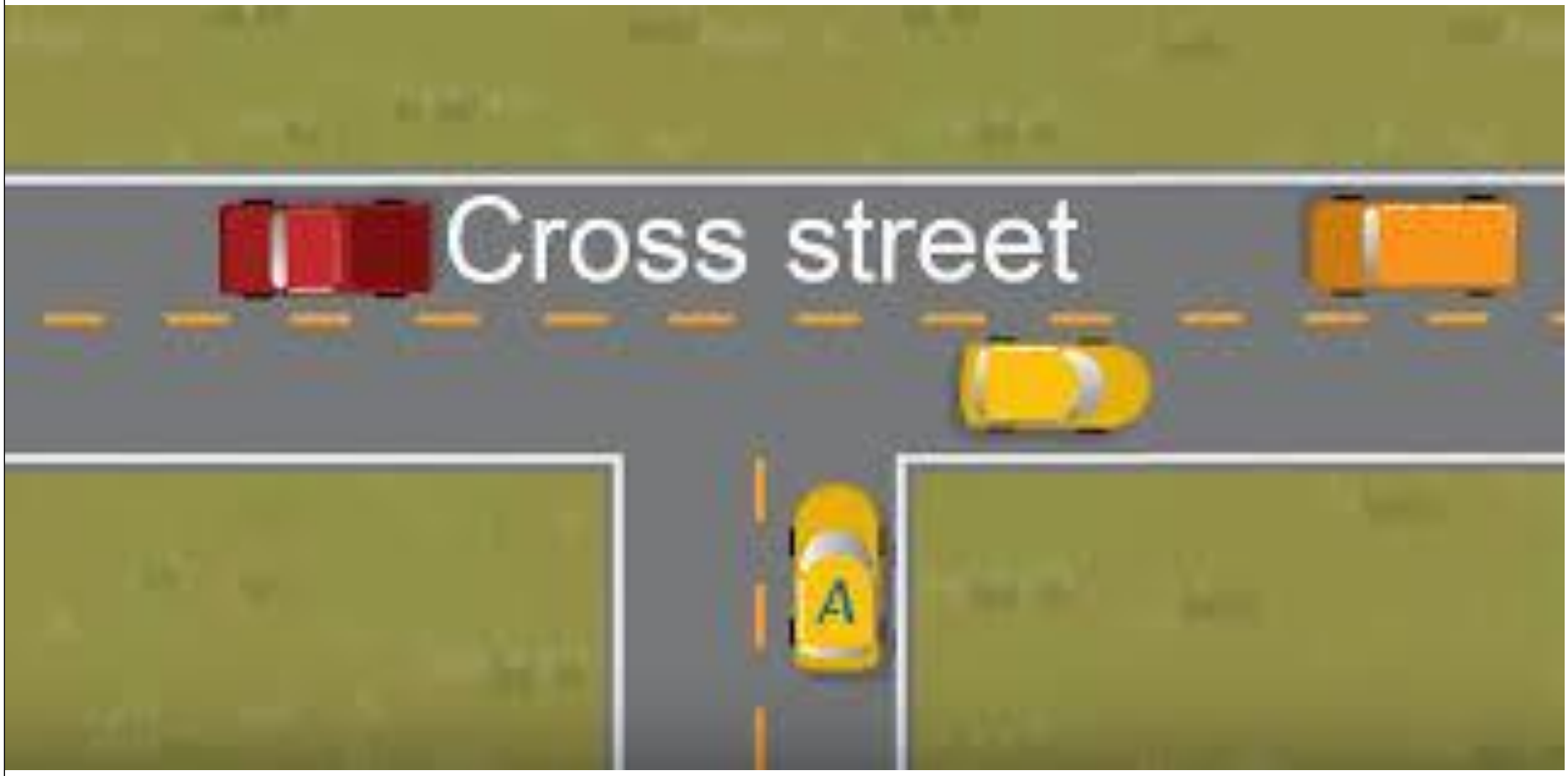

142. You may go straight or right from this lane.

- T or F

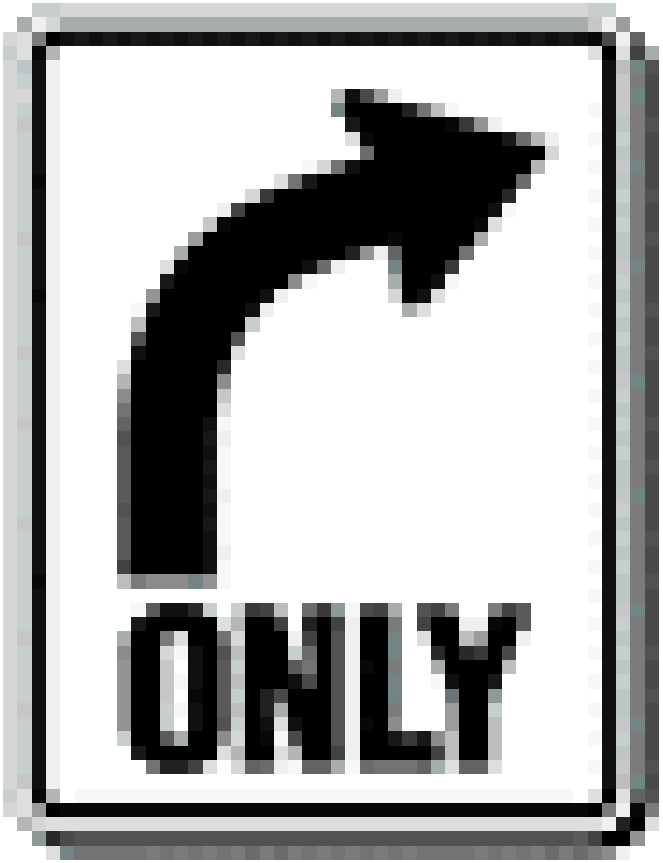

- **False - You must turn right**

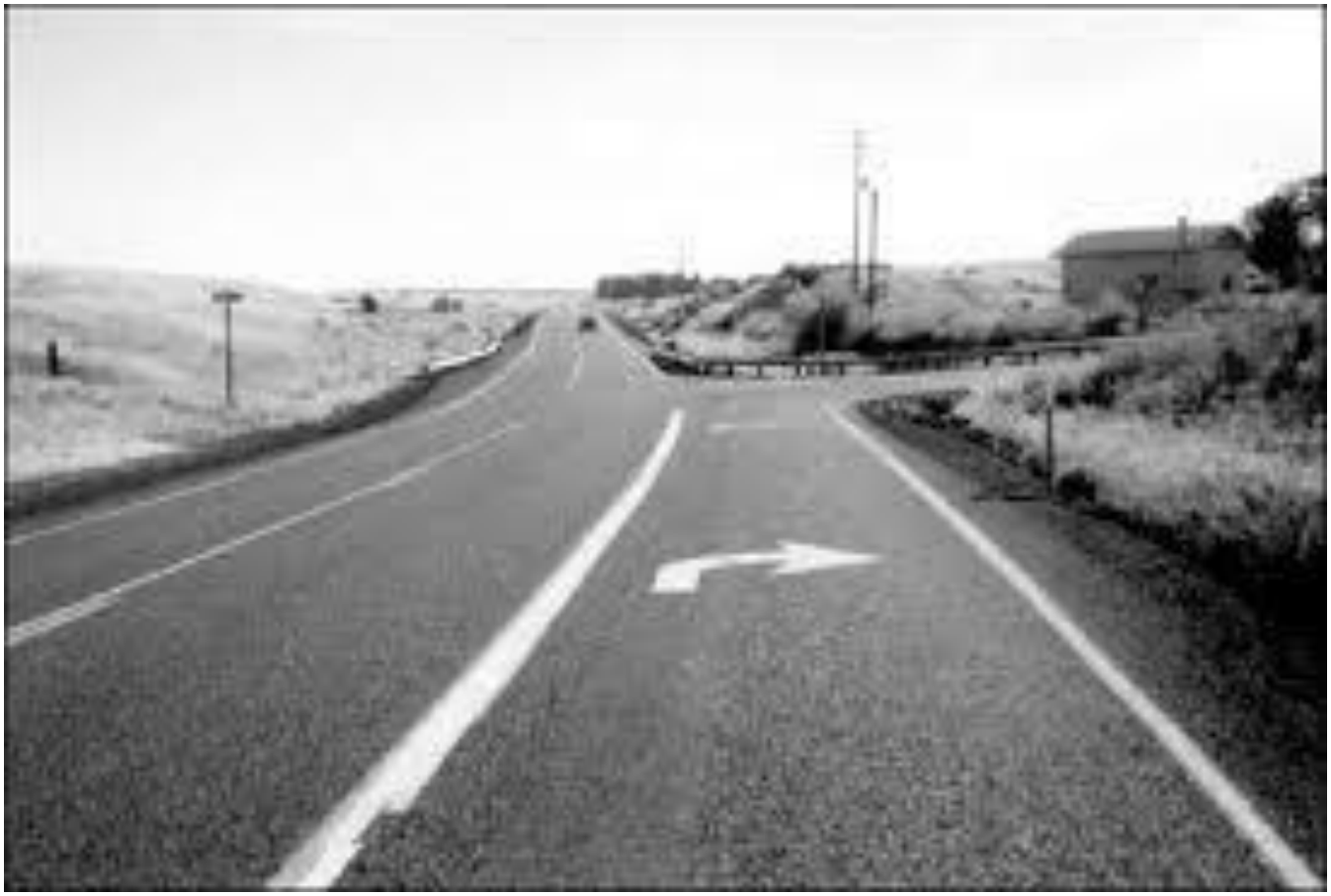

143. You may not turn left at this intersection. T or F

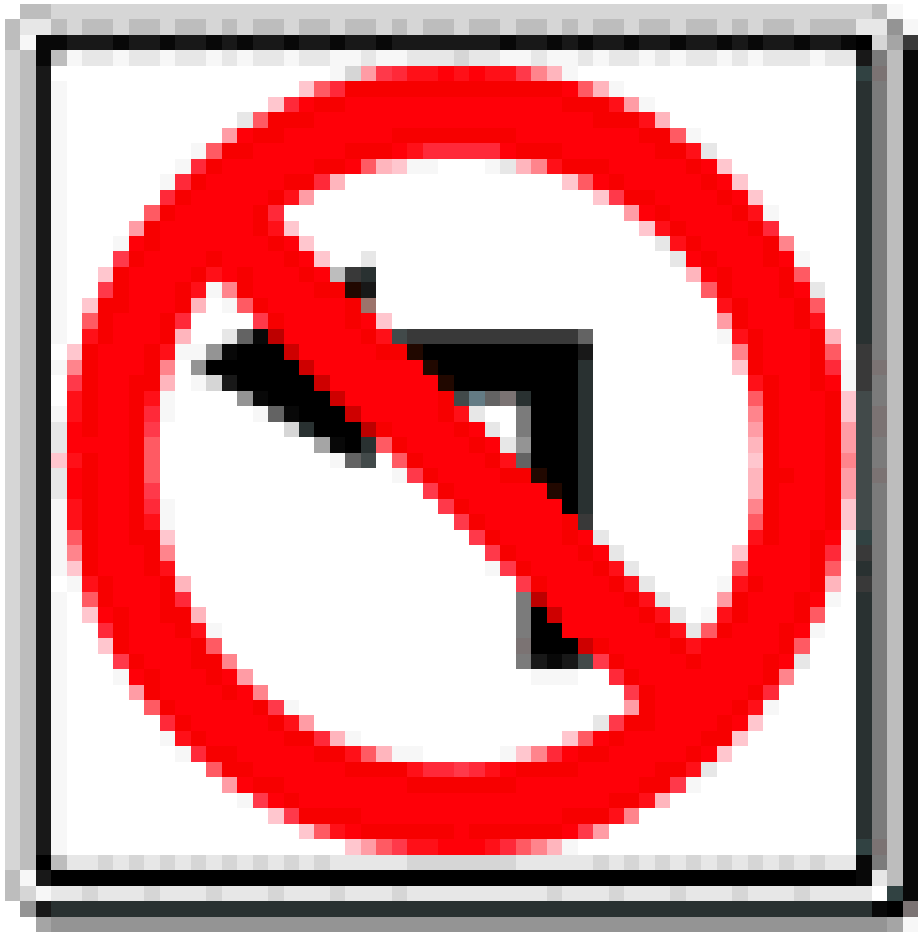

- **True**

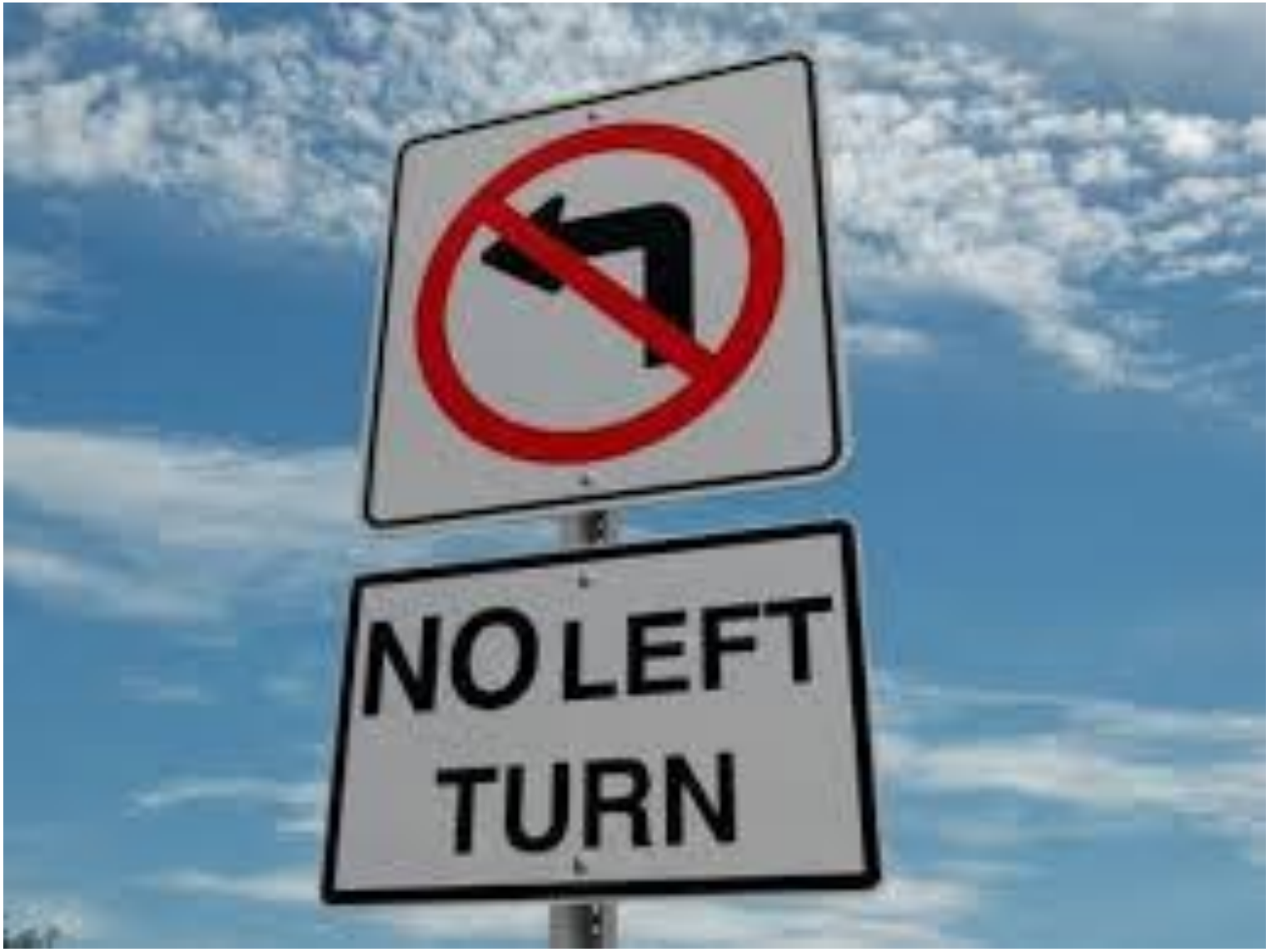

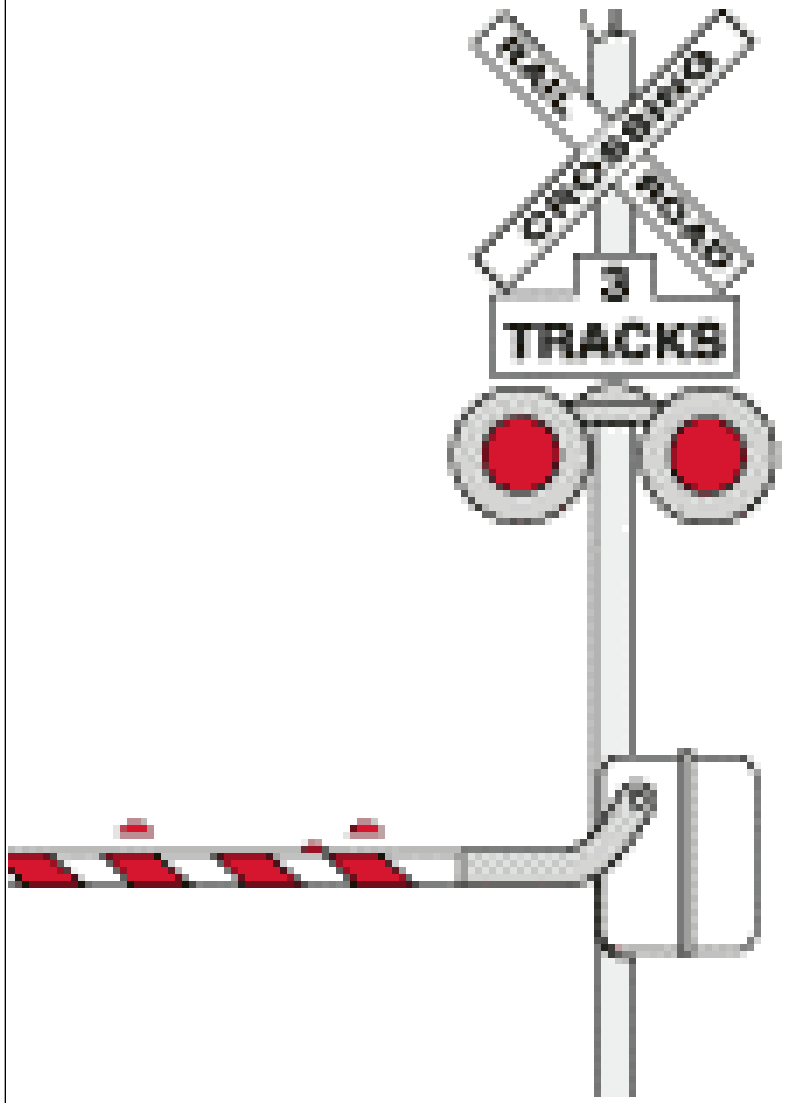

144.

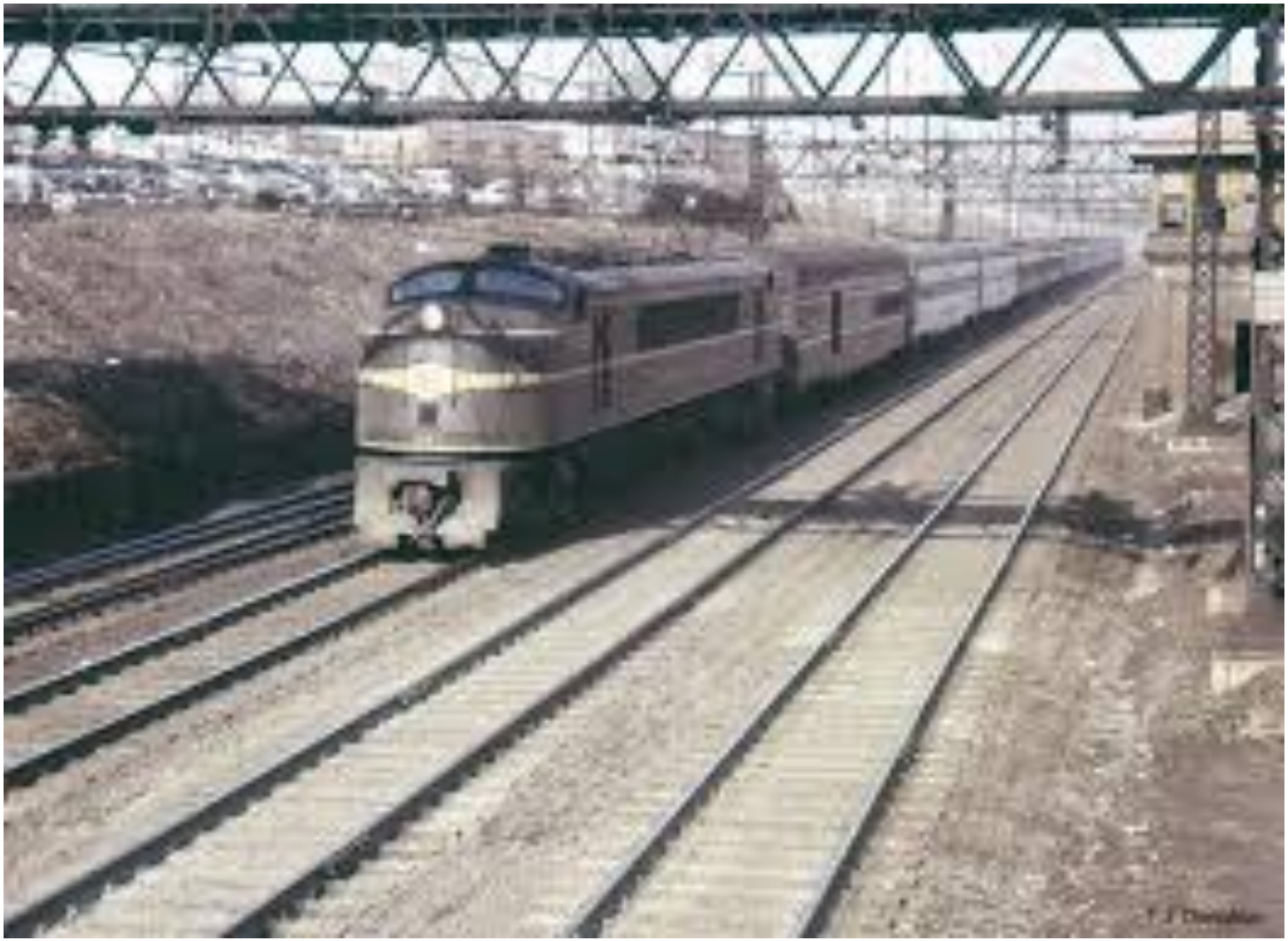

There are three sets of tracks at this crossing. T or F

True

The end

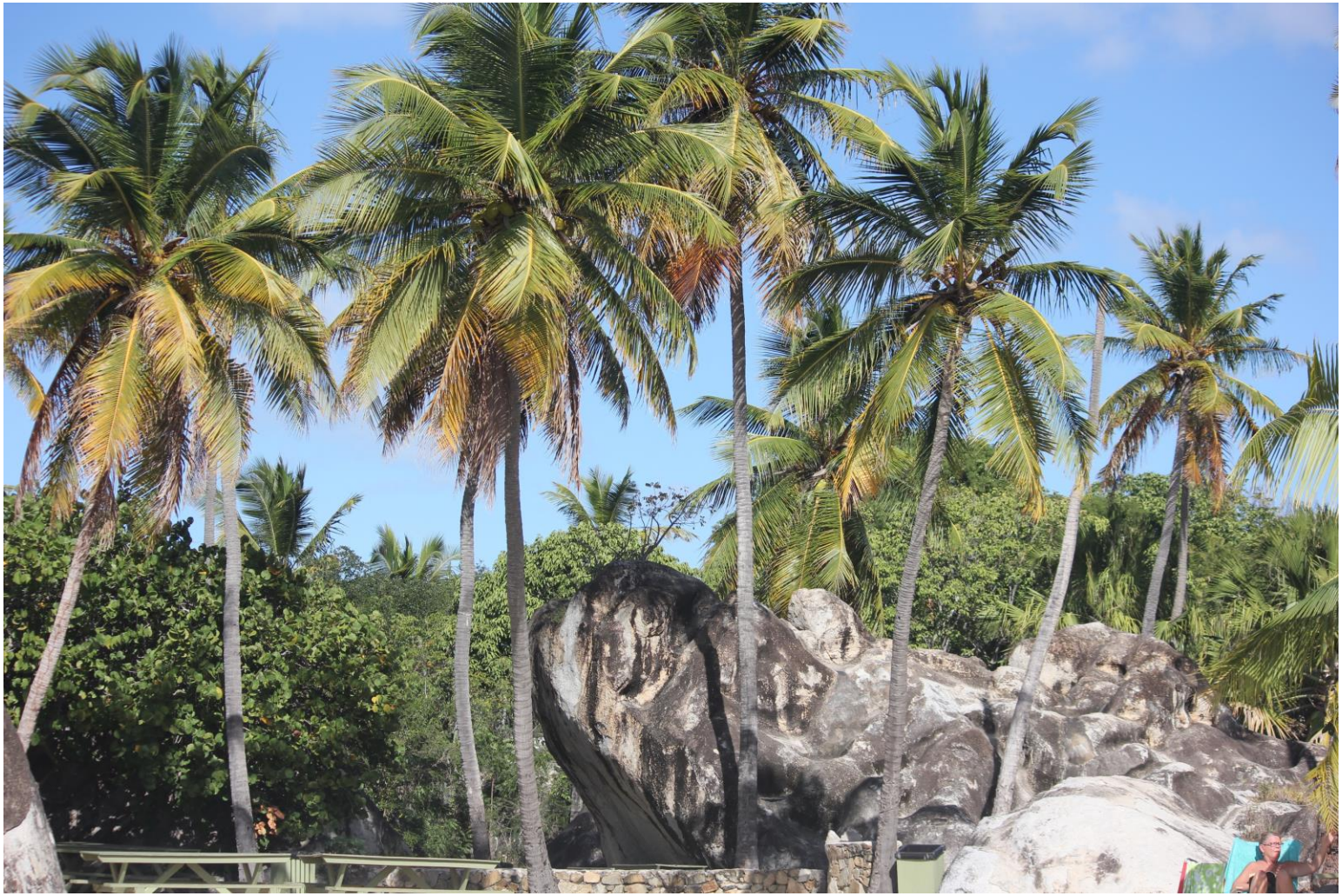