CHAPTER 5
TEST REVIEW

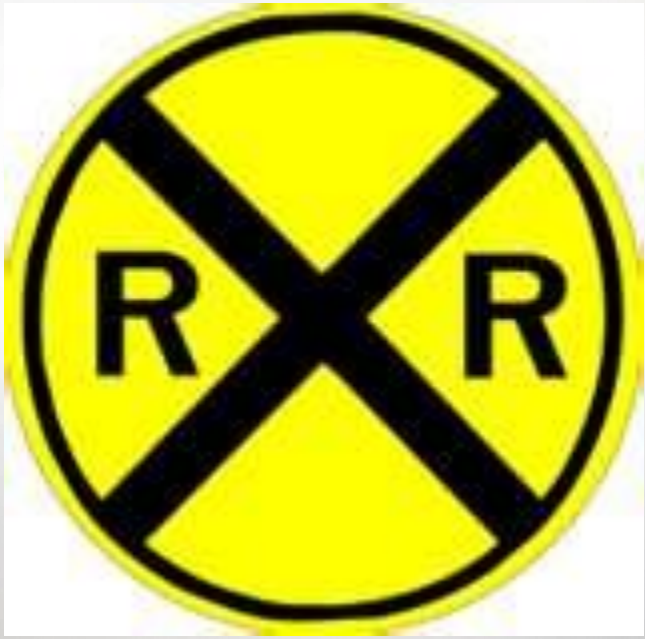

From a distance, what indication would warn you of a railroad crossing?

THE ROUND YELLOW SIGN

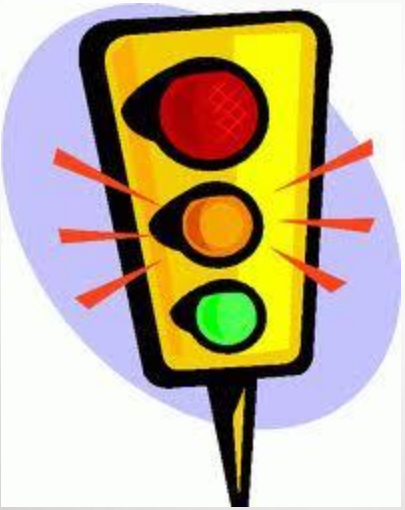

- What should you do at an intersection where there is a flashing yellow light?

A. SLOW DOWN AND GO AHEAD WITH CAUTION.

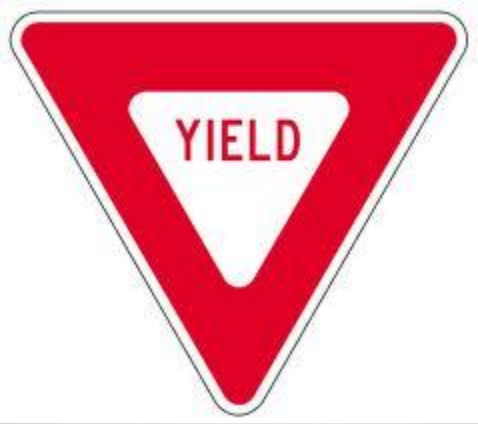

- What does a yield sign mean?

B. SLOW DOWN AND BE PREPARED TO STOP IF NECESSARY.

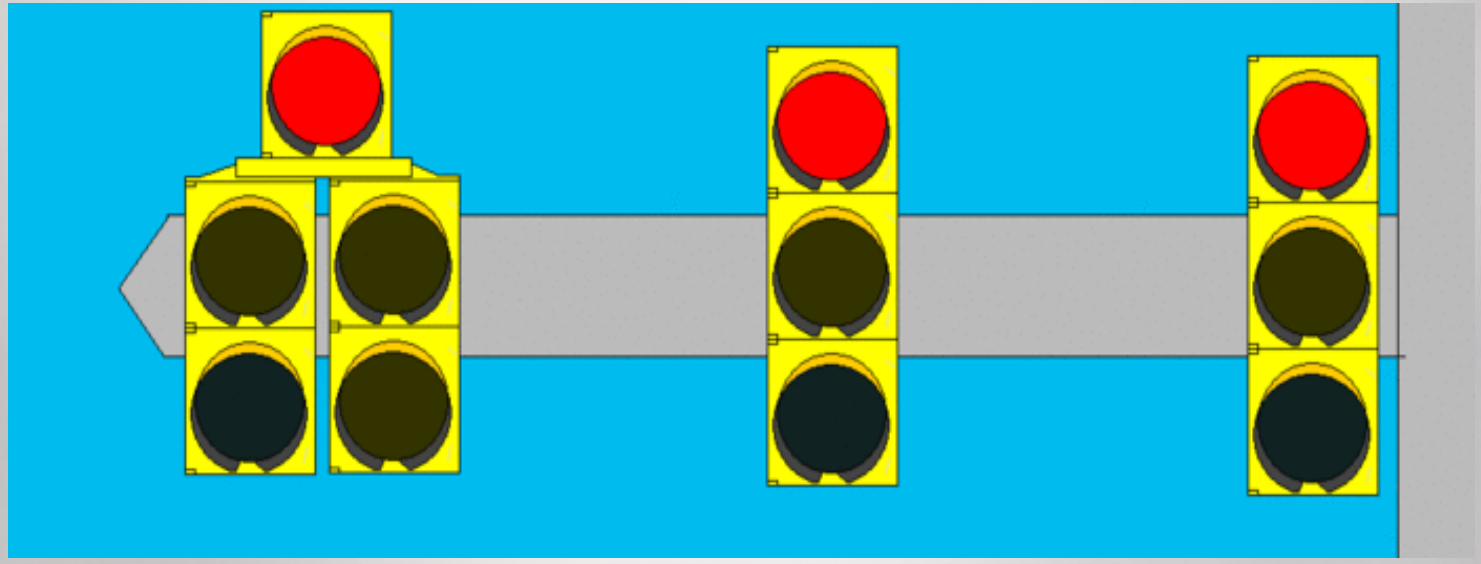

- The light on top of a traffic signal is usually:

RED

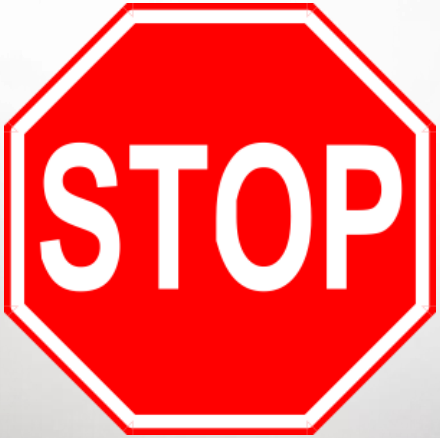

- What does a stop sign mean?

COME TO A FULL STOP AND GO AHEAD ONLY WHEN IT IS SAFE TO DO SO.

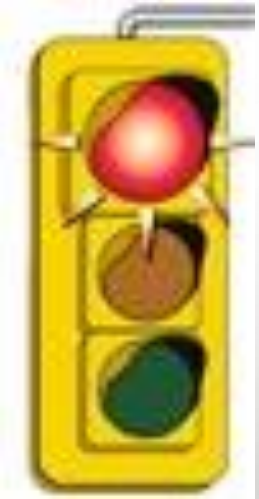

- What should you do when you come to a flashing red light at an intersection?

STOP COMPLETELY AND GO AHEAD WHEN THE INTERSECTION IS CLEAR.

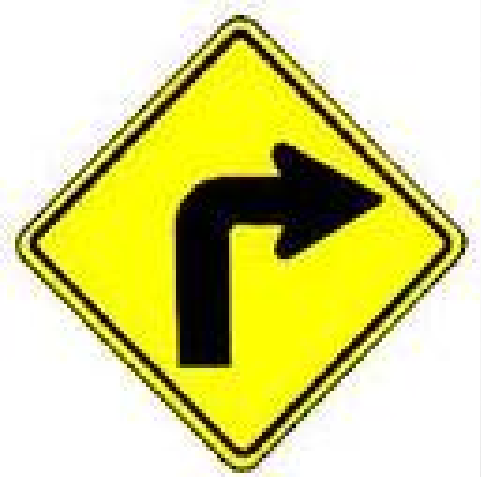

- The sign indicating an approaching curve is?

A. DIAMOND SHAPED

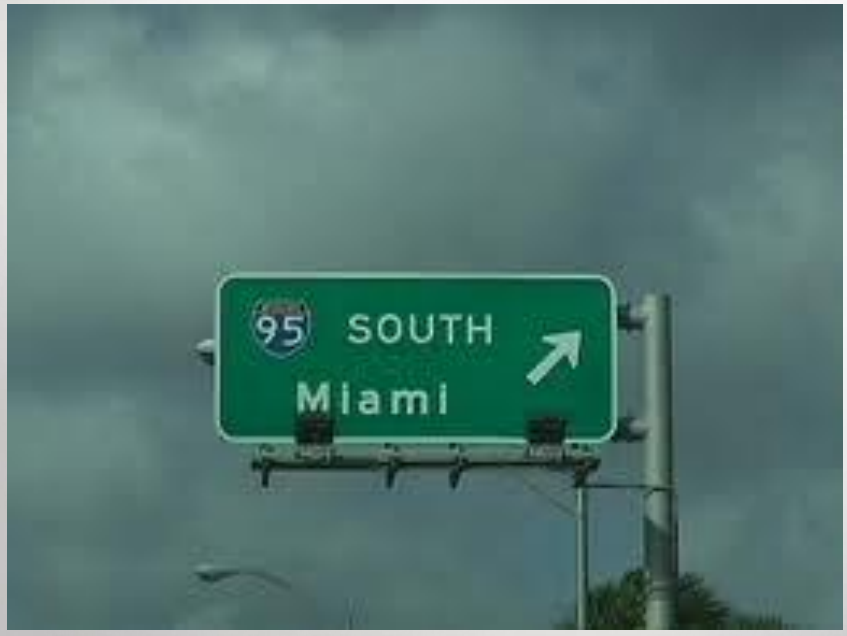

- What are the colors of destination signs:

A. GREEN AND WHITE

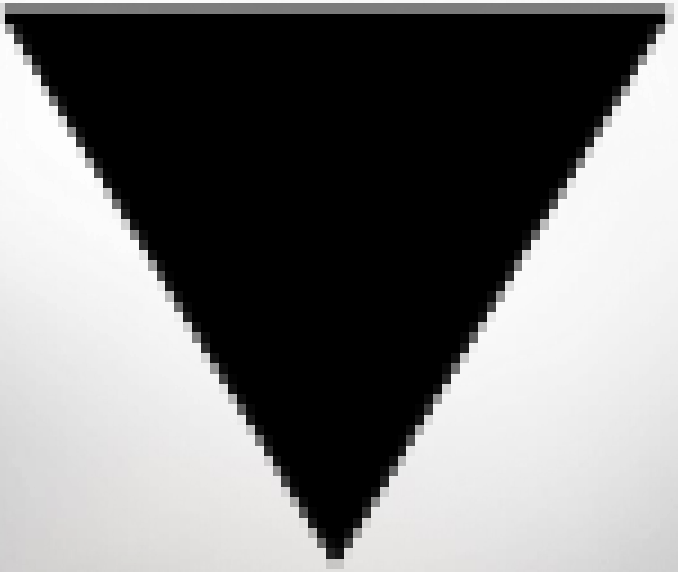

- Which of these figures is the shape of a yield sign?

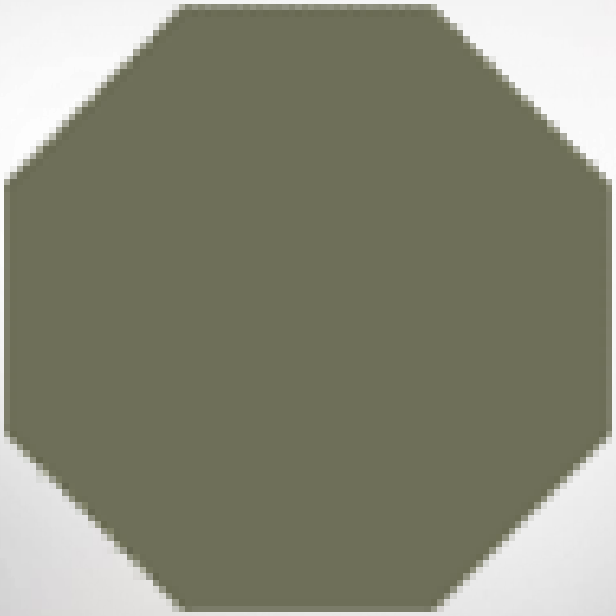

- Which of these figures is the shape of a stop sign?

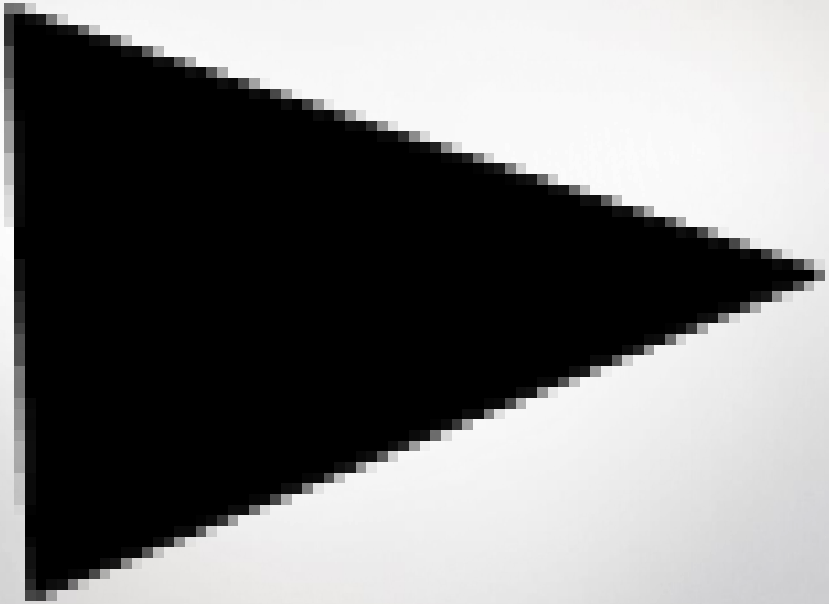

- Which of these figures is the shape of a no passing zone?

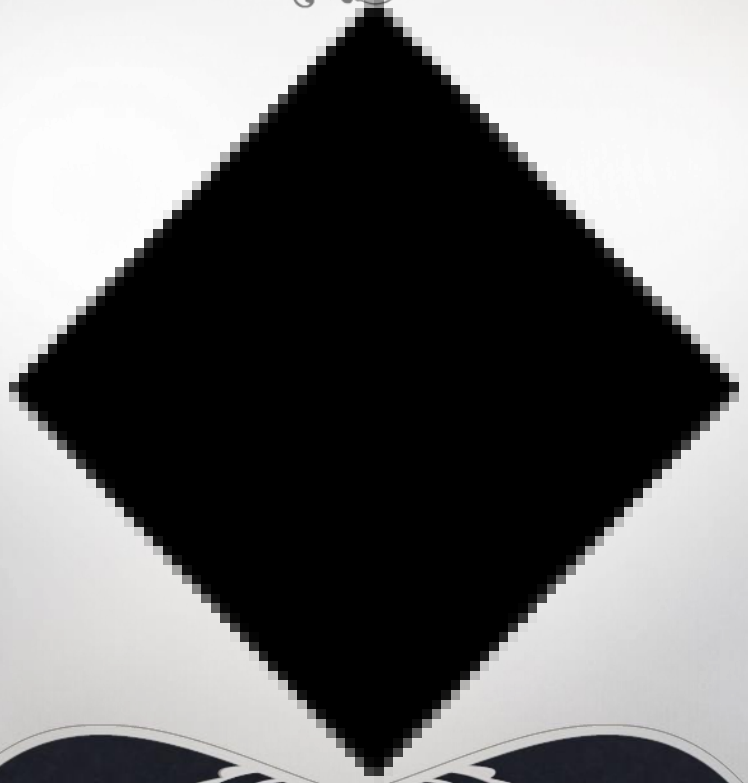

- Which of these figures is the shape of a highway sign which warns you of hazards such as curves or steep hills?

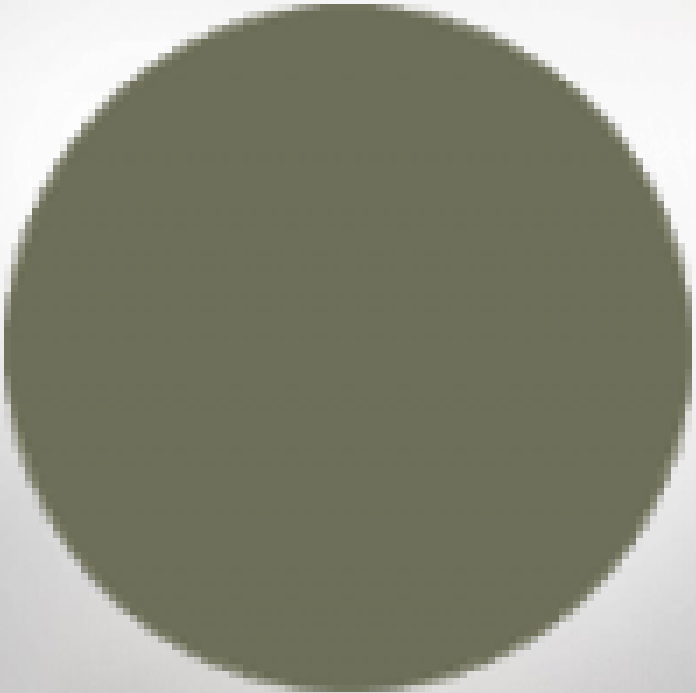

- Which of these figures is the shape of a railroad crossing sign?

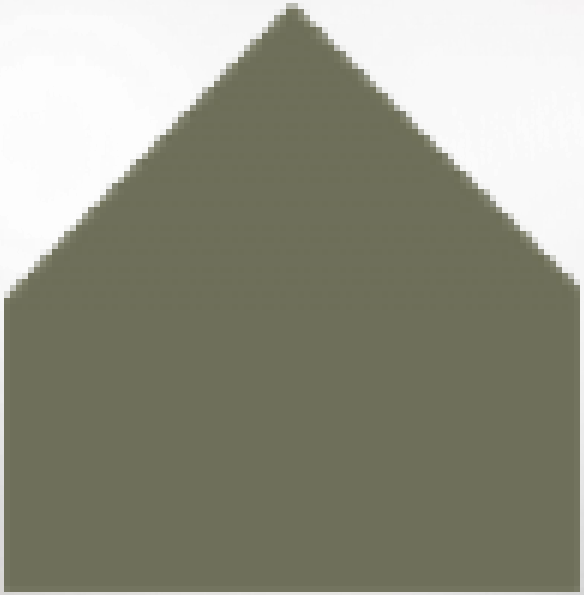

- Which of these figures is the shape of a school crossing?

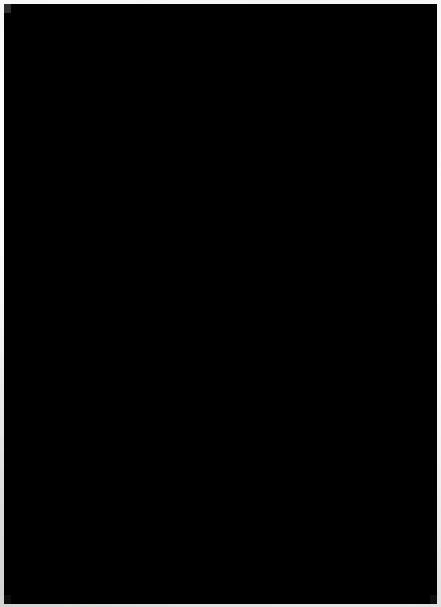

- Which of these figures is the shape of a speed limit sign?

TRUE OR FALSE

A red circle with a red slash mark across a symbol indicates that you should take that certain course of action.

FALSE

- Prohibits

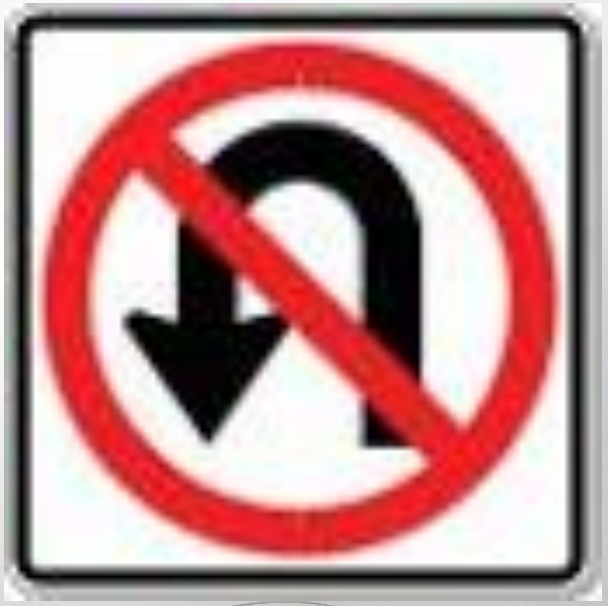

If a traffic signal is out of order, come to a complete stop, and then behave as you would at an intersection with a four- way stop

FALSE

- The manual page 60

- If a traffic signal is not functioning, treat the intersection as you would an uncontrolled intersection

After stopping at a red light, you may make a right turn if traffic permits you to turn in that direction.

TRUE

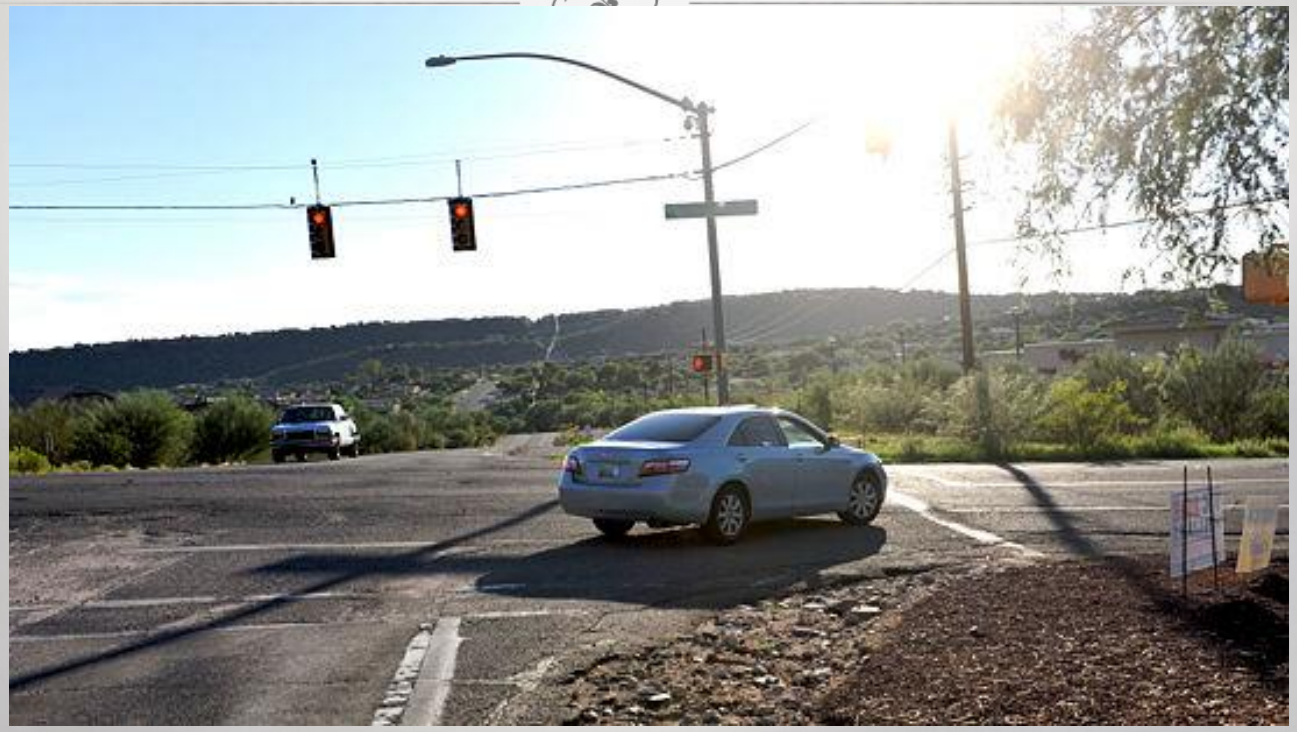

The color and shape of a sign gives you a general idea of what the sign says before you are close enough to read it.

TRUE

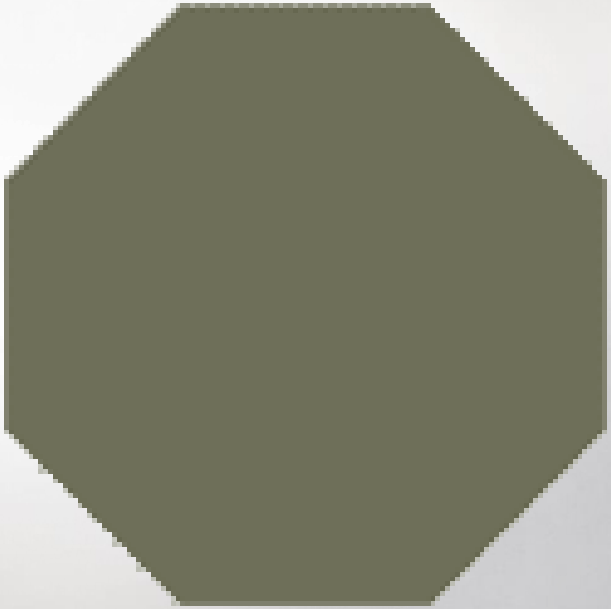

You are to slow down when you see an orange sign with black letters.

TRUE

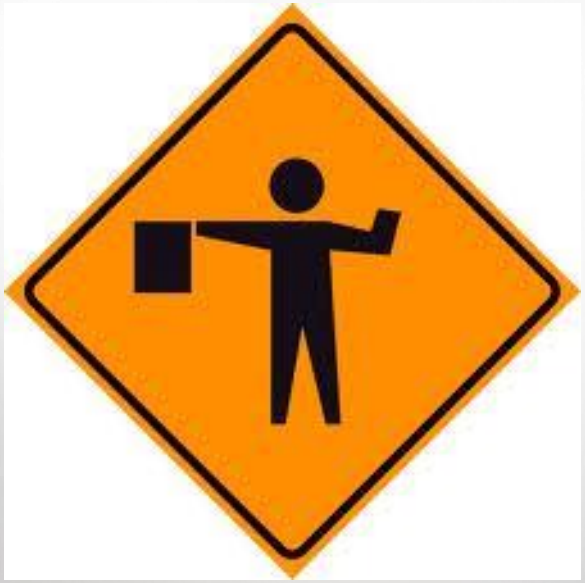

A yield sign means to always come to a complete stop if there are vehicles present or not.

FALSE

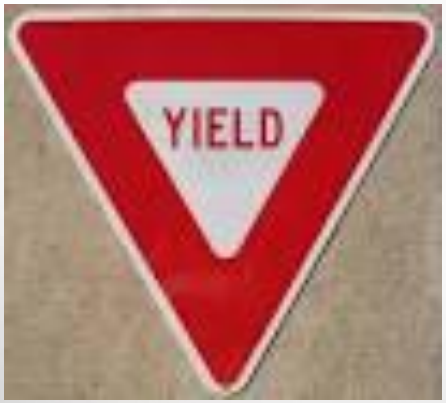

Two or more people must occupy the vehicle to use a carpool

TRUE

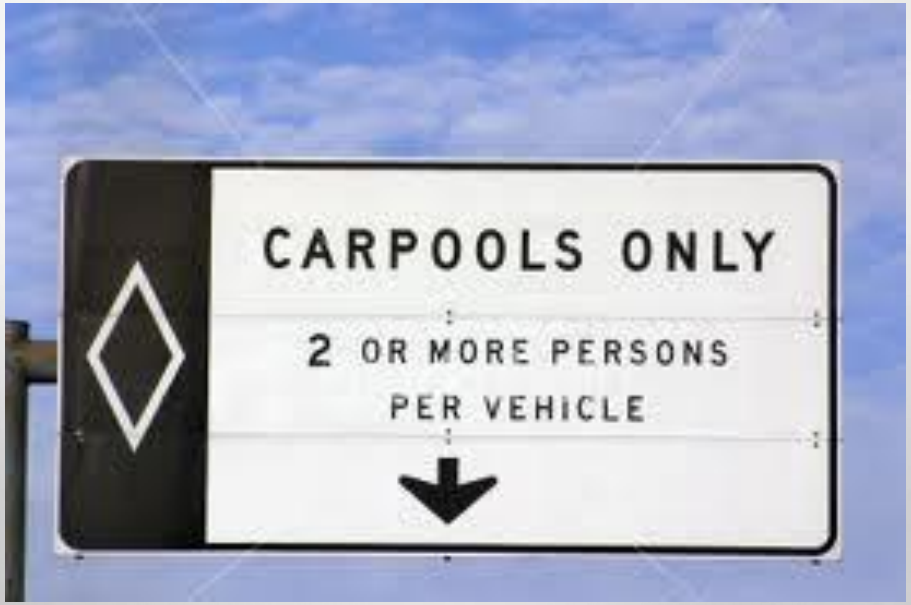

Regulatory signs alert you that possible hazards are ahead.

FALSE

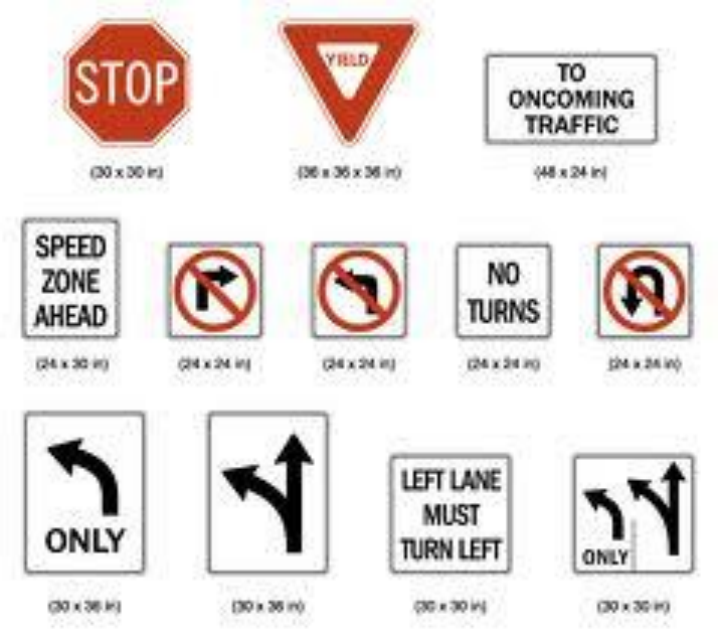
STOP
YIELD
TO ONCOMING TRAFFIC
SPEED ZONE AHEAD
NO TURNS
ONLY
LEFT LANE MUST TURN LEFT
ONLY

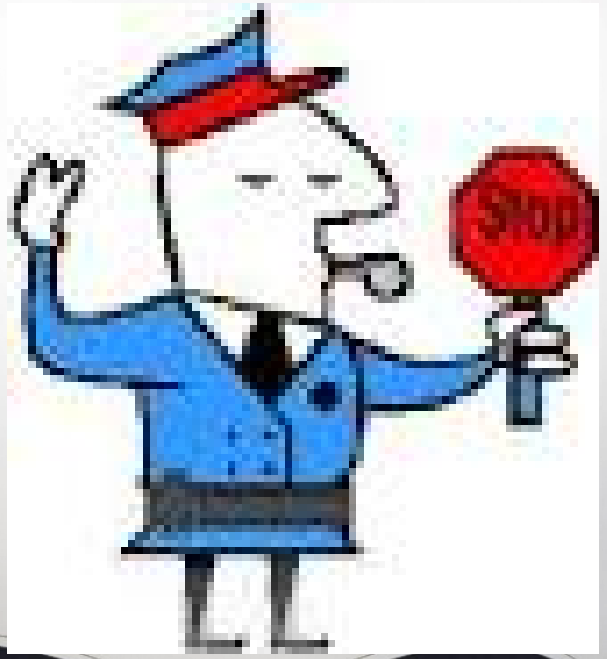

When a officer is signaling drivers at an intersection do not obey the officer, but obey the traffic light ahead.

FALSE

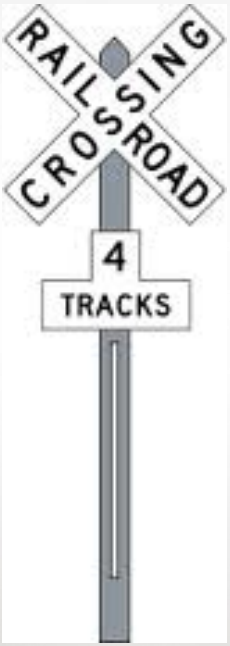

If there is more than one railroad track, a sign above the cross bucks indicates the number of tracks.

FALSE

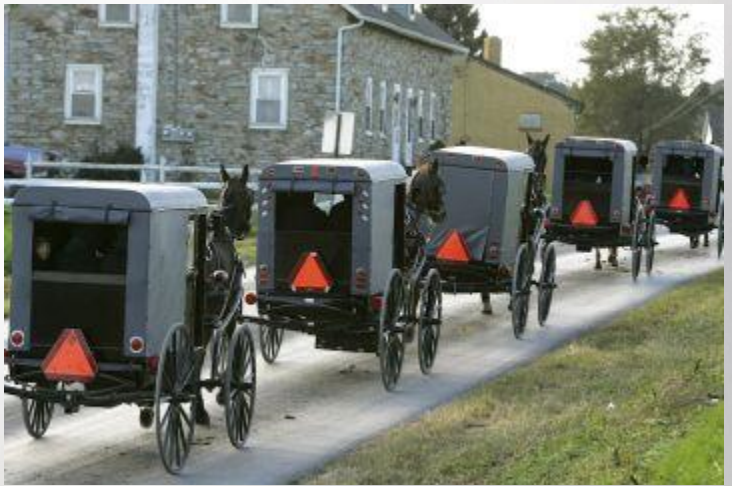

The Slow-Moving Vehicle Emblem must be displayed on all vehicles traveling at a speed of 30mph or less.

TRUE

- 30 mph or less

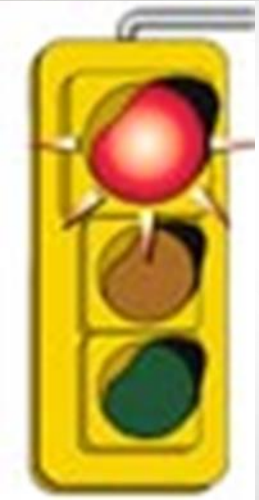

A flashing red light means to stop until the light turns green.

FALSE

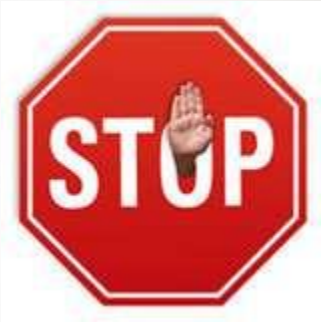

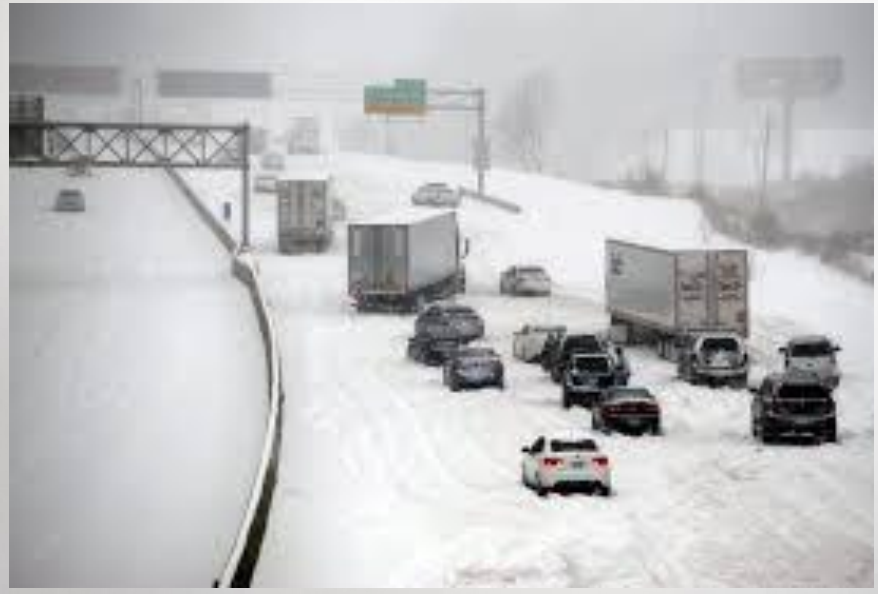

You can never go below the minimum speed limit.

FALSE

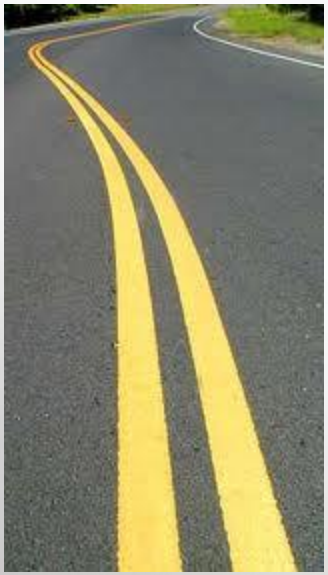

A solid yellow line separating traffic indicates that passing traffic is prohibited in areas where this marking is present.

TRUE

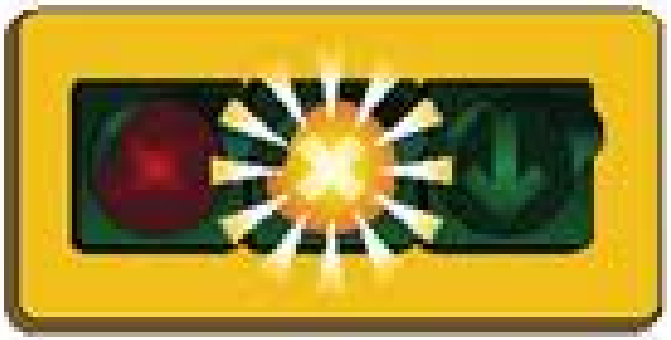

The flashing yellow X means you can use the lane below the flashing yellow X to make a left turn.

TRUE

MATCHING

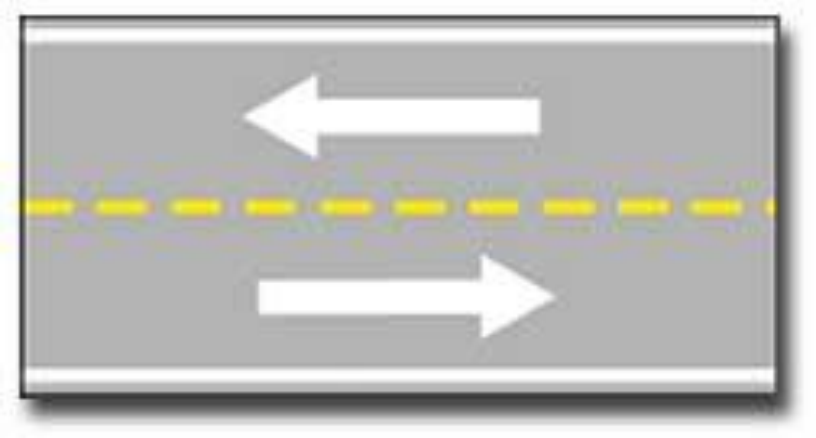

_____ separate traffic traveling in opposite directions.

YELLOW LINES

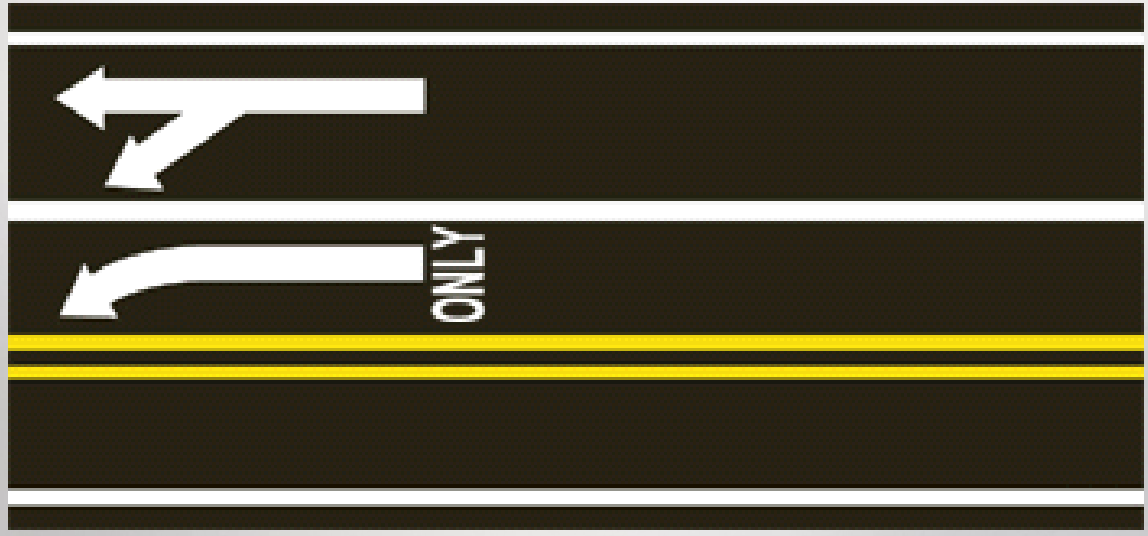

- _____ _____ painted on your lane means you may move only in the direction of the arrow

WHITE ARROW

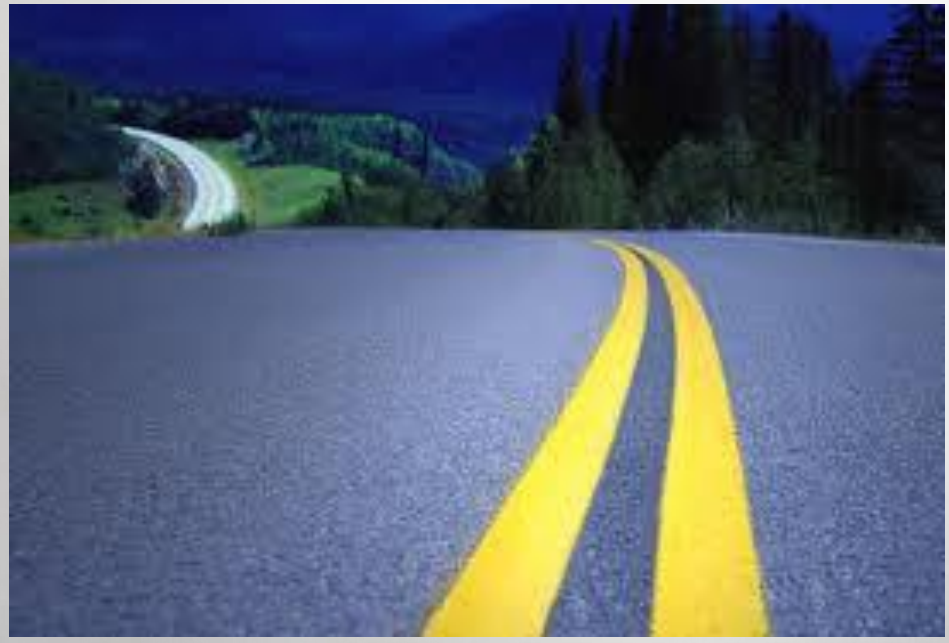

- ._____ at the left of your lane means it is unsafe to pass.

SOLID LINE

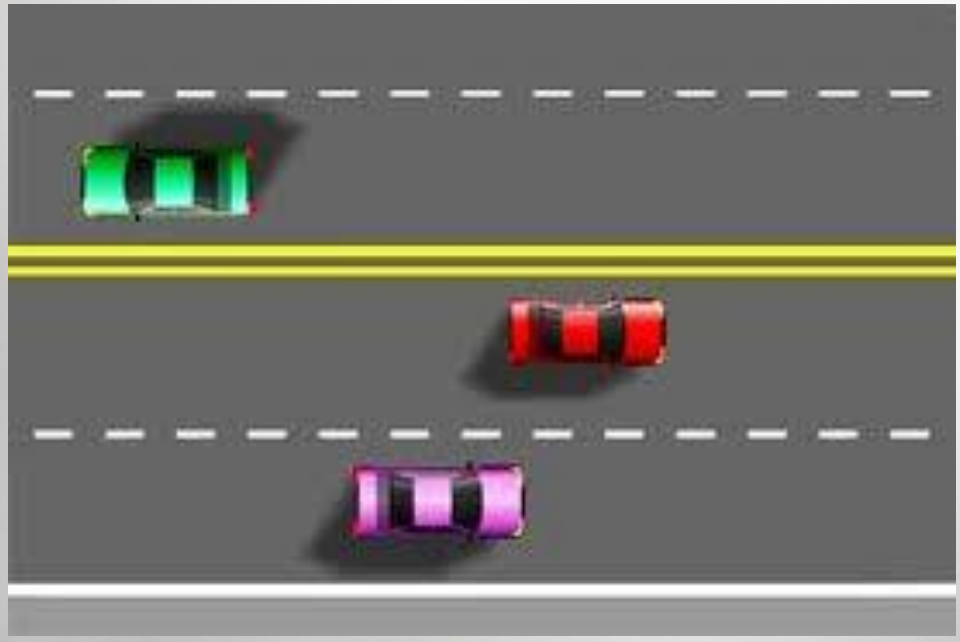

_____separate traffic traveling in the same direction.

WHITE LINES

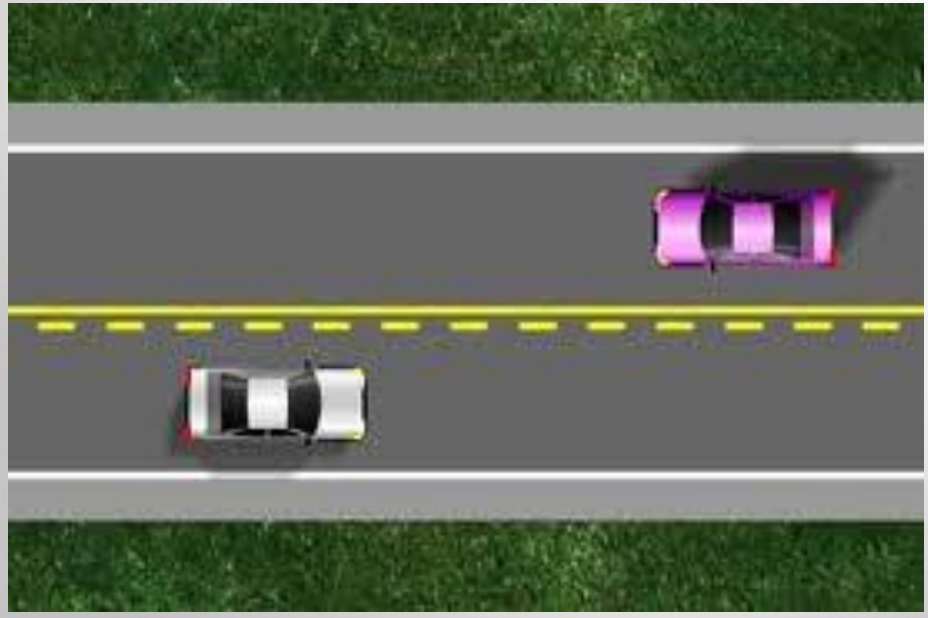

- A _____ at the left of your lane means you may pass if the way is clear.

BROKEN LINE OR DASHED LINE

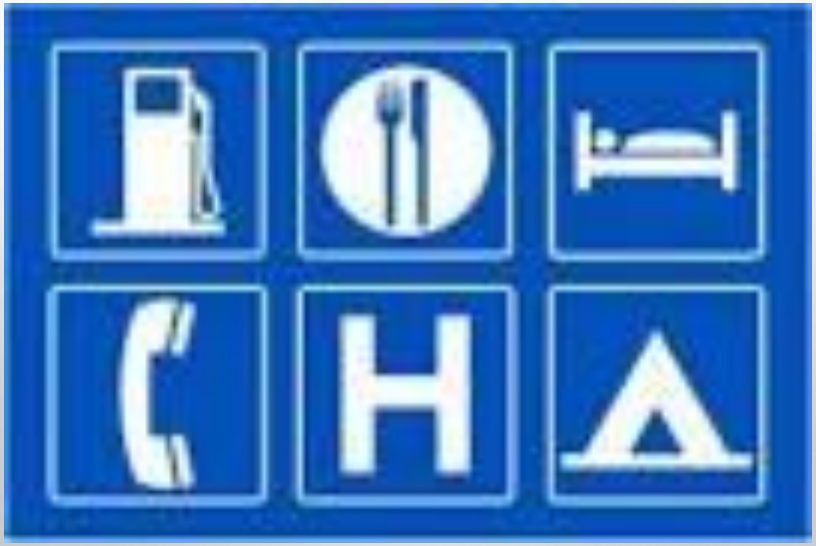

- _____ colored signs lead you to services such as telephone, gas, motels etc.

BLUE

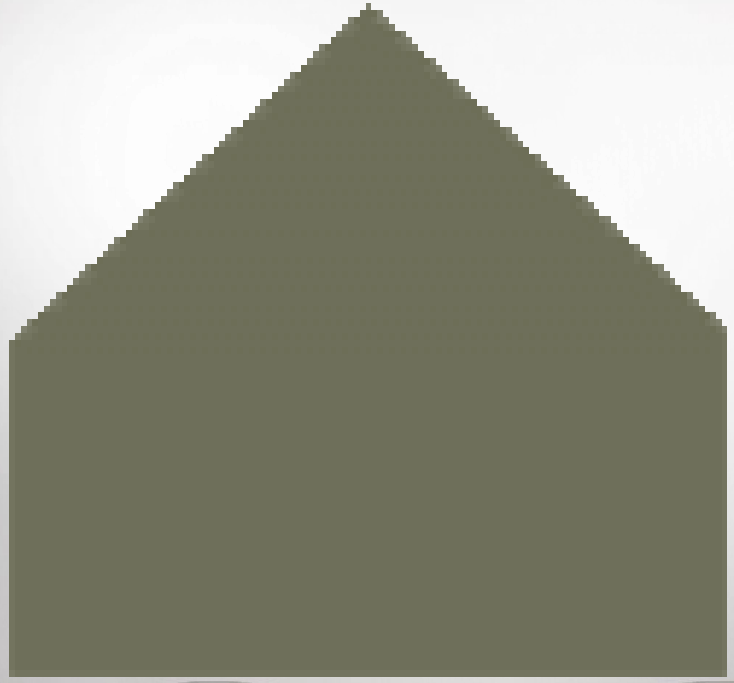

- The pentagon shaped warning sign means:

SCHOOL ZONE AHEAD

- Exercise caution in this freeway lane.

FLASHING DOWNWARD YELLOW ARROW

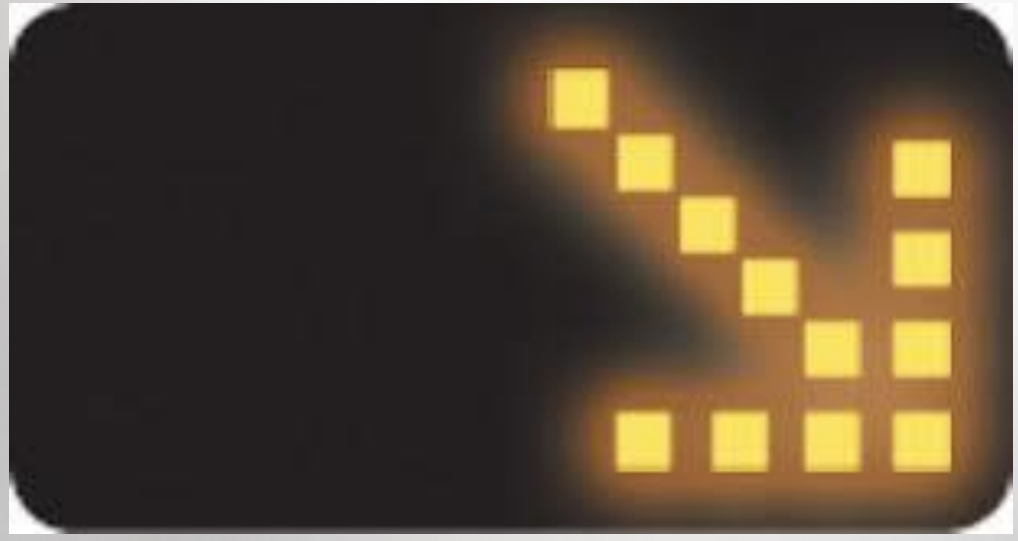

- _____ colored signs indicate exits and distances to cities

GREEN

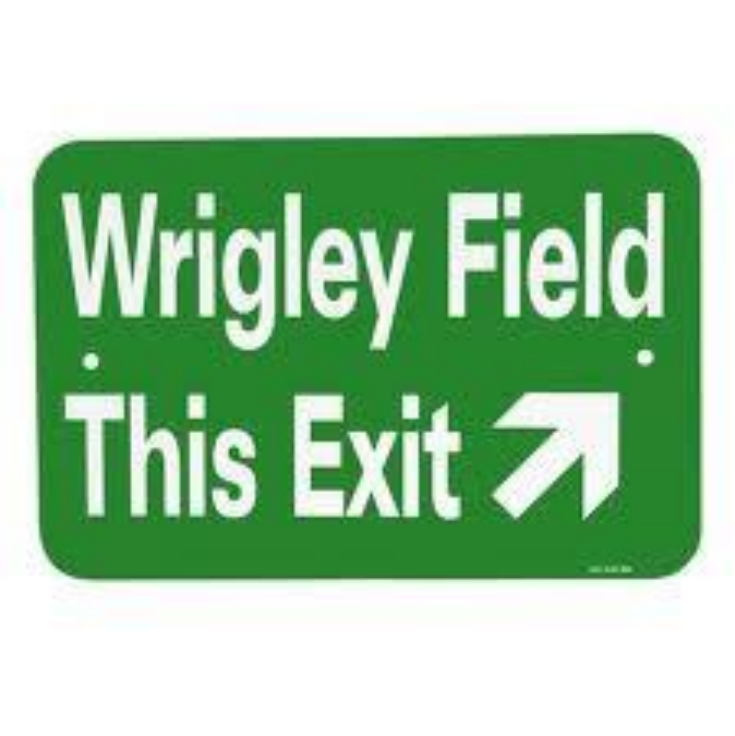

- Means you should prepare to move into another lane in a safe manor

STEADY DOWNWARD YELLOW ARROW

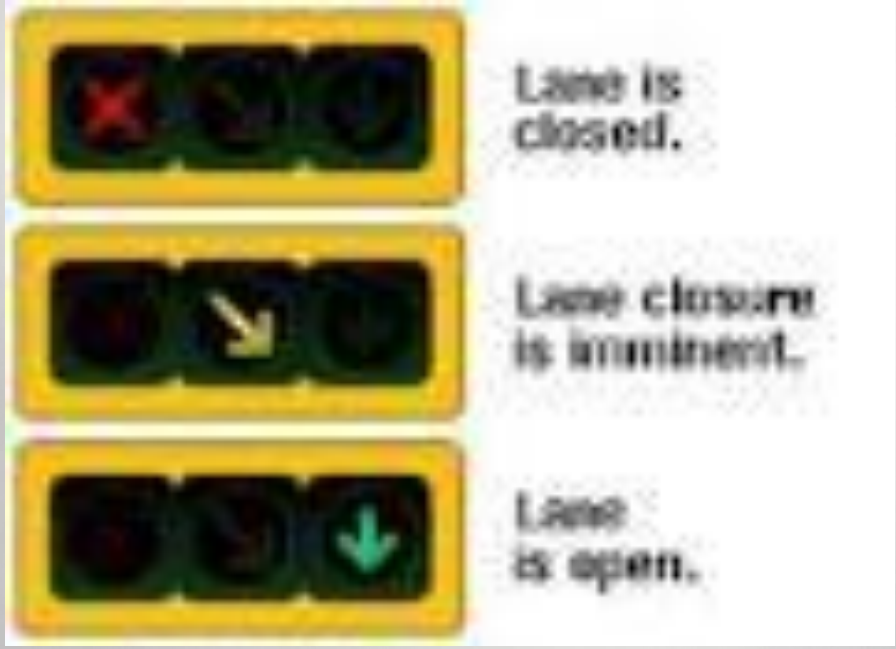

- Crosswalk is marked by two parallel lines panted white .
- However crosswalks at intersections are not always marked . If there is no stop line , stop at the crosswalk, marked or not marked.
- If there is no crosswalk stop at the edge of the sidewalk.
- If there is no sidewalk stop at the edge of the intersection.

CROSSWALK WHITE

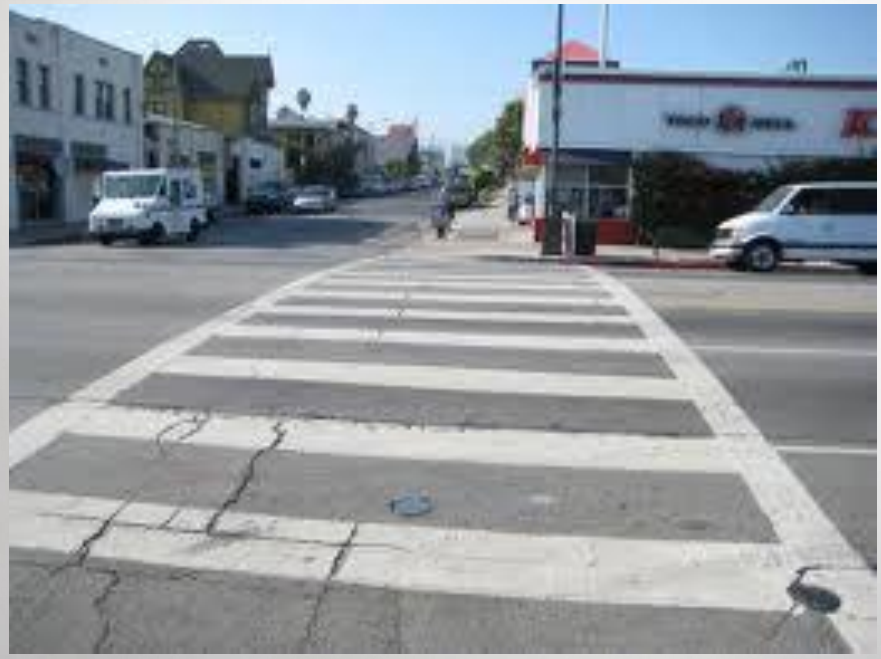

❖**Pavement markings** work with road signs and traffic lights to give you important information about the direction of traffic and where you may and may not travel.

PAVEMENT MARKINGS

- **Pavement messages may be used to warn drivers of certain conditions such as school zone ahead.**

PAVEMENT MESSAGES SCHOOL ZONE AHEAD

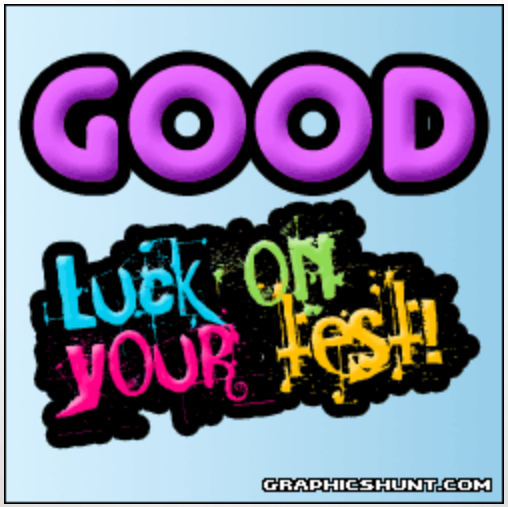

THE END